Section A
Answer **all** questions in this section.

A1 The drawings below show two designs for card packages with clear plastic windows.
In the spaces provided complete:

(a) the isometric drawing of design **A**; [5]

(b) the orthographic views of design **B**. [4]

	orthographic views	isometric
A	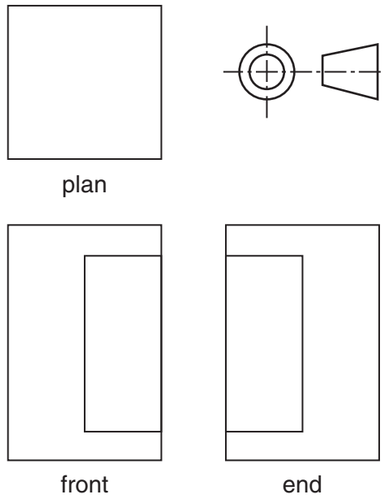	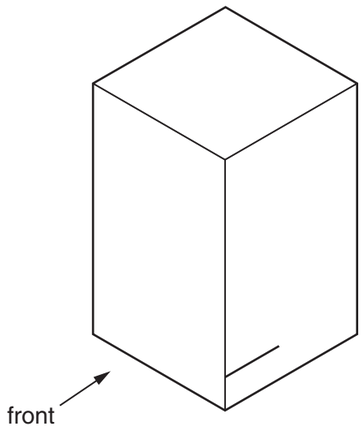
B	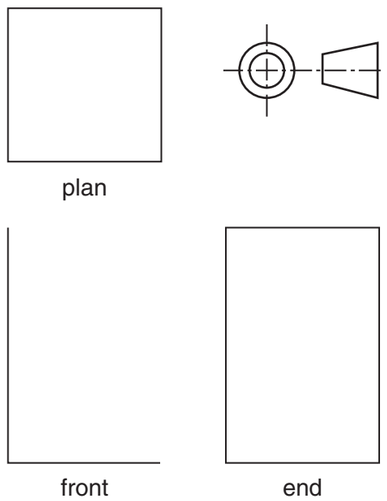	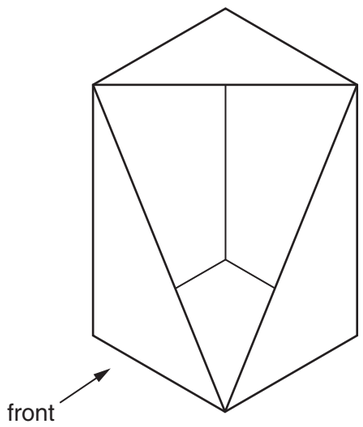

A2 **(a)** **(i)** Name a plastic that could be used for the windows.

..... [1]

(ii) Give two reasons why the material is suitable for this use.

1. .....

..... [1]

2. .....

..... [1]

(b) Use a sketch and notes to show a method of fixing a window in place on a card package. [2]

For Examiner's use

© UCLES 2016
DC (KN/FD) 136123/5 **R**

Centre Number ..... Candidate Number ..... Candidate Surname ..... Other Names ..... **[Turn over**

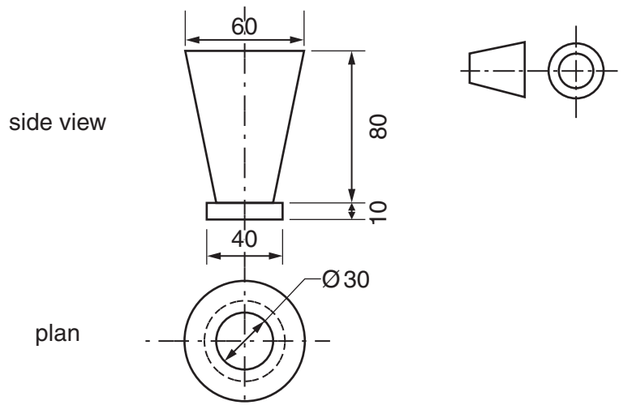

A3 Design **A** will be used as a package for a metal cup. Orthographic views of the metal cup are shown below.

(a) On the centre lines below draw a full-size planometric view of the metal cup. [6]

(b) Design **B** is available in three different colours. The sales of each colour in 2015 are shown below.

	red	blue	yellow
sales	800	400	600

On the centre lines below draw a pie chart to show the sales of each colour. [5]

© UCLES 2016

Section B
Answer **either** question **B4** or **B5**.

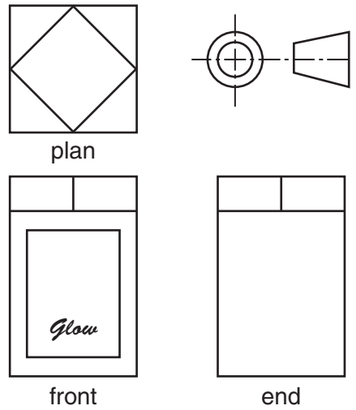

B4 Orthographic views of a perfume bottle are shown on the right.

(a)

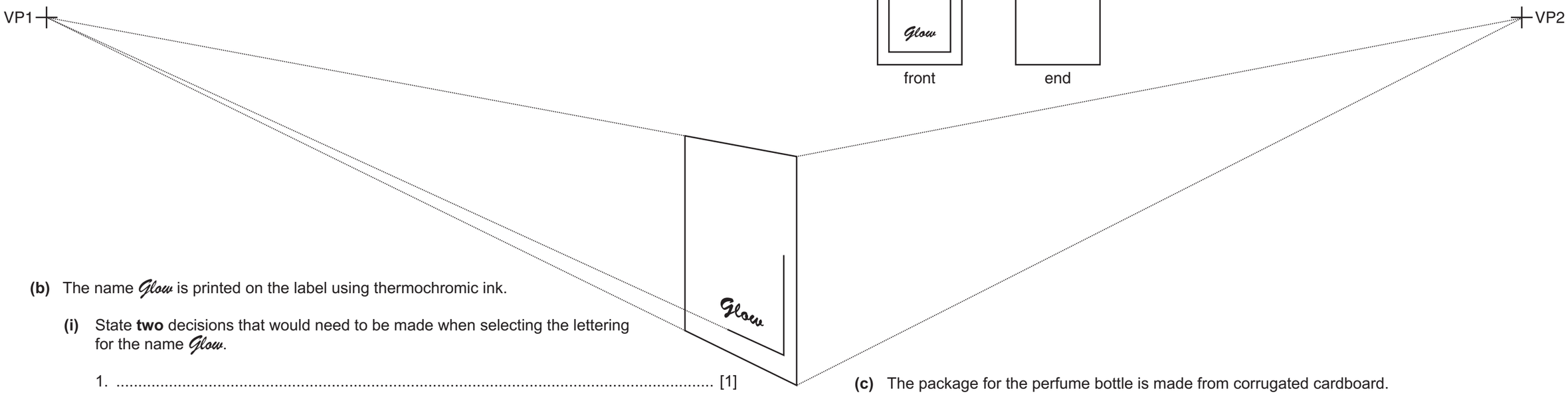

Complete the estimated two-point perspective drawing below of the perfume bottle. [15]

(b) The name *Glow* is printed on the label using thermochromic ink.

(i) State **two** decisions that would need to be made when selecting the lettering for the name *Glow*.

1. ..... [1]

2. ..... [1]

(ii) In the space below use a sketch and notes to explain how thermochromic ink would add interest to the label. [3]

(c) The package for the perfume bottle is made from corrugated cardboard.

(i) Draw in the space below a sectional view of corrugated cardboard. [3]

(ii) State **two** properties of corrugated cardboard that make it suitable as packaging for the perfume bottle.

1. ..... [1]

2. ..... [1]

For Examiner's use

© UCLES 2016
DC (KN/FD) 136123/5 **R**

Centre Number ..... Candidate Number ..... Candidate Surname ..... Other Names ..... **[Turn over**

B5 A sketch of a sports company logo is shown below.

(a) Complete the enlargement of the logo. [12]

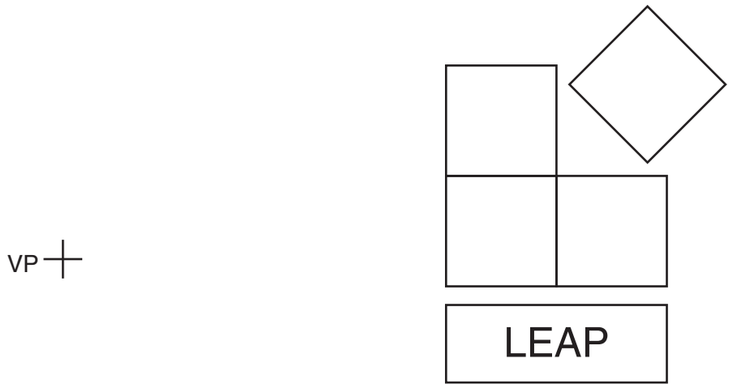

logo

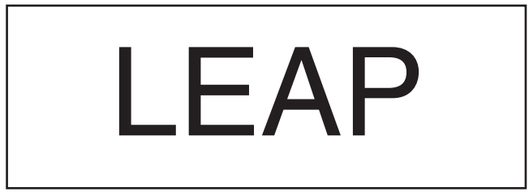

(b) The logo is to be screen-printed on a tee-shirt. Use sketches and notes to describe the process of screen printing. [7]

(c)

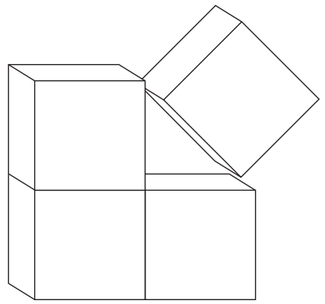

A three-dimensional version of the sports logo is shown below.
Apply thick and thin line technique to enhance the drawing of the logo below. [3]

(d) Objects are frequently drawn to scale.
Complete the table below to show scales that are commonly used in drawing. [3]

scale	object	drawing
1 : 1	.....	100 mm
1 : 2	300 mm	.....
5 : 1	100 mm	.....

© UCLES 2016