UNIVERSITY OF CAMBRIDGE INTERNATIONAL EXAMINATIONS
International General Certificate of Secondary Education

CANDIDATE NAME	

CENTRE NUMBER						CANDIDATE NUMBER				

* 2 7 3 3 0 9 9 4 4 5 *

BIOLOGY **0610/61**

Paper 6 Alternative to Practical **May/June 2010**

1 hour

Candidates answer on the Question Paper.

No Additional Materials are required.

READ THESE INSTRUCTIONS FIRST

Write your Centre number, candidate number and name on all the work you hand in.
Write in dark blue or black pen.
You may use a medium (HB) pencil for any diagrams or graphs.
Do not use staples, paper clips, highlighters, glue or correction fluid.
DO **NOT** WRITE IN ANY BARCODES.

Answer **all** questions.
At the end of the examination, fasten all your work securely together.
The number of marks is given in brackets [ ] at the end of each question or part question.

For Examiner's Use	
1	
2	
3	
Total	

This document consists of **9** printed pages and **3** blank pages.

© UCLES 2010

For Examiner's Use

1

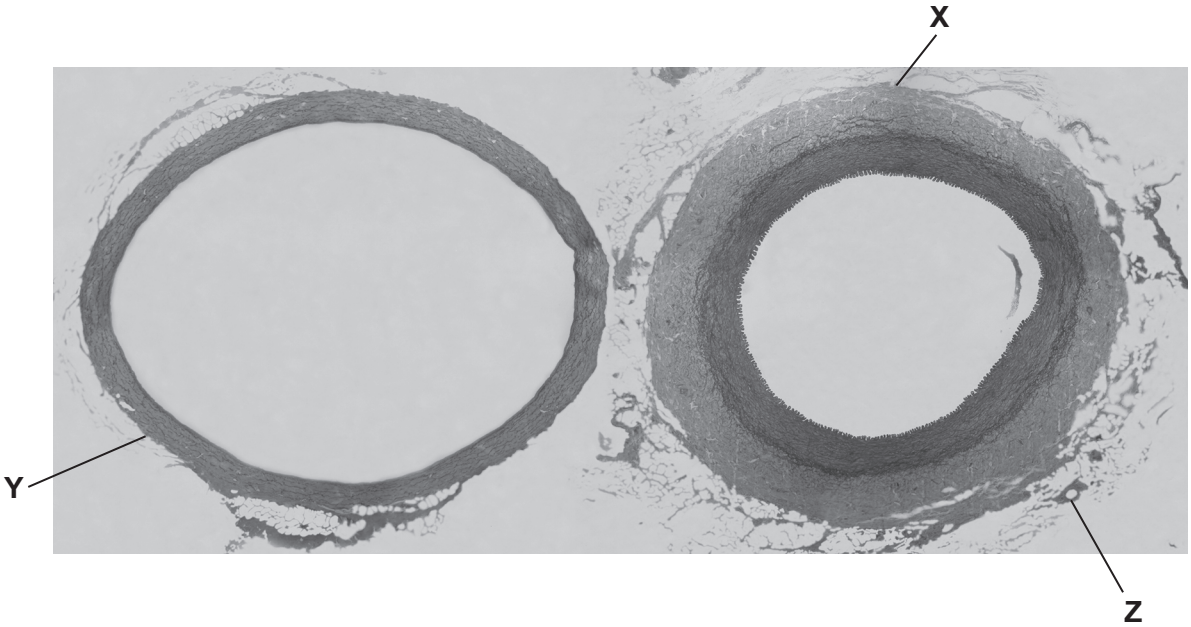

Fig. 1.1

Fig. 1.1 shows sections though blood vessels, **X**, **Y** and **Z**.

(a) **(i)** Draw a labelled diagram to show the structures of **X**.

[5]

For Examiner's Use

(ii) Name the type of blood vessel labelled **X**.

..... [1]

(iii) Compare the blood vessels shown in Fig. 1.1 to explain how you reached your identification for **(a)(ii)**.

.....

.....

.....

..... [2]

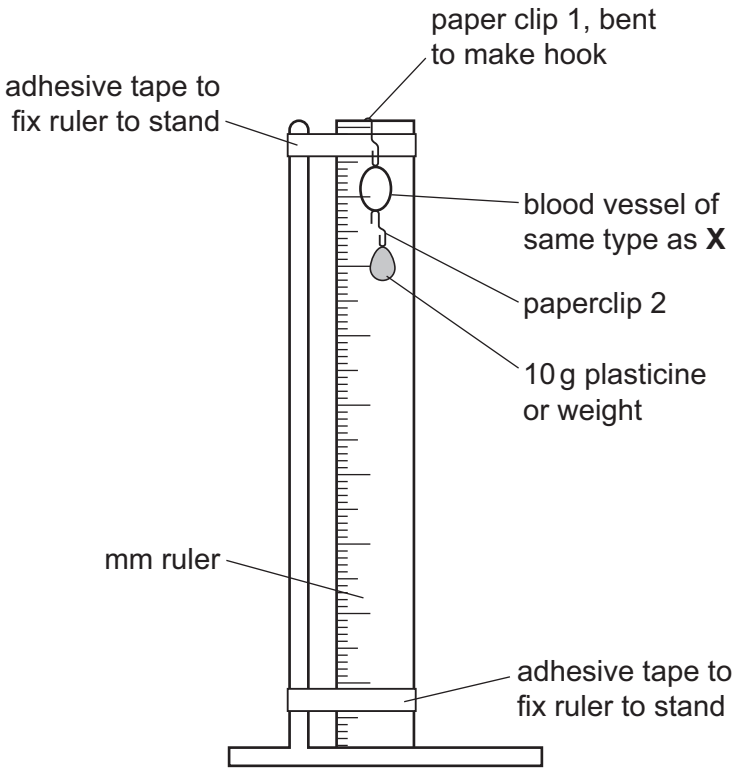

Fig. 1.2

A 5 mm length of a blood vessel of the same type as **X** was used to investigate how far it could be stretched using a number of 10 g weights.

The apparatus used is shown in Fig. 1.2.

As weights were added, the internal diameter of the blood vessel increased as shown in Table 1.1.

For Examiner's Use

Table 1.1

mass of weights / g	internal diameter / mm	increase in diameter / mm
0	20	0
10	25	5
20	29	9
30	32	12
40	33	13
50	34	
60	35	
70	36	
80	37	
90	37	
100	38	

(b) (i) Complete Table 1.1 by calculating the increase in diameter of the blood vessel.

Write your answers in the spaces on Table 1.1.

Show your working in the space below.

[1]

For Examiner's Use

(ii)

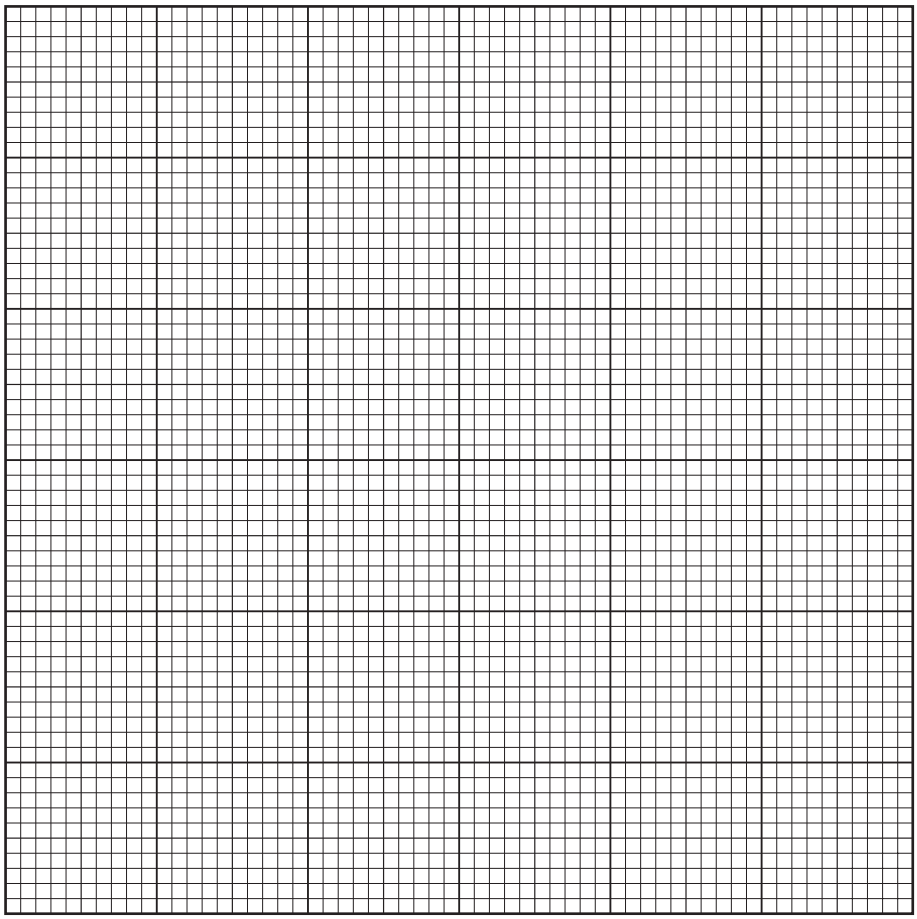

Plot a graph to show the relationship between the mass of weights attached and the increase in diameter of the blood vessel.

[4]

(iii) Predict and explain what will happen to the diameter of the blood vessel after the weights are removed.

.....

.....

.....

..... [3]

[Total: 16]

For Examiner's Use

2

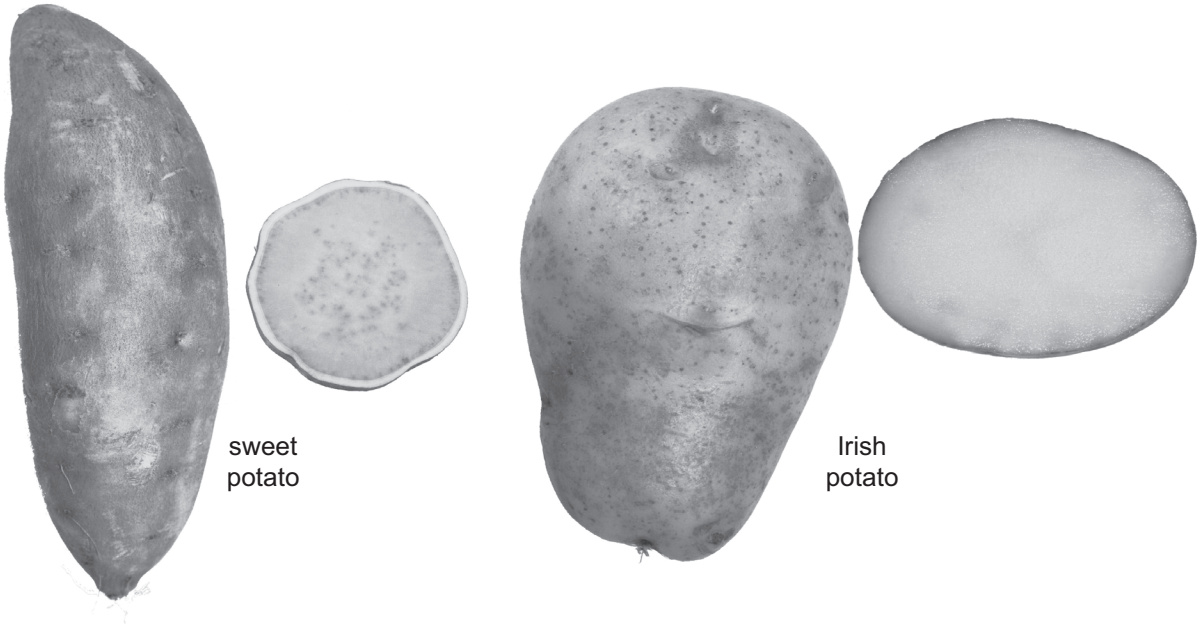

Fig. 2.1

The sweet potato, *Ipomoea batatus*, is a different species to the Irish potato, *Solanum tuberosum*.

(a) **(i)** Describe **one** similarity, visible in Fig.2.1, between the two species of potato.

.....

..... [1]

(ii) Complete Table 2.1 to show two differences, visible in Fig 2.1, between the two species of potato.

Table 2.1

	sweet potato	Irish potato
difference 1		
difference 2		

[2]

For Examiner's Use

(b) Potato crops are grown for their carbohydrate content.

Describe how you could safely test the two species of potato to compare their carbohydrate content.

test for starch .....

.....

.....

.....

.....

test for reducing sugar .....

.....

.....

.....

.....

.....

.....

.....

.....

..... [8]

[Total: 11]

For Examiner's Use

3 Tomato seeds of the same type and maturity were left to germinate in different solutions at 20ºC.

In dish **A**, 20 seeds were left in water.

In dish **B**, 20 seeds were left in juice from a ripe tomato. The pH of the juice measured pH 6.

In dish **C**, 10 seeds were left in a solution which was at pH 6. There was no tomato juice in this solution.

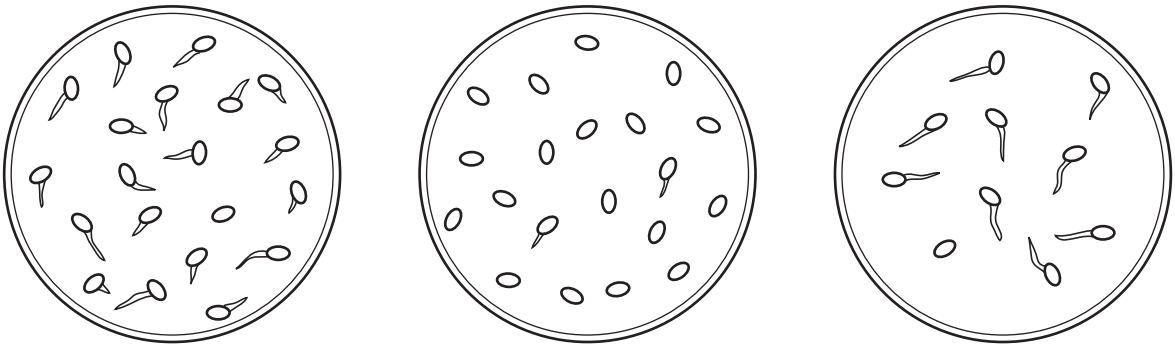

Fig. 3.1 shows the seeds after 5 days. Some of the seeds have germinated and short radicles have developed.

dish **A** dish **B** dish **C**

Fig. 3.1

(a) (i) Record the number of seeds that have germinated in each dish in Table 3.1.

Table 3.1

number of seeds germinating		
dish **A**	dish **B**	dish **C**

[2]

(ii) Calculate the percentage increase in the number of seeds that have germinated in dish **C** compared with dish **B**, if the **same** number of seeds had been left to germinate in dish **C**.

Show your working.

..... % [2]

For Examiner's Use

(iii) Suggest a reason why a larger percentage of seeds have germinated in dish **C** compared with dish **B** even though both solutions were at pH 6.

.....

.....

..... [2]

(iv) Explain the purpose of dish **A** in this investigation.

.....

..... [1]

(b) Design an experiment to find out the effect of pH on seed germination.

.....

.....

.....

.....

.....

.....

.....

.....

.....

.....

.....

..... [6]

[Total: 13]

BLANK PAGE

BLANK PAGE

BLANK PAGE

Permission to reproduce items where third-party owned material protected by copyright is included has been sought and cleared where possible. Every reasonable effort has been made by the publisher (UCLES) to trace copyright holders, but if any items requiring clearance have unwittingly been included, the publisher will be pleased to make amends at the earliest possible opportunity.

University of Cambridge International Examinations is part of the Cambridge Assessment Group. Cambridge Assessment is the brand name of University of Cambridge Local Examinations Syndicate (UCLES), which is itself a department of the University of Cambridge.