www.XtremePapers.com

UNIVERSITY OF CAMBRIDGE INTERNATIONAL EXAMINATIONS
General Certificate of Education Advanced Subsidiary Level and Advanced Level

GEOGRAPHY **9696/02**

Paper 2 Advanced Physical Options **May/June 2008**

INSERT

1 hour 30 minutes

READ THESE INSTRUCTIONS FIRST

This Insert contains all the Figures referred to in the questions.

This document consists of **5** printed pages and **3** blank pages.

© UCLES 2008

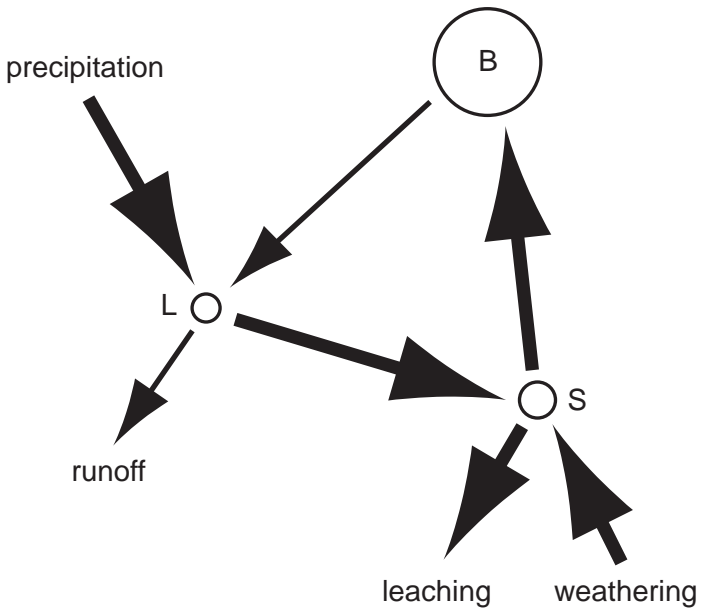

Fig. 1 for Question 2

Key

flows →

nutrient stores ○

L litter
B biomass
S soil

flows and nutrient stores are shown proportionally

© UCLES 2008

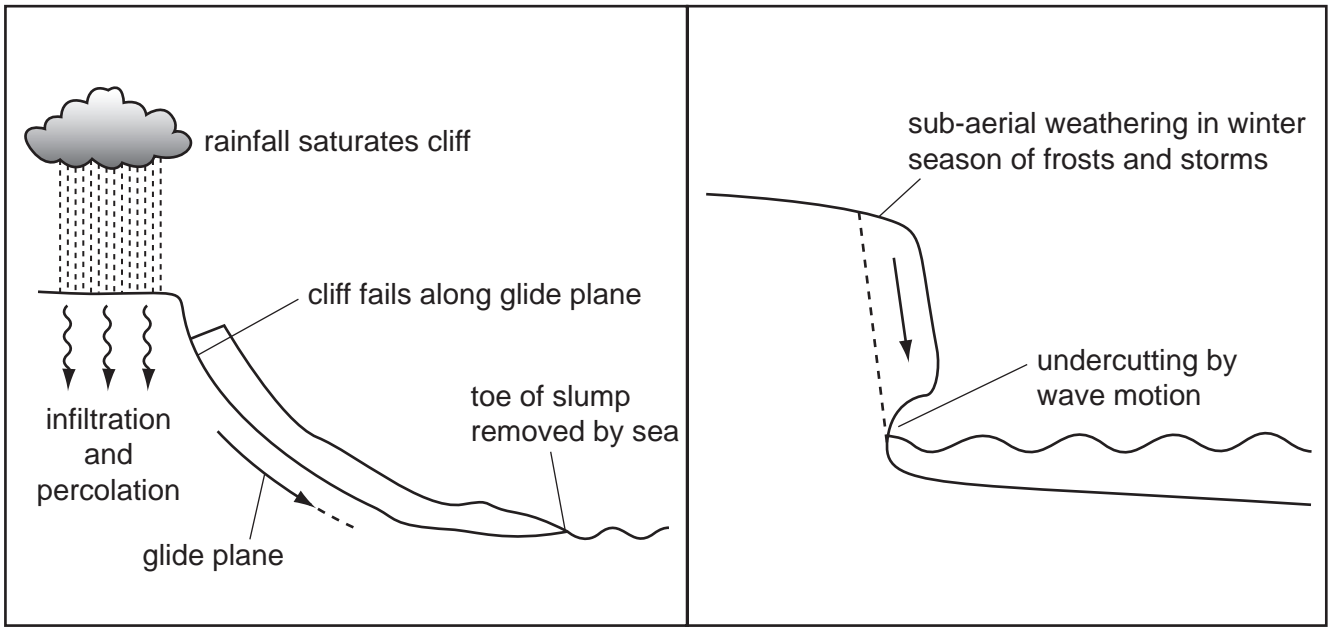

Fig. 2 for Question 4

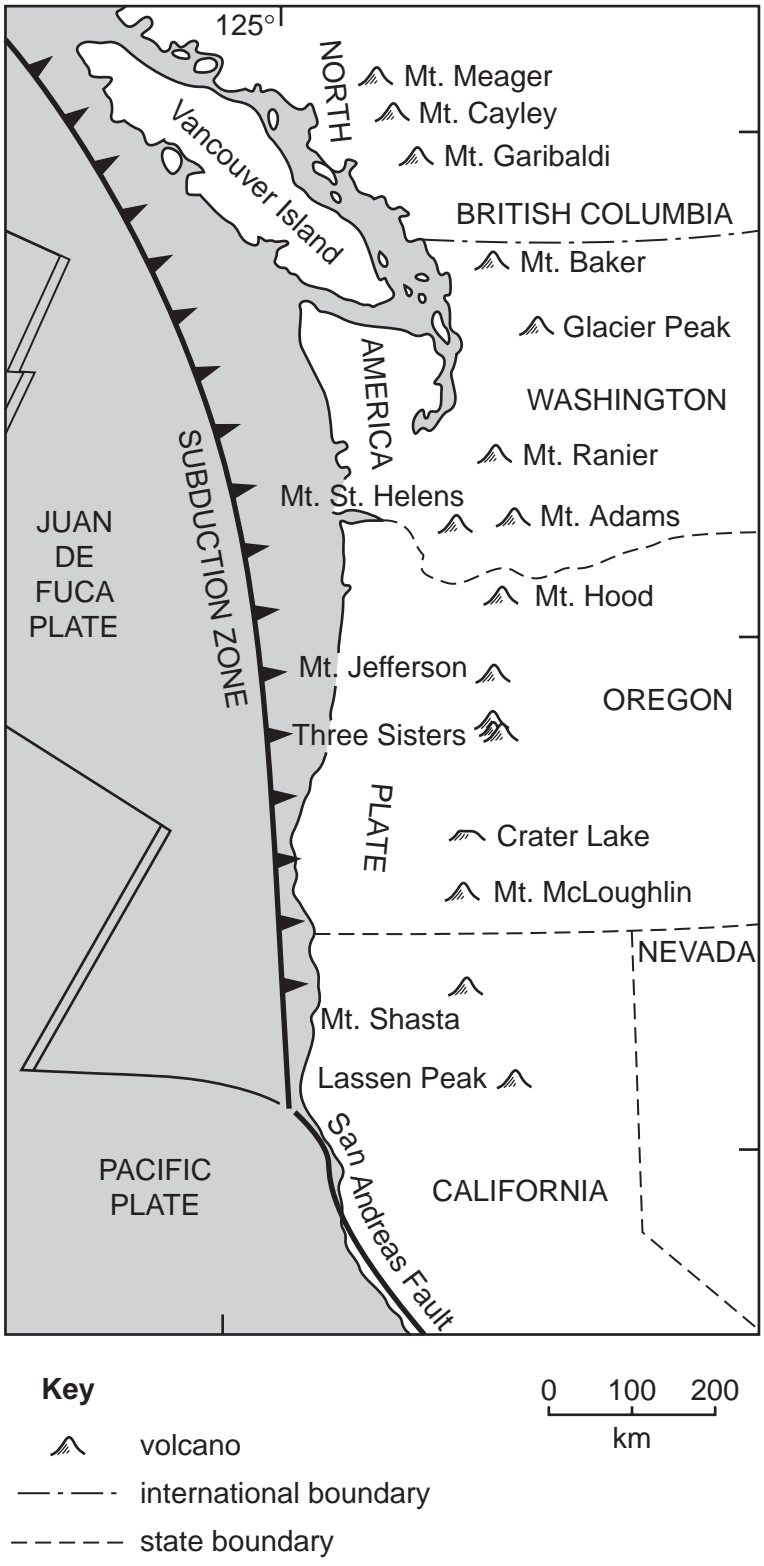

Fig. 3 for Question 6

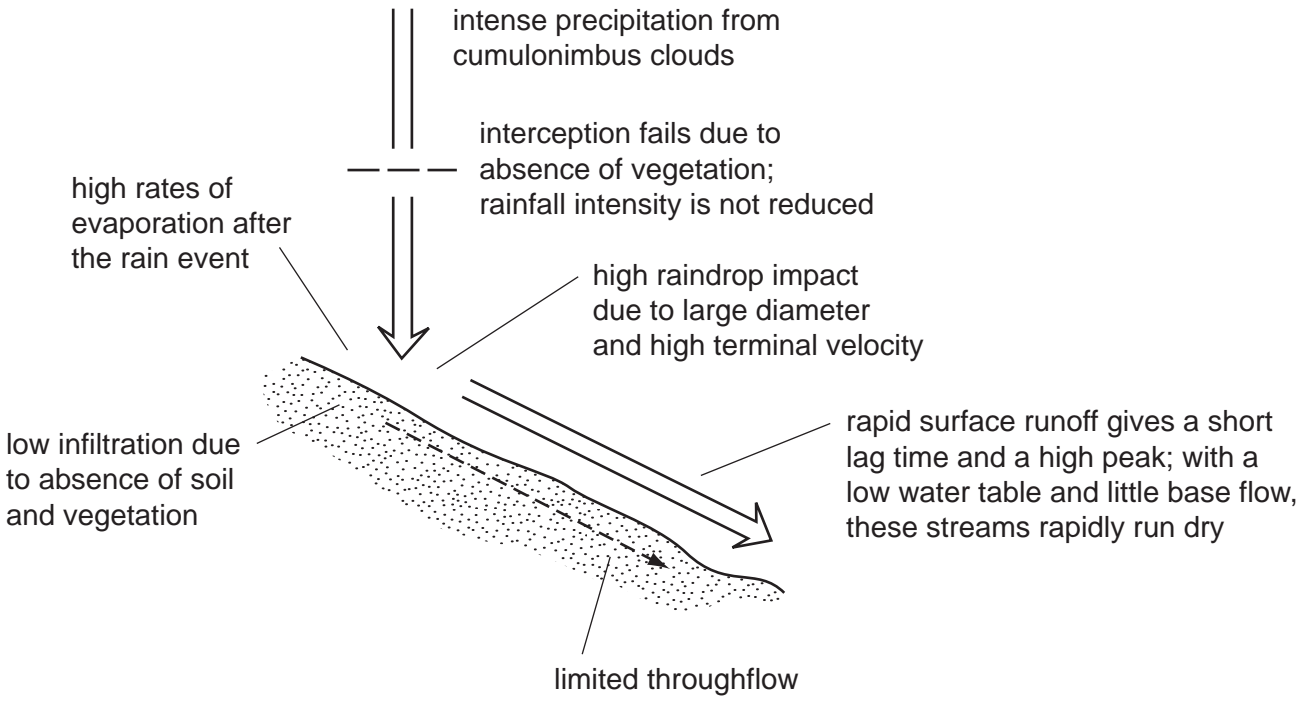

Figs 4A and 4B for Question 8

Fig. 4A

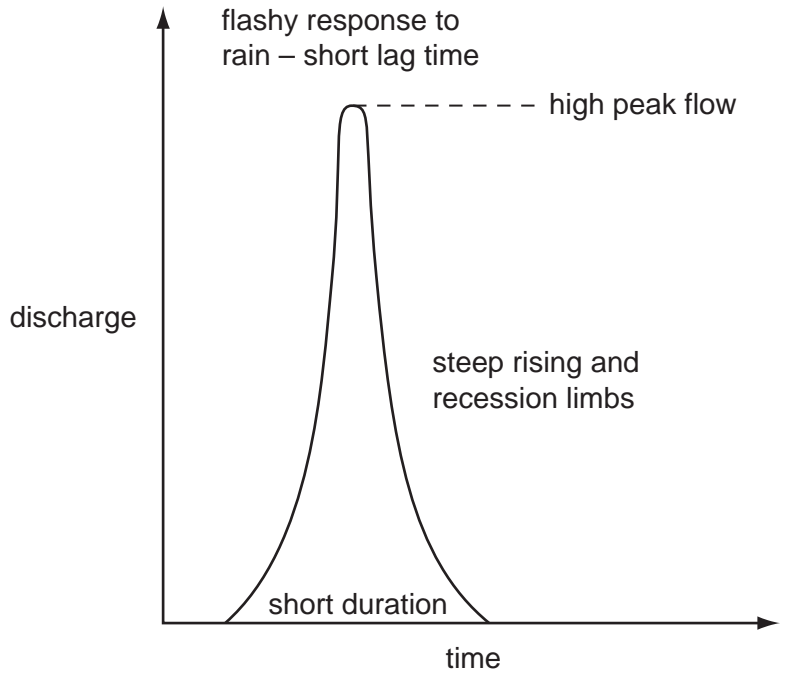

Fig. 4B

© UCLES 2008

BLANK PAGE

BLANK PAGE

BLANK PAGE

Permission to reproduce items where third-party owned material protected by copyright is included has been sought and cleared where possible. Every reasonable effort has been made by the publisher (UCLES) to trace copyright holders, but if any items requiring clearance have unwittingly been included the publisher will be pleased to make amends at the earliest possible opportunity.

University of Cambridge International Examinations is part of the Cambridge Assessment Group. Cambridge Assessment is the brand name of University of Cambridge Local Examinations Syndicate (UCLES), which is itself a department of the University of Cambridge.