www.XtremePapers.com

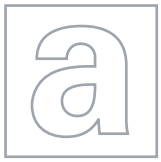

UNIVERSITY OF CAMBRIDGE INTERNATIONAL EXAMINATIONS
General Certificate of Education Advanced Subsidiary Level and Advanced Level

GEOGRAPHY **9696/02**

Paper 2 Advanced Physical Options **May/June 2009**

INSERT

1 hour 30 minutes

READ THESE INSTRUCTIONS FIRST

This Insert contains all the Figures referred to in the questions.

This document consists of **4** printed pages.

IB09 06_9696_02_INSERT/4RP
© UCLES 2009

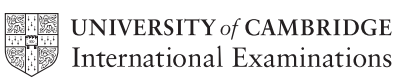

UNIVERSITY of CAMBRIDGE
International Examinations

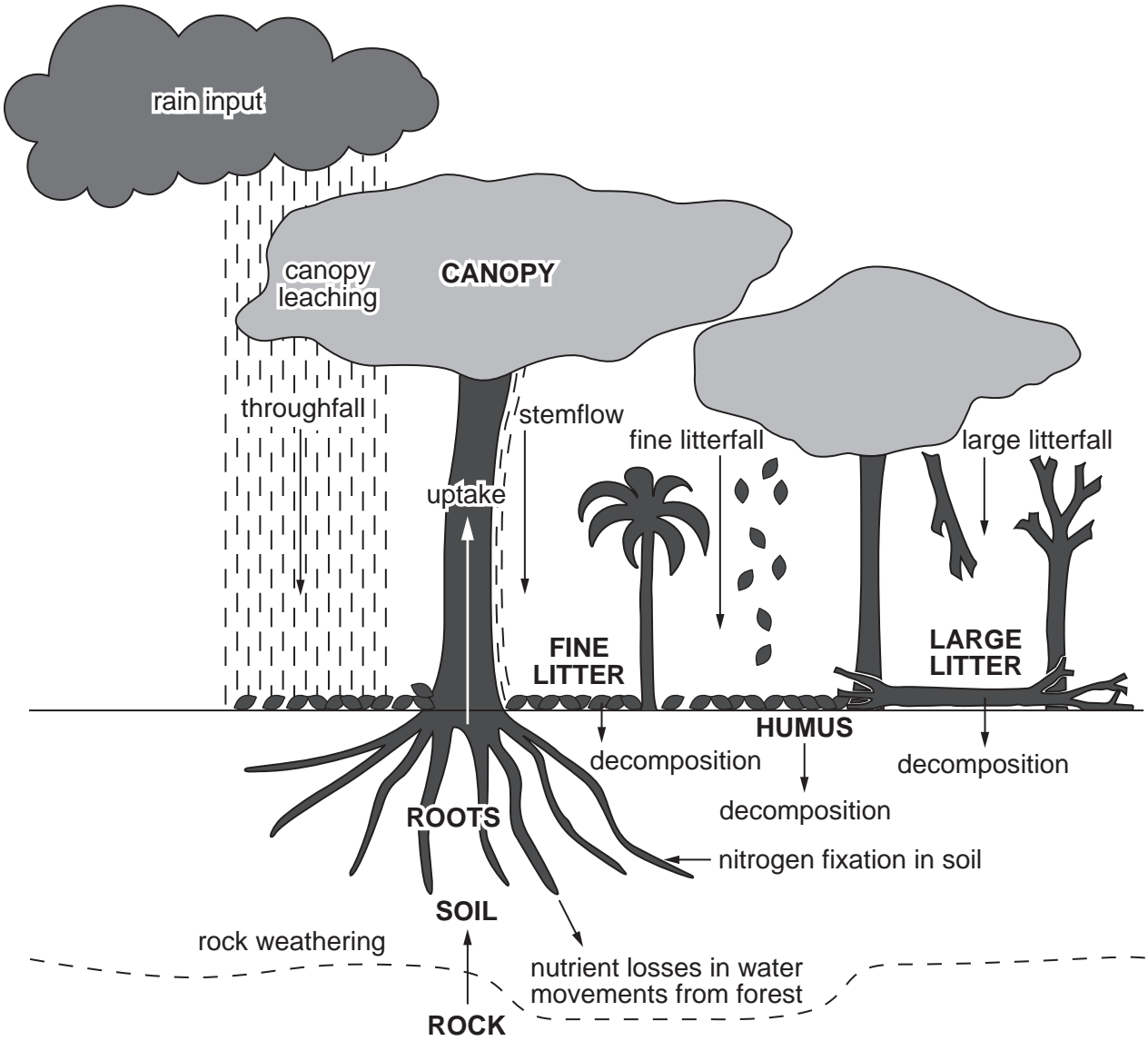

Fig. 1 for Question 2

Movement of nutrients through the tropical rainforest ecosystem

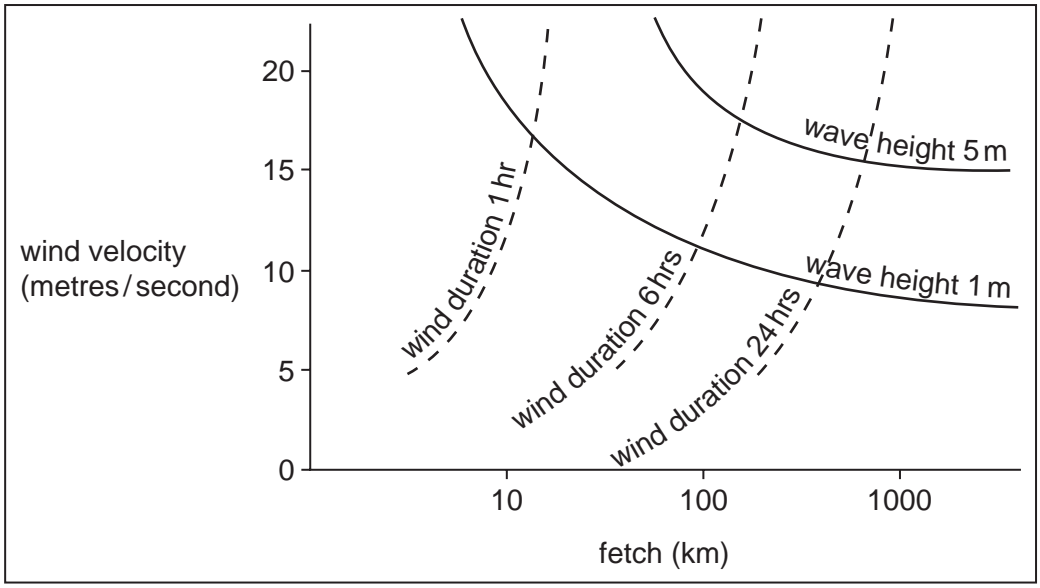

Fig. 2 for Question 4

Some factors influencing wave formation

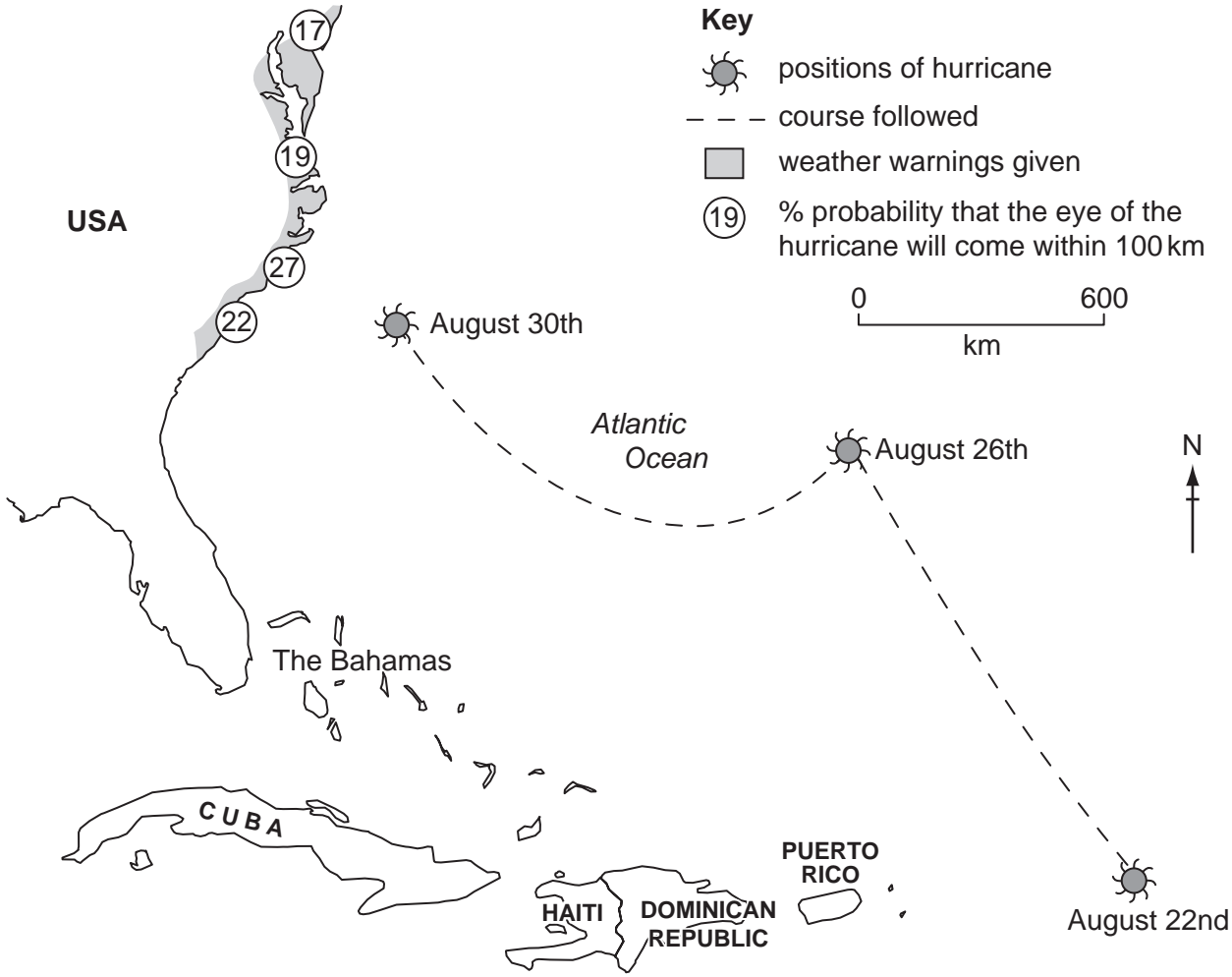

Fig. 3 for Question 6

Positions of a hurricane

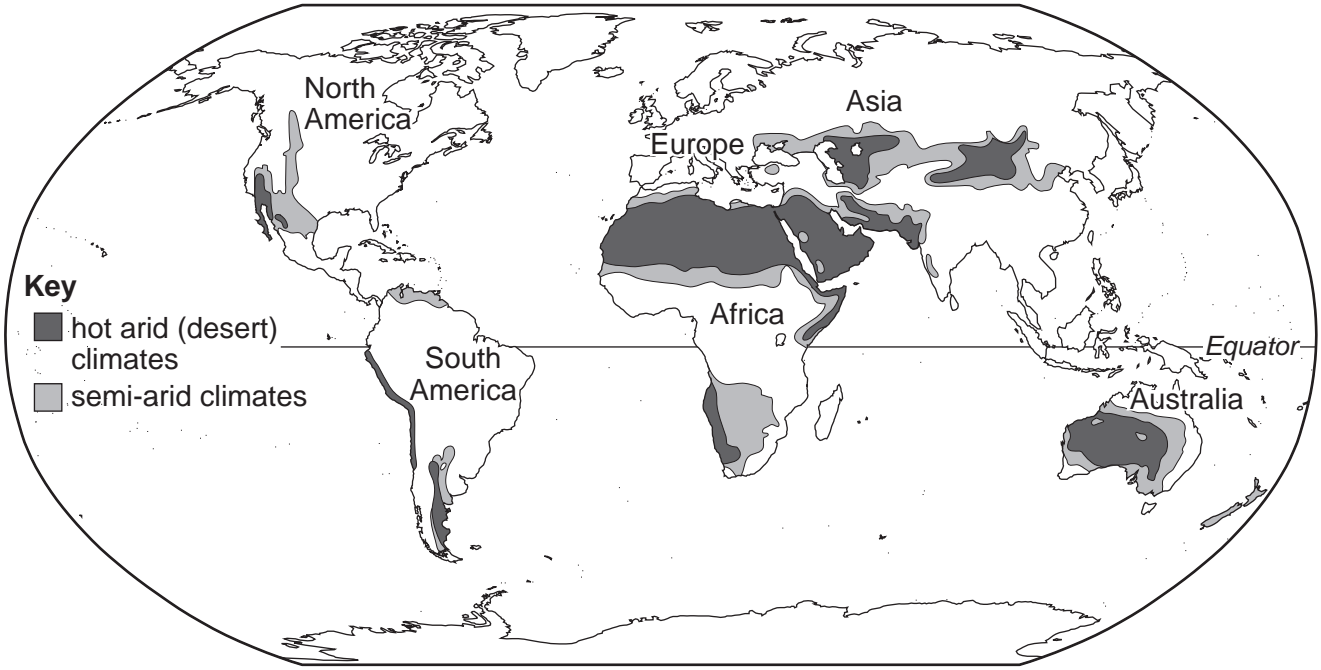

Fig. 4 for Question 8

Distribution of hot arid and semi-arid climates

Permission to reproduce items where third-party owned material protected by copyright is included has been sought and cleared where possible. Every reasonable effort has been made by the publisher (UCLES) to trace copyright holders, but if any items requiring clearance have unwittingly been included, the publisher will be pleased to make amends at the earliest possible opportunity.

University of Cambridge International Examinations is part of the Cambridge Assessment Group. Cambridge Assessment is the brand name of University of Cambridge Local Examinations Syndicate (UCLES), which is itself a department of the University of Cambridge.

© UCLES 2009