www.XtremePapers.com

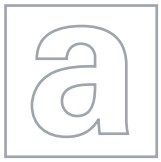

UNIVERSITY OF CAMBRIDGE INTERNATIONAL EXAMINATIONS
General Certificate of Education Advanced Subsidiary Level and Advanced Level

GEOGRAPHY **9696/13**

Paper 1 Core Geography **May/June 2010**

INSERT

3 hours

READ THESE INSTRUCTIONS FIRST

This Insert contains all the Figures referred to in the questions.

This document consists of **8** printed pages.

IB10 06_9696_13_INSERT/RP
© UCLES 2010

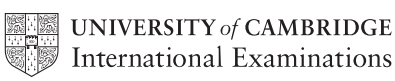

UNIVERSITY of CAMBRIDGE
International Examinations

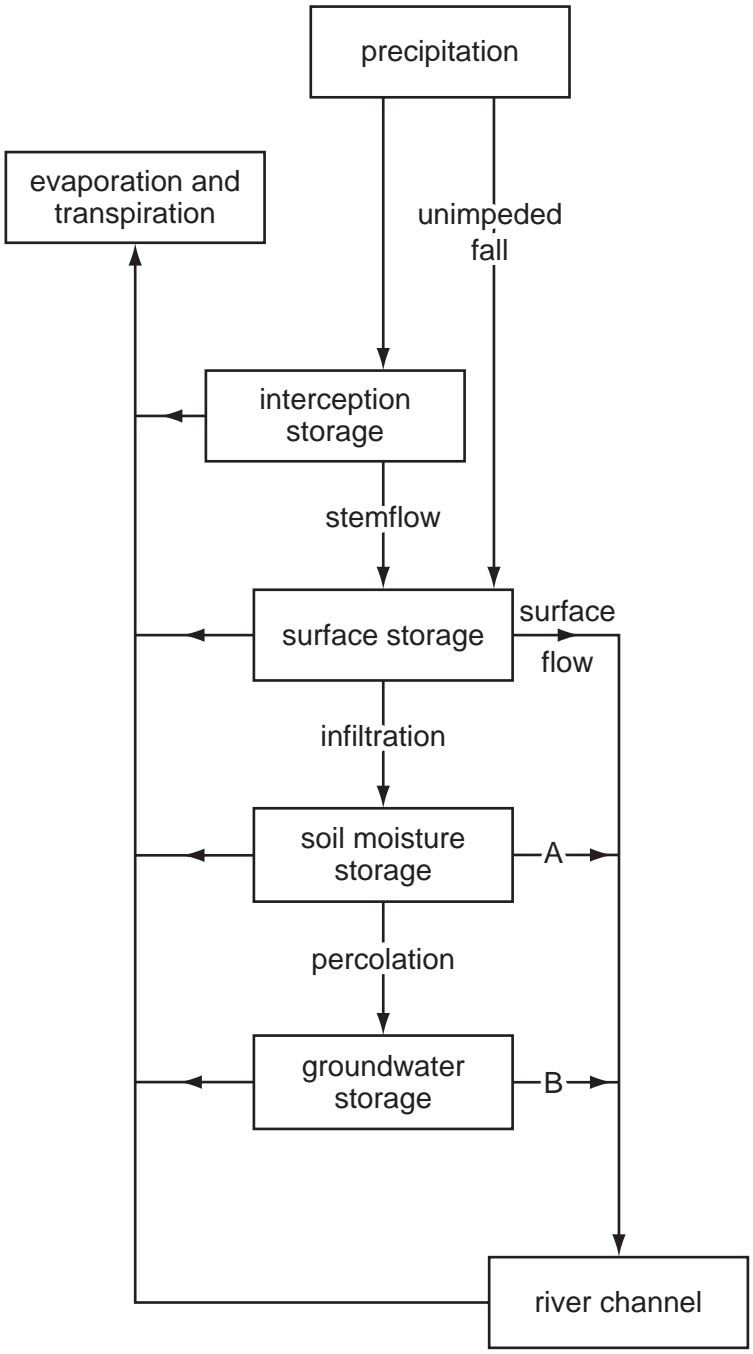

Fig. 1 for Question 1

Flows and stores of water in a drainage basin

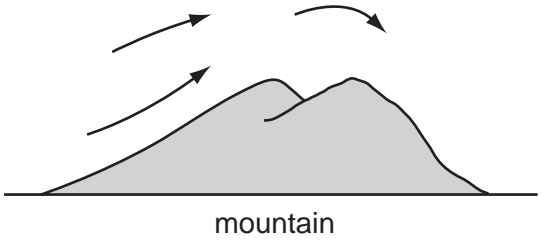

Figs 2A and 2B for Question 2

Two ways in which air is uplifted

Fig. 2A

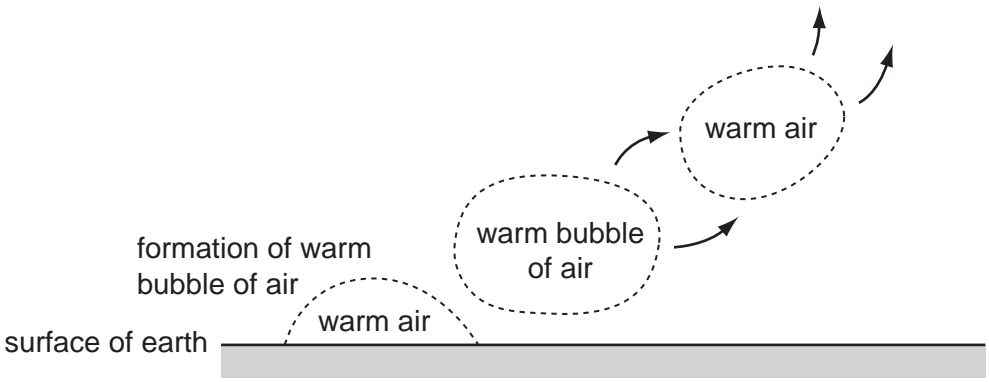

Fig. 2B

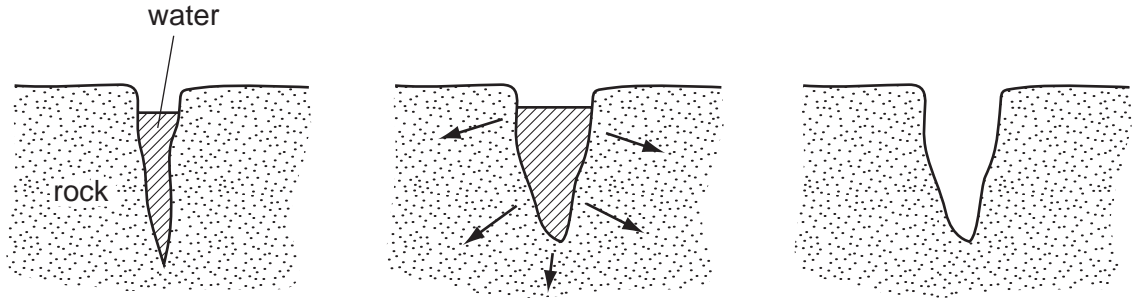

Figs 3A and 3B for Question 3

Two types of physical weathering

Fig. 3A

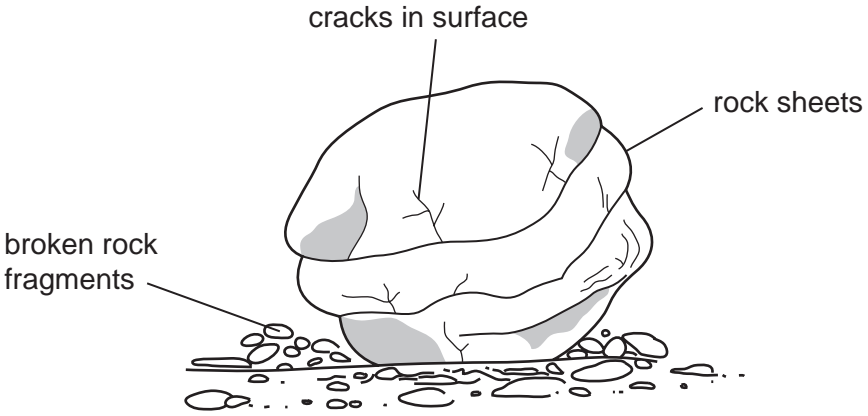

Fig. 3B

© UCLES 2010

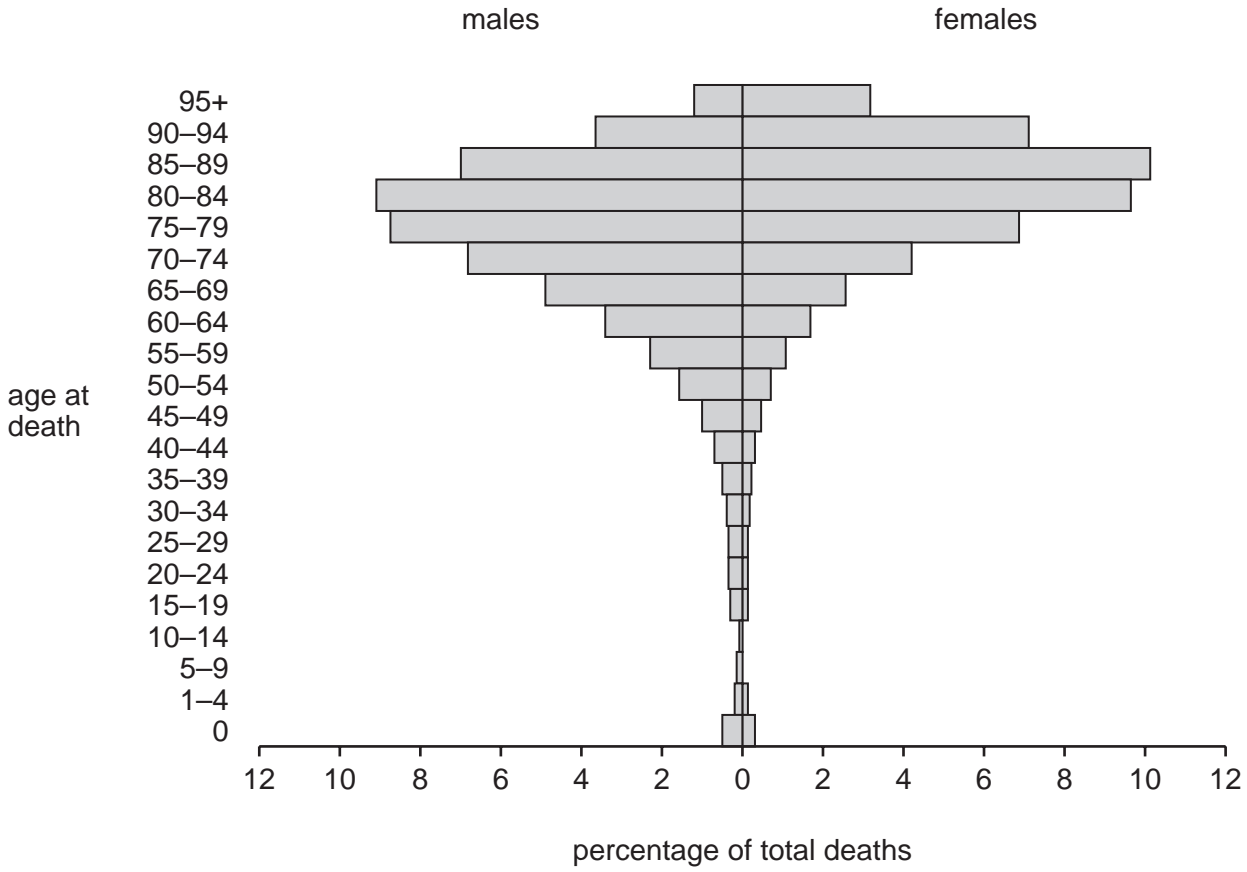

Fig. 4 for Question 4

Age/sex structure of deaths in an MEDC

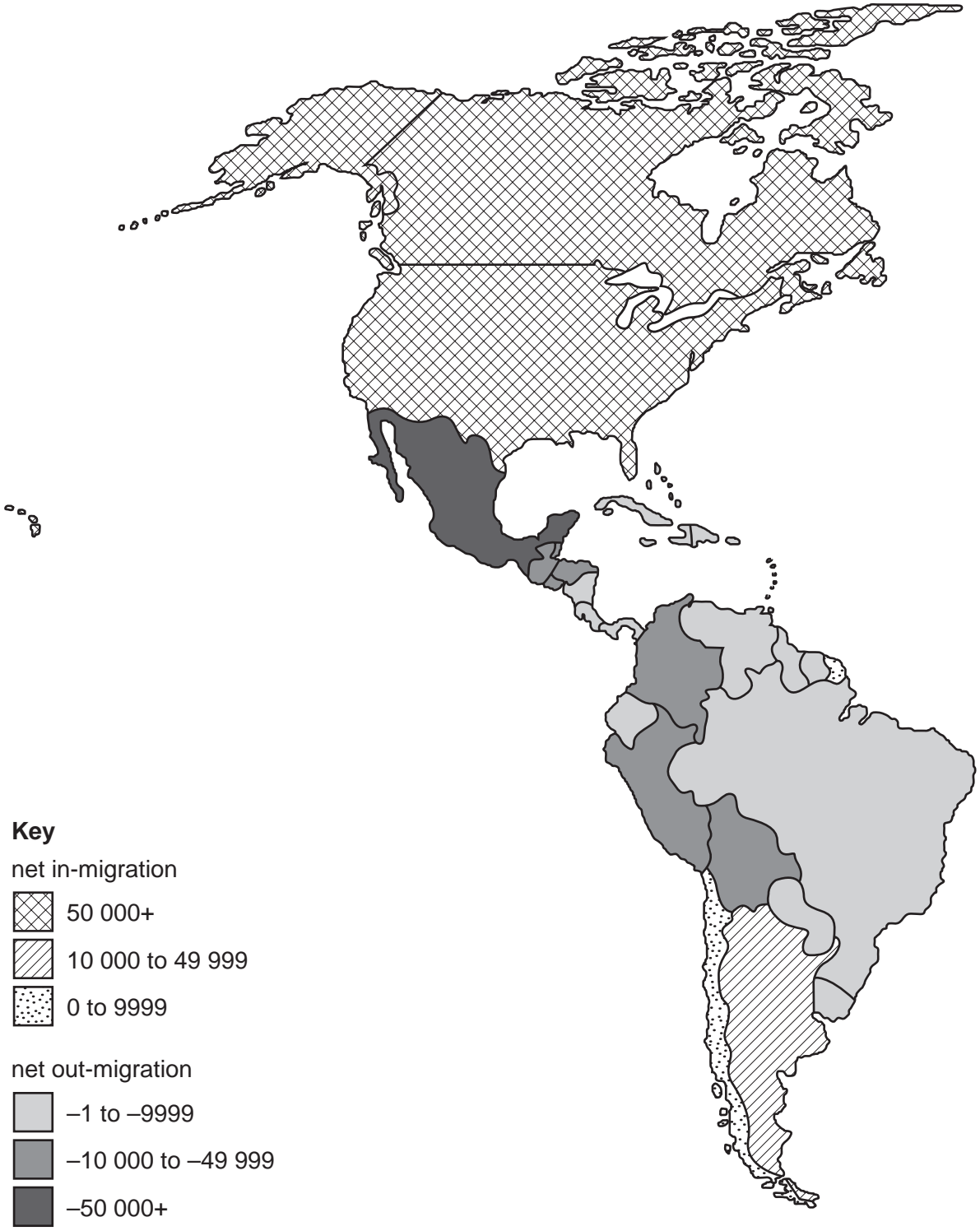

Fig. 5A for Question 5

Net migration in North America and South America, 2002

© UCLES 2010

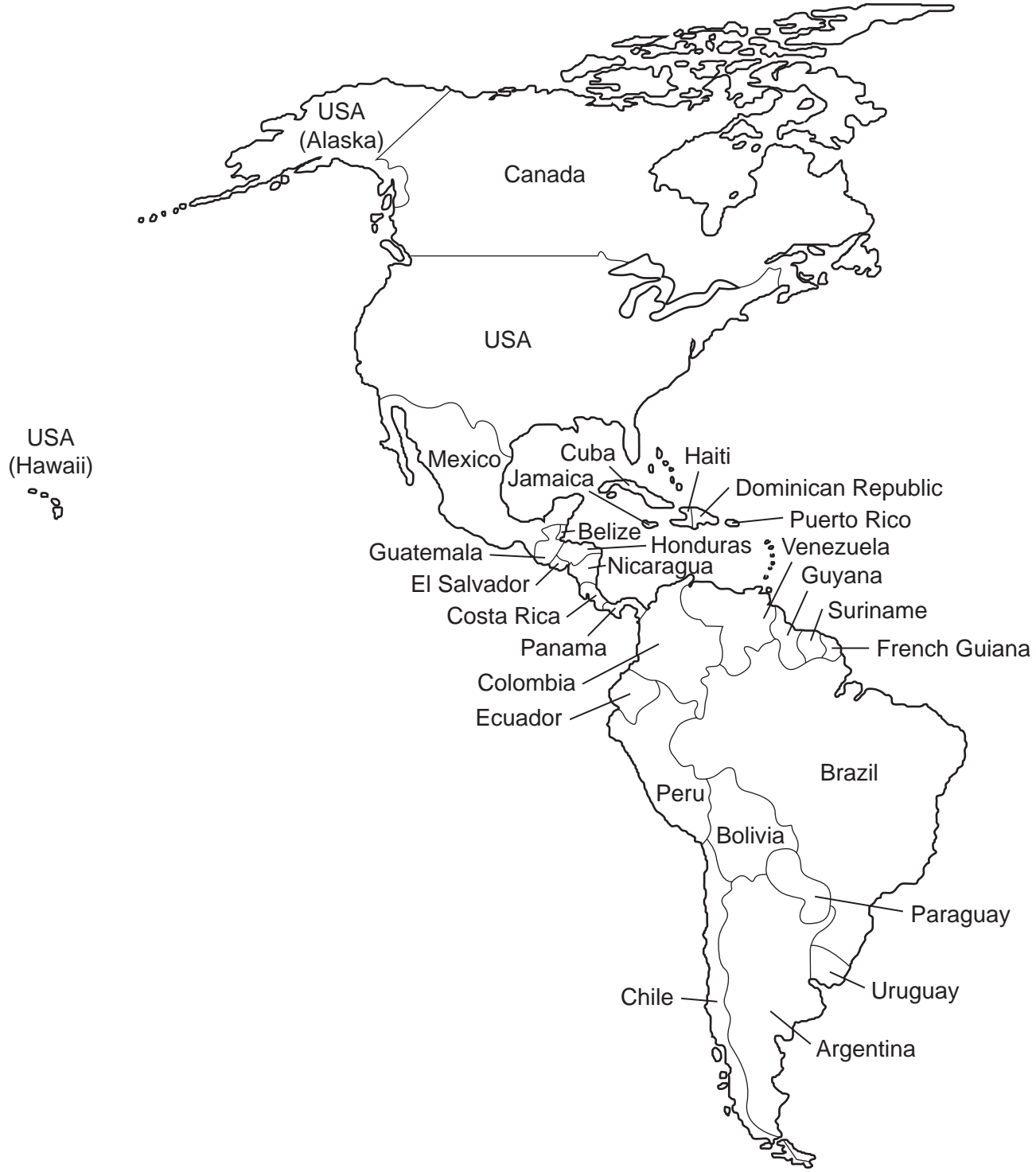

Fig. 5B for Question 5

The countries of North America and South America

© UCLES 2010

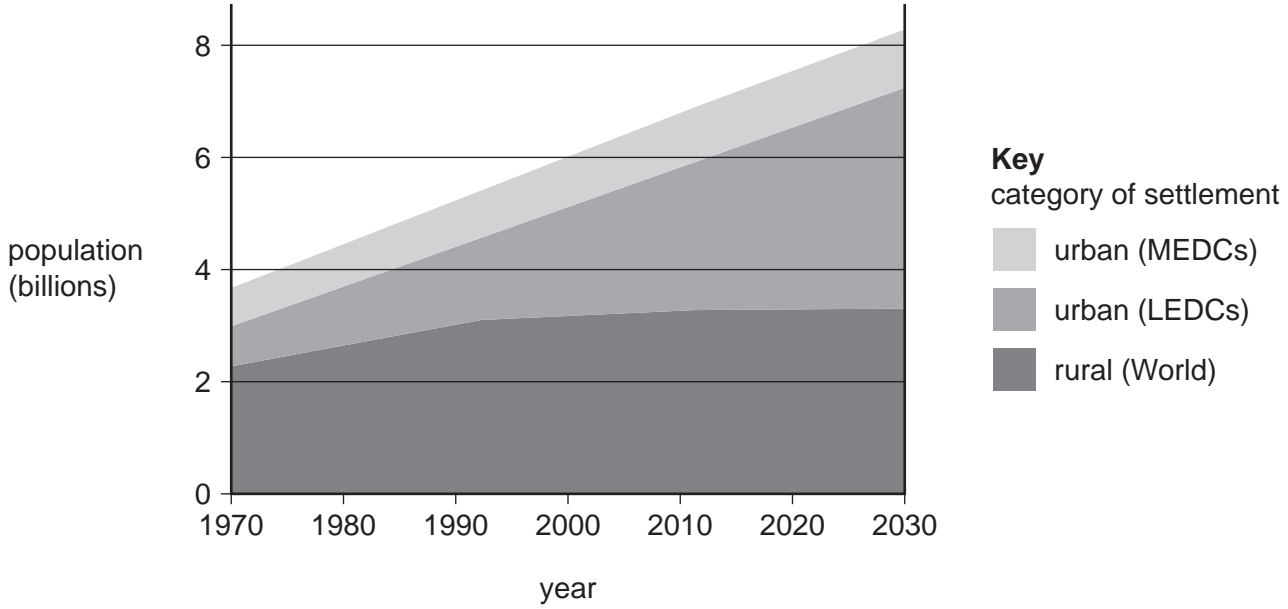

Fig. 6 for Question 6

World population growth, 1970–2030

Permission to reproduce items where third-party owned material protected by copyright is included has been sought and cleared where possible. Every reasonable effort has been made by the publisher (UCLES) to trace copyright holders, but if any items requiring clearance have unwittingly been included, the publisher will be pleased to make amends at the earliest possible opportunity.

University of Cambridge International Examinations is part of the Cambridge Assessment Group. Cambridge Assessment is the brand name of University of Cambridge Local Examinations Syndicate (UCLES), which is itself a department of the University of Cambridge.

© UCLES 2010