www.XtremePapers.com

UNIVERSITY OF CAMBRIDGE INTERNATIONAL EXAMINATIONS
General Certificate of Education Advanced Subsidiary Level and Advanced Level

GEOGRAPHY **9696/21**

Paper 2 Advanced Physical Options **May/June 2010**

INSERT

1 hour 30 minutes

READ THESE INSTRUCTIONS FIRST

This Insert contains all the Figures referred to in the questions.

This document consists of **4** printed pages.

© UCLES 2010

UNIVERSITY of CAMBRIDGE
International Examinations

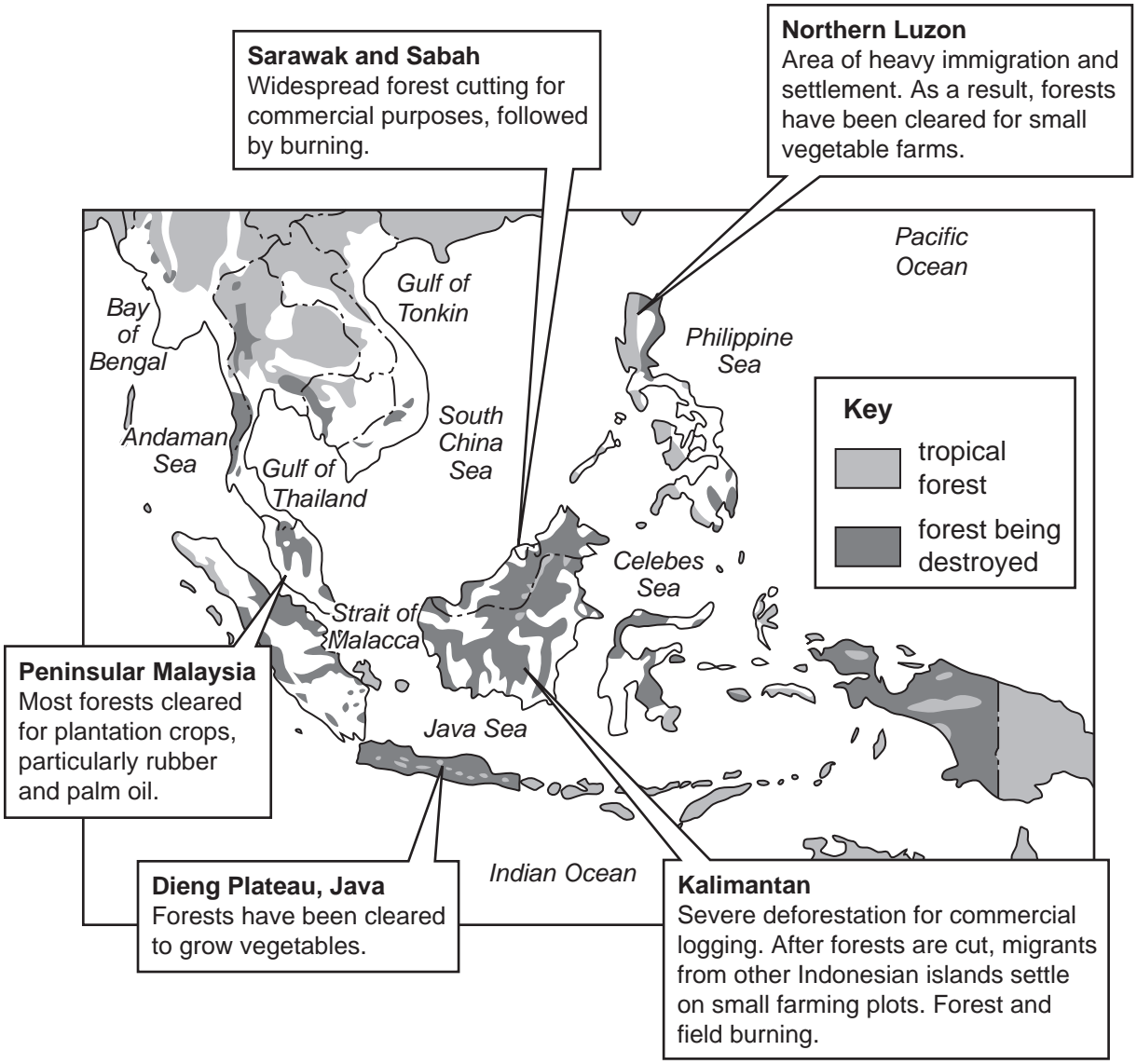

Fig. 1 for Question 2

Human activities in tropical rainforests in South-east Asia

© UCLES 2010

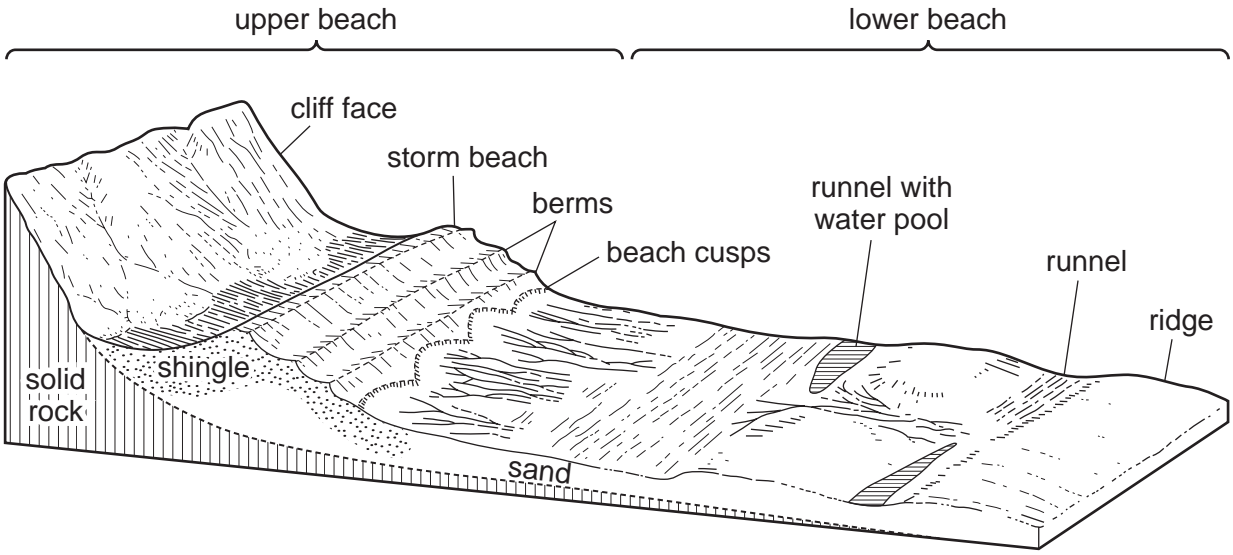

Fig. 2 for Question 4

Features of a sand and shingle beach

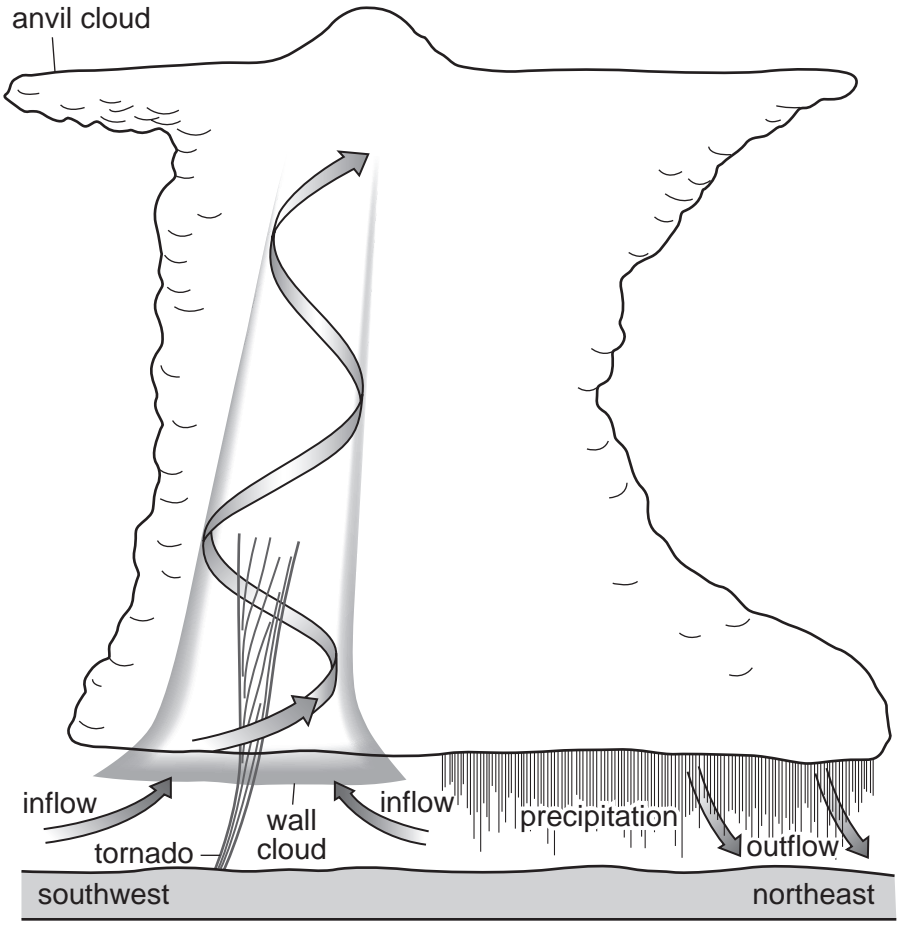

Fig. 3 for Question 6

Development of a tornado

Fig. 4 for Question 8

Some landforms in the southern Sahara

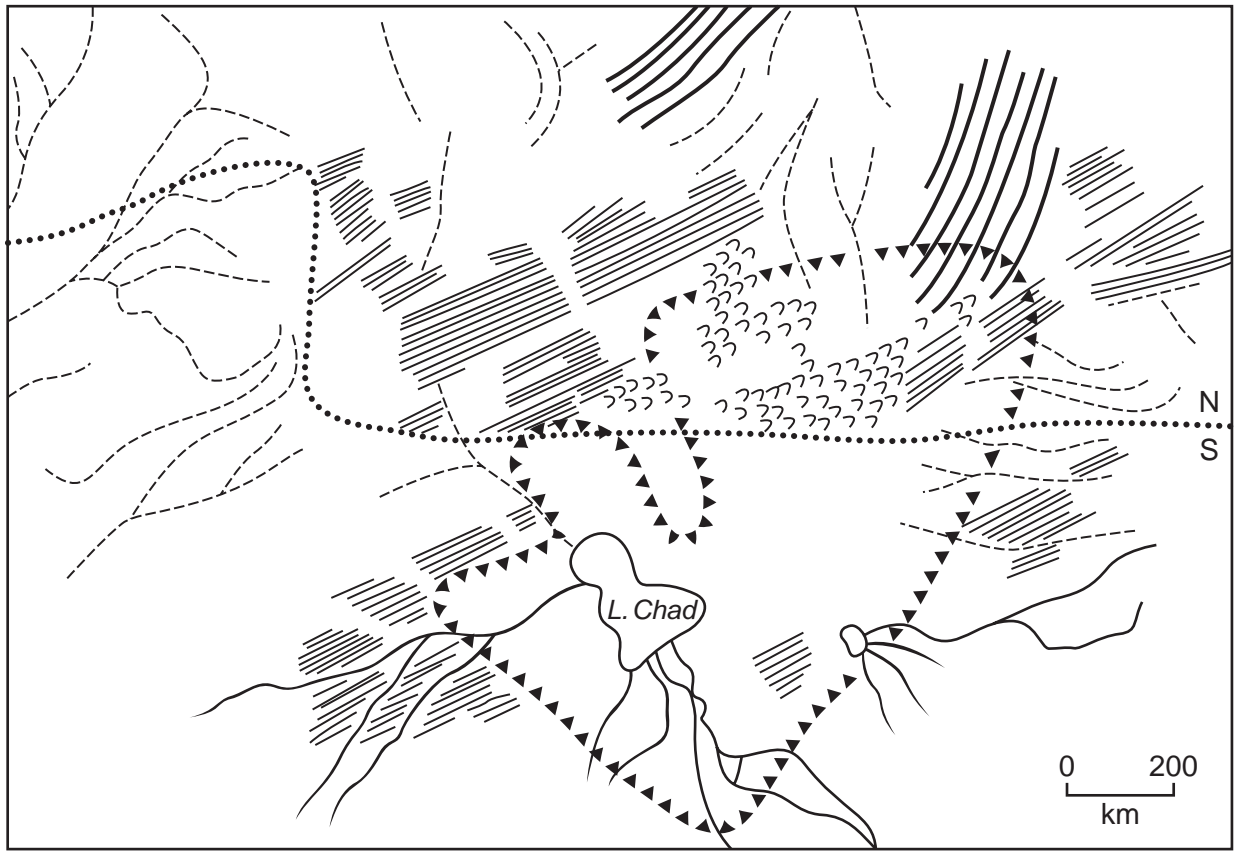

Key

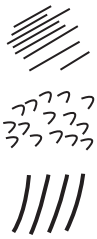
linear dunes

crescentic dunes

yardangs

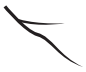
seasonal and permanent rivers

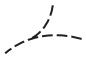
wadis

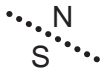

division between present day moving dunes (North) and vegetation covered dunes (South)

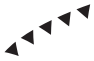
old shoreline of former Lake Chad

Permission to reproduce items where third-party owned material protected by copyright is included has been sought and cleared where possible. Every reasonable effort has been made by the publisher (UCLES) to trace copyright holders, but if any items requiring clearance have unwittingly been included, the publisher will be pleased to make amends at the earliest possible opportunity.

University of Cambridge International Examinations is part of the Cambridge Assessment Group. Cambridge Assessment is the brand name of University of Cambridge Local Examinations Syndicate (UCLES), which is itself a department of the University of Cambridge.

© UCLES 2010