www.XtremePapers.com

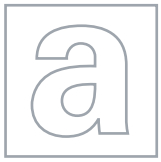

UNIVERSITY OF CAMBRIDGE INTERNATIONAL EXAMINATIONS
General Certificate of Education Advanced Subsidiary Level and Advanced Level

GEOGRAPHY **9696/31**

Paper 3 Advanced Human Options **May/June 2012**

INSERT

1 hour 30 minutes

READ THESE INSTRUCTIONS FIRST

This Insert contains all the Figures and the Photograph referred to in the questions.

This document consists of **4** printed pages.

IB12 06_9696_31_INSERT/2RP
© UCLES 2012

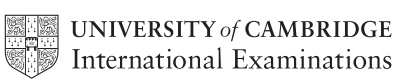

UNIVERSITY of CAMBRIDGE
International Examinations

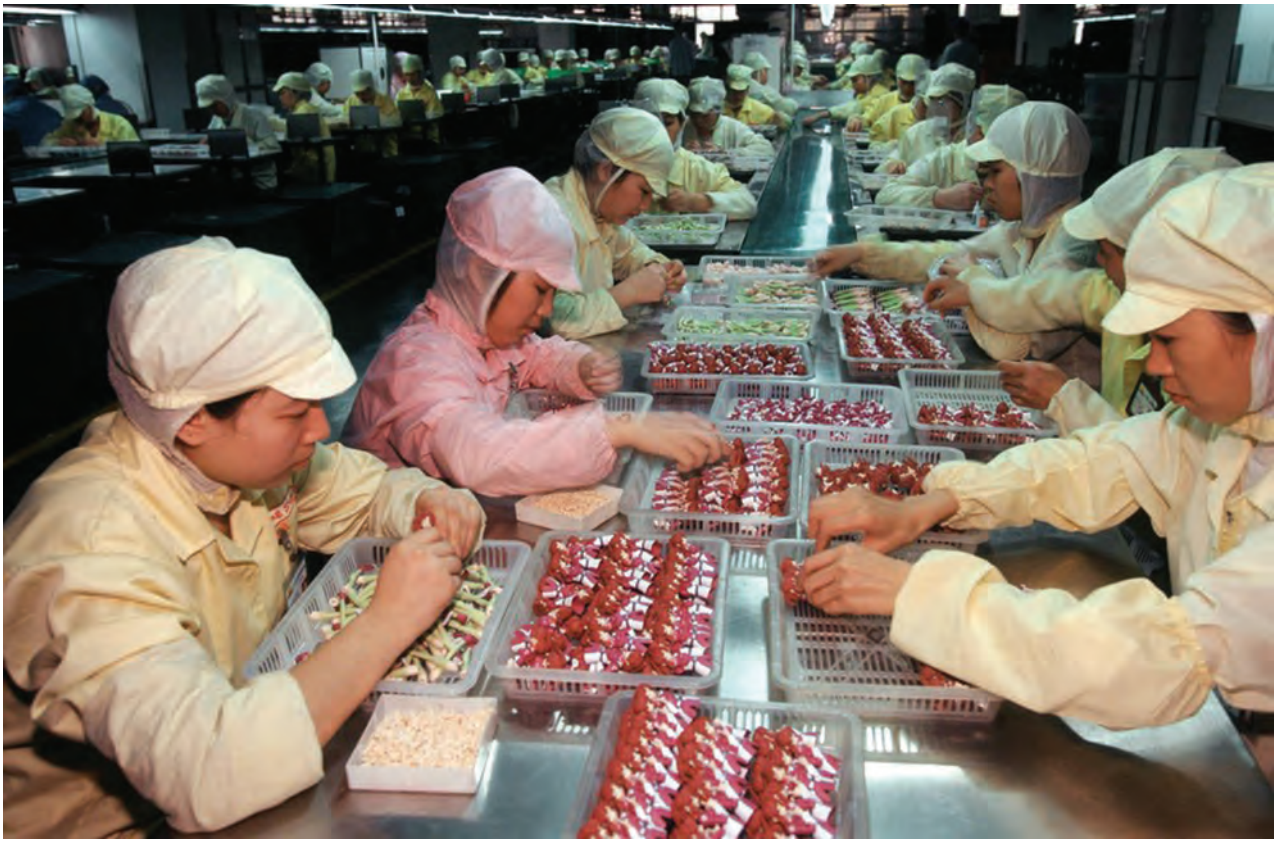

Photograph A for Question 2

Manufacturing production in a toy factory in Asia, 2004

© UCLES 2012

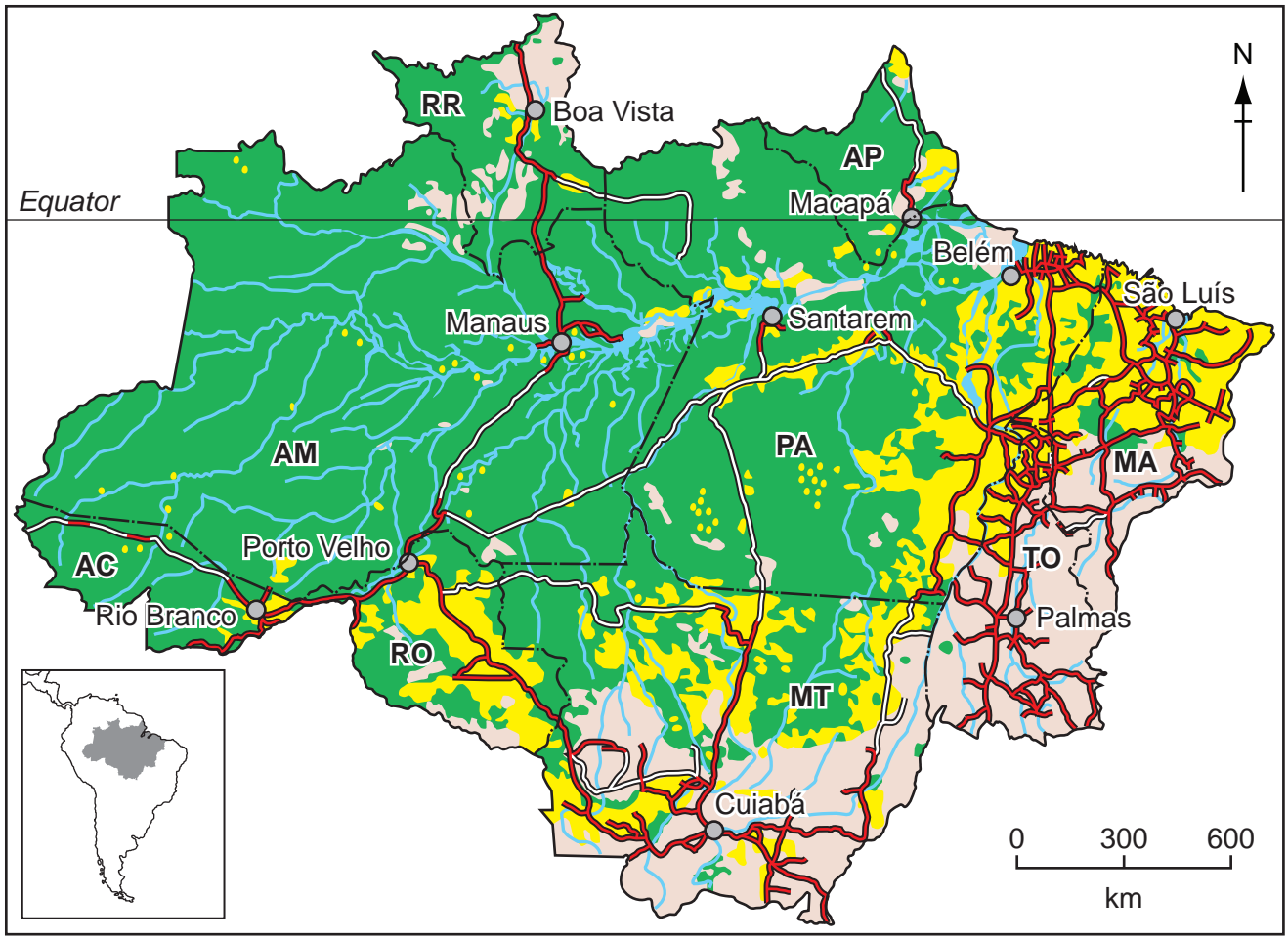

Fig. 1 for Question 4

Deforestation of the Amazon forest, Brazil, 2007

Key

- deforested by 2007
- forest
- non forest
- water
- urban areas
- paved roads
- unpaved roads
- state boundary

States

AC	Acre
AM	Amazonas
AP	Amapá
MA	Maranhão
MT	Mato Grosso
PA	Pará
RO	Rondônia
RR	Roraima
TO	Tocantins

© UCLES 2012

Fig. 2 for Question 6

Life cycle model of the development of resorts and tourist destinations

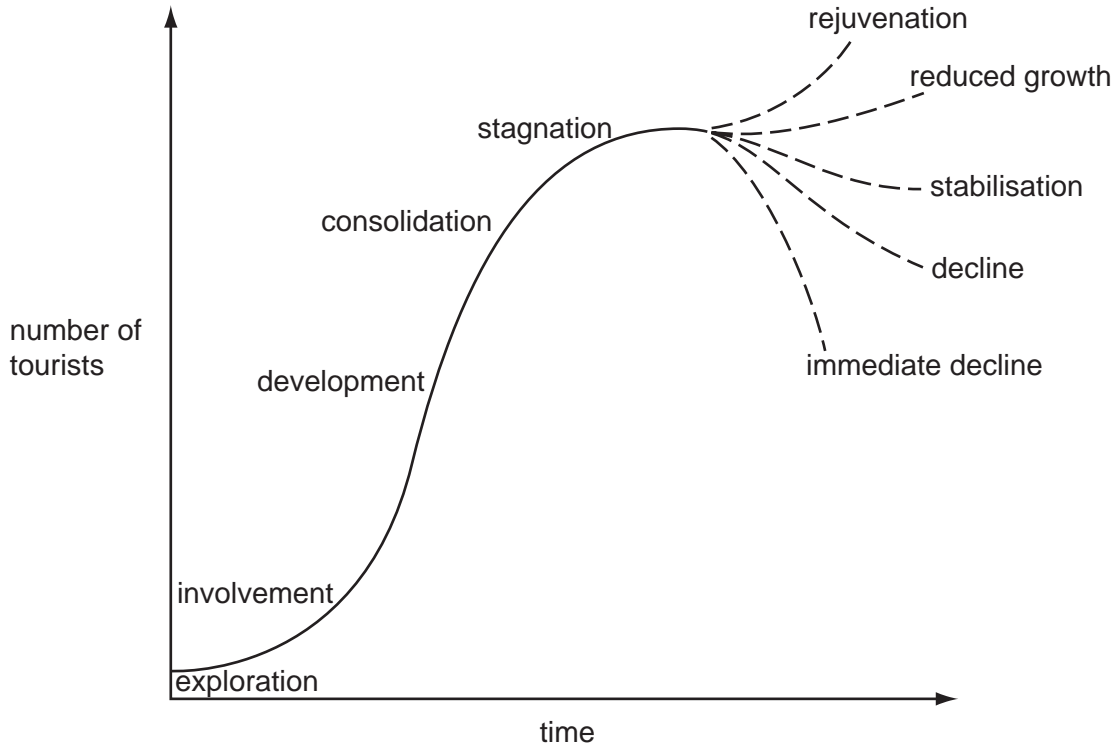

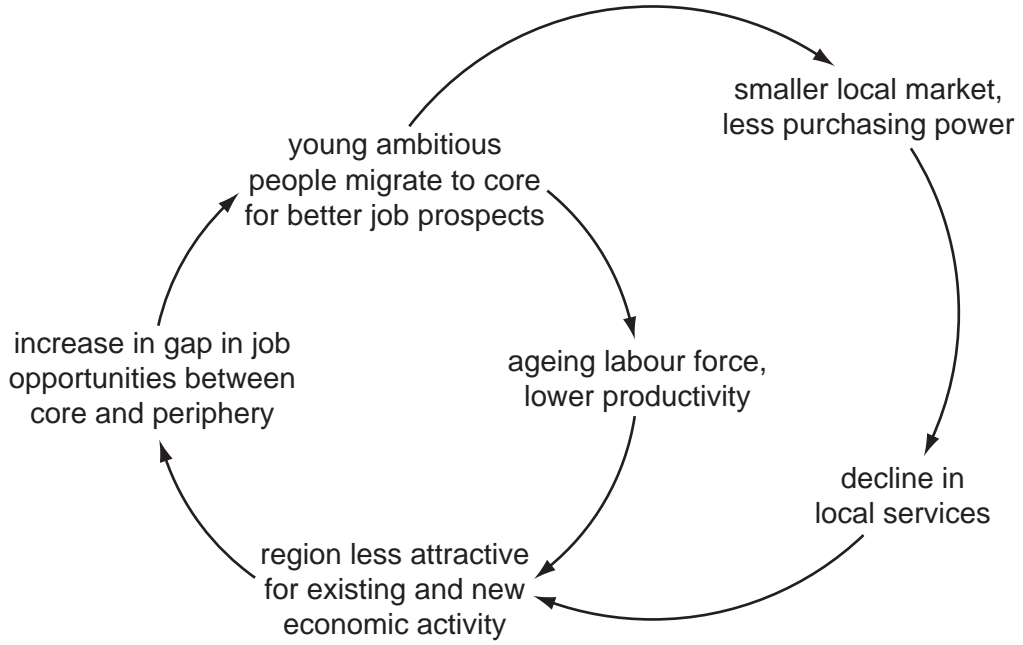

Fig. 3 for Question 8

Downward spiral in a peripheral region resulting from labour outmigration

Permission to reproduce items where third-party owned material protected by copyright is included has been sought and cleared where possible. Every reasonable effort has been made by the publisher (UCLES) to trace copyright holders, but if any items requiring clearance have unwittingly been included, the publisher will be pleased to make amends at the earliest possible opportunity.

University of Cambridge International Examinations is part of the Cambridge Assessment Group. Cambridge Assessment is the brand name of University of Cambridge Local Examinations Syndicate (UCLES), which is itself a department of the University of Cambridge.

© UCLES 2012