www.XtremePapers.com

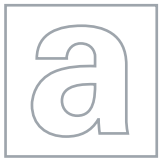

UNIVERSITY OF CAMBRIDGE INTERNATIONAL EXAMINATIONS
General Certificate of Education Advanced Subsidiary Level and Advanced Level

**GEOGRAPHY** **9696/33**

Paper 3 Advanced Human Options **May/June 2012**

INSERT

**1 hour 30 minutes**

**READ THESE INSTRUCTIONS FIRST**

This Insert contains all the Figures and the Photograph referred to in the questions.

This document consists of **4** printed pages.

IB12 06_9696_33_INSERT/FP
© UCLES 2012

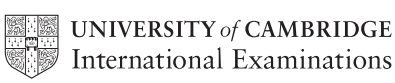

UNIVERSITY of CAMBRIDGE
International Examinations

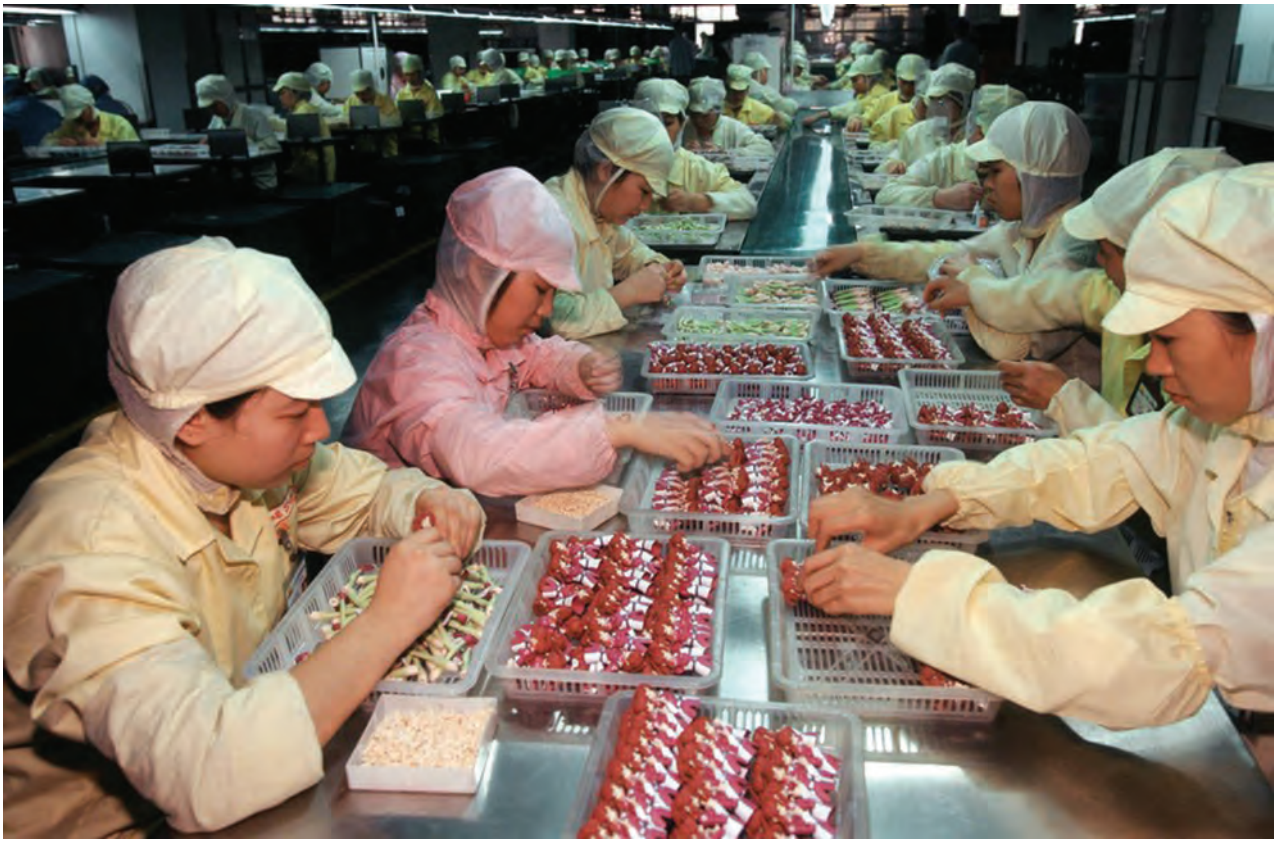

**Fig. 1 for Question 4**

**Deforestation of the Amazon forest, Brazil, 2007**

**Photograph A for Question 2**

**Manufacturing production in a toy factory in Asia, 2004**

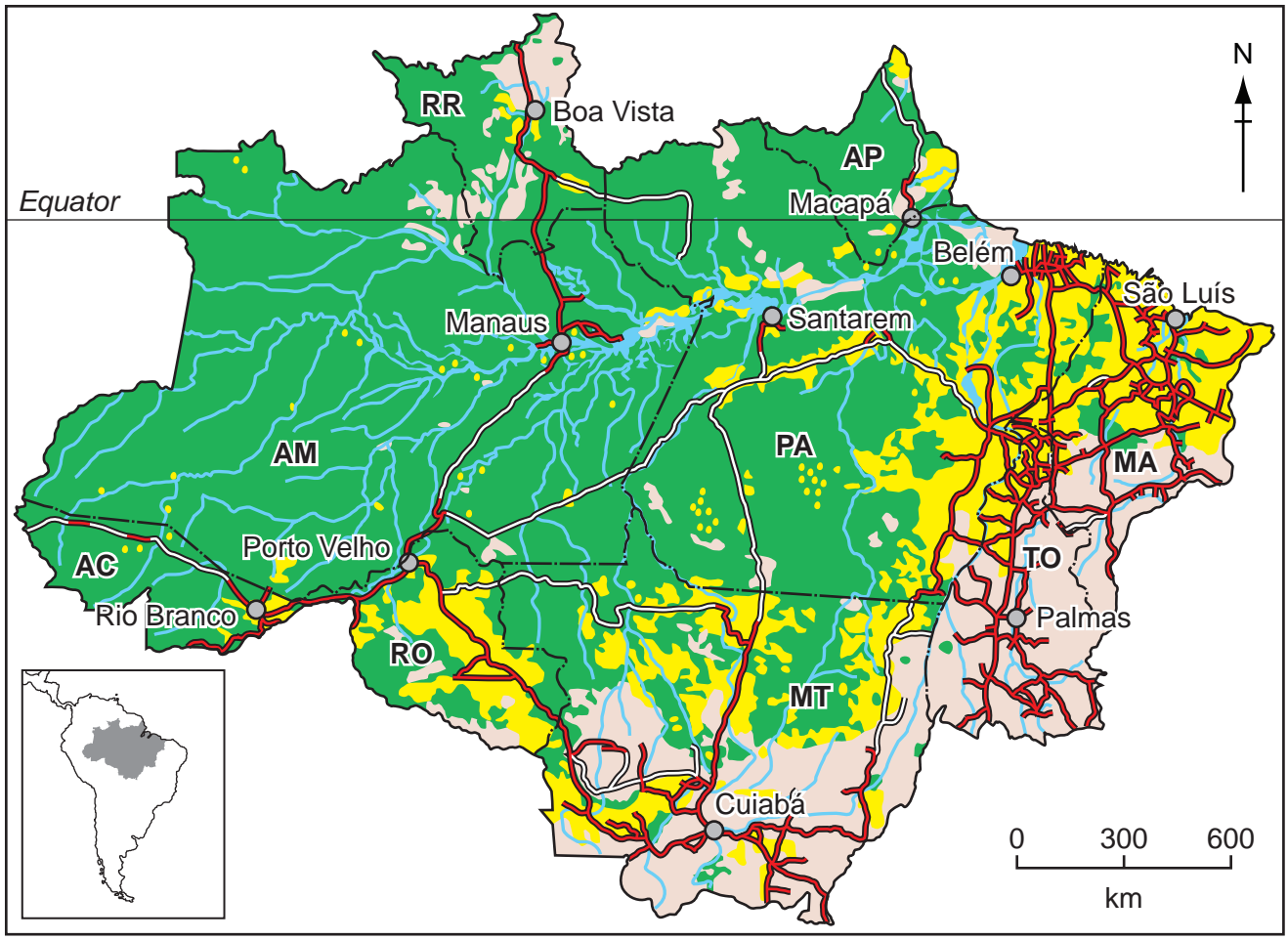


**Key**

- deforested by 2007
- forest
- non forest
- water
- urban areas
- paved roads
- unpaved roads
- state boundary

**States**

| | |
|---|---|
| **AC** | Acre |
| **AM** | Amazonas |
| **AP** | Amapá |
| **MA** | Maranhão |
| **MT** | Mato Grosso |
| **PA** | Pará |
| **RO** | Rondônia |
| **RR** | Roraima |
| **TO** | Tocantins |

© UCLES 2012

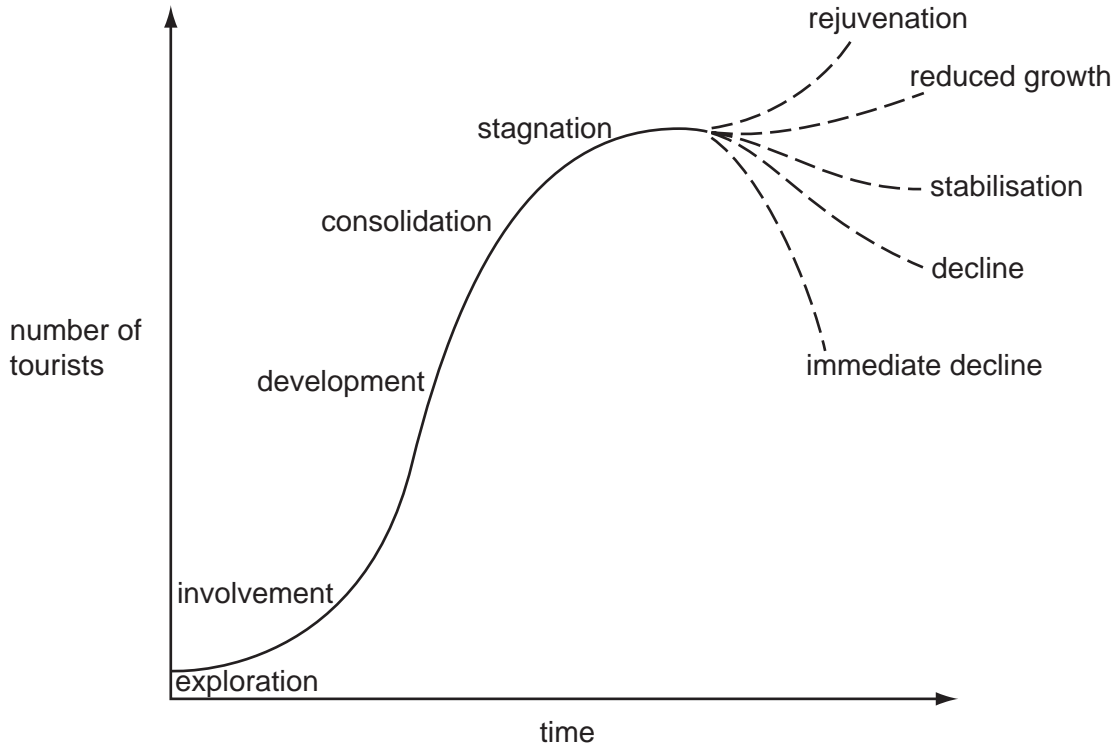

**Fig. 2 for Question 6**

**Life cycle model of the development of resorts and tourist destinations**

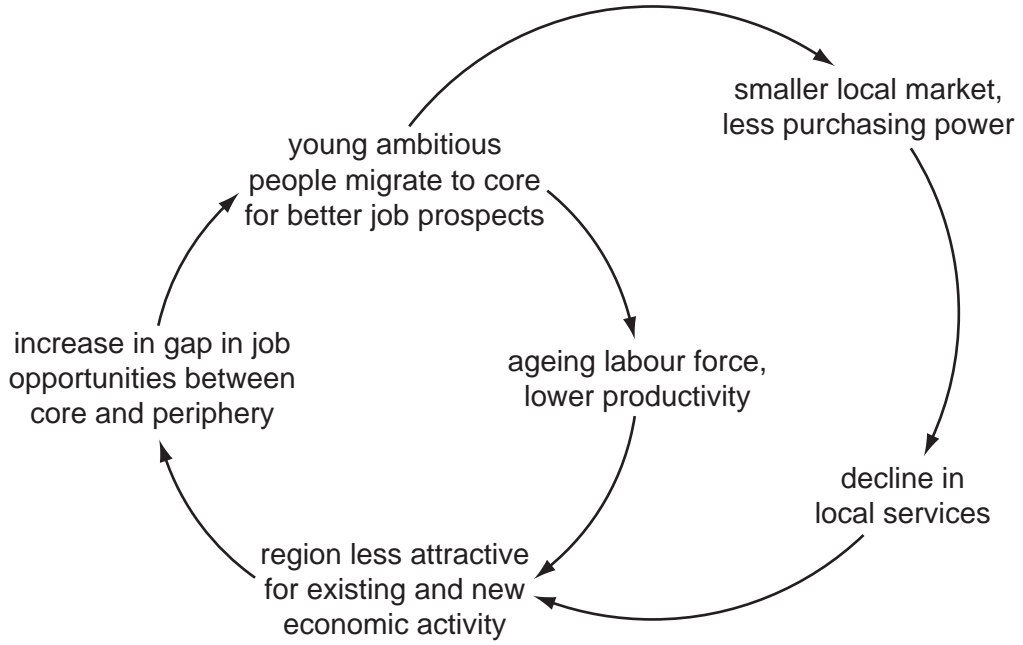

**Fig. 3 for Question 8**

**Downward spiral in a peripheral region resulting from labour outmigration**

Permission to reproduce items where third-party owned material protected by copyright is included has been sought and cleared where possible. Every reasonable effort has been made by the publisher (UCLES) to trace copyright holders, but if any items requiring clearance have unwittingly been included, the publisher will be pleased to make amends at the earliest possible opportunity.

University of Cambridge International Examinations is part of the Cambridge Assessment Group. Cambridge Assessment is the brand name of University of Cambridge Local Examinations Syndicate (UCLES), which is itself a department of the University of Cambridge.

© UCLES 2012