www.XtremePapers.com

CAMBRIDGE INTERNATIONAL EXAMINATIONS
General Certificate of Education
Advanced Subsidiary Level and Advanced Level

GEOGRAPHY **9696/01**

Paper 1 Core Geography

October/November 2003

3 hours

INSERT

READ THESE INSTRUCTIONS FIRST

This insert contains all the Figures referred to in the questions.

This document consists of **5** printed pages and **3** blank pages.

MML 3337 5/02 S40503/3
© CIE 2003

UNIVERSITY *of* CAMBRIDGE
Local Examinations Syndicate

[Turn over

Fig. 1 for Question 1

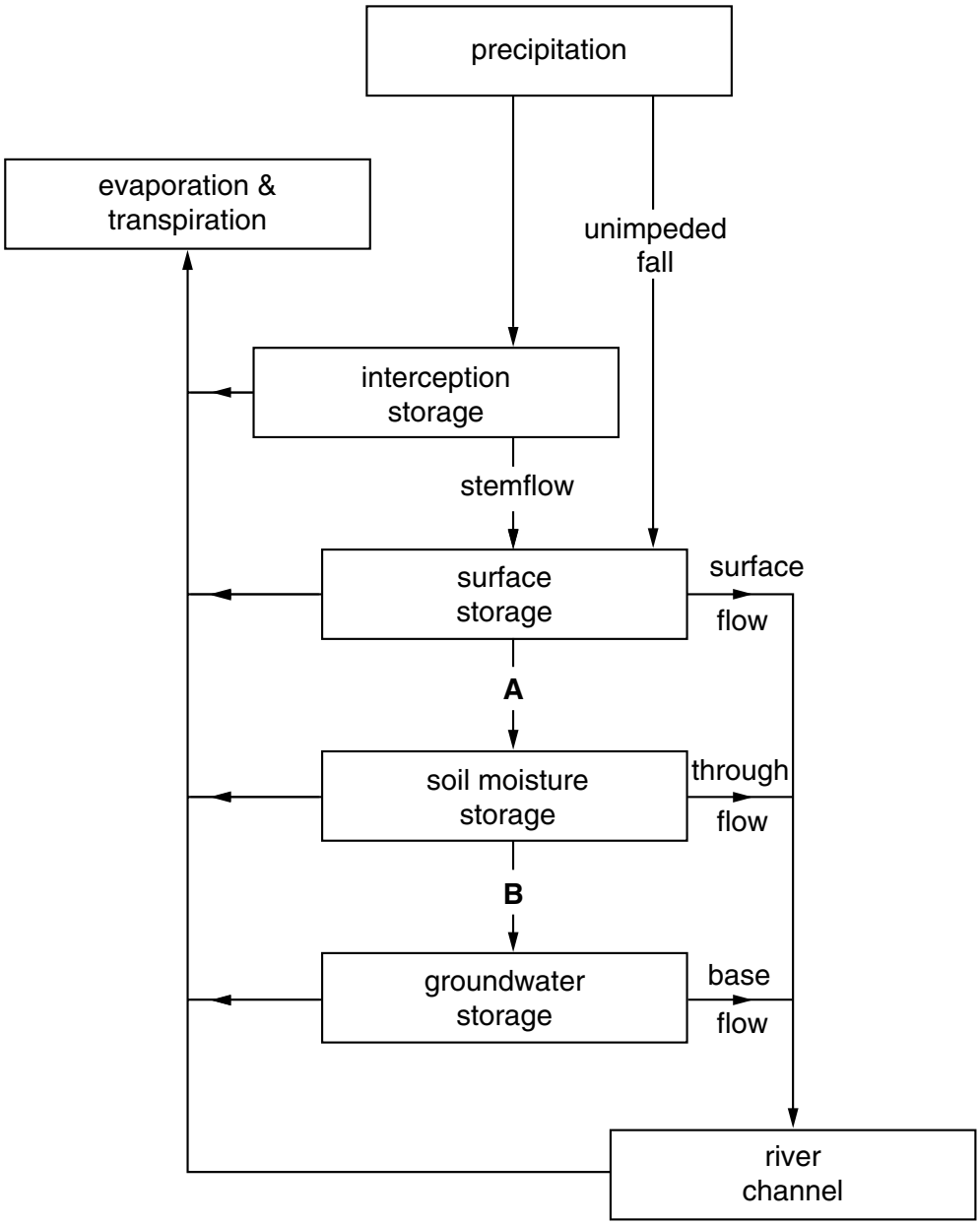

Fig. 2 for Question 2

A

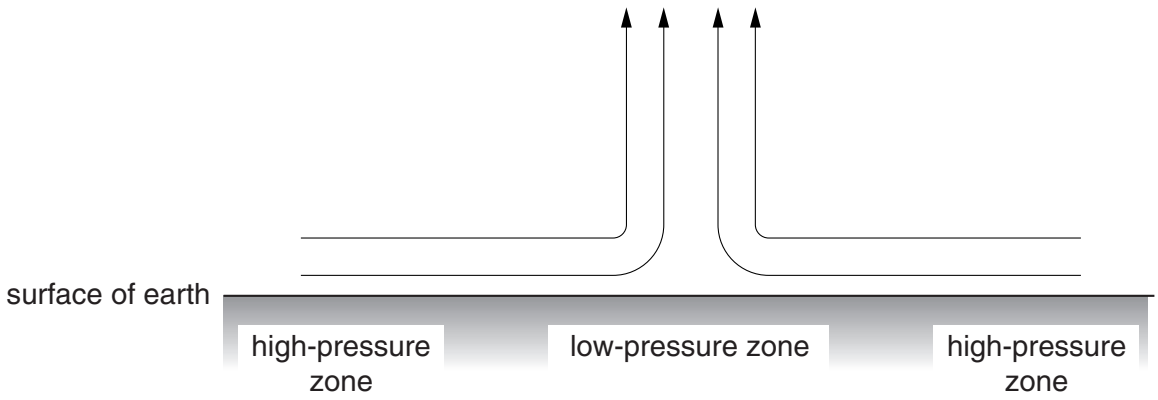

B

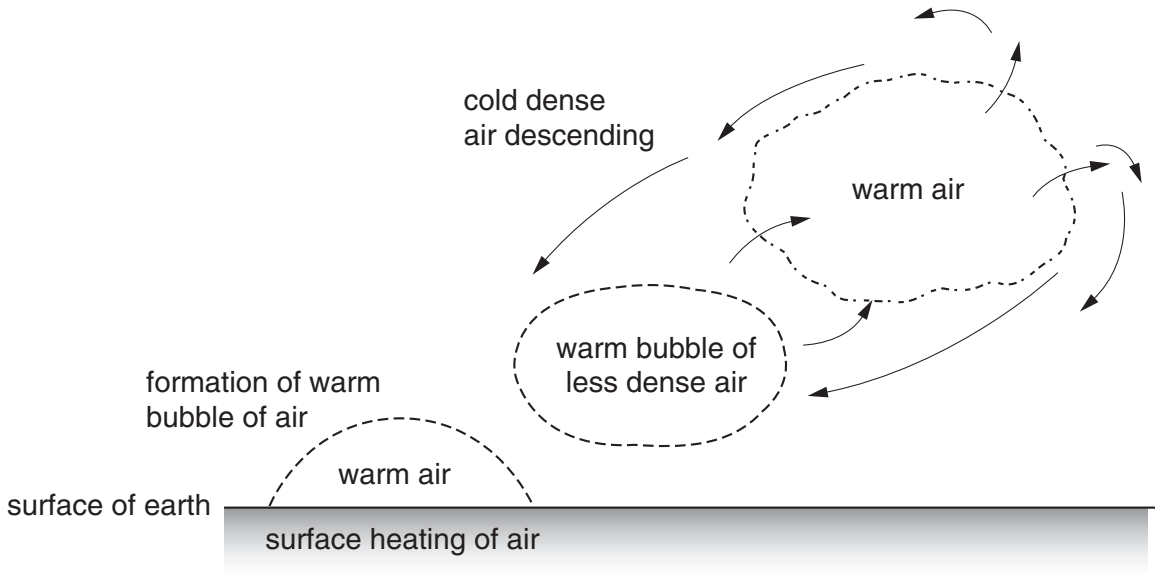

Fig. 3 for Question 3

X

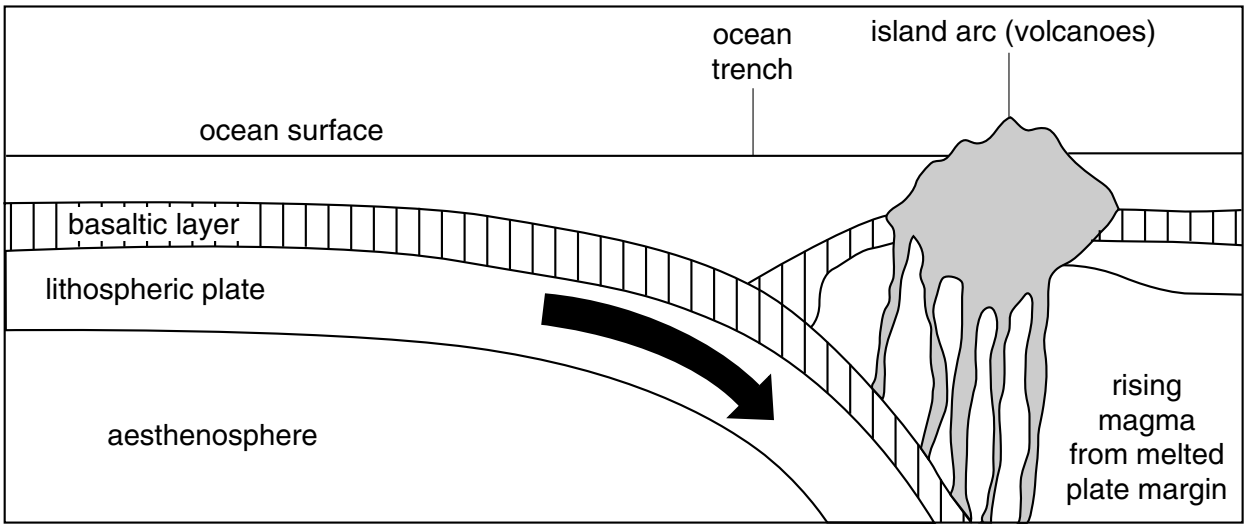

Y

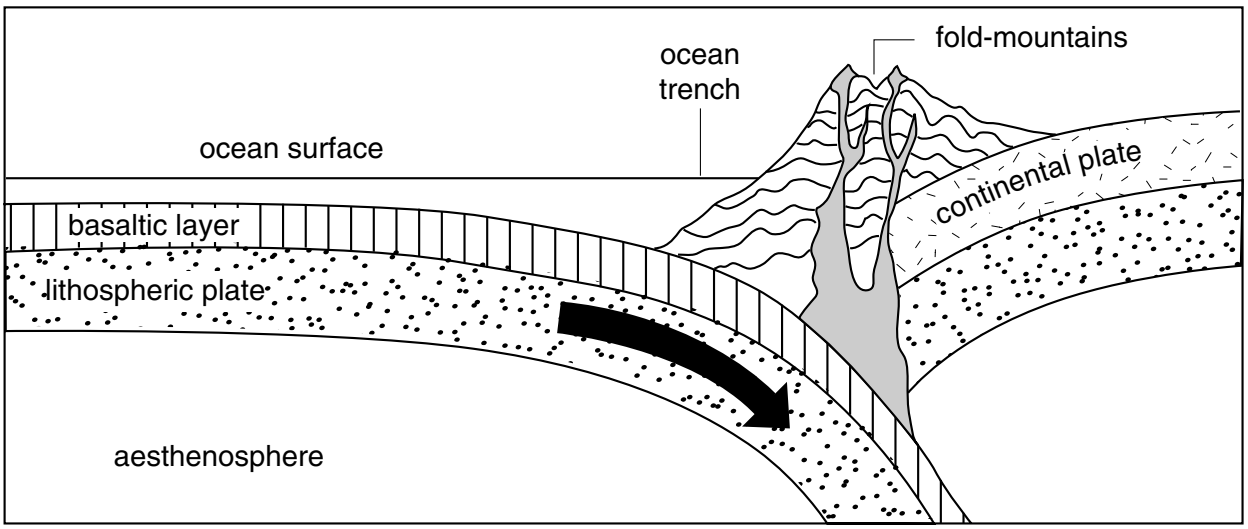

Fig. 4 for Question 4

Infant mortality rates, 2000

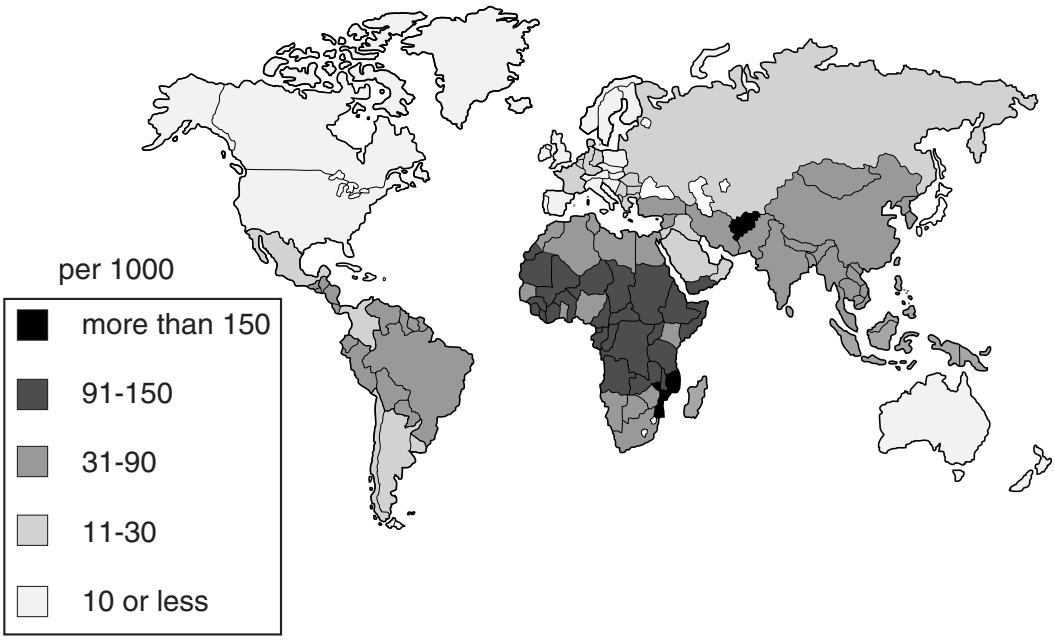

Fig. 5 for Question 5

A model of the movements of the poor in Alexandria, Egypt

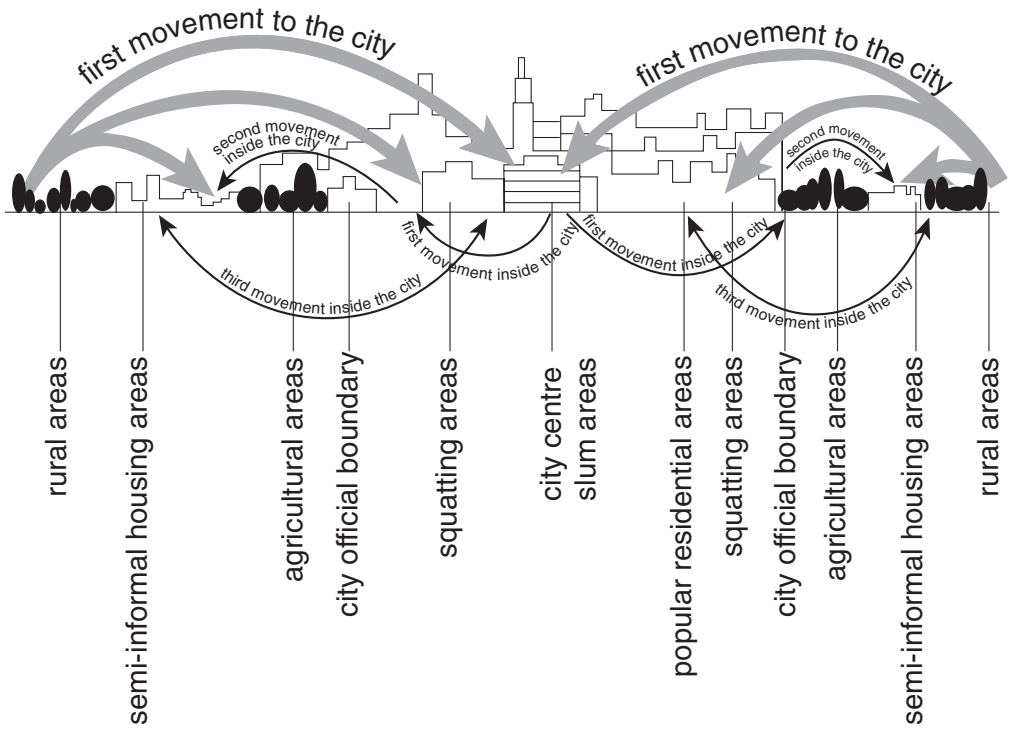

BLANK PAGE

BLANK PAGE

BLANK PAGE

Copyright Acknowledgements:

Figure 4 Clive Hart. *Geography for AS*. Reproduced by permission of Cambridge University Press ©.
Figure 5 Robert Potter. *Georgraphies of Development*. Published by Pearson Education.

Cambridge International Examinations has made every effort to trace copyright holders, but if we have inadvertently overlooked any we will be pleased to make the necessary arrangements at the first opportunity.