www.XtremePapers.com

CAMBRIDGE INTERNATIONAL EXAMINATIONS
General Certificate of Education Advanced Level

GEOGRAPHY **9696/02, 9696/03**

Papers 2 and 3 Advanced Geography Options

October/November 2003

3 hours

INSERT

READ THESE INSTRUCTIONS FIRST

This Insert contains the Figures referred to in the questions.

This document consists of **7** printed pages and **1** blank page.

MML 3337 5/02 S40696/2
© CIE 2003

UNIVERSITY *of* CAMBRIDGE
Local Examinations Syndicate

Figures 1, 2, 3 and 4 are for use with Paper 2, Advanced Physical Options.

Fig. 1 for Question 2

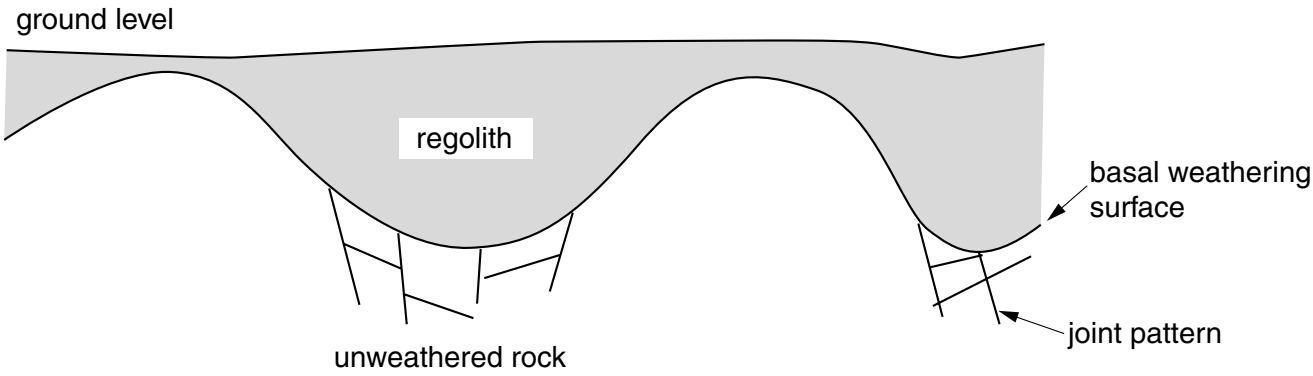

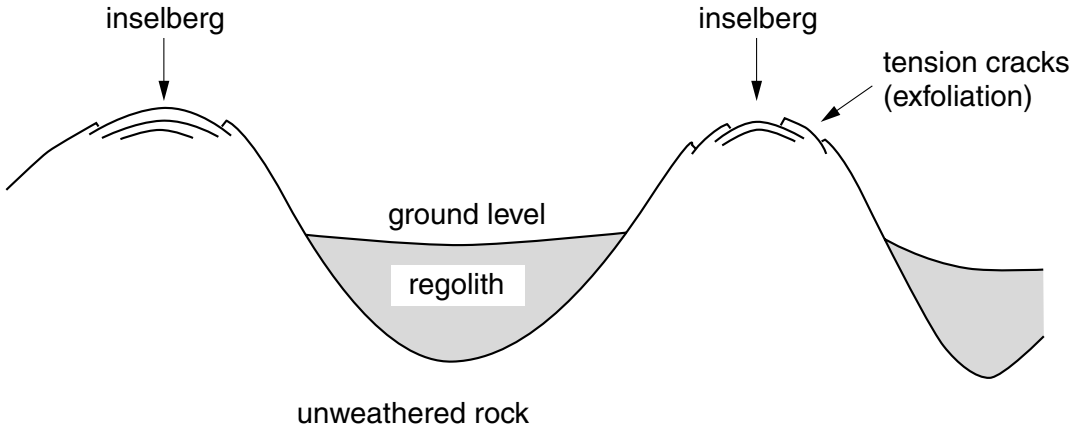

Fig. 2 for Question 4

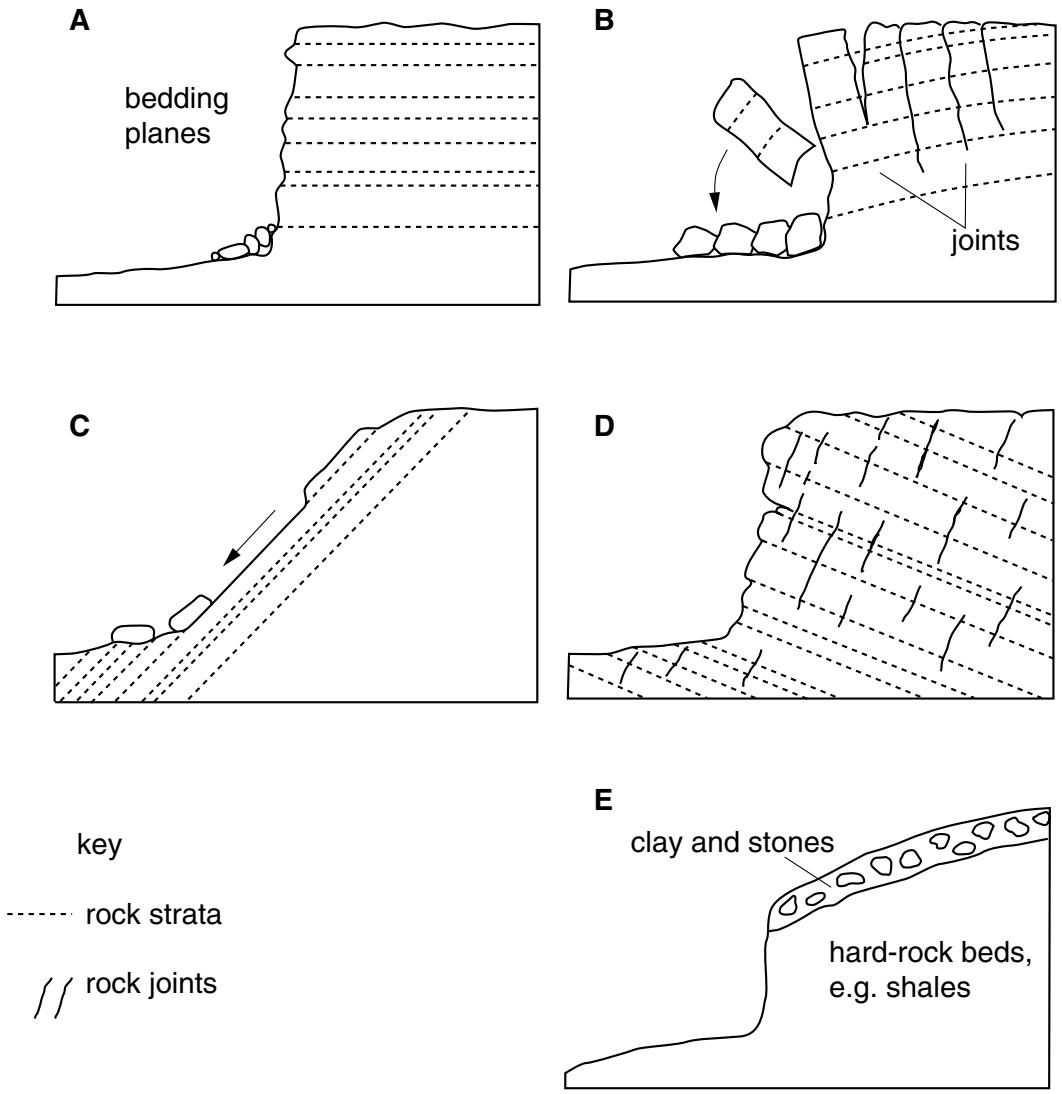

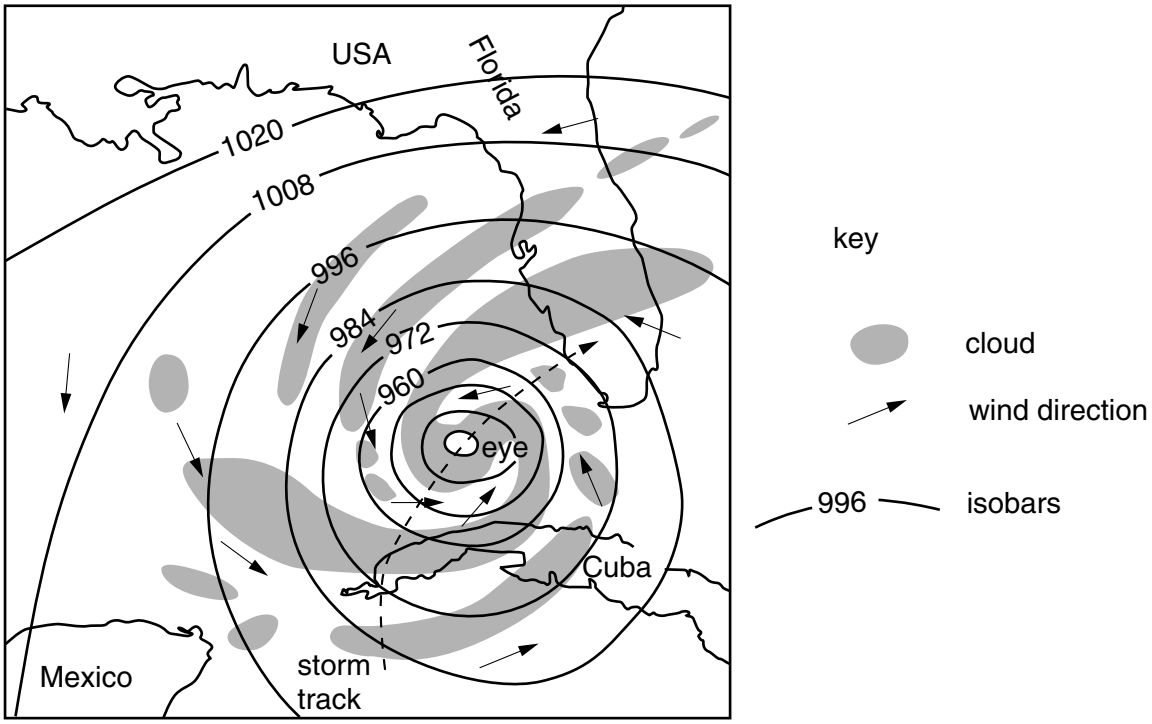

Fig. 3 for Question 6

Fig. 4 for Question 8

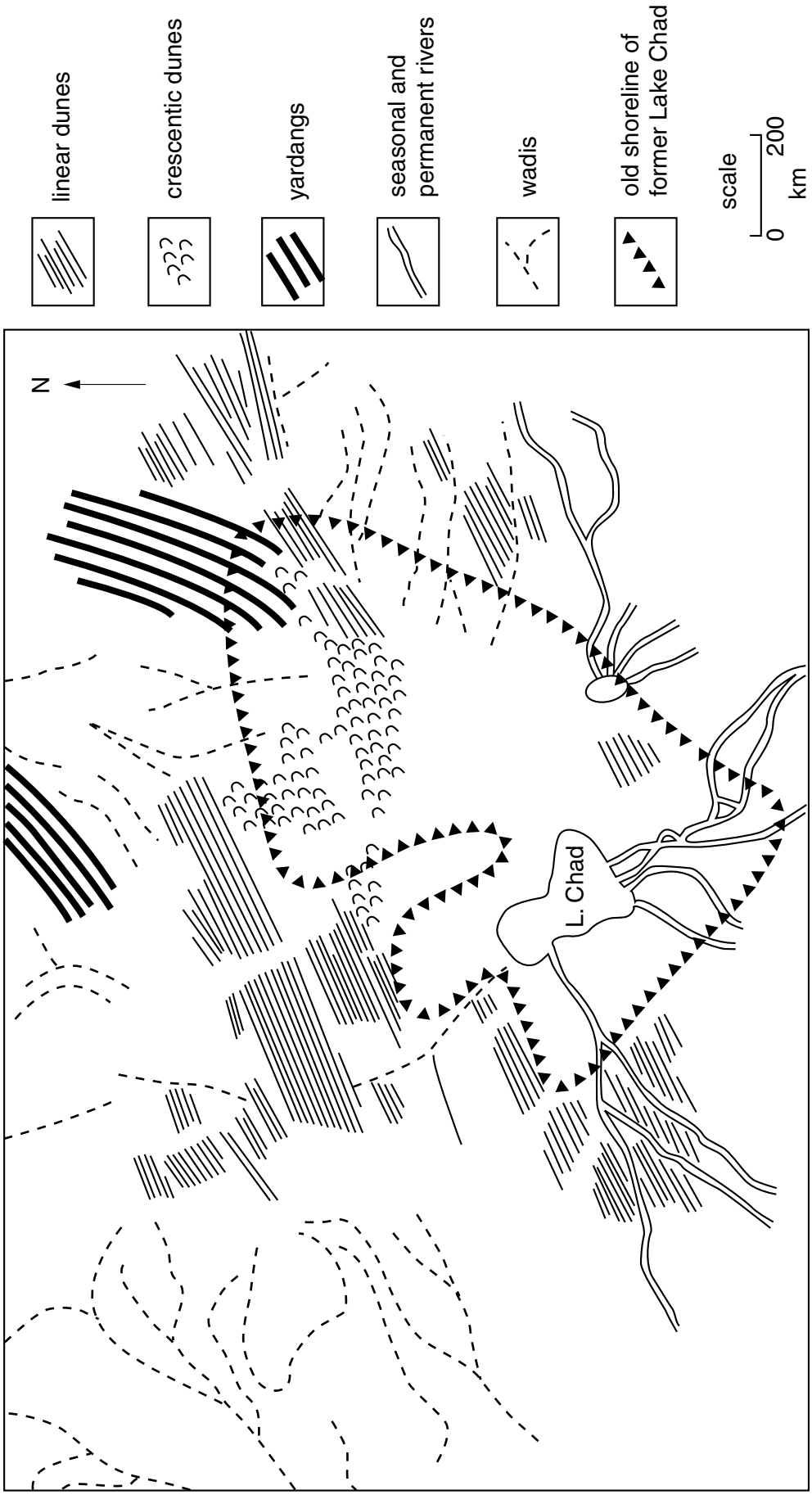

Figures 5, 6 and 7 are for use with Paper 3, Advanced Human Options.

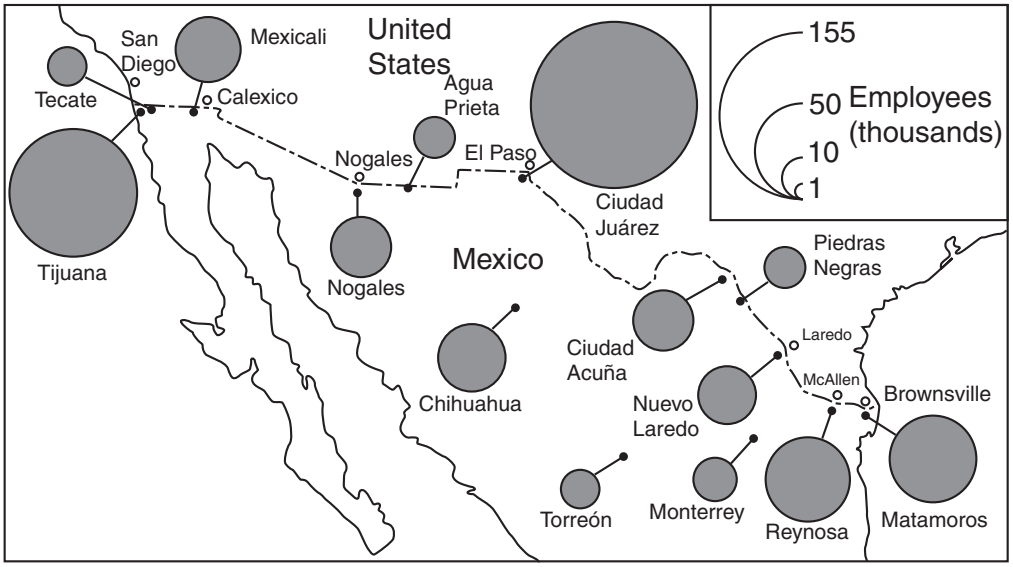

Fig. 5 for Question 10

Employment in the major *maquiladora* centres along the United States/Mexico border, 1996

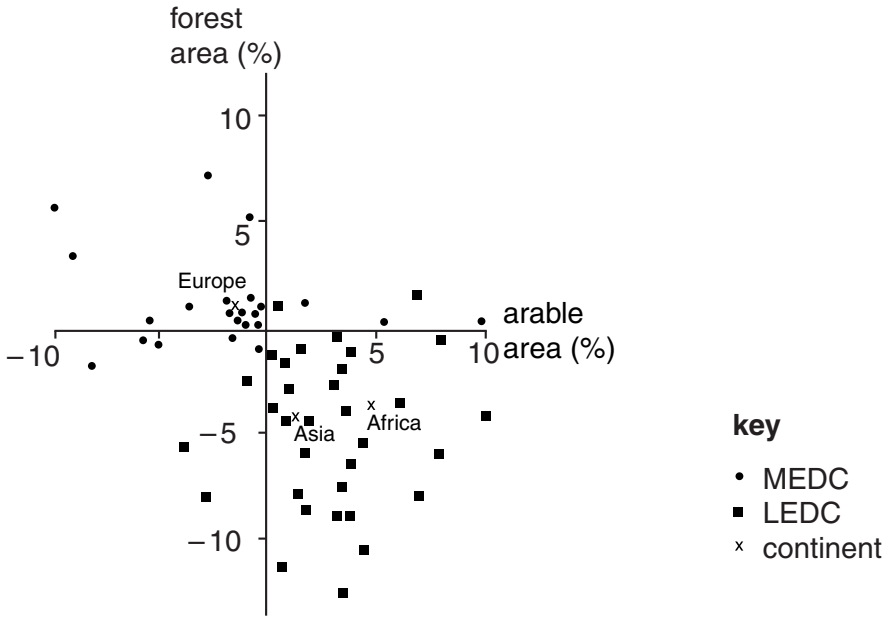

Fig. 6 for Question 12

Rates of change in forest and arable areas for selected countries

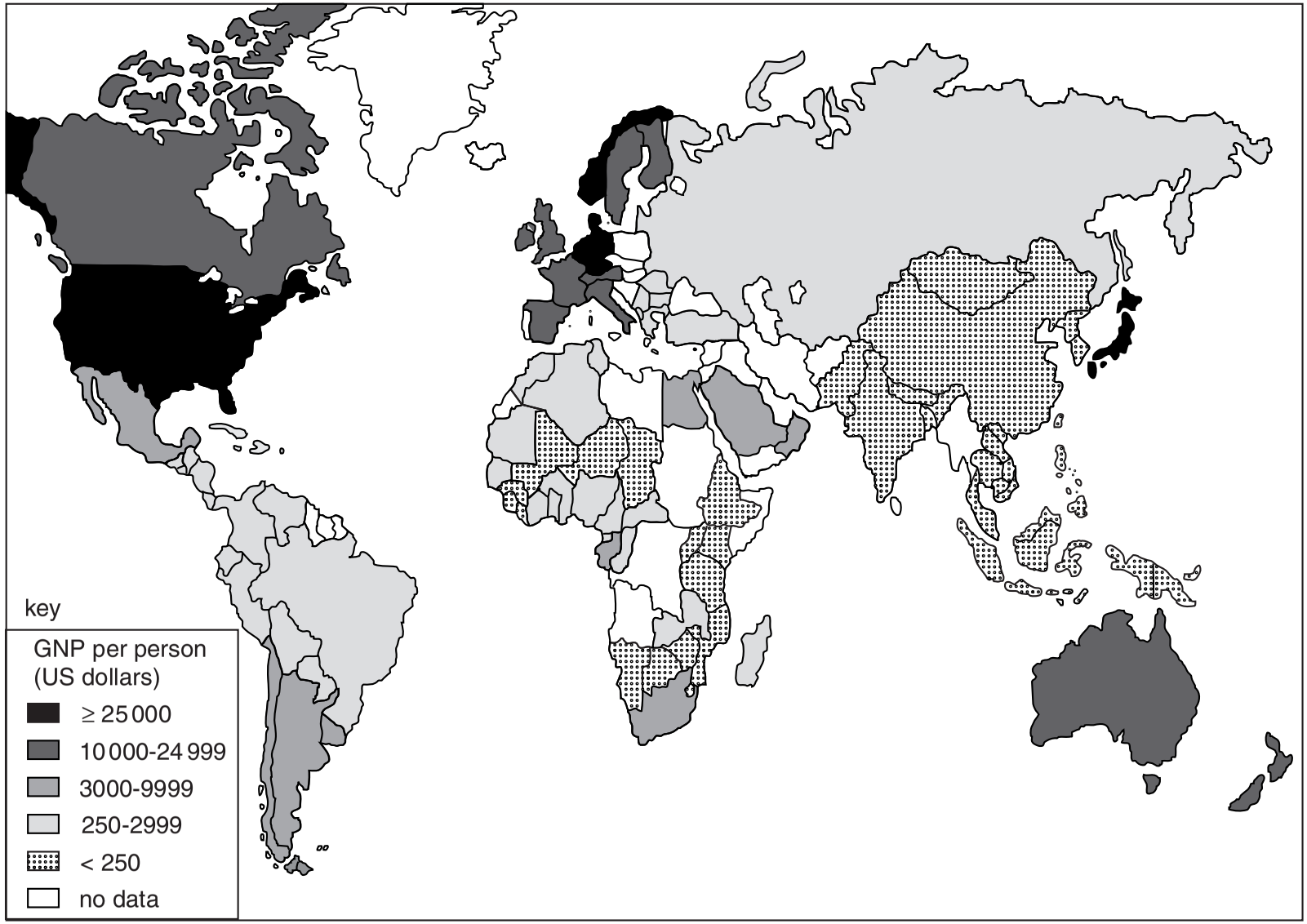

Fig. 7 for Question 15

Variations in GNP (Gross National Product) per person, 1996

9696/02, 9696/03 (Insert) O/N/03

BLANK PAGE

Copyright Acknowledgements:

Figure 5	P DICKEN. *Global Shift*. © Reprinted by permission of Sage Publishing Ltd.
Figure 6	R POTTER ET AL. *Geographies of Development*. Published by Pearson Education.
Figure 7	P DICKEN. *Global Shift*. © Reprinted by permission of Sage Publishing Ltd.

Cambridge International Examinations has made every effort to trace copyright holders, but if we have inadvertently overlooked any we will be pleased to make the necessary arrangements at the first opportunity.