www.XtremePapers.com

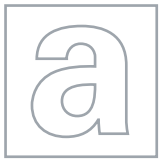

UNIVERSITY OF CAMBRIDGE INTERNATIONAL EXAMINATIONS
General Certificate of Education Advanced Subsidiary Level and Advanced Level

GEOGRAPHY **9696/01**

Paper 1 Core Geography **October/November 2008**

INSERT

3 hours

READ THESE INSTRUCTIONS FIRST

This Insert contains all the Figures and the Table referred to in the questions.

This document consists of **6** printed pages and **2** blank pages.

IB08 11_9696_01_INSERT/3RP
© UCLES 2008

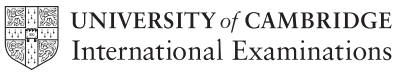

UNIVERSITY of CAMBRIDGE
International Examinations

Fig. 1 for Question 1

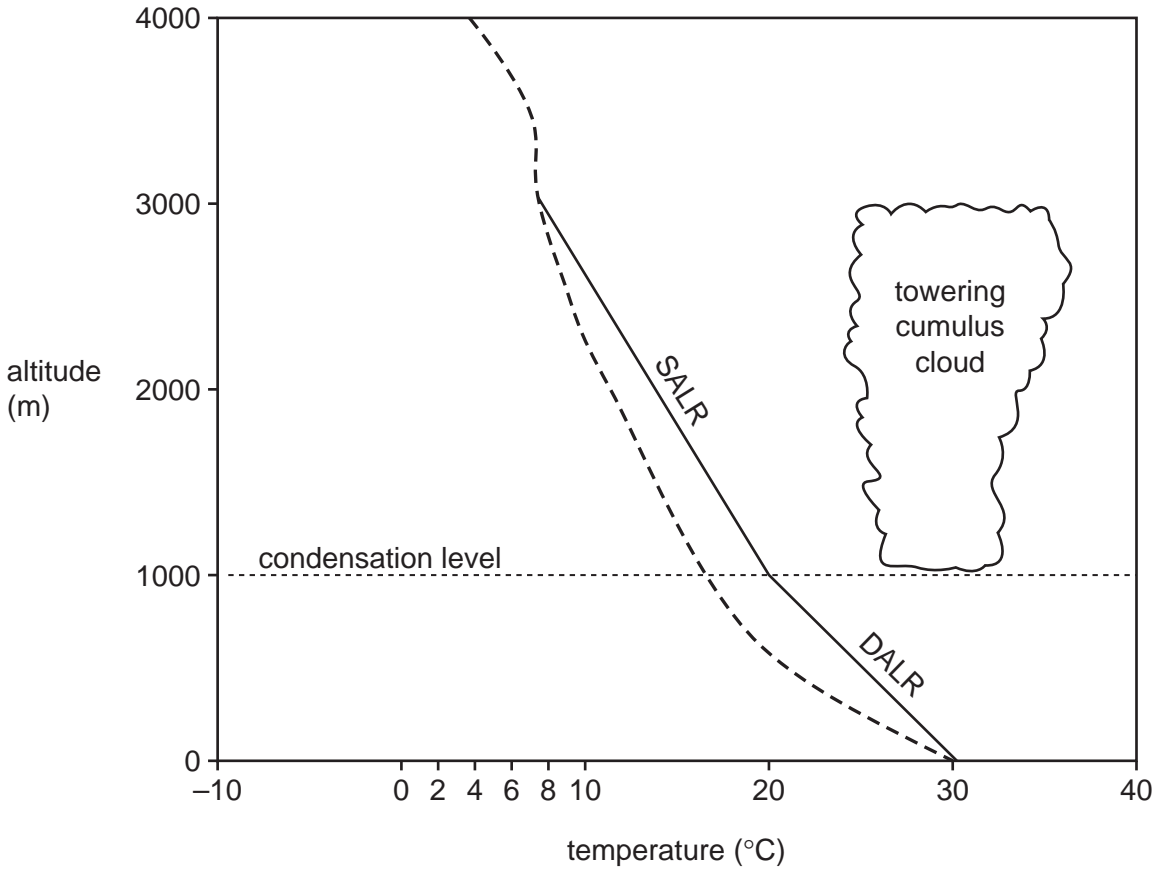

Key

- - - - - environmental lapse rate

——— adiabatic lapse rate

DALR dry adiabatic lapse rate

SALR saturated adiabatic lapse rate

© UCLES 2008

Fig. 2 for Question 2

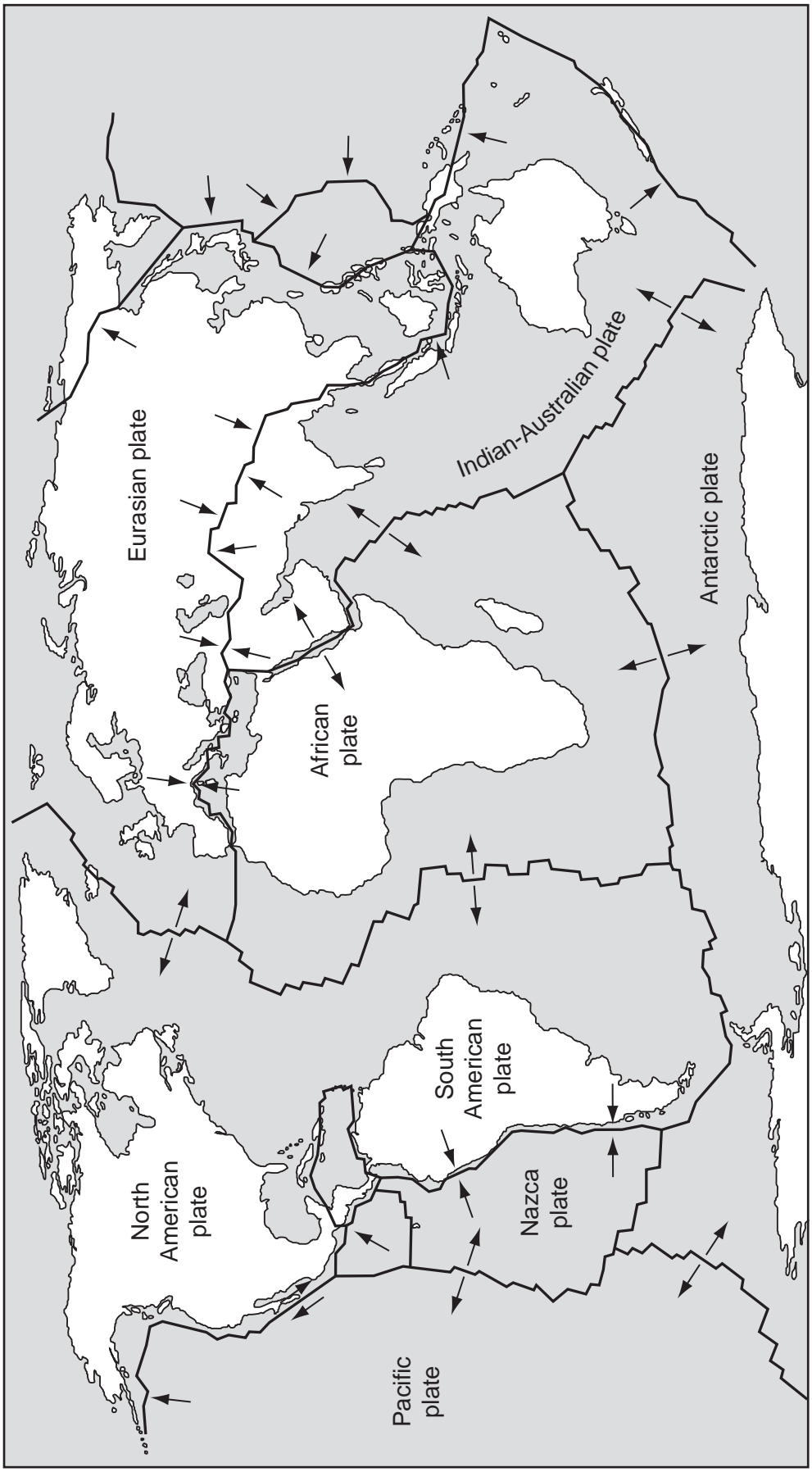

Fig. 3 for Question 3

Total fertility rate by country, 2000

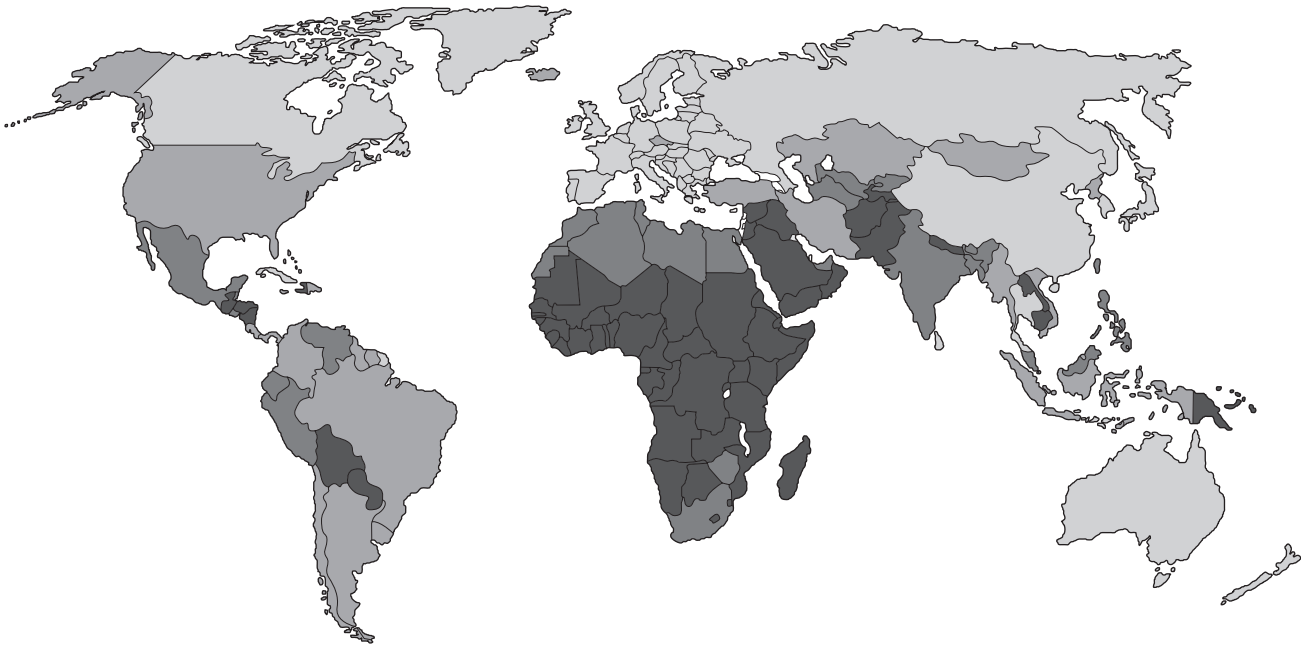

Key

total fertility rate	**long-term impact**
less than 2.3	declining population
2.4–2.9	stable population
3.0–3.9	growing population
4.0 or more	rapidly growing population

© UCLES 2008

Table 1 for Question 4

Survey of the main problem experienced by rural migrant workers in Jinan city, China

main problem	% male	% female
affordability / high costs	34.9	37.1
hard life	26.9	9.6
loneliness	20.8	32.4
housing	6.7	11.4
discrimination	6.5	4.0
unemployment	0.6	1.6
other problems	1.9	2.6
no difficulties	1.7	1.3
total	100.0	100.0

© UCLES 2008

Figs 4A, 4B and 4C for Question 5

Age / sex pyramids for three districts of San Diego, USA

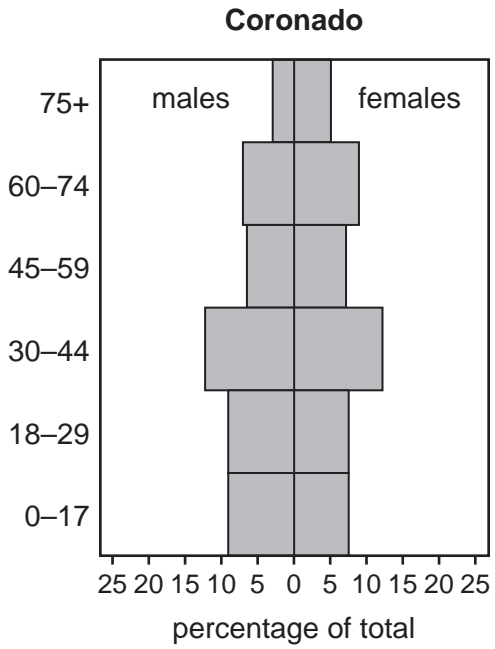

Fig. 4A

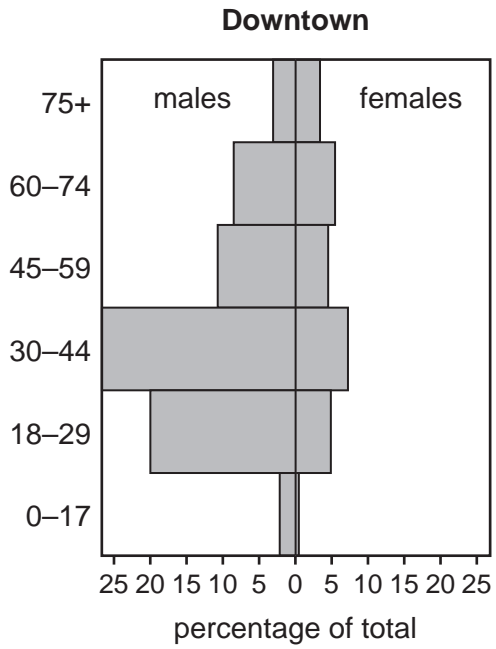

Fig. 4B

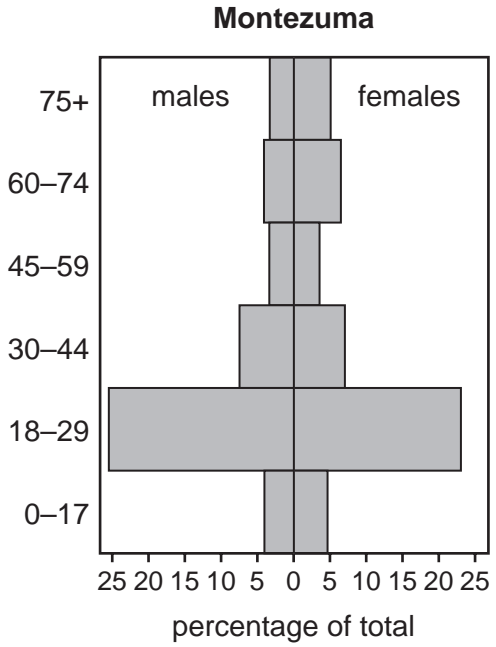

Fig. 4C

© UCLES 2008

BLANK PAGE

BLANK PAGE

Permission to reproduce items where third-party owned material protected by copyright is included has been sought and cleared where possible. Every reasonable effort has been made by the publisher (UCLES) to trace copyright holders, but if any items requiring clearance have unwittingly been included the publisher will be pleased to make amends at the earliest possible opportunity.

University of Cambridge International Examinations is part of the Cambridge Assessment Group. Cambridge Assessment is the brand name of University of Cambridge Local Examinations Syndicate (UCLES), which is itself a department of the University of Cambridge.