www.XtremePapers.com

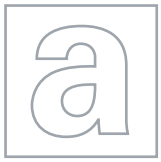

UNIVERSITY OF CAMBRIDGE INTERNATIONAL EXAMINATIONS
General Certificate of Education Advanced Subsidiary Level and Advanced Level

GEOGRAPHY **9696/12**

Paper 1 Core Geography **October/November 2009**

INSERT

3 hours

READ THESE INSTRUCTIONS FIRST

This Insert contains the Table and all the Figures referred to in the questions.

This document consists of **6** printed pages and **2** blank pages.

IB09 11_9696_12_INSERT/2RP
© UCLES 2009

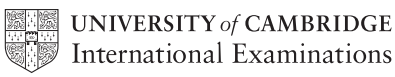

UNIVERSITY of CAMBRIDGE
International Examinations

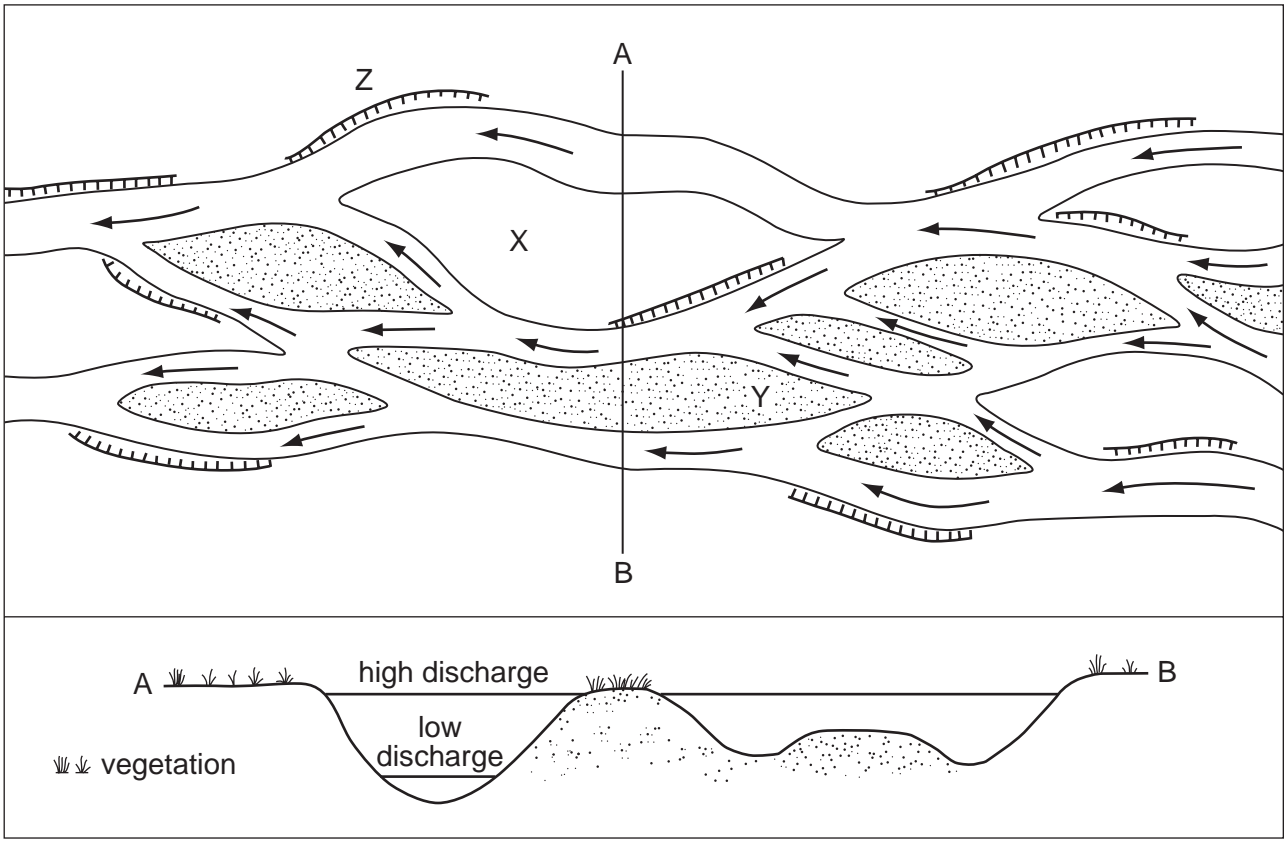

Fig. 1 for Question 1

Plan view and cross section of a river channel

© UCLES 2009

Figs 2A and 2B for Question 2

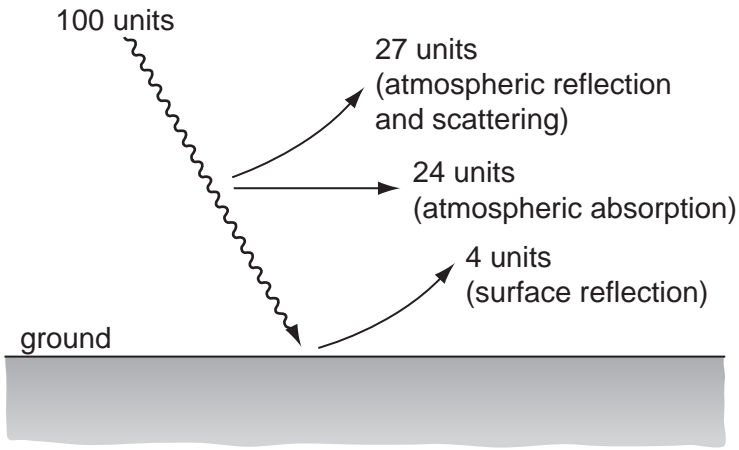

Fig. 2A

Incoming solar radiation

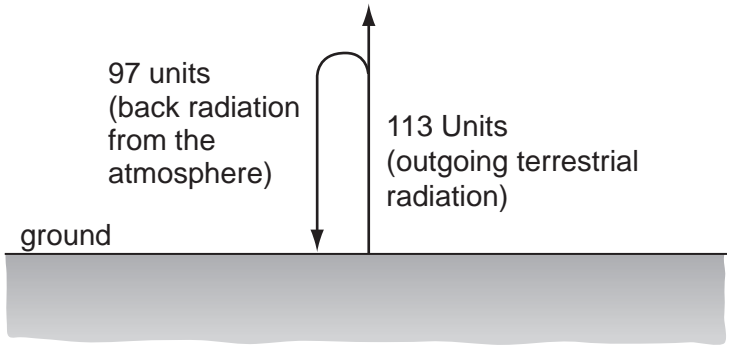

Fig. 2B

Outgoing terrestrial (earth) radiation

Table 1 for Question 3

Estimated* maternal mortality, 2000

region	maternal mortality rate (maternal deaths per 100 000 live births)	total maternal deaths in year	woman's lifetime risk of maternal death
World	*400*	*529 500*	*1 in 74*
MEDCs	20	2500	1 in 2800
LEDCs	440	527 000	1 in 64
North Africa	130	4600	1 in 210
Sub-Saharan Africa	920	247 000	1 in 16
South-east Asia	210	25 000	1 in 140
East Asia	55	11 000	1 in 840
South America and the Caribbean	190	22 000	1 in 160

* estimates developed by WHO, UNICEF and UNFPA

© UCLES 2009

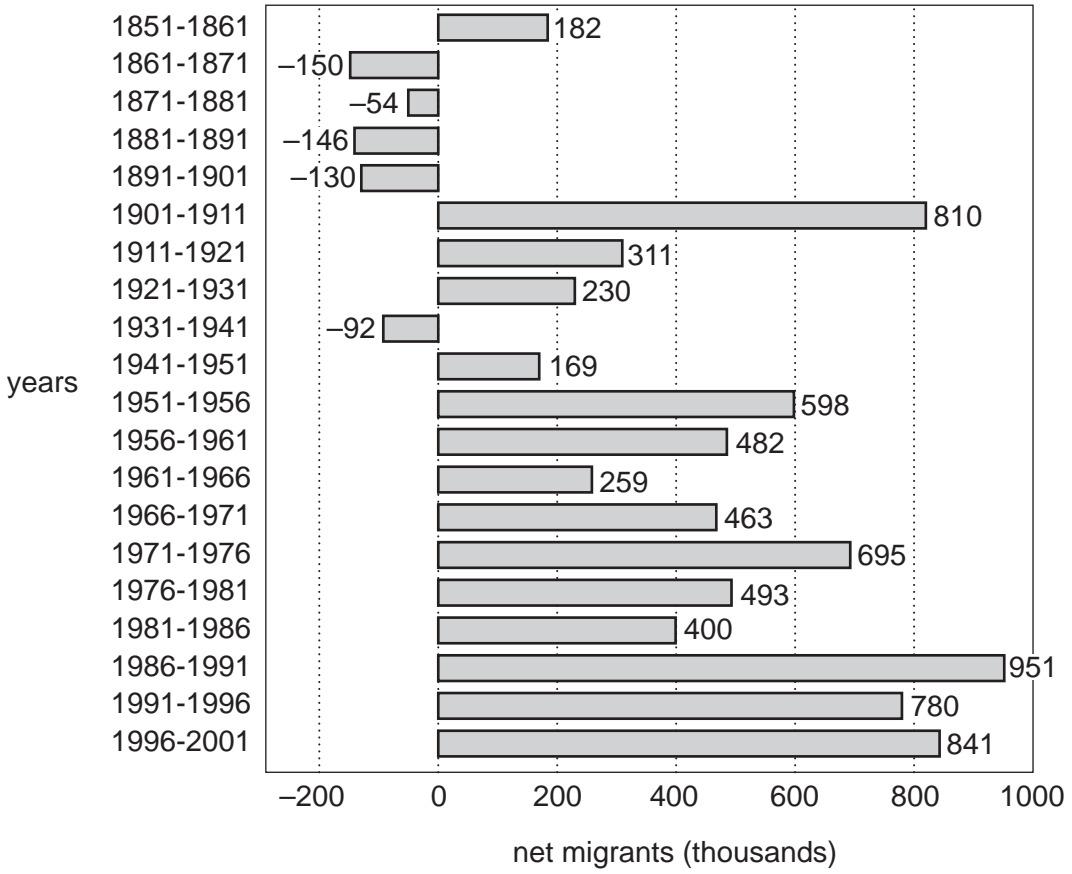

Fig. 3 for Question 4

Canada, net migration, 1851–2001

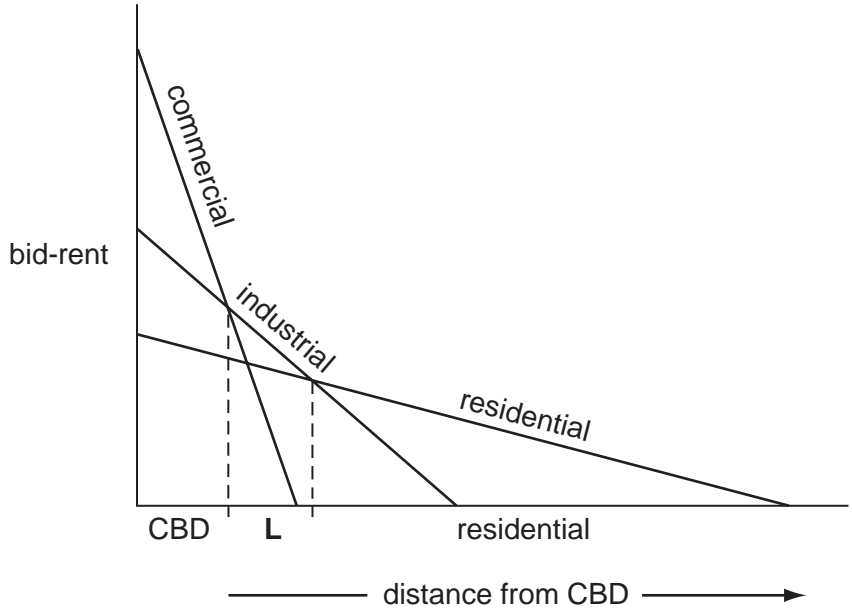

Fig. 4 for Question 5

Bid-rent diagram for an urban area

BLANK PAGE

BLANK PAGE

Permission to reproduce items where third-party owned material protected by copyright is included has been sought and cleared where possible. Every reasonable effort has been made by the publisher (UCLES) to trace copyright holders, but if any items requiring clearance have unwittingly been included, the publisher will be pleased to make amends at the earliest possible opportunity.

University of Cambridge International Examinations is part of the Cambridge Assessment Group. Cambridge Assessment is the brand name of University of Cambridge Local Examinations Syndicate (UCLES), which is itself a department of the University of Cambridge.