www.XtremePapers.com

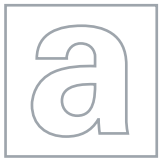

UNIVERSITY OF CAMBRIDGE INTERNATIONAL EXAMINATIONS
General Certificate of Education Advanced Subsidiary Level and Advanced Level

GEOGRAPHY **9696/13**

Paper 1 Core Geography **October/November 2010**

INSERT

3 hours

READ THESE INSTRUCTIONS FIRST

This Insert contains all the Figures referred to in the questions.

This document consists of **7** printed pages and **1** blank page.

IB10 11_9696_13_INSERT/4RP
© UCLES 2010

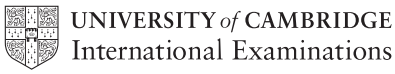

UNIVERSITY of CAMBRIDGE
International Examinations

CANDIDATE NAME	

CENTRE NUMBER						CANDIDATE NUMBER				

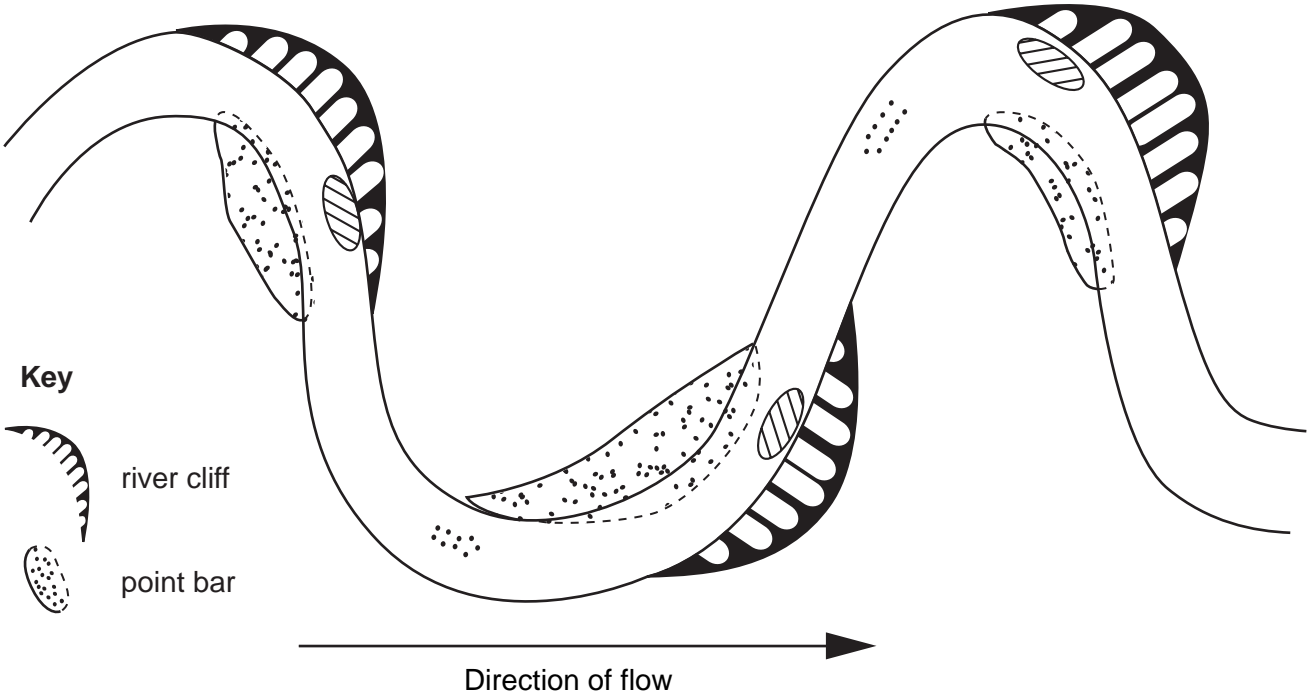

Fig. 1 for Question 1

A meandering river channel

If you have answered Question 1, attach this page to your Answer Booklet/Paper at the end of the examination.

© UCLES 2010

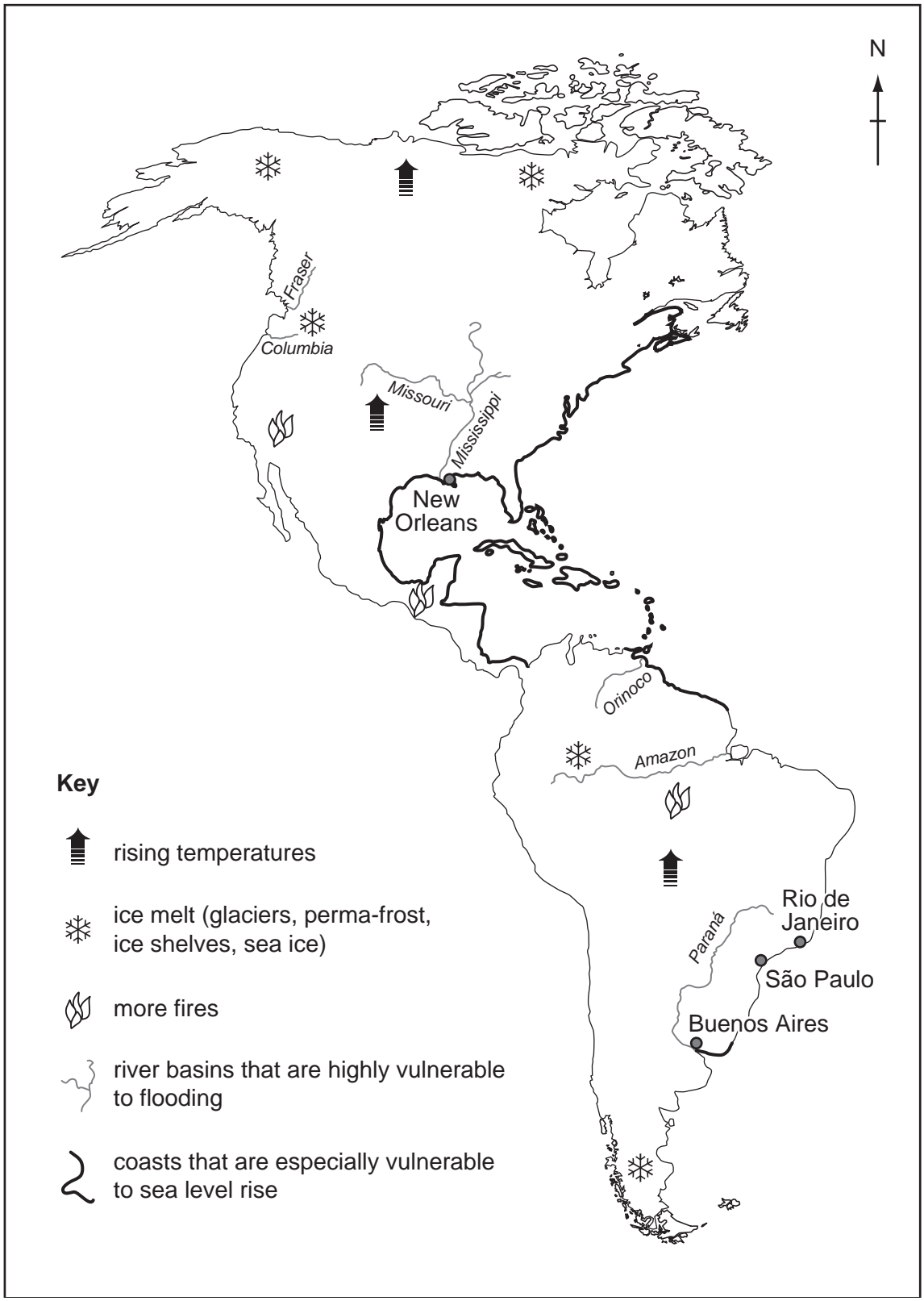

Fig. 2 for Question 2

Some possible consequences of global warming in North and South America

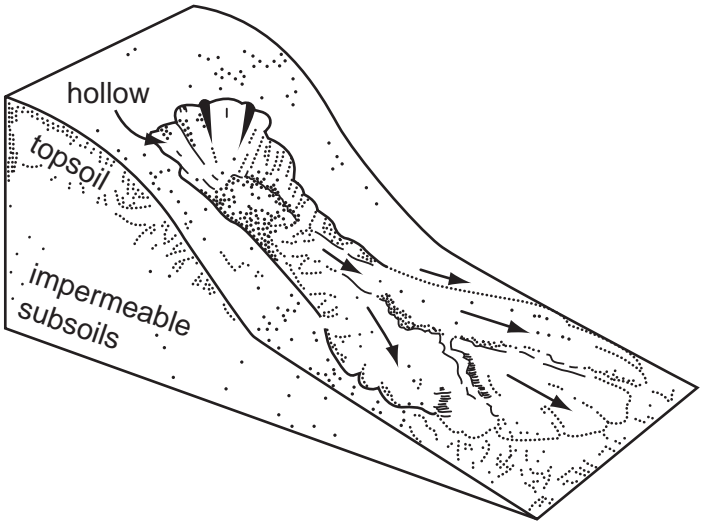

Fig. 3 for Question 3

Two types of mass movement

Fig. 3A

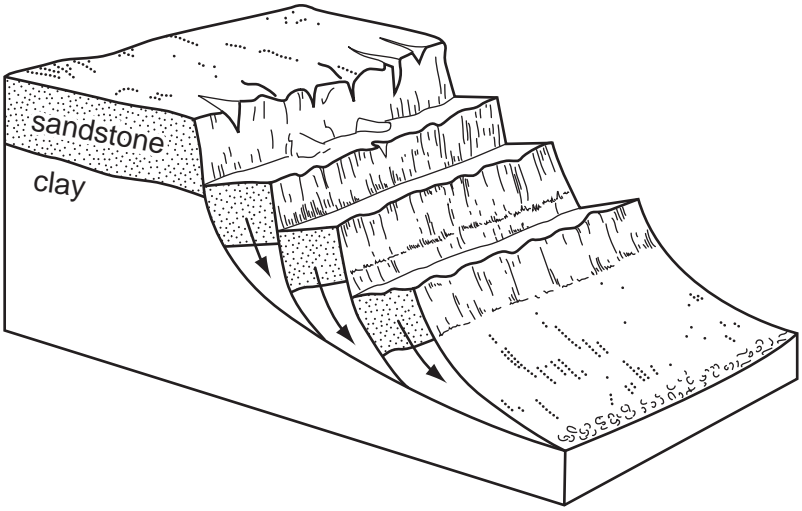

Fig. 3B

© UCLES 2010

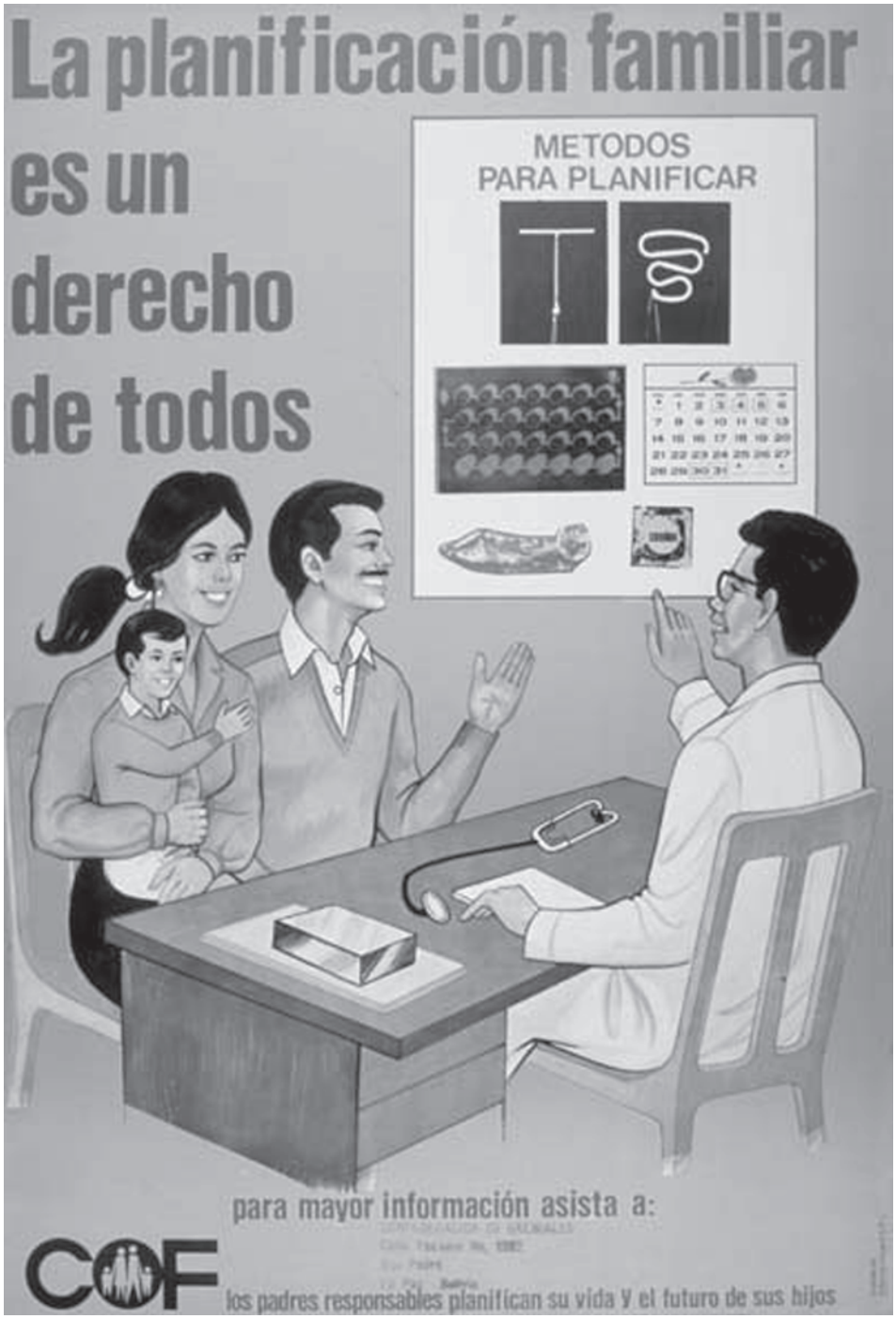

Fig. 4 for Question 4

Family planning poster from Bolivia, an LEDC in South America

The headline reads ‘Family planning is the right of everyone’.

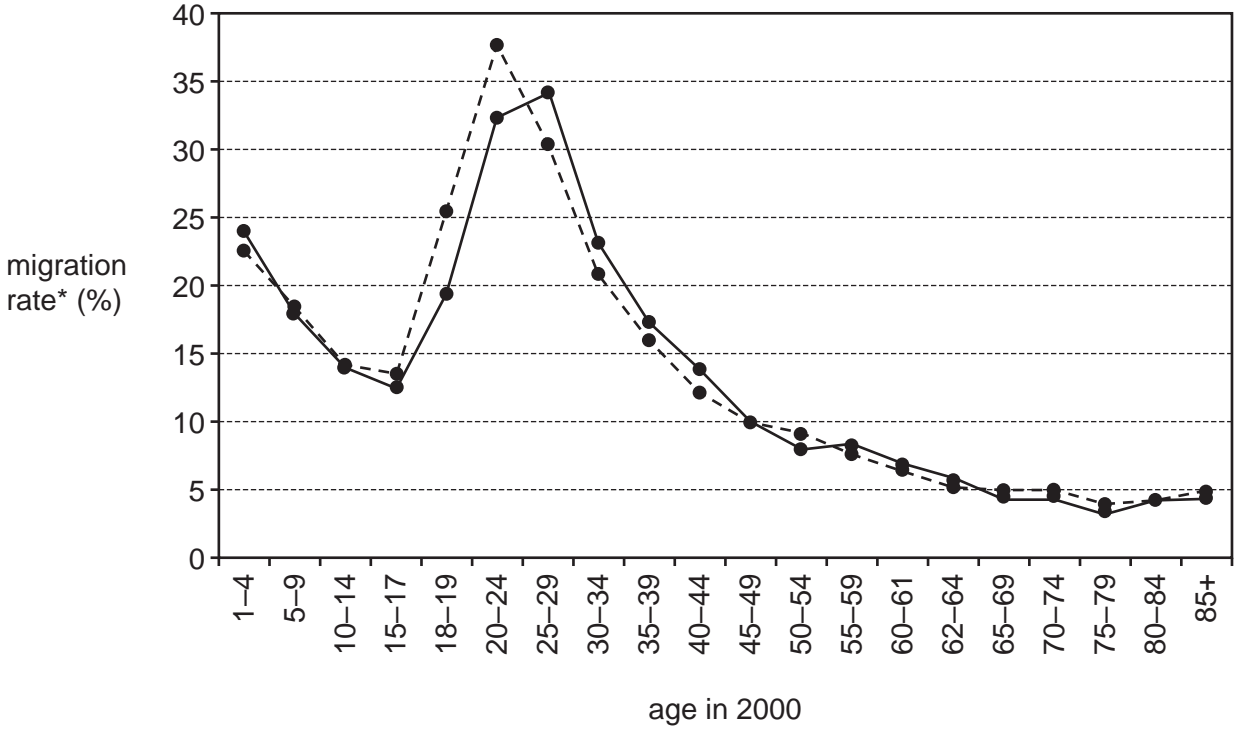

Fig. 5 for Question 5

Age and the rate of migration, USA, 2000

*migration rate is the percentage of people who moved in one year

Key

—●— males

- -●- - females

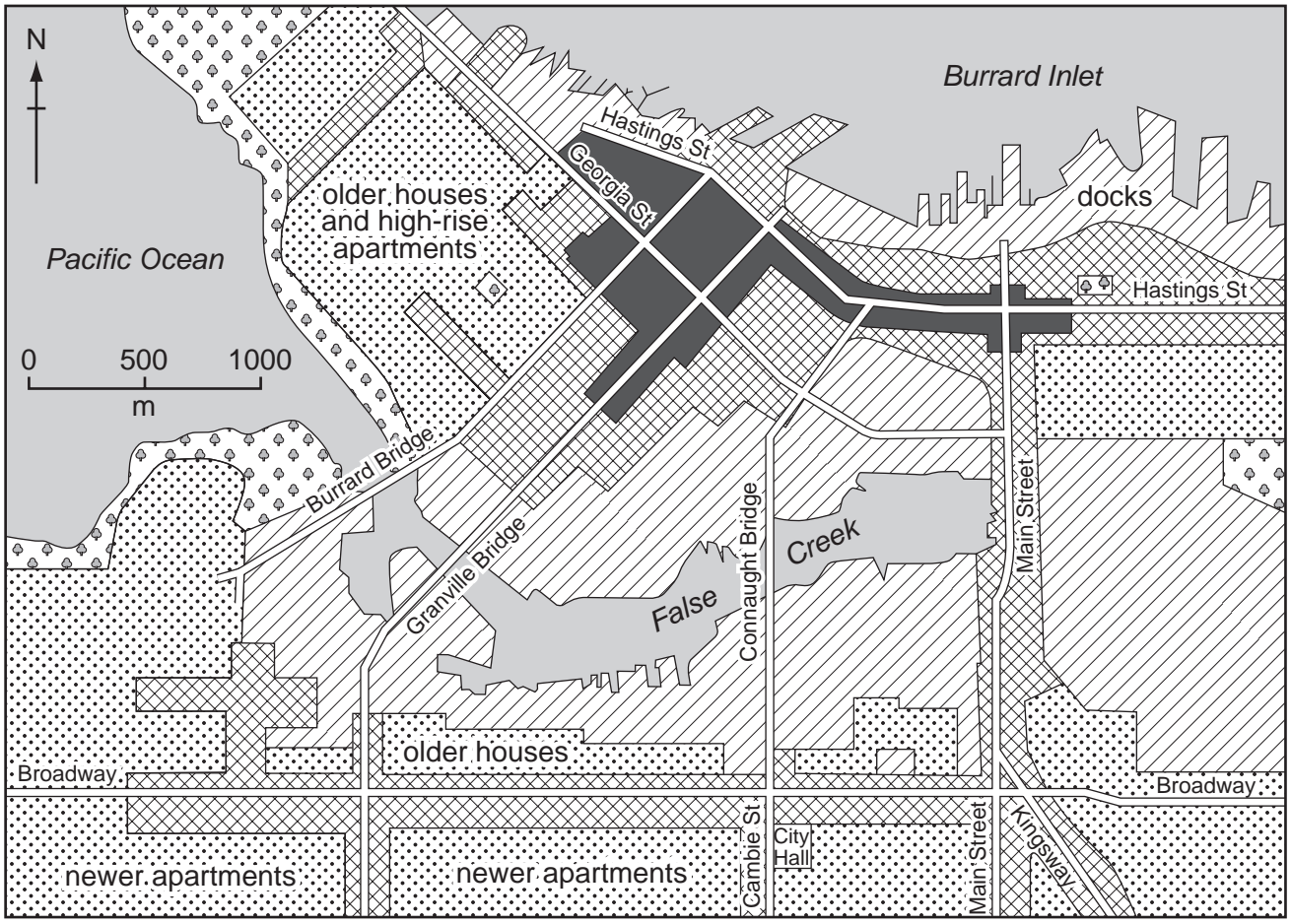

Fig. 6 for Question 6

Land-use in central Vancouver, Canada

Key

- CBD core
- shops and offices
- industry
- housing
- park / recreational area
- water
- main road

BLANK PAGE

Permission to reproduce items where third-party owned material protected by copyright is included has been sought and cleared where possible. Every reasonable effort has been made by the publisher (UCLES) to trace copyright holders, but if any items requiring clearance have unwittingly been included, the publisher will be pleased to make amends at the earliest possible opportunity.

University of Cambridge International Examinations is part of the Cambridge Assessment Group. Cambridge Assessment is the brand name of University of Cambridge Local Examinations Syndicate (UCLES), which is itself a department of the University of Cambridge.

© UCLES 2010