Cambridge International AS & A Level

Cambridge International Examinations
Cambridge International Advanced Subsidiary and Advanced Level

GEOGRAPHY **9696/31**

Paper 3 Advanced Human Options **October/November 2017**

INSERT

1 hour 30 minutes

9054654808-I

READ THESE INSTRUCTIONS FIRST

This Insert contains all the Figures and the Table referred to in the questions.

This document consists of **5** printed pages and **3** blank pages.

DC (LEG) 154837
© UCLES 2017

CAMBRIDGE International Examinations

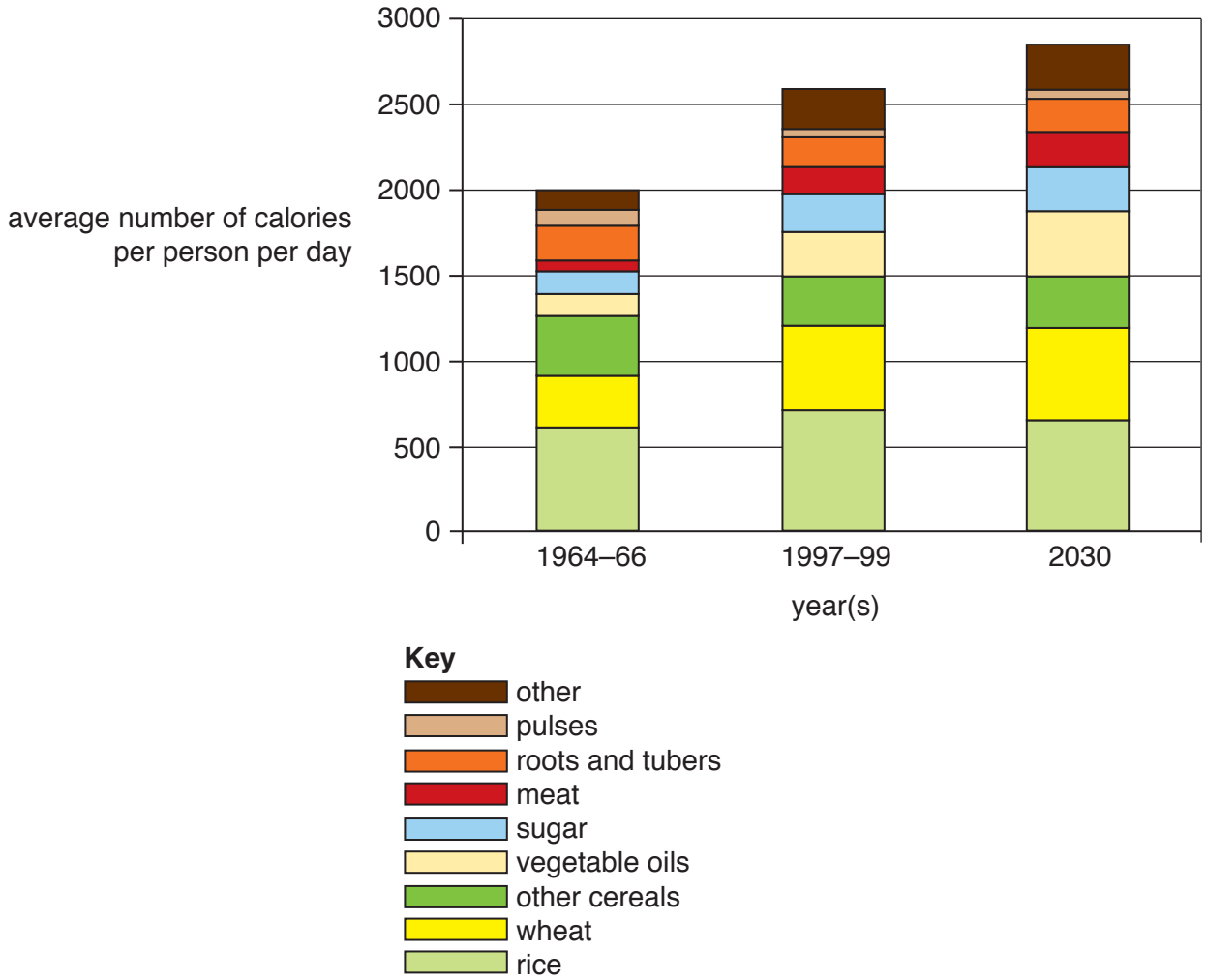

Fig. 1 for Question 1

Average number of calories per person per day from different foods in LEDCs, 1964–66 and 1997–99, and predicted for 2030

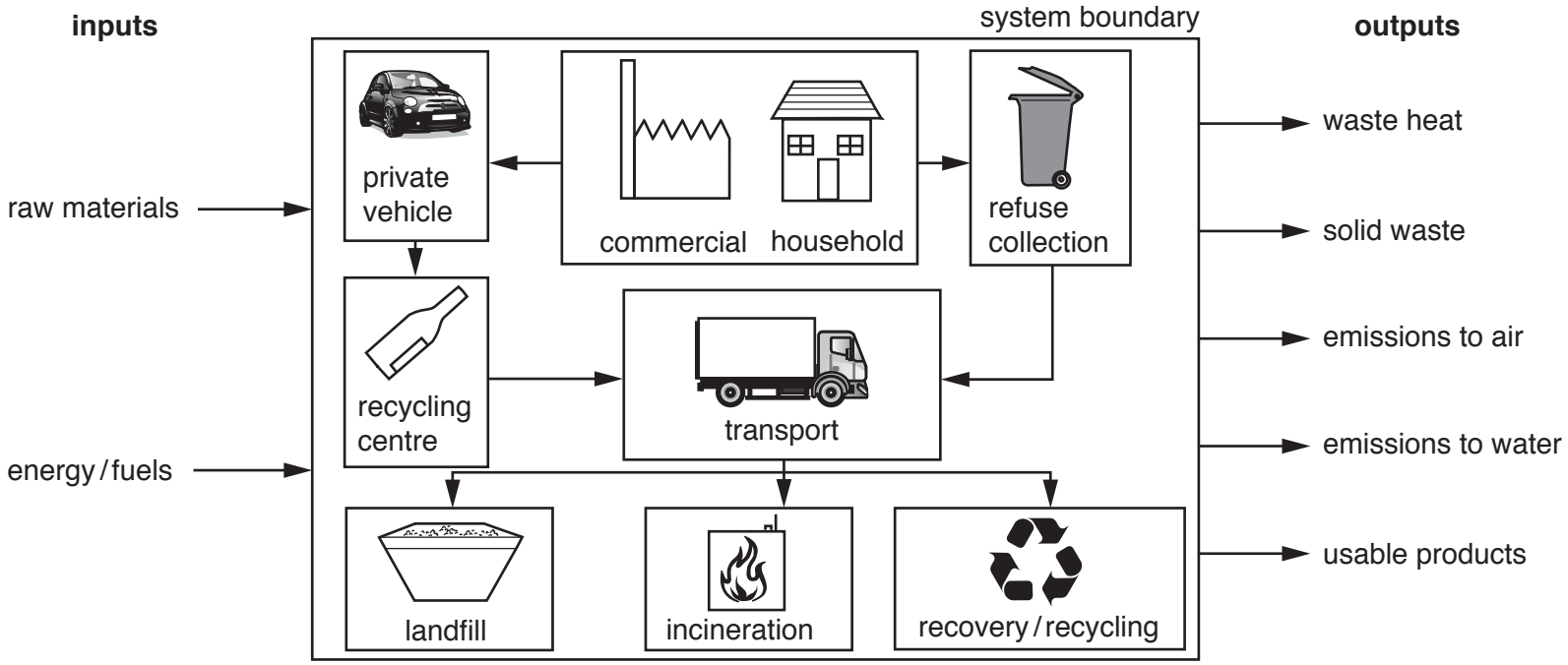

Fig. 2 for Question 4

A solid waste management system

© UCLES 2017

[Turn over

Table 1 for Question 6

Percentage of GDP from tourism for selected countries and one territory, 2014

rank	country/territory, location	% GDP from tourism
1	Aruba, Caribbean	88.4
2	Macau, China, East Asia	87.6
3	British Virgin Islands, Caribbean	85.9
4	Maldives, Indian Ocean	78.1
5	Anguilla, Caribbean	61.2
6	Seychelles, Indian Ocean	56.9
7	Vanuatu, Asia Pacific	54.0
8=	Cape Verde, Atlantic Ocean Fiji, Asia Pacific	40.0
10	St Lucia, Caribbean	39.5
	for comparison:	
–	New Zealand, Asia Pacific	13.7
–	UK, Europe	10.5
–	USA, North America	8.0

© UCLES 2017

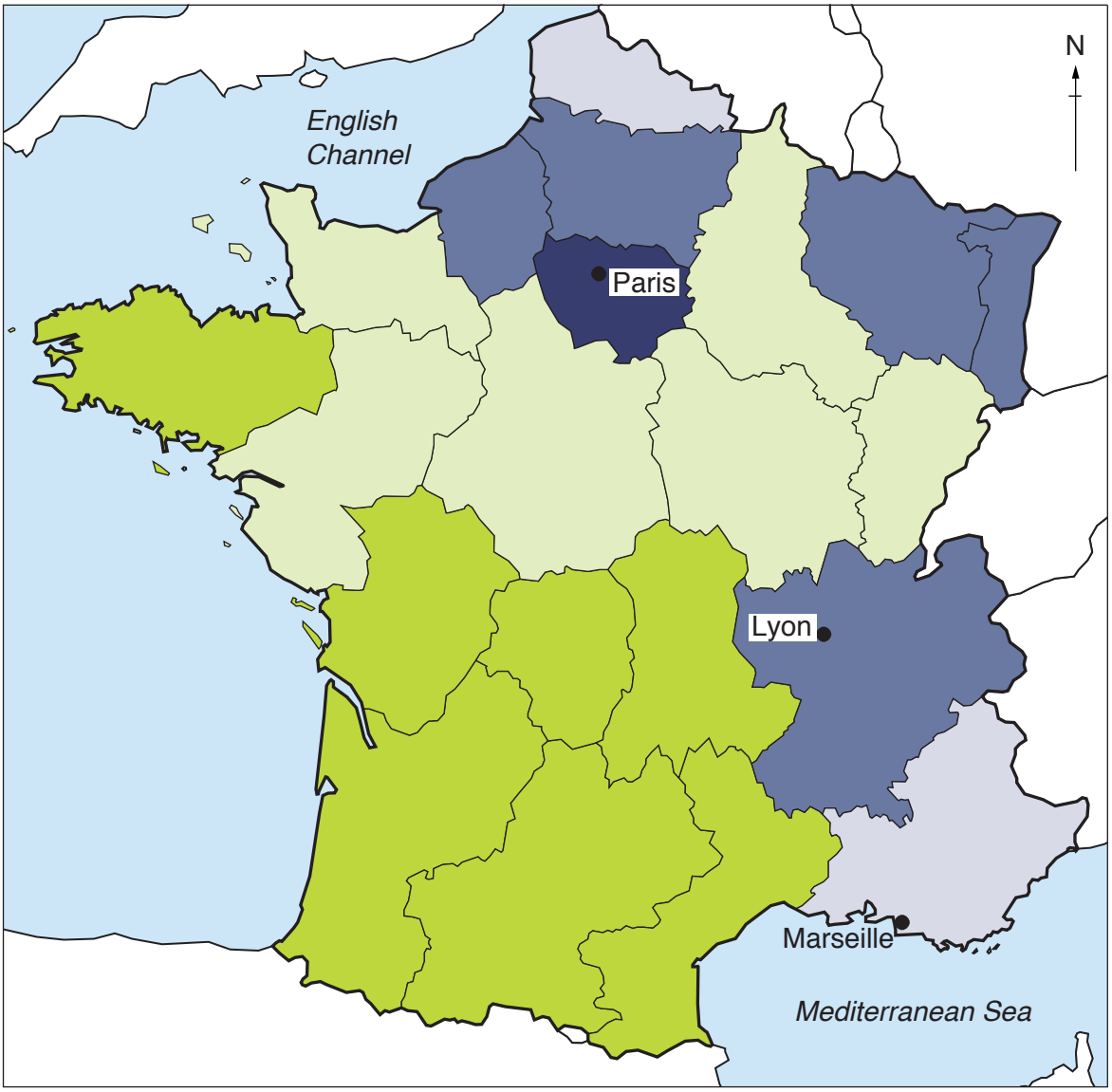

Fig. 3 for Question 8

Labour specialisation in France, an MEDC in Europe, 2008

Key

- specialised in services
- specialised in manufacturing
- balanced
- specialised in agriculture and manufacturing
- specialised in agriculture

0 100 km

BLANK PAGE

© UCLES 2017

BLANK PAGE

© UCLES 2017

BLANK PAGE

Permission to reproduce items where third-party owned material protected by copyright is included has been sought and cleared where possible. Every reasonable effort has been made by the publisher (UCLES) to trace copyright holders, but if any items requiring clearance have unwittingly been included, the publisher will be pleased to make amends at the earliest possible opportunity.

To avoid the issue of disclosure of answer-related information to candidates, all copyright acknowledgements are reproduced online in the Cambridge International Examinations Copyright Acknowledgements Booklet. This is produced for each series of examinations and is freely available to download at www.cie.org.uk after the live examination series.

Cambridge International Examinations is part of the Cambridge Assessment Group. Cambridge Assessment is the brand name of University of Cambridge Local Examinations Syndicate (UCLES), which is itself a department of the University of Cambridge.

© UCLES 2017