Cambridge International AS & A Level

Cambridge International Examinations
Cambridge International Advanced Subsidiary and Advanced Level

GEOGRAPHY **9696/01**

Paper 1 Core Physical Geography **For Examination from 2018**

SPECIMEN INSERT

1 hour 30 minutes

READ THESE INSTRUCTIONS FIRST

This Insert contains all the resources referred to in the questions.

This document consists of **4** printed pages.

© UCLES 2015

CAMBRIDGE International Examinations

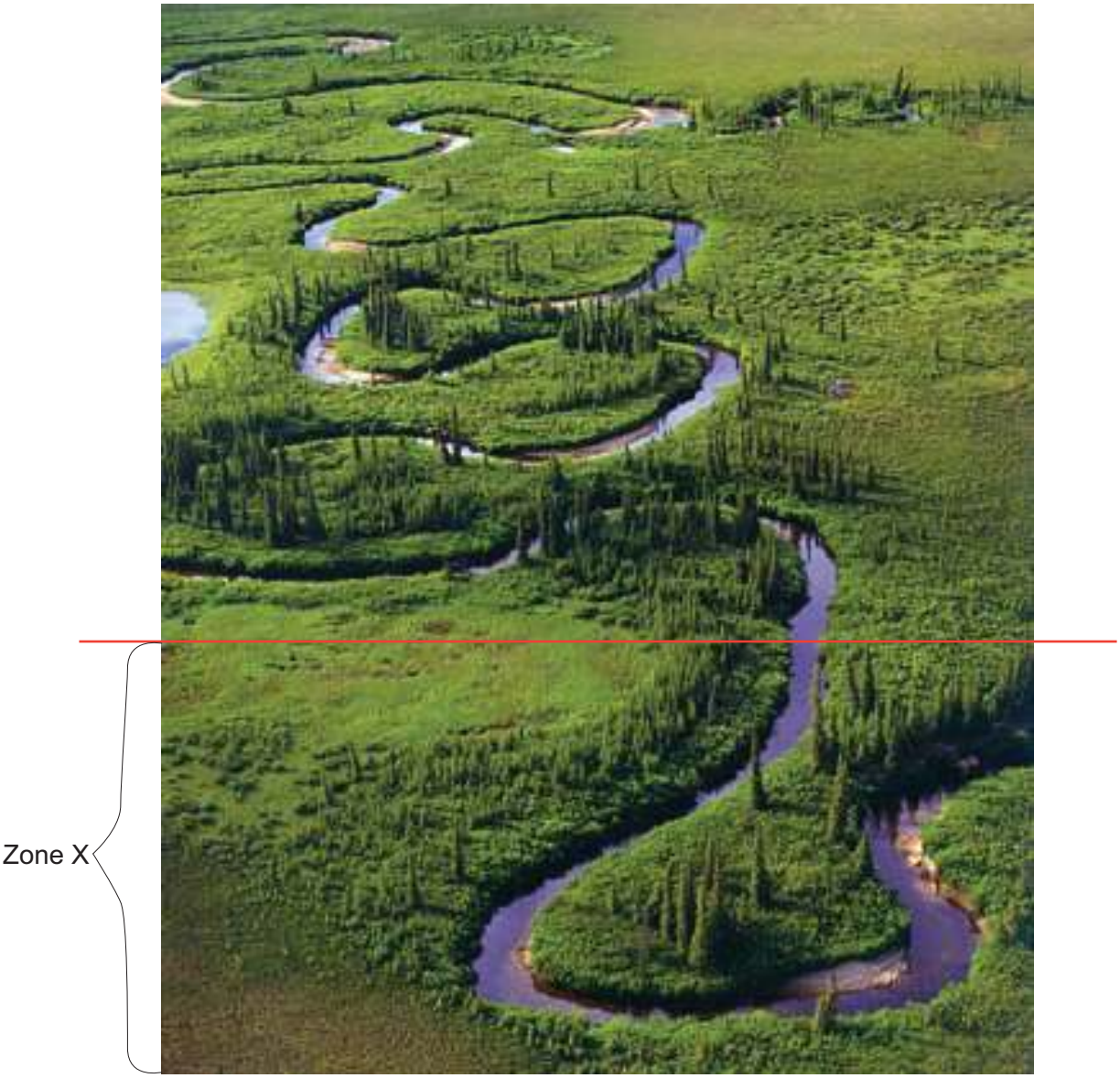

Photograph A for Question 1

A meandering river

© UCLES 2015

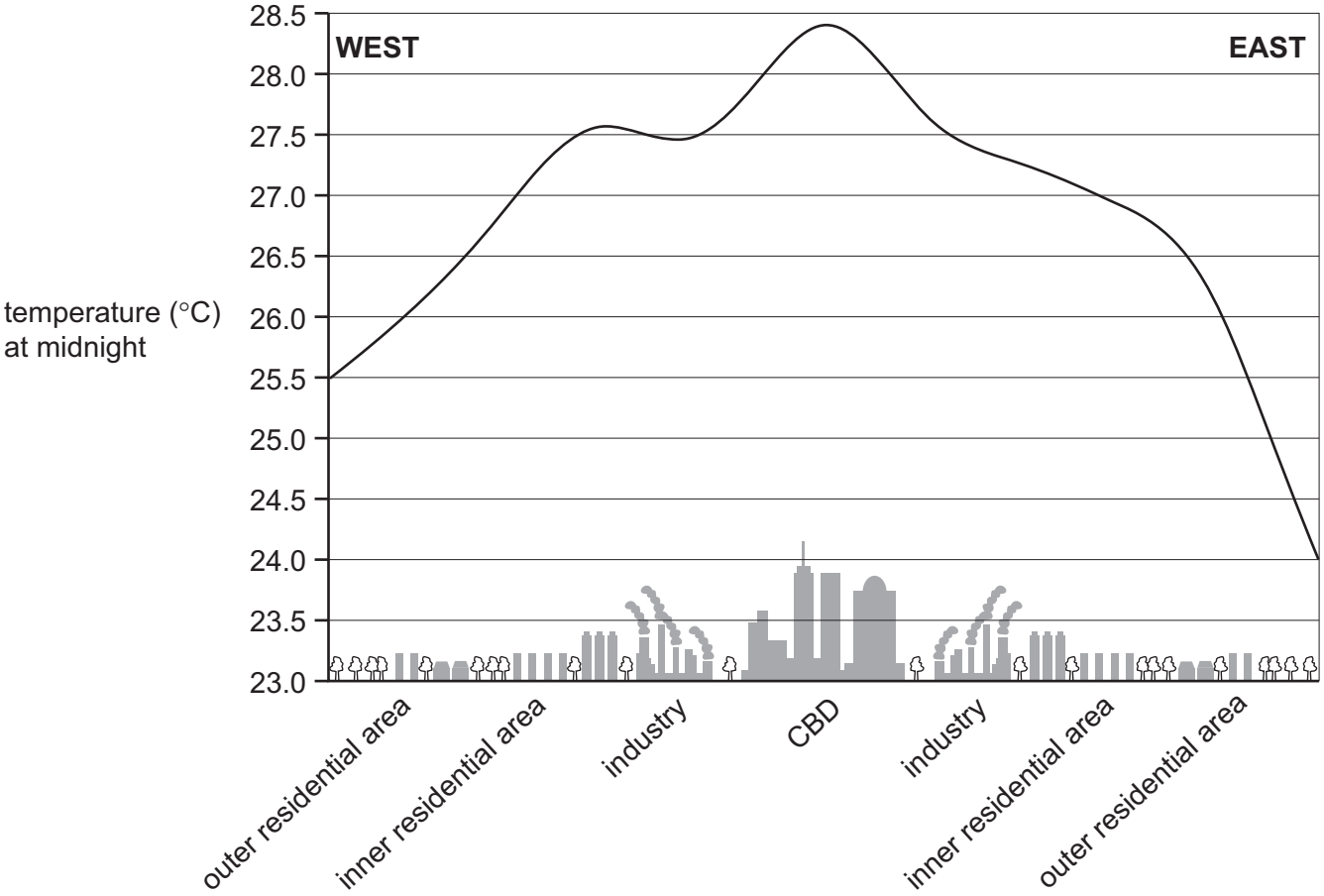

Fig. 1 for Question 2

Temperature at midnight across an urban area

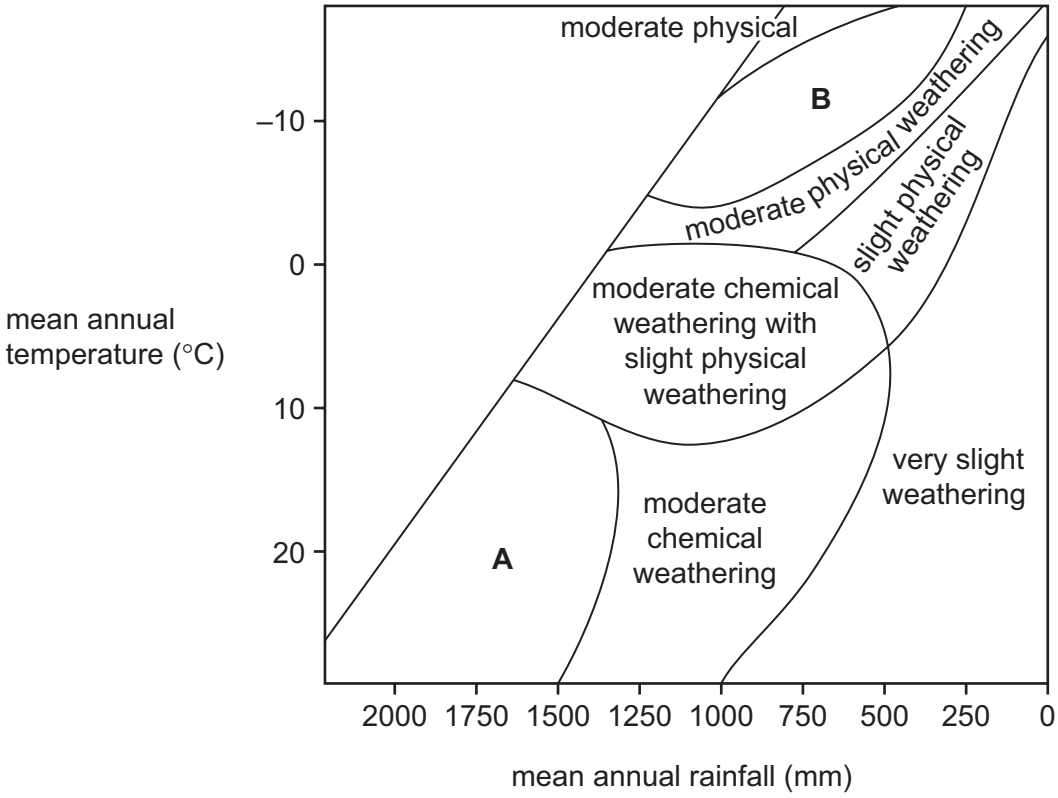

Fig. 2 for Question 3

Types of weathering, rainfall and temperature

Copyright Acknowledgements:

Question 1 © Andrew Stacey; http://www.stacey.peak-media.co.uk/year7/7-7Rivers/7j-7meanders/341.jpg.
Question 2 © http://www.sde.nus.edu.sg/common/images/research_highlightsB01b.jpg.

Permission to reproduce items where third-party owned material protected by copyright is included has been sought and cleared where possible. Every reasonable effort has been made by the publisher (UCLES) to trace copyright holders, but if any items requiring clearance have unwittingly been included, the publisher will be pleased to make amends at the earliest possible opportunity.

Cambridge International Examinations is part of the Cambridge Assessment Group. Cambridge Assessment is the brand name of University of Cambridge Local Examinations Syndicate (UCLES), which is itself a department of the University of Cambridge.

© UCLES 2015