Cambridge International AS & A Level

Cambridge International Examinations
Cambridge International Advanced Subsidiary and Advanced Level

GEOGRAPHY **9696/03**

Paper 3 Advanced Physical Geography Options **For Examination from 2018**

SPECIMEN INSERT

1 hour 30 minutes

READ THESE INSTRUCTIONS FIRST

This Insert contains all the resources referred to in the questions.

This document consists of **5** printed pages and **1** blank page.

© UCLES 2015

CAMBRIDGE International Examinations

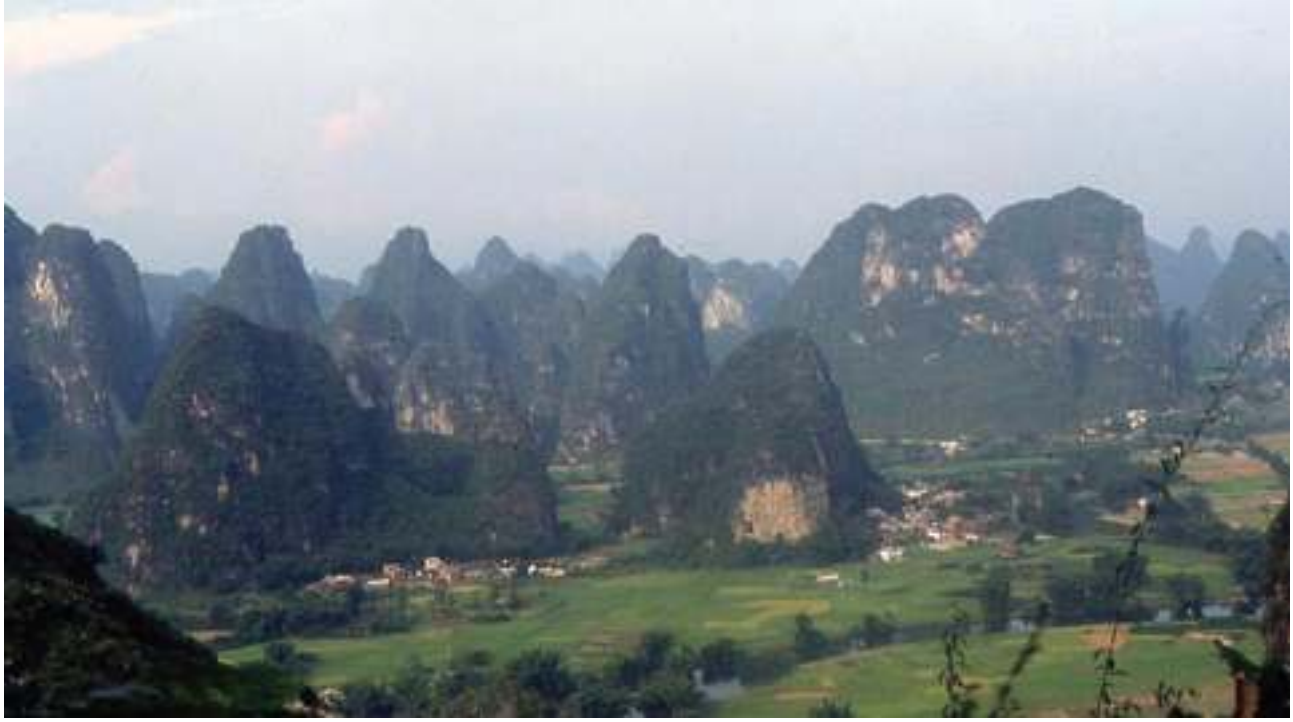

Fig. 1 for Question 4

Photograph A for Question 1

A tropical limestone (tower karst) landscape

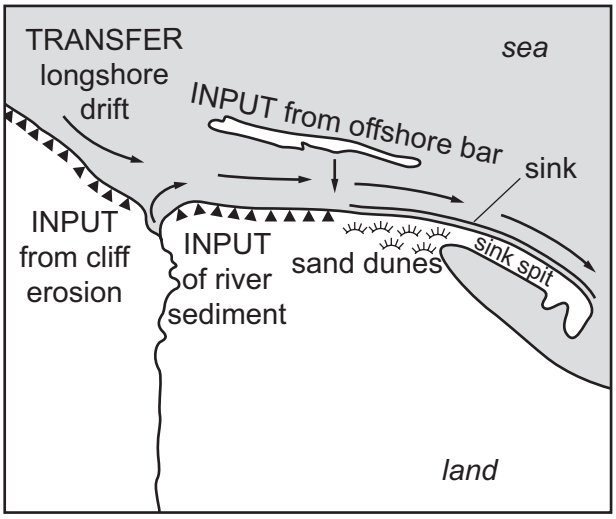

Fig. 1A undisturbed sediment cell

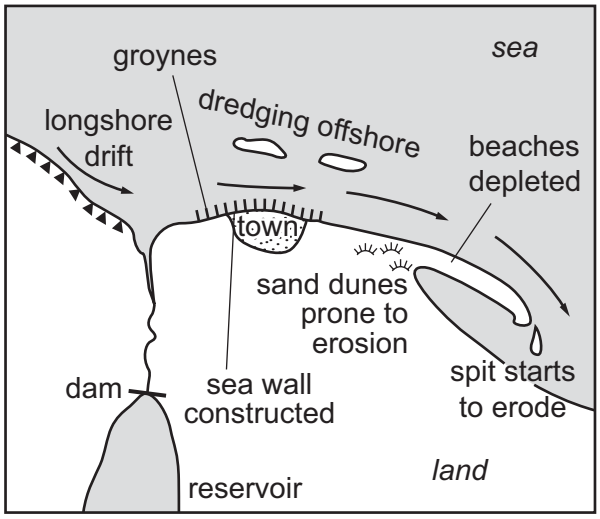

Fig. 1B sediment cell after disturbance

Key

▲▲▲▲ steep slope/cliffs

river

dunes

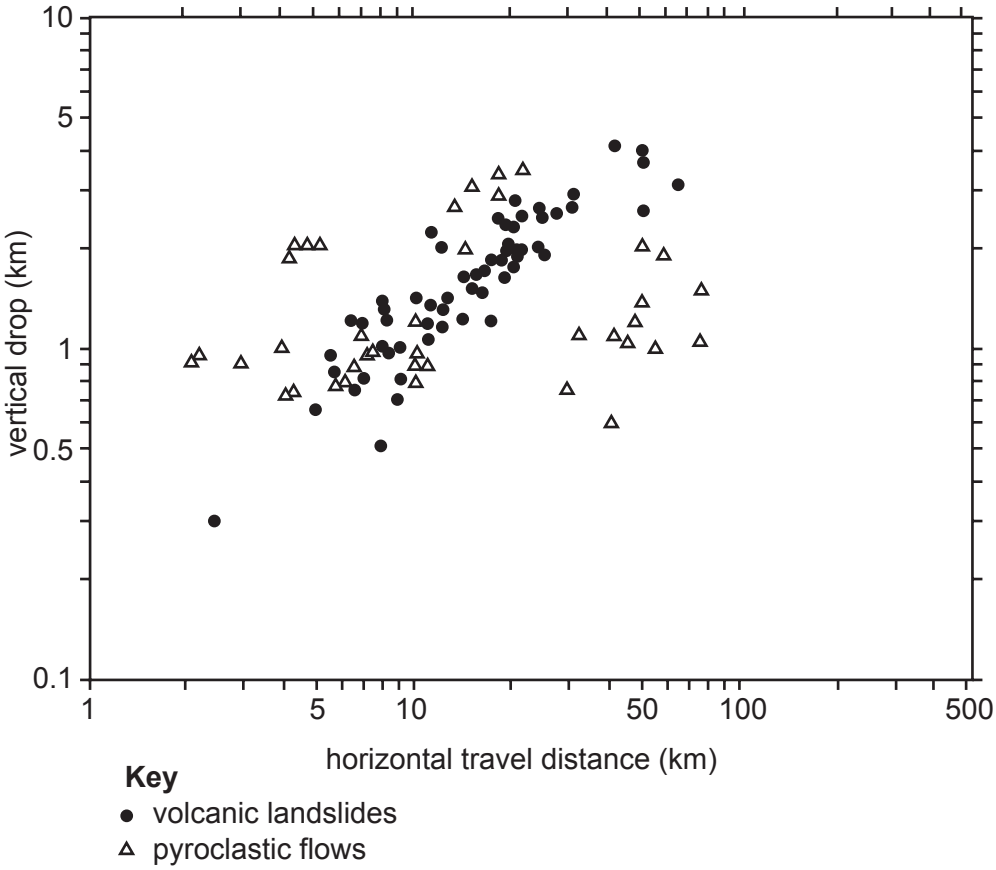

Fig. 2 for Question 7

Vertical drop and horizontal travel distance of two volcanic hazards

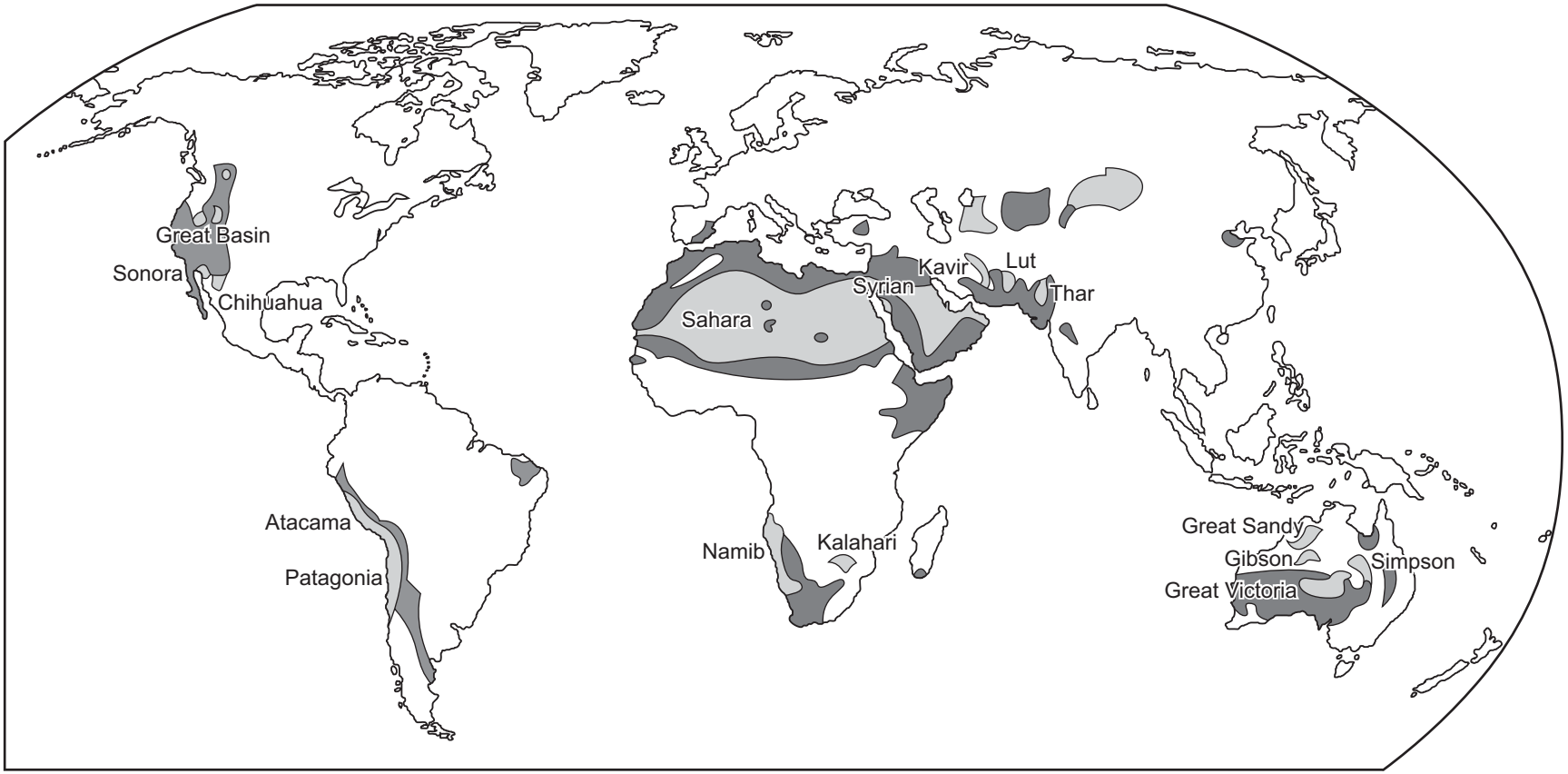

Fig. 3 for Question 10

Areas at high risk from desertification

Key

existing deserts

areas with high risk of desertification

© UCLES 2015

BLANK PAGE

Copyright Acknowledgements:

Question 1 © www.fotogeographic.de/thema_kaust/images/tk_moon1a.jpg; 6 April 2011.
Question 7 © A J Gerrard; Mountain Environments: *An Examination of the Physical Geography of Mountains*; The MIT Press; 1990.

Permission to reproduce items where third-party owned material protected by copyright is included has been sought and cleared where possible. Every reasonable effort has been made by the publisher (UCLES) to trace copyright holders, but if any items requiring clearance have unwittingly been included, the publisher will be pleased to make amends at the earliest possible opportunity.

Cambridge International Examinations is part of the Cambridge Assessment Group. Cambridge Assessment is the brand name of University of Cambridge Local Examinations Syndicate (UCLES), which is itself a department of the University of Cambridge.

© UCLES 2015