| Centre Number | Candidate Number | Name |
|---|---|---|
| | | |

www.XtremePapers.com

UNIVERSITY OF CAMBRIDGE INTERNATIONAL EXAMINATIONS
International General Certificate of Secondary Education

**PHYSICAL SCIENCE** **0652/05**

Paper 5 Practical Test

October/November 2005

**1 hour 30 minutes**

Candidates answer on the Question Paper.
Additional Materials: As listed in Instructions to Supervisors

**READ THESE INSTRUCTIONS FIRST**

Write your Centre number, candidate number and name on all the work you hand in.
Write in dark blue or black pen in the spaces provided on the Question Paper.
You may use a soft pencil for any diagrams, graphs or rough working.
Do not use staples, paper clips, highlighters, glue or correction fluid.

Answer **all** questions.
The number of marks is given in brackets [ ] at the end of each question or part question.
Chemistry practical notes for this paper are printed on page 8.

If you have been given a label, look at the details. If any details are incorrect or missing, please fill in your correct details in the space given at the top of this page.

Stick your personal label here, if provided.

| For Examiner's Use | |
|---|---|
| 1 | |
| 2 | |
| 3 | |
| Total | |

This document consists of **7** printed pages and **1** blank page.

IB05 11_0652_05/FP
© UCLES 2005

UNIVERSITY of CAMBRIDGE International Examinations

**[Turn over**

For Examiner's Use

**1**

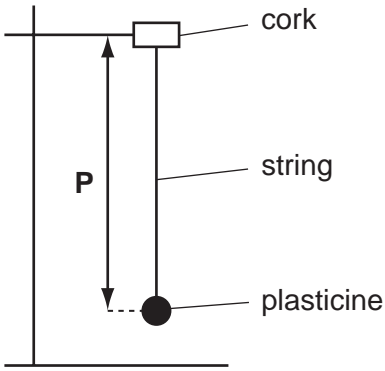

**Fig. 1.1**

You are going to investigate whether the mass of a pendulum has any effect on the time of swing. A pendulum consists of a weight on a piece of string that can swing from side to side.

**(a)** You are going to construct a table of your own to record your results, so you must read through the instructions **(a)** to **(f)** before you do this. You will need to know how many rows are needed for the different pendulum masses and how many columns for the time of swing.

Results table

**Fig. 1.2** [5]

**(b)** Attach the string to the plasticine. Weigh the string and plasticine to the nearest gram and record its mass in your table Fig. 1.2.

Adjust the length of the string to between 450 and 550 mm and set up the apparatus as shown in Fig. 1.1.

**(c)** Measure and record the length **P** of the pendulum, in millimetres, from the clamp to the centre of the plasticine.

**P** = .....mm [1]

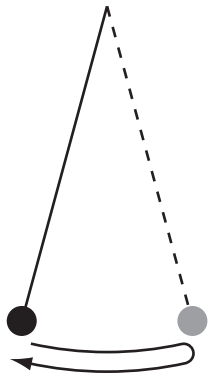

You are now going to time to the nearest second, 20 continuous swings of the pendulum. One complete swing is shown in Fig. 1.3.

1 complete swing

**Fig. 1.3**

**(d)** Pull the plasticine about 5 cm to one side and release it. At the same time start the clock and measure the time for 20 complete swings. Record the time to the nearest second in Fig. 1.2.

**(e)** **(i)** Remove about 10 g of plasticine and weigh the string and plasticine again to the nearest gram. Record this mass in your table Fig. 1.2.

**(ii)** Set up the pendulum again, making sure that the length **P** is the same as that used in **(c)**. Start the pendulum as in part **(d)** and measure the time for 20 complete swings. Record this time in Fig. 1.2.

**(f)** **(i)** Repeat **(e)(i)** and **(ii)** until you have 5 sets of readings. Remember to weigh the string and plasticine to the nearest gram and record the time to the nearest second.

**(ii)** Calculate the time for 1 complete swing for each of the five masses and record the times in Fig. 1.2. [1]

**(g)** Why is it better to time 20 swings rather than one swing?

..... [1]

**(h)**

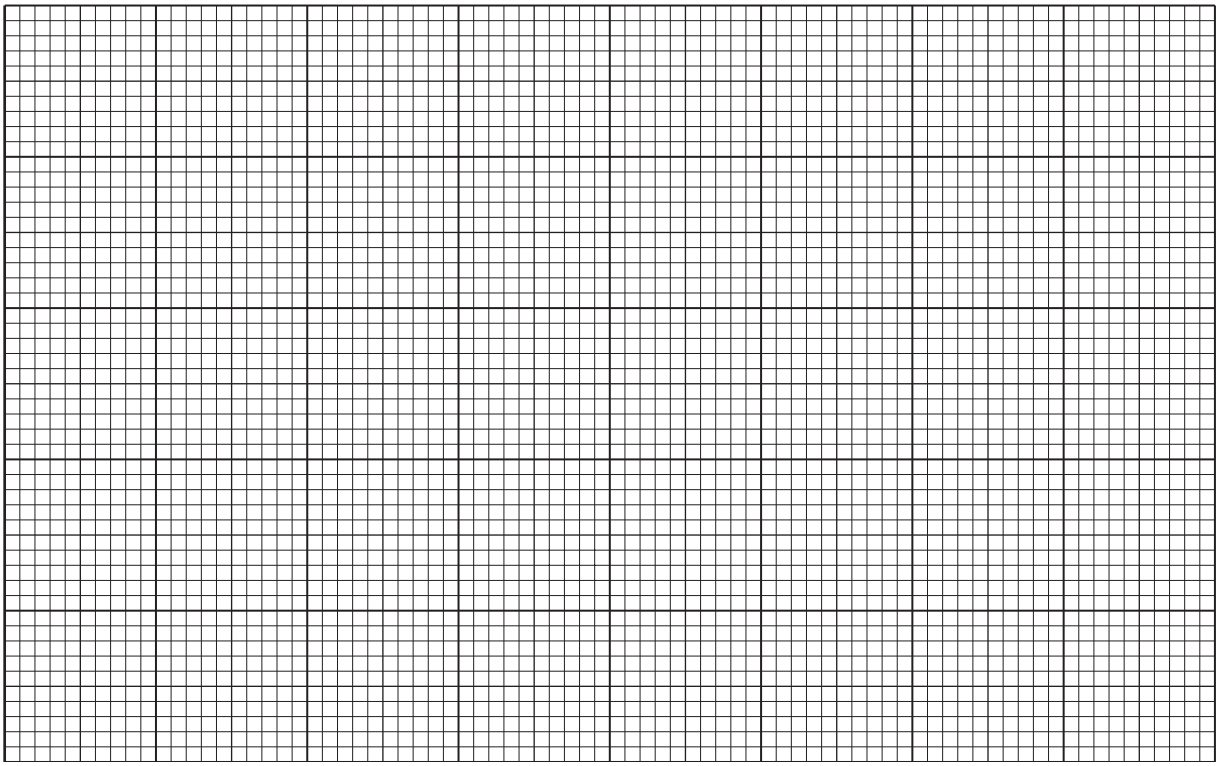

Plot a graph of time for 1 swing (vertical axis) against mass of pendulum and draw a suitable line through your points. [4]

**(i)** What do your results show about the effect of changing the mass of the pendulum on the time of swing? Explain your answer.

.....

.....

..... [1]

**(j)** A student suggested that changing the length of the string might affect the time of swing.
Briefly describe how you would carry out an experiment to find out whether or not the suggestion is correct.

.....

.....

.....

.....

..... [2]

© UCLES 2005

For Examiner's Use

**2** You are provided with two solids, **A** and **B**, both of which decompose when heated. Carry out the following tests, which include testing for gases.
Chemistry practical notes are provided on page 8.

**(a)** Place about half the sample of **A** provided into a dry hard glass test-tube and heat until a change is visible. Whilst continuing to heat, test any gas given off with moist red litmus paper and with limewater. Allow the remaining solid to cool and include its colour in the space below.

**(i)** Describe any visible change in the appearance of solid **A**.

.....

..... [1]

**(ii)** What is the appearance of the residue when cold?

..... [1]

**(iii)** What change, if any, did you see

in the limewater,

.....

to the moist red litmus paper?

..... [2]

**(iv)** Name any gas given off. State which test enables you to decide.

..... [1]

**(v)** What can you deduce about the solid **A**?

..... [1]

**(b)** Carry out a test of your own on the other portion of solid **A** to confirm your answer to **(v)** above. Describe the test and state the result.

.....

..... [2]

For Examiner's Use

**(c)** Place solid **B** provided into a hard glass test-tube and heat gently at first and then very strongly. Whilst heating strongly, note any visible changes taking place and test any gas given off with a glowing splint and with moist blue litmus paper.

What did you observe when

**(i)** solid **B** was heated,

.....

.....

..... [3]

**(ii)** a glowing splint was used,

..... [1]

**(iii)** moist blue litmus paper was used?

..... [1]

**(d)** Solid **B** is known to be a compound of iron. Carry out a test of your own to decide whether **B** is an iron(II) or an iron(III) compound.
Describe the test. State the result and your conclusion.

.....

.....

..... [2]

**BLANK PAGE**

## CHEMISTRY PRACTICAL NOTES

### Test for anions

| *anion* | *test* | *test result* |
|---|---|---|
| carbonate ($CO_3^{2-}$) | add dilute acid | effervescence, carbon dioxide produced |
| chloride ($Cl^-$) [in solution] | acidify with dilute nitric acid, then add aqueous silver nitrate | white ppt. |
| nitrate ($NO_3^-$) [in solution] | add aqueous sodium hydroxide then aluminium foil; warm carefully | ammonia produced |
| sulphate ($SO_4^{2-}$) [in solution] | acidify, then add aqueous barium chloride *or* aqueous barium nitrate | white ppt. |

### Test for aqueous cations

| *cation* | *effect of aqueous sodium hydroxide* | *effect of aqueous ammonia* |
|---|---|---|
| ammonium ($NH_4^+$) | ammonia produced on warming | – |
| copper(II) ($Cu^{2+}$) | light blue ppt., insoluble in excess | light blue ppt., soluble in excess, giving a dark blue solution |
| iron(II) ($Fe^{2+}$) | green ppt., insoluble in excess | green ppt., insoluble in excess |
| iron(III) ($Fe^{3+}$) | red-brown ppt., insoluble in excess | red-brown ppt., insoluble in excess |
| zinc ($Zn^{2+}$) | white ppt., soluble in excess, giving a colourless solution | white ppt., soluble in excess, giving a colourless solution |

### Test for gases

| *gas* | *test and test result* |
|---|---|
| ammonia ($NH_3$) | turns damp litmus paper blue |
| carbon dioxide ($CO_2$) | turns limewater milky |
| chlorine ($Cl_2$) | bleaches damp litmus paper |
| hydrogen ($H_2$) | ‘pops’ with a lighted splint |
| oxygen ($O_2$) | relights a glowing splint |

Permission to reproduce items where third-party owned material protected by copyright is included has been sought and cleared where possible. Every reasonable effort has been made by the publisher (UCLES) to trace copyright holders, but if any items requiring clearance have unwittingly been included, the publisher will be pleased to make amends at the earliest possible opportunity.

University of Cambridge International Examinations is part of the University of Cambridge Local Examinations Syndicate (UCLES), which is itself a department of the University of Cambridge.

© UCLES 2005