www.XtremePapers.com

UNIVERSITY OF CAMBRIDGE INTERNATIONAL EXAMINATIONS
International General Certificate of Secondary Education

CANDIDATE NAME	

CENTRE NUMBER						CANDIDATE NUMBER				

* 4 2 2 9 8 1 3 0 2 3 *

COMBINED SCIENCE **0653/22**

Paper 2 (Core) **May/June 2010**

1 hour 15 minutes

Candidates answer on the Question Paper.

No Additional Materials are required.

READ THESE INSTRUCTIONS FIRST

Write your Centre number, candidate number and name on all the work you hand in.
Write in dark blue or black pen.
You may use a soft pencil for any diagrams, graphs, tables or rough working.
Do not use staples, paper clips, highlighters, glue or correction fluid.
DO **NOT** WRITE IN ANY BARCODES.

Answer **all** questions.
A copy of the Periodic Table is printed on page 20.

At the end of the examination, fasten all your work securely together.
The number of marks is given in brackets [ ] at the end of each question or part question.

For Examiner's Use	
1	
2	
3	
4	
5	
6	
7	
8	
9	
Total	

This document consists of **19** printed pages and **1** blank page.

© UCLES 2010

UNIVERSITY of CAMBRIDGE International Examinations

For Examiner's Use

1 **(a)** Circle the characteristics in the list below that are shared by all living organisms.

excretion **heartbeat** **photosynthesis** **sensitivity** **sight** [2]

(b) A student peeled a layer of cells from the inside of an onion bulb. She placed them in a drop of water on a microscope slide and covered them with a coverslip.

Fig. 3.1 shows what she saw when viewing the cells through a microscope.

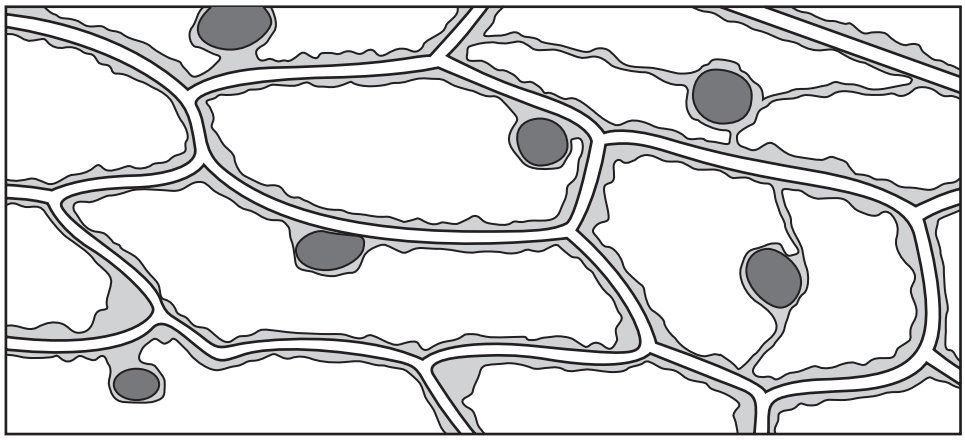

Fig. 3.1

(i) The cells in Fig. 3.1 are all similar to each other.

Give the name for a group of similar cells. ..... [1]

(ii) State **two** ways in which the cells in Fig. 3.1 differ from animal cells.

1 .....

2 ..... [2]

(c) Onion cells often contain stores of starch. When a person eats an onion, the starch is digested.

(i) Explain why nutrients such as starch must be digested before they can be used by the human body.

.....

.....

..... [2]

(ii) Outline the roles of each of the following in the digestion of starch.

For Examiner's Use

teeth .....

.....

enzymes .....

..... [2]

For Examiner's Use

2 The Periodic Table on page 20 shows the chemical elements in rows (left to right) and columns (up and down).

(a) **(i)** A column of elements in the Periodic Table is called a group.

What is a row of elements called? ..... [1]

(ii) State the chemical symbol of the element which has a proton (atomic) number of 32.

..... [1]

(b) Table 2.1 shows the uses of some elements.

Complete the table by writing the names of elements chosen from the list into the correct boxes.

aluminium	**carbon**	**chlorine**	**helium**
iron	**nitrogen**	**sodium**	**xenon**

Table 2.1

element	use
	used to make food containers because it does not react with food
	used to sterilise drinking water because it kills harmful bacteria
	used in airships because it is an unreactive gas which is much less dense than air

[3]

For Examiner's Use

(c) A teacher placed a small piece of potassium into a container filled with chlorine gas. She also mixed together some iron filings and sulfur powder.

Fig. 2.1 shows what the class observed.

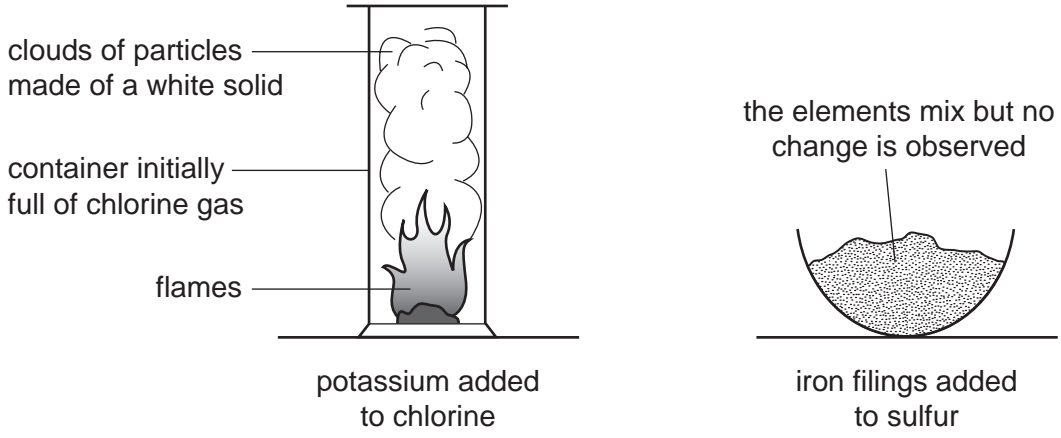

Fig. 2.1

(i) State **two** observations which showed that the elements potassium and chlorine were combining to form a compound.

1 .....

.....

2 .....

..... [2]

(ii) Suggest the **word** chemical equation for the reaction between potassium and chlorine.

..... [1]

(iii) Iron sulfide is a compound made of the elements iron and sulfur.

Using this example, describe **two** ways in which a mixture of two elements differs from a compound of the elements.

1 .....

.....

2 .....

..... [2]

For Examiner's Use

3

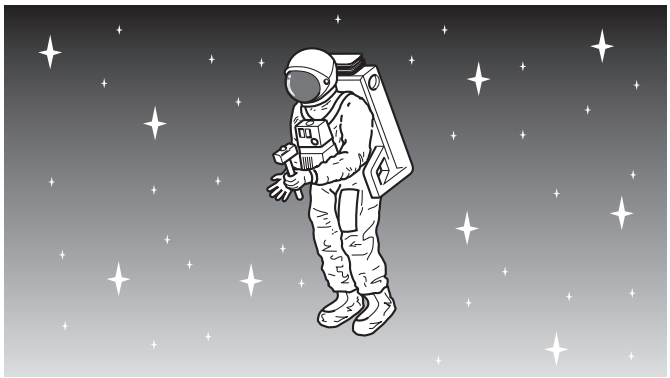

Fig. 3.1

(a) Fig. 3.1 shows an astronaut on a space walk. His space suit is designed to stop dangerous electromagnetic radiation from the Sun reaching the astronaut's body.

(i) Name **two** types of electromagnetic radiation that can harm the body.

1 .....

2 ..... [2]

(ii) State **one** way in which electromagnetic radiation can harm the body.

..... [1]

(b) Two astronauts are in a rocket being launched to the Moon. One of the astronauts has a mass of 96 kg. The gravitational field strength on the Moon is about one sixth of that on Earth.

State the difference, if any, between

(i) the mass of the astronaut on the Earth and on the Moon,

..... [1]

(ii) the weight of the astronaut on the Earth and on the Moon.

..... [1]

For Examiner's Use

(c) The astronauts land on the Moon, which has no atmosphere. They use radio signals to talk to each other.

Explain why sound waves need a medium, such as air, to travel through.

.....

..... [2]

(d) A rock on the moon weighs 6 N. The astronaut lifts it up by 2 metres.

Calculate the work done on the rock.

State the formula that you use and show your working.

formula

working

..... J [2]

For Examiner's Use

4

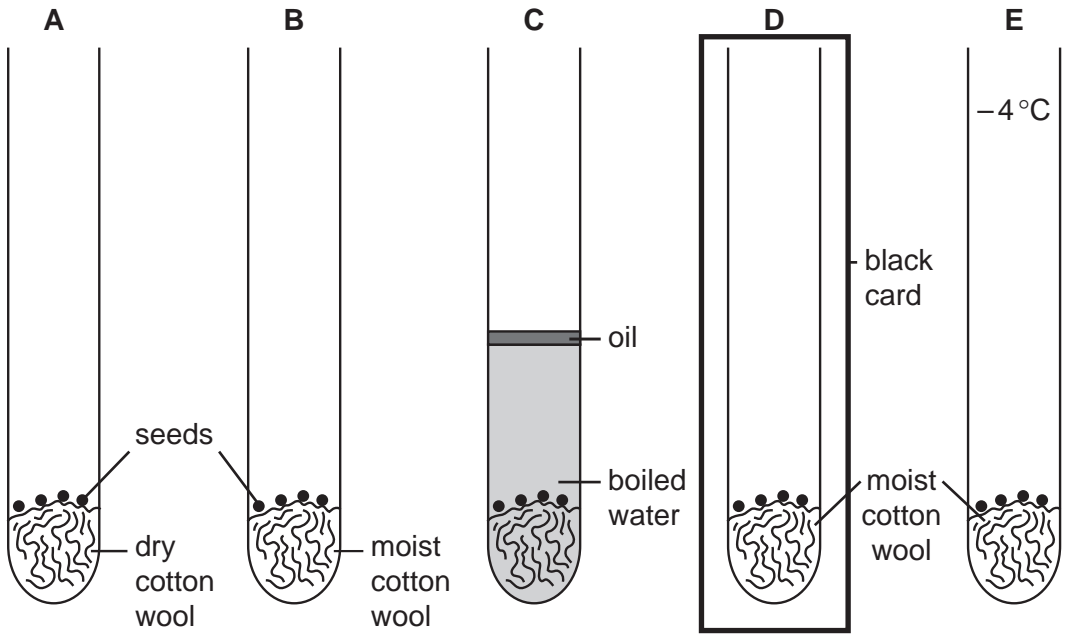

Fig. 4.1

(a) A student investigated the conditions needed for the germination of mustard seeds.

Fig. 4.1 shows the apparatus at the start of his experiment.

Tubes **A** to **E** were placed in the laboratory at room temperature. Tube **E** was placed in a freezer at –4 ºC.

(i) Which **one** of these factors should the student have kept the same for all of the tubes? Circle the correct answer.

age of seeds **amount of water** **temperature** [1]

(ii) After three days, the seeds in tubes **B** and **D** had germinated.

The seeds in all the other tubes had not germinated.

Use these results to deduce the conditions needed for the germination of mustard seeds.

.....

.....

.....

..... [3]

For Examiner's Use

(b) In a tropical rainforest, the trees often grow very closely together, which reduces the amount of light reaching the forest floor.

The seeds of many species of rainforest trees will not germinate unless they get plenty of light.

(i) Suggest why this is an advantage to the seedlings.

.....

..... [1]

(ii) In a separate experiment the student used seeds of rainforest trees.

State the tube in Fig. 4.1 in which the result would differ from those he obtained for mustard seeds.

..... [1]

(c) **(i)** Tropical rainforests have a very large number of different plant species.

Suggest how this could lead to a high species diversity of animals in tropical rainforests.

.....

.....

.....

..... [2]

(ii) When rainforests are cut down, species diversity is reduced.

Explain how else cutting down rainforests may damage the environment.

.....

.....

.....

..... [3]

For Examiner's Use

5 Some fuels are listed below.

animal dung **coal** **methane** **wood**

(a) (i) State **one** fuel from the list which is an example of a fossil fuel.

Explain your answer.

example of a fossil fuel .....

explanation .....

.....

..... [2]

(ii) The chemical formulae of some substances which can be used as fuels are shown below.

C_2H_6O H_2 CO C_2H_2 C

Explain which **one** of these formulae represents one molecule of a *hydrocarbon*.

.....

.....

..... [2]

(b) At an oil refinery, useful products are separated from petroleum (crude oil).

Complete the sentences by choosing terms from the list below.

boiling points **colours** **catalytic cracking** **filtration**

filtered **fractional distillation** **heated** **stirred**

The process used to separate petroleum into useful products is called

..... .

In this process, petroleum is ..... .

Different products separate because they have different

..... . [3]

For Examiner's Use

(c) A student suggested that when the liquid fuel ethanol is burned, carbon dioxide gas should be produced.

Fig. 5.1 shows apparatus which he used to find out if this was true.

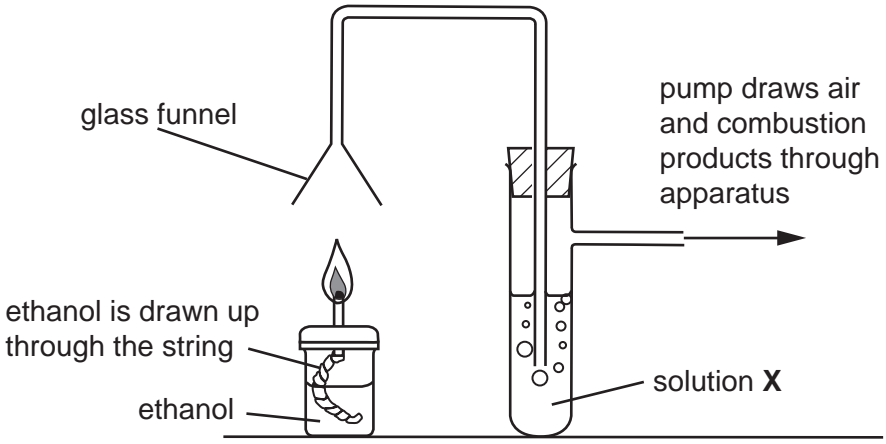

Fig. 5.1

(i) Solution **X** is used to test for carbon dioxide.

Name solution **X**, and describe what would be observed if the combustion of ethanol does produce carbon dioxide.

solution **X** .....

observation .....

..... [2]

(ii) Explain why the combustion of ethanol is an example of an oxidation reaction.

.....

..... [1]

For Examiner's Use

6

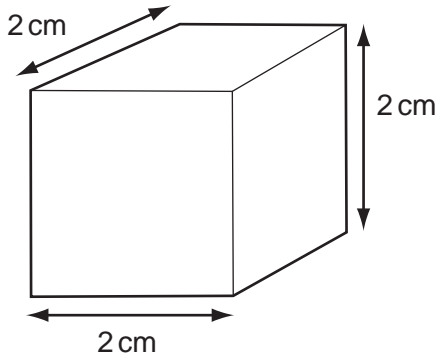

Fig. 6.1

Fig. 6.1 shows a cube.

(a) **(i)** Name a suitable piece of apparatus for measuring the length of the cube.

..... [1]

(ii) Calculate the volume of the cube. ..... cm^3 [1]

(iii) The mass of the cube is 21.6 g.

Calculate the density of the cube.

State the formula that you use and show your working.

formula

working

..... g/cm^3 [2]

For Examiner's Use

(b) The solid cube is made up of very small particles.

Fig. 6.2 shows their arrangement.

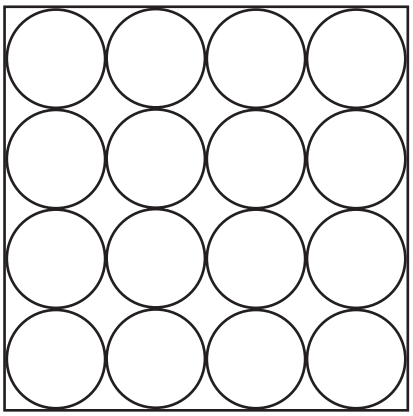

Fig. 6.2

Complete the diagrams below to show the arrangement of particles in a liquid and in a gas.

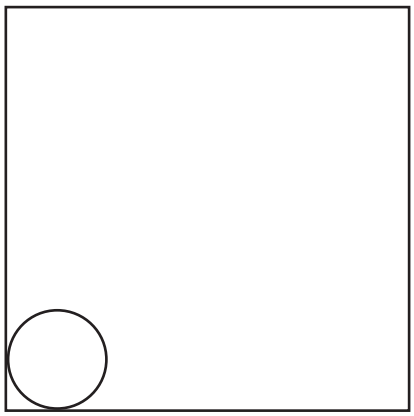

liquid

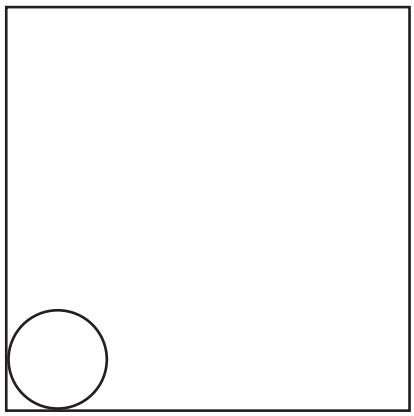

gas

[2]

(c) **(i)** Explain, in terms of particles, why a solid expands when heated.

.....

..... [1]

(ii) Describe **one** problem caused by a solid metal expanding when it gets hot.

.....

.....

..... [2]

For Examiner's Use

7 When magnesium metal reacts with dilute hydrochloric acid, a soluble salt and a gas are produced.

(a) Complete the **word** chemical equation for the reaction between magnesium and hydrochloric acid.

magnesium	+	hydrochloric acid	→		+	

[2]

(b)

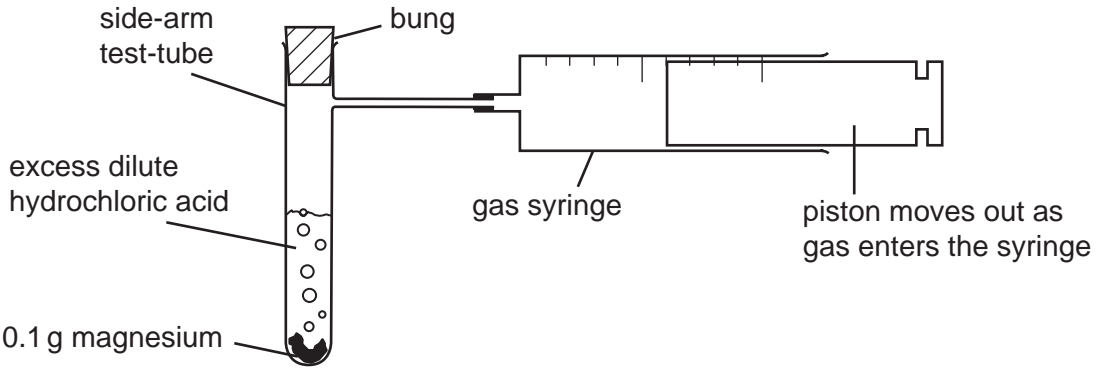

Fig. 7.1

A student used the apparatus in Fig. 7.1 to investigate the rate of this reaction.

The student dropped the magnesium into the acid contained in the side-arm test-tube and put in the bung.

A stopwatch was used to time how long it took for the gas syringe to fill with gas.

The student carried out two experiments and the results are shown in Table 7.1.

Table 7.1

experiment	time taken to collect 100 cm^3 of gas / seconds
1	45
2	31

(i) Explain how the results show that the rate of reaction in experiment **2** was higher than that in experiment **1**.

.....

..... [1]

For Examiner's Use

(ii) Suggest **two** ways in which the rate of reaction between magnesium and dilute hydrochloric acid could be increased.

1 .....

.....

2 .....

..... [2]

(iii) Sodium is an alkali metal in Group 1 of the Periodic Table.

Explain why the student must not attempt the experiment shown in Fig. 7.1 using sodium instead of magnesium.

.....

.....

..... [2]

For Examiner's Use

8 **(a)** A torch (flash light) contains two cells providing a total voltage of 3.0 V across the lamp. When the torch is lit, the current flowing through the lamp is 0.3 A.

(i) Calculate the resistance of the lamp.

State the formula that you use, show your working, and state the units of resistance.

formula

working

..... [3]

(ii)

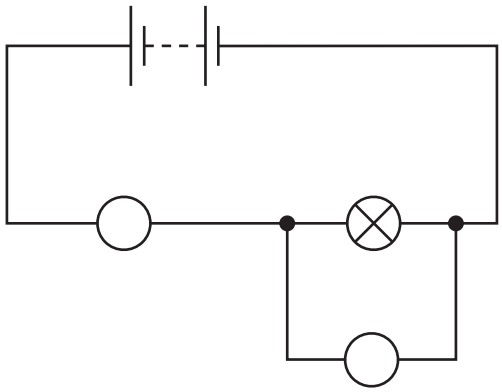

Fig. 8.1

To measure the current through the lamp and the voltage across the lamp, the student set up the circuit in Fig. 8.1.

Write the letters **A** and **V** in the two circles on the diagram to show the correct positions of the ammeter (**A**) and voltmeter (**V**). [1]

For Examiner's Use

(b) Complete the sentences below to describe the energy changes which take place when the torch is used.

Choose from the words given.

chemical	**electrical**	**heat**	**kinetic**
light	**nuclear**	**potential**	**sound**

Energy is stored in the cells as ..... energy. This is changed into ..... energy which passes through the lamp. The useful energy output from the lamp is ..... energy, but much energy is wasted as ..... energy. [4]

For Examiner's Use

9

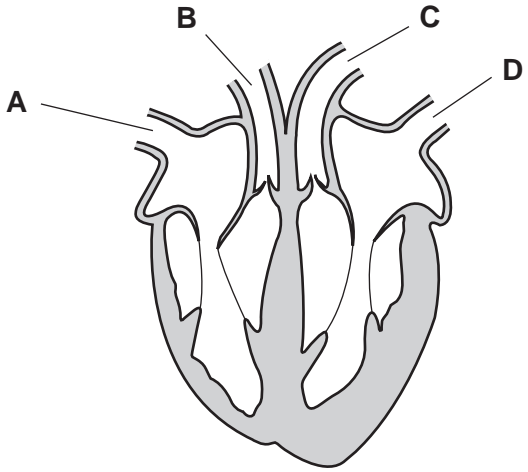

Fig. 9.1

Fig. 9.1 shows a section through a human heart seen from the front.

(a) **(i)** The walls of the heart are made of cardiac muscle.

Describe the function of the cardiac muscle in the heart.

.....

.....

..... [2]

(ii) State the name of the blood vessels that supply the cardiac muscle with oxygen.

..... [1]

(iii) Give the letters of the **two** labelled blood vessels in Fig. 9.1 that contain oxygenated blood.

..... and ..... [1]

(b) Plants also have transport systems in which liquids flow through vessels. However, they do not have a heart.

Instead, transpiration pulls water up through the plant.

(i) Explain what is meant by the term *transpiration*.

.....

.....

..... [2]

(ii) Name the vessels through which water travels up a plant.

..... [1]

BLANK PAGE

DATA SHEET
The Periodic Table of the Elements

Group I	Group II											Group III	Group IV	Group V	Group VI	Group VII	Group 0
							1 **H** Hydrogen 1										4 **He** Helium 2
7 **Li** Lithium 3	9 **Be** Beryllium 4											11 **B** Boron 5	12 **C** Carbon 6	14 **N** Nitrogen 7	16 **O** Oxygen 8	19 **F** Fluorine 9	20 **Ne** Neon 10
23 **Na** Sodium 11	24 **Mg** Magnesium 12											27 **Al** Aluminium 13	28 **Si** Silicon 14	31 **P** Phosphorus 15	32 **S** Sulfur 16	35.5 **Cl** Chlorine 17	40 **Ar** Argon 18
39 **K** Potassium 19	40 **Ca** Calcium 20	45 **Sc** Scandium 21	48 **Ti** Titanium 22	51 **V** Vanadium 23	52 **Cr** Chromium 24	55 **Mn** Manganese 25	56 **Fe** Iron 26	59 **Co** Cobalt 27	59 **Ni** Nickel 28	64 **Cu** Copper 29	65 **Zn** Zinc 30	70 **Ga** Gallium 31	73 **Ge** Germanium 32	75 **As** Arsenic 33	79 **Se** Selenium 34	80 **Br** Bromine 35	84 **Kr** Krypton 36
85 **Rb** Rubidium 37	88 **Sr** Strontium 38	89 **Y** Yttrium 39	91 **Zr** Zirconium 40	93 **Nb** Niobium 41	96 **Mo** Molybdenum 42	**Tc** Technetium 43	101 **Ru** Ruthenium 44	103 **Rh** Rhodium 45	106 **Pd** Palladium 46	108 **Ag** Silver 47	112 **Cd** Cadmium 48	115 **In** Indium 49	119 **Sn** Tin 50	122 **Sb** Antimony 51	128 **Te** Tellurium 52	127 **I** Iodine 53	131 **Xe** Xenon 54
133 **Cs** Caesium 55	137 **Ba** Barium 56	139 **La** Lanthanum 57 *	178 **Hf** Hafnium 72	181 **Ta** Tantalum 73	184 **W** Tungsten 74	186 **Re** Rhenium 75	190 **Os** Osmium 76	192 **Ir** Iridium 77	195 **Pt** Platinum 78	197 **Au** Gold 79	201 **Hg** Mercury 80	204 **Tl** Thallium 81	207 **Pb** Lead 82	209 **Bi** Bismuth 83	**Po** Polonium 84	**At** Astatine 85	**Rn** Radon 86
Fr Francium 87	226 **Ra** Radium 88	227 **Ac** Actinium 89 †															

140 **Ce** Cerium 58	141 **Pr** Praseodymium 59	144 **Nd** Neodymium 60	**Pm** Promethium 61	150 **Sm** Samarium 62	152 **Eu** Europium 63	157 **Gd** Gadolinium 64	159 **Tb** Terbium 65	162 **Dy** Dysprosium 66	165 **Ho** Holmium 67	167 **Er** Erbium 68	169 **Tm** Thulium 69	173 **Yb** Ytterbium 70	175 **Lu** Lutetium 71
232 **Th** Thorium 90	**Pa** Protactinium 91	238 **U** Uranium 92	**Np** Neptunium 93	**Pu** Plutonium 94	**Am** Americium 95	**Cm** Curium 96	**Bk** Berkelium 97	**Cf** Californium 98	**Es** Einsteinium 99	**Fm** Fermium 100	**Md** Mendelevium 101	**No** Nobelium 102	**Lr** Lawrencium 103

*58-71 Lanthanoid series
†90-103 Actinoid series

Key

a	
X	
b	

a = relative atomic mass
X = atomic symbol
b = proton (atomic) number

The volume of one mole of any gas is 24 dm^3 at room temperature and pressure (r.t.p.).

Permission to reproduce items where third-party owned material protected by copyright is included has been sought and cleared where possible. Every reasonable effort has been made by the publisher (UCLES) to trace copyright holders, but if any items requiring clearance have unwittingly been included, the publisher will be pleased to make amends at the earliest possible opportunity.

University of Cambridge International Examinations is part of the Cambridge Assessment Group. Cambridge Assessment is the brand name of University of Cambridge Local Examinations Syndicate (UCLES), which is itself a department of the University of Cambridge.

© UCLES 2010