www.XtremePapers.com

UNIVERSITY OF CAMBRIDGE INTERNATIONAL EXAMINATIONS
International General Certificate of Secondary Education

COMBINED SCIENCE **0653/01**

Paper 1 Multiple Choice **October/November 2009**

45 minutes

Additional Materials: Multiple Choice Answer Sheet
Soft clean eraser
Soft pencil (type B or HB is recommended)

READ THESE INSTRUCTIONS FIRST

Write in soft pencil.
Do not use staples, paper clips, highlighters, glue or correction fluid.
Write your name, Centre number and candidate number on the Answer Sheet in the spaces provided unless this has been done for you.

There are **forty** questions on this paper. Answer **all** questions. For each question there are four possible answers **A**, **B**, **C** and **D**.
Choose the **one** you consider correct and record your choice in **soft pencil** on the separate Answer Sheet.

Read the instructions on the Answer Sheet very carefully.

Each correct answer will score one mark. A mark will not be deducted for a wrong answer.
Any rough working should be done in this booklet.
A copy of the Periodic Table is printed on page 20.

This document consists of **19** printed pages and **1** blank page.

IB09 11_0653_01/2RP
© UCLES 2009

UNIVERSITY of CAMBRIDGE
International Examinations

[Turn over

1

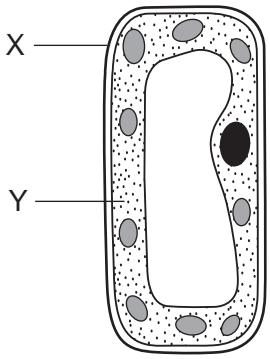

The diagram shows a plant cell.

Which are represented by X and Y?

	X	Y
A	cell membrane	cell wall
B	cell membrane	cytoplasm
C	cell wall	cytoplasm
D	cell wall	cell membrane

2 Which substance can enter a living cell by diffusion?

A carbon dioxide

B cellulose

C protein

D starch

3 Which part of blood contains haemoglobin?

A plasma

B platelets

C red blood cells

D white blood cells

© UCLES 2009

4

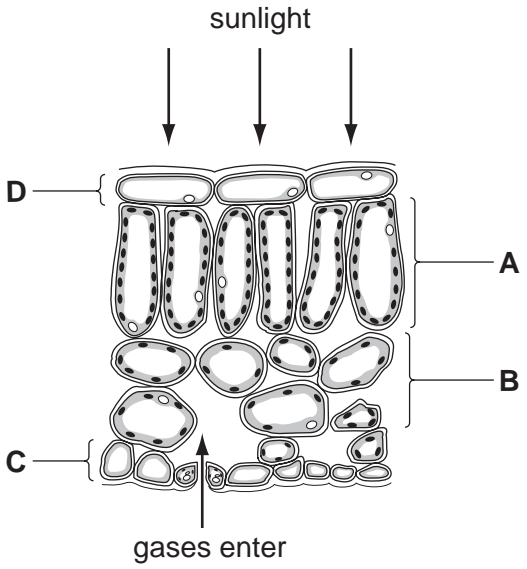

The diagram shows some cells in a leaf of a green plant.

In which layer of cells does most photosynthesis occur?

5 What is the **main** function of the front teeth?

A crushing

B cutting

C grinding

D tearing

6

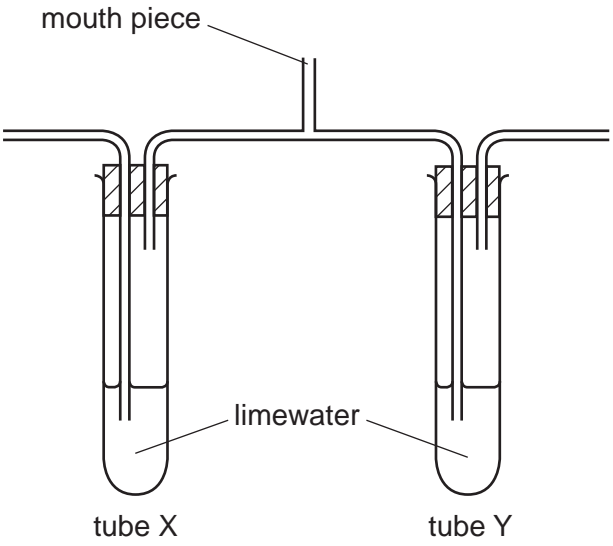

The diagram shows apparatus at the start of a breathing experiment.

A person breathes in and out through the mouth piece for a short time.

Which row in the table shows the results?

	limewater in tube X	limewater in tube Y
A	goes cloudy	goes cloudy
B	goes cloudy	stays clear
C	stays clear	goes cloudy
D	stays clear	stays clear

7 What is the correct sequence when the nervous system responds to a stimulus?

A stimulus → central nervous system → receptor → effector → response

B stimulus → effector → central nervous system → receptor → response

C stimulus → effector → receptor → central nervous system → response

D stimulus → receptor → central nervous system → effector → response

8 Which cells are produced by fertilisation?

A gametes that are genetically different from the parents

B gametes that are genetically identical to the parents

C zygotes that are genetically different from the parents

D zygotes that are genetically identical to the parents

© UCLES 2009

9

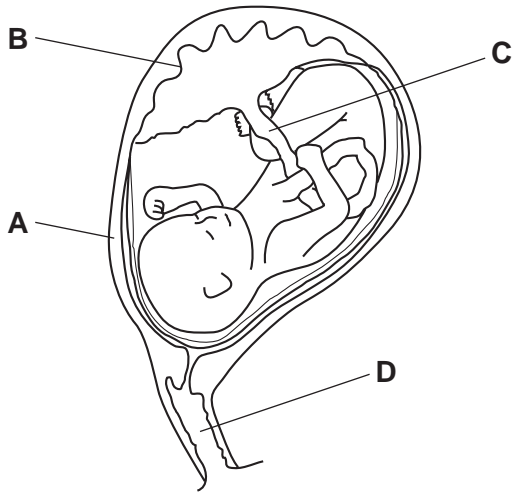

The diagram shows a developing fetus.

Where does gaseous exchange between the fetus and its mother occur?

10

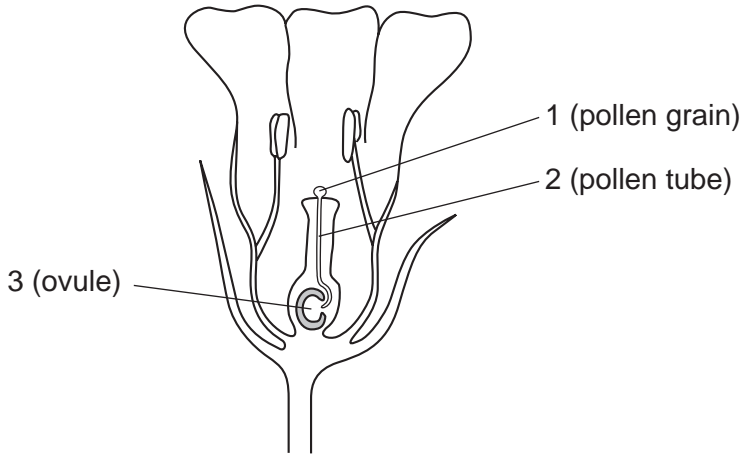

The diagram shows a flower just before fertilisation.

Where are the male and female gametes?

	male gamete	female gamete
A	1	3
B	2	3
C	3	1
D	3	2

11 In an experiment the tails of two mice were cut off before mating. The tails of their offspring were also removed before they produced offspring. This was repeated for many generations. All the offspring had tails when they were born.

Why were mice always born with tails?

A Asexual reproduction does not produce new varieties.

B Genes are not passed on from parents to offspring.

C The results of asexual reproduction are not predictable.

D Variation due to the environment is not inherited.

12 What describes a population?

A all the animals and plants in a community

B all the animals in a community

C all members of the same species in a community

D all the plants in a community

13 Tropical rainforests have a high species diversity.

What does this mean?

A Each species in the rainforest depends on many other species.

B Each species in the rainforest shows great variation.

C Rainforests contain large numbers of organisms.

D Rainforests contain many different types of organisms.

14 Two liquids are separated by fractional distillation.

This is possible because the liquids differ in their

A colour.

B density.

C solubility in water.

D boiling point.

© UCLES 2009

15 An atom has the symbol $^{12}_{6}X$.

Which diagram shows the arrangement of the electrons in this atom?

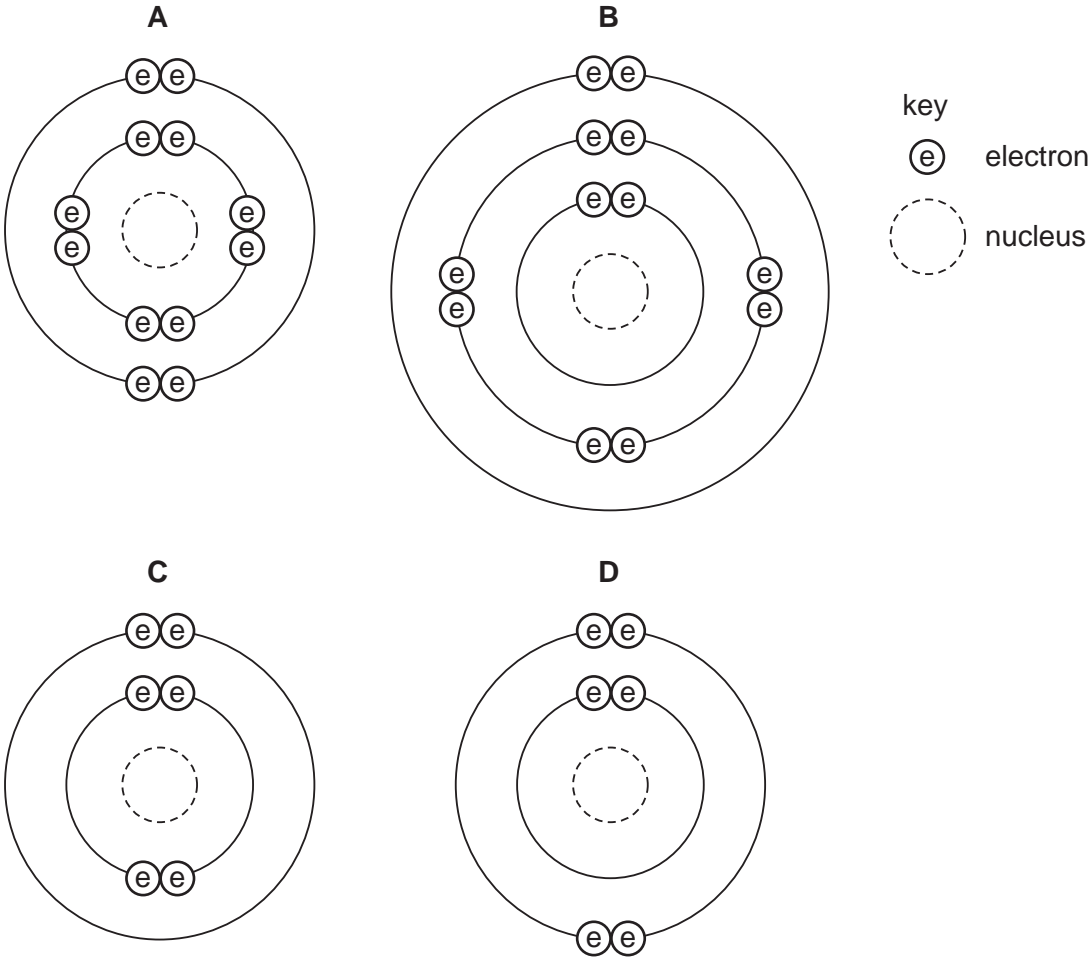

16 The atoms of three elements have the symbols $_{8}X$, $_{9}Y$ and $_{10}Z$.

Which types of bond form between these elements?

	X and Y	Y and Z
A	covalent	covalent
B	covalent	none
C	ionic	ionic
D	ionic	none

17

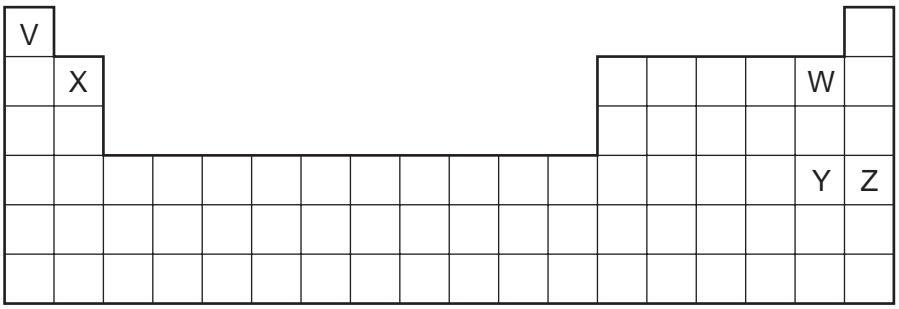

The diagram shows an outline of the Periodic Table.

Which two elements have similar chemical properties?

A V and W **B** V and X **C** W and Y **D** Y and Z

18 How many atoms of metals and of non-metals are shown in the formula Na_2SO_4?

	atoms of metals	atoms of non-metals
A	1	1
B	1	2
C	2	4
D	2	5

19

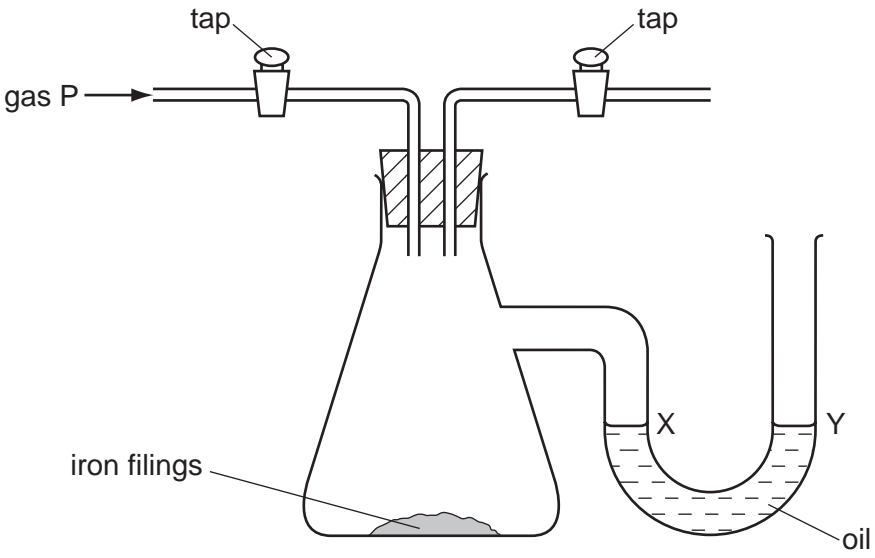

The diagram shows an experiment on the rusting of iron.

The vessel is filled with gas P, the taps are closed and the apparatus is then left for a week.

The experiment is repeated four times with different gases. Any pressure change is shown by changes in the oil levels X and Y.

Which pressure change occurs?

	gas P	pressure change
A	damp nitrogen	increase
B	damp oxygen	decrease
C	dry nitrogen	decrease
D	dry oxygen	increase

20

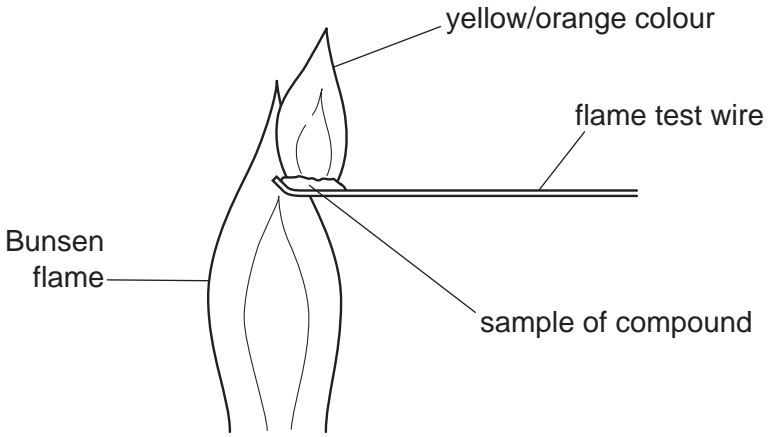

The diagram shows the result of a flame test.

Which element is present in the compound?

A silicon

B silver

C sodium

D sulfur

21 Which gas, present in the exhaust gases from a motor car, is **not** a pollutant?

A carbon monoxide

B nitrogen

C nitrogen oxide

D sulfur dioxide

22 The Group II element strontium, Sr, is above calcium in the reactivity series.

Which of the substances shown in the table react with dilute hydrochloric acid to form a flammable gas?

	strontium powder	strontium oxide	strontium hydroxide	strontium carbonate
A	✓	✓	✓	✗
B	✓	✗	✗	✓
C	✓	✗	✗	✗
D	✗	✗	✗	✓

© UCLES 2009

23

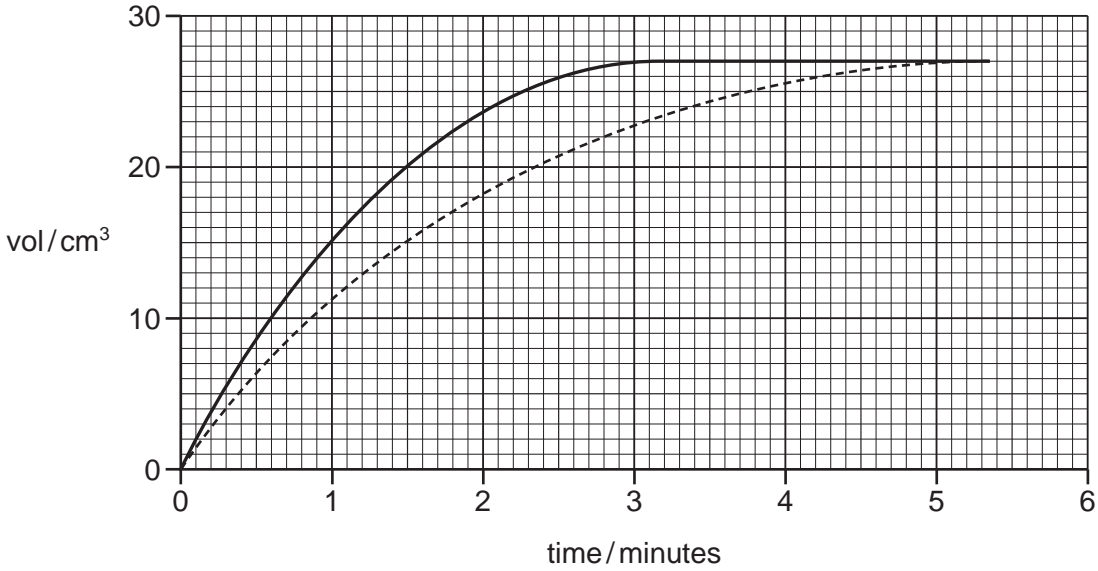

The solid line on the graph shows the volume of gas given off as calcium carbonate reacts with dilute hydrochloric acid.

Which change to the conditions gives the results shown by the dotted line?

A Decrease the temperature of the acid.

B Decrease the size of the calcium carbonate pieces.

C Increase the concentration of the acid.

D Increase the mass of the calcium carbonate pieces.

24 Which element is purified by using electrolysis?

A chlorine

B copper

C iron

D zinc

25

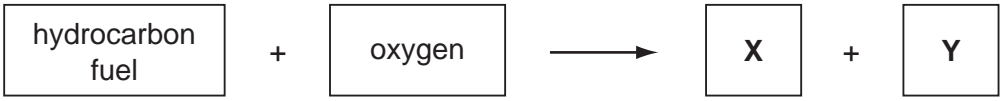

A hydrocarbon fuel is burned completely.

What are the products of this reaction?

	X	Y
A	CO	H_2
B	CO	H_2O
C	CO_2	H_2
D	CO_2	H_2O

26 Simple hydrocarbons are used to make plastics.

Which terms apply to these simple hydrocarbons?

	the bonds in their molecules are	they are called
A	covalent	monomers
B	covalent	polymers
C	ionic	monomers
D	ionic	polymers

27 Which statement defines a hydrocarbon?

A a compound that burns to form carbon dioxide and water

B a compound that contains carbon and hydrogen only

C a compound that is contained in fossil fuels

D a compound that only contains single bonds

© UCLES 2009

28 A stopwatch is used to time an athlete running 100 m. The timekeeper forgets to reset the watch to zero before using it to time another athlete running 100 m.

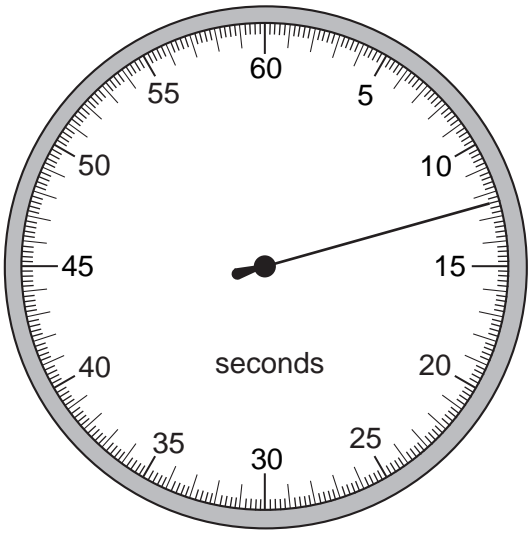

stopwatch at end of first athlete's run

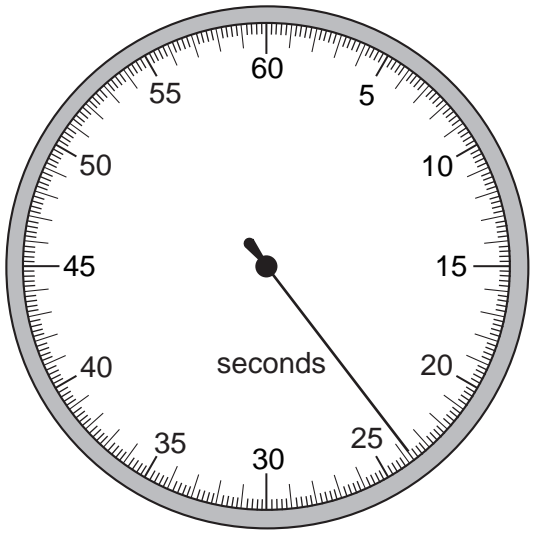

stopwatch at end of second athlete's run

How long does the second athlete take to run 100 m?

A 11.2 s **B** 11.4 s **C** 12.4 s **D** 23.8 s

29 Which property of a body can be measured in newtons?

A density

B mass

C volume

D weight

30

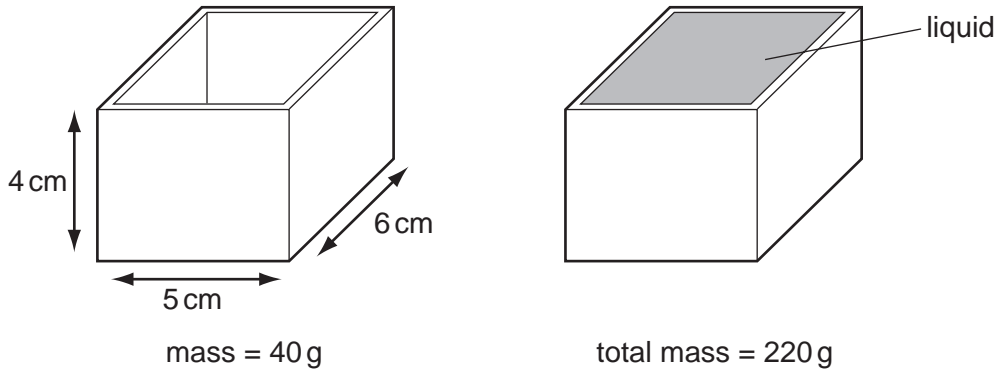

The diagrams show a rectangular box with inside measurements of 5 cm × 6 cm × 4 cm.

The box has a mass of 40 g when empty. When filled with a liquid it has a total mass of 220 g.

What is the density of the liquid?

A $\frac{220}{(5 \times 6 \times 4)}$ g / cm^3

B $\frac{(220 - 40)}{(5 \times 6 \times 4)}$ g / cm^3

C $\frac{(5 \times 6 \times 4)}{220}$ g / cm^3

D $\frac{(5 \times 6 \times 4)}{(220 - 40)}$ g / cm^3

31

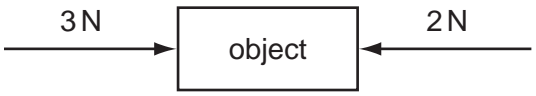

The object in the diagram is acted upon by the two forces shown.

What is the effect of these forces?

A The object moves to the left with constant speed.

B The object moves to the left with constant acceleration.

C The object moves to the right with constant speed.

D The object moves to the right with constant acceleration.

32

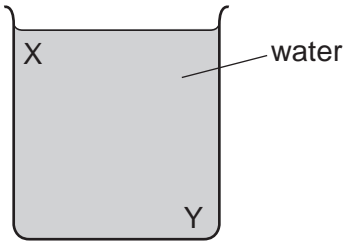

A beaker contains water at room temperature.

How could a convection current be set up in the water?

A cool the water at X

B cool the water at Y

C stir the water at X

D stir the water at Y

33

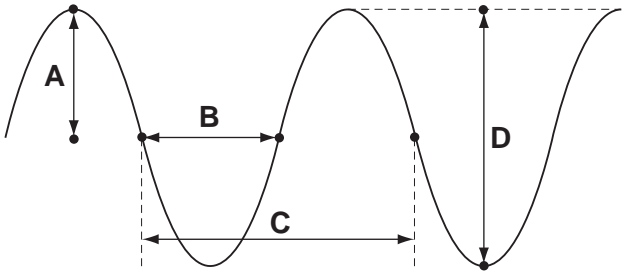

The drawing shows a wave.

Which labelled distance is the wavelength?

34

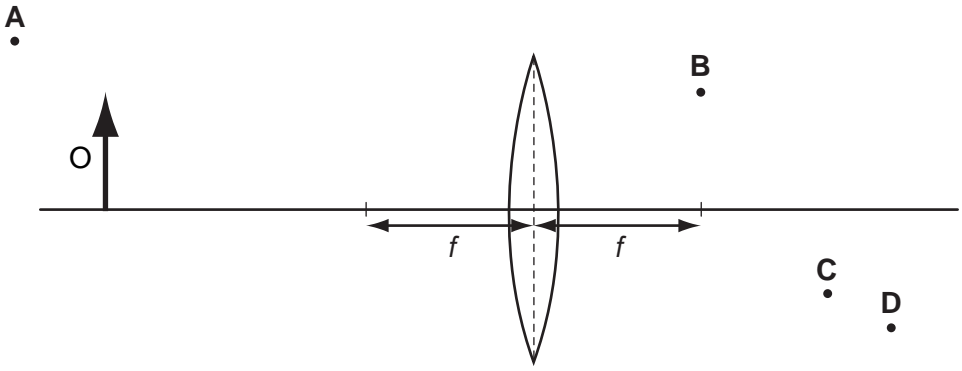

An object O is placed in front of a converging lens of focal length *f*.

At which point will the top of the image be seen?

35 A pupil measures the potential difference across a device and the current in it.

Which calculation gives the resistance of the device?

A current + potential difference

B current ÷ potential difference

C potential difference ÷ current

D potential difference × current

36

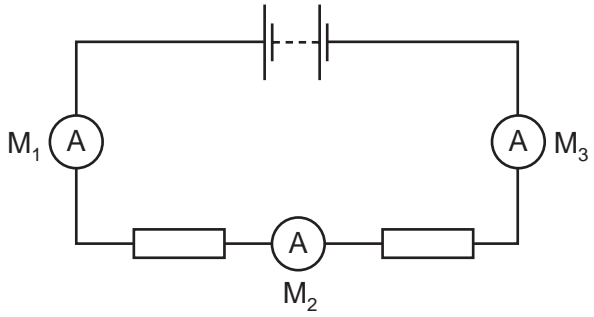

The diagram shows a battery connected to two identical resistors. Three ammeters M_1, M_2 and M_3 are connected in the circuit.

Meter M_1 reads 1.0 A.

What are the readings on M_2 and M_3?

	reading on M_2 / A	reading on M_3 / A
A	0.5	0.0
B	0.5	0.5
C	0.5	1.0
D	1.0	1.0

37

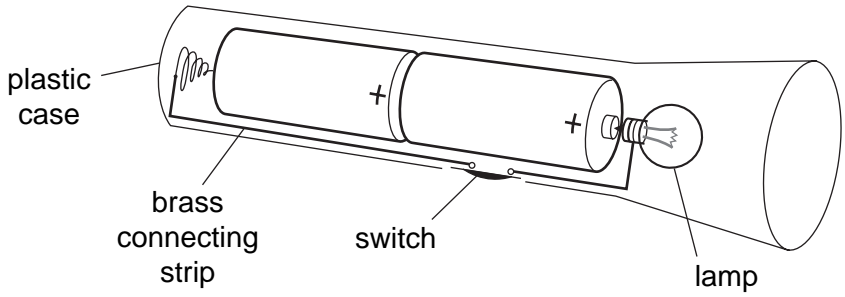

The diagram shows a torch containing two cells, a switch and a lamp.

What is the circuit diagram for the torch?

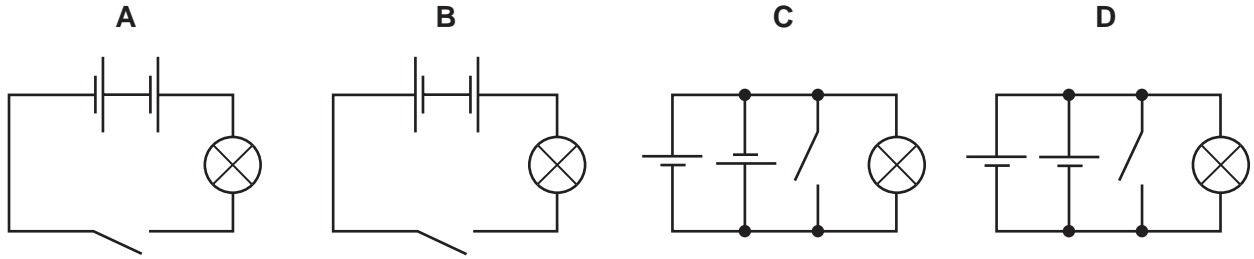

38 On a building site, the metal scaffolding is firmly embedded in the damp ground. A builder holds a mains-operated electric drill in one hand, and with his other hand holds on to the scaffolding.

The power cable of the drill is damaged where it enters the metal casing of the drill.

What danger does this present to the builder?

A A current could flow through the builder and electrocute him.

B A current in the scaffolding could heat it up and burn him.

C The large current could blow the fuse and damage the drill.

D The large current could make the motor spin too quickly.

39

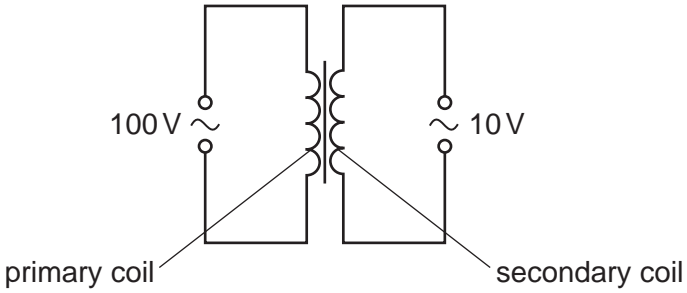

A transformer is to be used to provide a 10 V output from a 100 V supply.

What are suitable numbers of turns for the primary coil and for the secondary coil?

	number of turns on the primary coil	number of turns on the secondary coil
A	100	1000
B	200	110
C	400	490
D	800	80

40

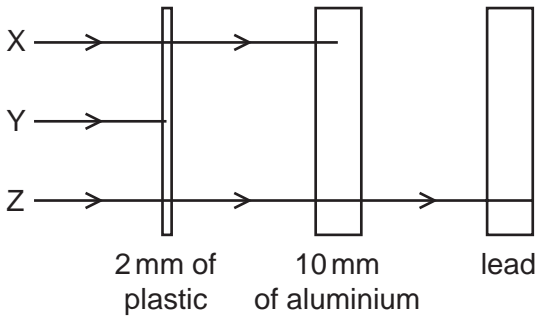

The diagram shows the paths of three different types of radiation, X, Y and Z.

Which row in the table correctly identifies X, Y and Z?

	X	Y	Z
A	alpha radiation	beta radiation	gamma radiation
B	beta radiation	alpha radiation	gamma radiation
C	beta radiation	gamma radiation	alpha radiation
D	gamma radiation	alpha radiation	beta radiation

BLANK PAGE

DATA SHEET
The Periodic Table of the Elements

Group I	Group II											Group III	Group IV	Group V	Group VI	Group VII	Group 0
							1 **H** Hydrogen 1										4 **He** Helium 2
7 **Li** Lithium 3	9 **Be** Beryllium 4											11 **B** Boron 5	12 **C** Carbon 6	14 **N** Nitrogen 7	16 **O** Oxygen 8	19 **F** Fluorine 9	20 **Ne** Neon 10
23 **Na** Sodium 11	24 **Mg** Magnesium 12											27 **Al** Aluminium 13	28 **Si** Silicon 14	31 **P** Phosphorus 15	32 **S** Sulfur 16	35.5 **Cl** Chlorine 17	40 **Ar** Argon 18
39 **K** Potassium 19	40 **Ca** Calcium 20	45 **Sc** Scandium 21	48 **Ti** Titanium 22	51 **V** Vanadium 23	52 **Cr** Chromium 24	55 **Mn** Manganese 25	56 **Fe** Iron 26	59 **Co** Cobalt 27	59 **Ni** Nickel 28	64 **Cu** Copper 29	65 **Zn** Zinc 30	70 **Ga** Gallium 31	73 **Ge** Germanium 32	75 **As** Arsenic 33	79 **Se** Selenium 34	80 **Br** Bromine 35	84 **Kr** Krypton 36
85 **Rb** Rubidium 37	88 **Sr** Strontium 38	89 **Y** Yttrium 39	91 **Zr** Zirconium 40	93 **Nb** Niobium 41	96 **Mo** Molybdenum 42	**Tc** Technetium 43	101 **Ru** Ruthenium 44	103 **Rh** Rhodium 45	106 **Pd** Palladium 46	108 **Ag** Silver 47	112 **Cd** Cadmium 48	115 **In** Indium 49	119 **Sn** Tin 50	122 **Sb** Antimony 51	128 **Te** Tellurium 52	127 **I** Iodine 53	131 **Xe** Xenon 54
133 **Cs** Caesium 55	137 **Ba** Barium 56	139 **La** Lanthanum 57 *	178 **Hf** Hafnium 72	181 **Ta** Tantalum 73	184 **W** Tungsten 74	186 **Re** Rhenium 75	190 **Os** Osmium 76	192 **Ir** Iridium 77	195 **Pt** Platinum 78	197 **Au** Gold 79	201 **Hg** Mercury 80	204 **Tl** Thallium 81	207 **Pb** Lead 82	209 **Bi** Bismuth 83	**Po** Polonium 84	**At** Astatine 85	**Rn** Radon 86
Fr Francium 87	226 **Ra** Radium 88	227 **Ac** Actinium 89 †															

140 **Ce** Cerium 58	141 **Pr** Praseodymium 59	144 **Nd** Neodymium 60	**Pm** Promethium 61	150 **Sm** Samarium 62	152 **Eu** Europium 63	157 **Gd** Gadolinium 64	159 **Tb** Terbium 65	162 **Dy** Dysprosium 66	165 **Ho** Holmium 67	167 **Er** Erbium 68	169 **Tm** Thulium 69	173 **Yb** Ytterbium 70	175 **Lu** Lutetium 71
232 **Th** Thorium 90	**Pa** Protactinium 91	238 **U** Uranium 92	**Np** Neptunium 93	**Pu** Plutonium 94	**Am** Americium 95	**Cm** Curium 96	**Bk** Berkelium 97	**Cf** Californium 98	**Es** Einsteinium 99	**Fm** Fermium 100	**Md** Mendelevium 101	**No** Nobelium 102	**Lr** Lawrencium 103

*58-71 Lanthanoid series
†90-103 Actinoid series

Key

a	a = relative atomic mass
X	**X** = atomic symbol
b	b = proton (atomic) number

The volume of one mole of any gas is 24 dm^3 at room temperature and pressure (r.t.p.).

Permission to reproduce items where third-party owned material protected by copyright is included has been sought and cleared where possible. Every reasonable effort has been made by the publisher (UCLES) to trace copyright holders, but if any items requiring clearance have unwittingly been included, the publisher will be pleased to make amends at the earliest possible opportunity.

University of Cambridge International Examinations is part of the Cambridge Assessment Group. Cambridge Assessment is the brand name of University of Cambridge Local Examinations Syndicate (UCLES), which is itself a department of the University of Cambridge.