www.XtremePapers.com

UNIVERSITY OF CAMBRIDGE INTERNATIONAL EXAMINATIONS
International General Certificate of Secondary Education

**COMBINED SCIENCE** **0653/11**

Paper 1 Multiple Choice **October/November 2013**

**45 minutes**

Additional Materials: Multiple Choice Answer Sheet
Soft clean eraser
Soft pencil (type B or HB is recommended)

**READ THESE INSTRUCTIONS FIRST**

Write in soft pencil.
Do not use staples, paper clips, highlighters, glue or correction fluid.
Write your name, Centre number and candidate number on the Answer Sheet in the spaces provided unless this has been done for you.
DO **NOT** WRITE IN ANY BARCODES.

There are **forty** questions on this paper. Answer **all** questions. For each question there are four possible answers **A**, **B**, **C** and **D**.
Choose the **one** you consider correct and record your choice in **soft pencil** on the separate Answer Sheet.

**Read the instructions on the Answer Sheet very carefully.**

Each correct answer will score one mark. A mark will not be deducted for a wrong answer.
Any rough working should be done in this booklet.
A copy of the Periodic Table is printed on page 20.
Electronic calculators may be used.

This document consists of **18** printed pages and **2** blank pages.


© UCLES 2013

**1**

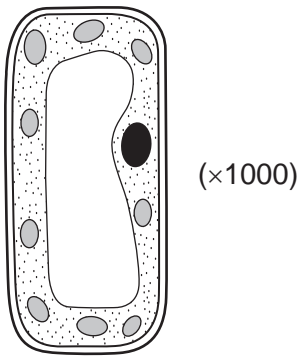

The plant cell in the diagram has a width of 30 mm when it is magnified by a microscope (magnification shown in brackets).

What is the actual width of the cell?

**A** 0.003 mm **B** 0.03 mm **C** 0.3 mm **D** 30 mm

**2**

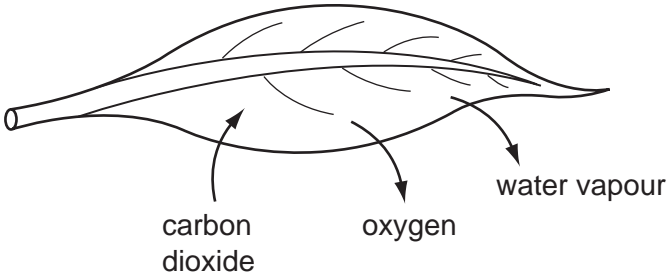

The diagram shows a leaf in sunlight and some of the substances that diffuse into and out of it.

Which of the following has a higher concentration outside the leaf than inside the leaf?

**A** carbon dioxide only

**B** carbon dioxide and oxygen

**C** oxygen and water vapour

**D** water vapour only

**3**

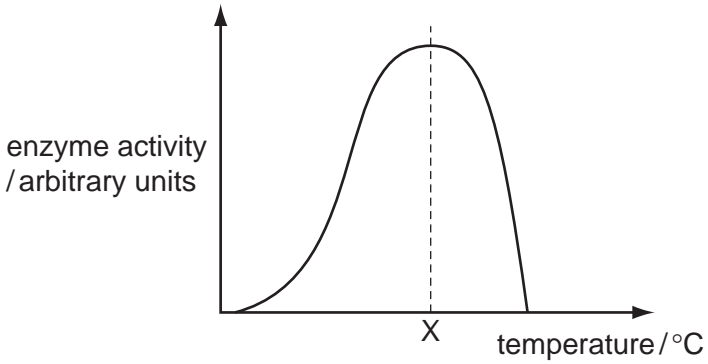

The diagram shows how the activity of an enzyme changes with temperature.

This enzyme works in the human body.

What is the most likely value of temperature X?

**A** 10 °C **B** 40 °C **C** 70 °C **D** 100 °C

**4** What must be present for photosynthesis to occur?

| | chlorophyll | light | oxygen | water |
|---|---|---|---|---|
| **A** | ✓ | ✓ | ✓ | ✓ |
| **B** | ✓ | ✓ | ✗ | ✓ |
| **C** | ✗ | ✓ | ✓ | ✗ |
| **D** | ✗ | ✗ | ✗ | ✓ |

key
✓ = is necessary
✗ = not necessary

**5**

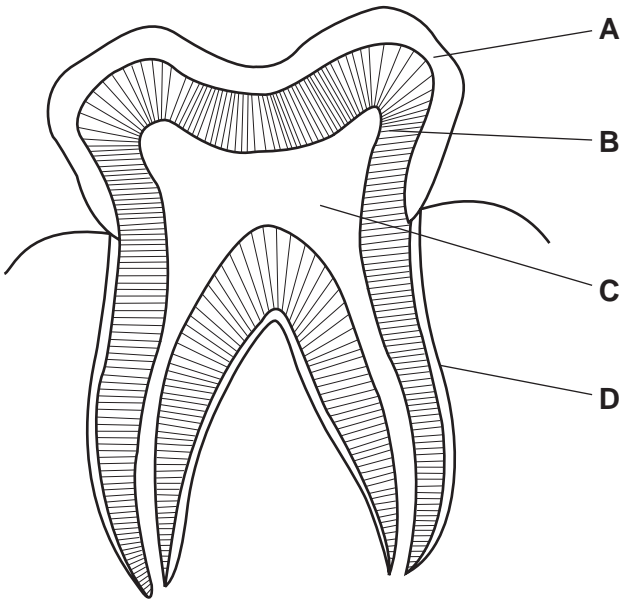

The diagram shows a section through a human tooth.

Which part is made of the hardest material?

**6** Which word equation represents aerobic respiration?

**A** carbon dioxide + water → glucose

**B** carbon dioxide + water → glucose + oxygen

**C** glucose → carbon dioxide + water

**D** glucose + oxygen → carbon dioxide + water

**7**

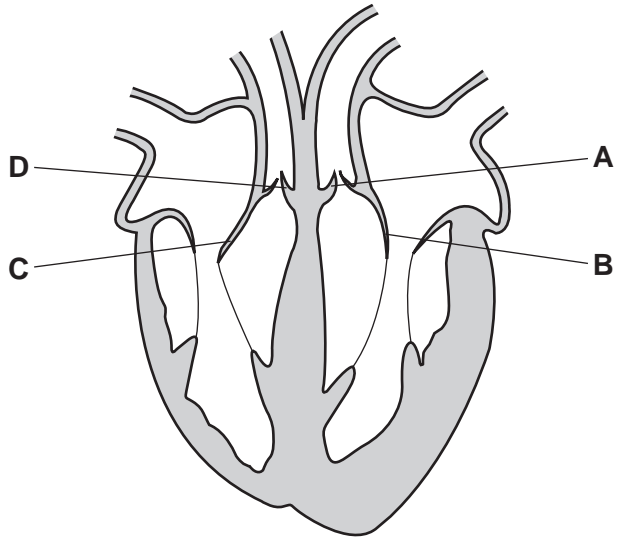

The diagram shows a section through the human heart.

Which structure is the tricuspid valve?

**8** A healthy plant has been in the light. A leaf is taken from it, decolourised and then tested with iodine solution.

What colour does the iodine solution become?

**A** black

**B** brick red

**C** green

**D** pale blue

**9**

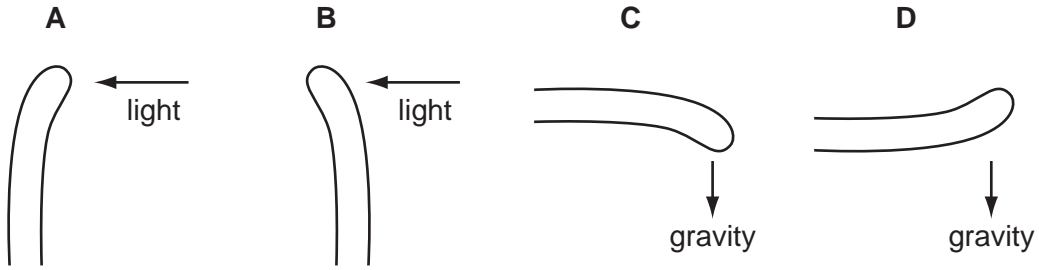

The diagrams show shoots of maize seedlings.

Which shoot shows a geotropic response in which it grows away from the stimulus?

**10**

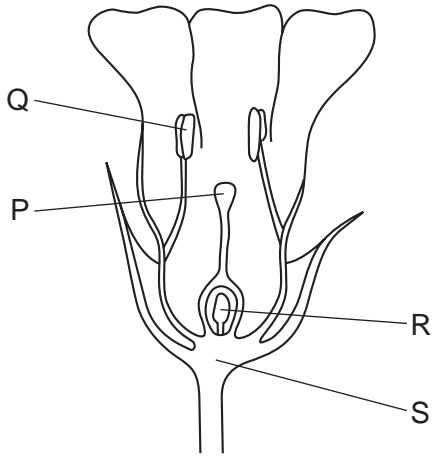

The diagram shows a section through a flower.

In which parts of the flower are pollen grains produced and received?

| | pollen grains produced | pollen grains received |
|---|---|---|
| **A** | P | S |
| **B** | Q | P |
| **C** | R | Q |
| **D** | S | R |

**11** How often is an egg usually released from the ovaries of a woman?

**A** once a week

**B** once every 14 days

**C** once every 28 days

**D** once every 9 months

**12**

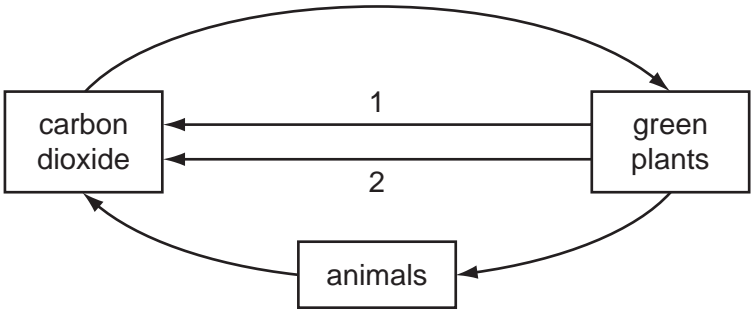

The diagram shows part of the carbon cycle.

What are processes 1 and 2?

**A** decomposition and respiration

**B** feeding and photosynthesis

**C** photosynthesis and decomposition

**D** respiration and feeding

**13** What is the effect of cutting down large numbers of trees?

**A** Flooding is less likely to occur.

**B** It increases the amount of carbon dioxide in the air.

**C** It increases the amount of methane in the air.

**D** It prevents the extinction of animal species.

**14** Which method of separation can be used to obtain pure water from aqueous potassium chloride?

**A** chromatography

**B** crystallisation

**C** distillation

**D** filtration

**15** Which reaction involves combustion?

**A** calcium carbonate $\rightarrow$ calcium oxide + carbon dioxide

**B** methane + oxygen $\rightarrow$ carbon dioxide + water

**C** sodium carbonate + hydrochloric acid $\rightarrow$ sodium chloride + water + carbon dioxide

**D** sodium hydroxide + hydrochloric acid $\rightarrow$ sodium chloride + water

© UCLES 2013

**16**

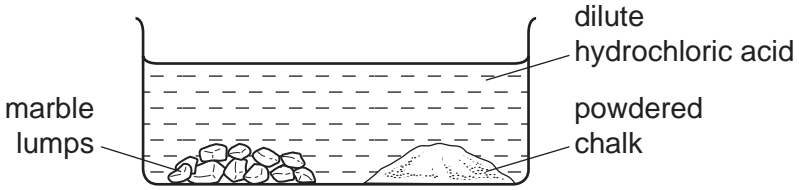

Marble and chalk are two forms of calcium carbonate.

The diagram shows equal masses of lumps of marble and powdered chalk placed in dilute hydrochloric acid.

The marble takes longer than the chalk to dissolve in the acid.

Why is this?

**A** Marble is more reactive than chalk.

**B** Marble is more soluble than chalk.

**C** The marble has the smaller surface area.

**D** The marble is more basic.

**17**

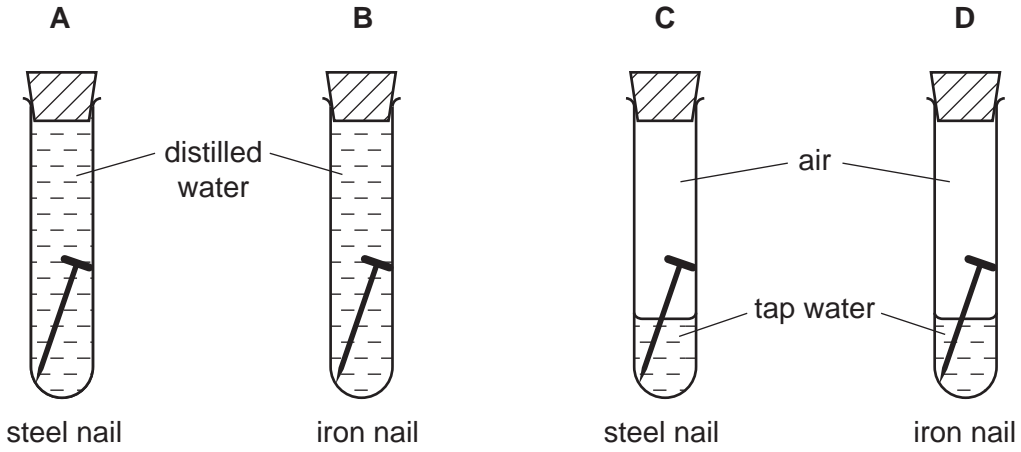

In which test-tube does rusting occur most quickly?

**18** The table shows the properties of four substances.

Which substance is an alkali?

| | solubility in water | reaction with an acid |
|---|---|---|
| **A** | insoluble | reacts |
| **B** | insoluble | does not react |
| **C** | soluble | reacts |
| **D** | soluble | does not react |

**19**

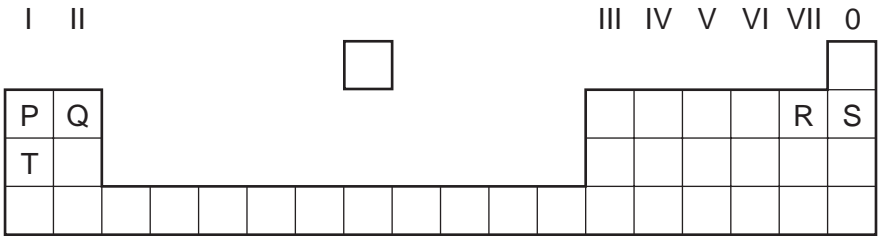

The positions of elements P, Q, R, S and T in the Periodic Table are shown.

The letters are not the symbols for the elements.

Which element forms an ionic compound with element P?

**A** Q **B** R **C** S **D** T

**20**

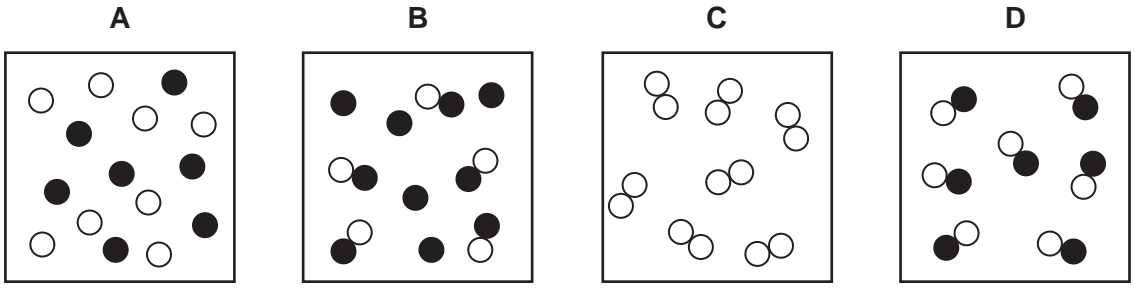

In the diagrams below, ● and ○ represent different atoms.

Which diagram represents molecules of a single compound?

**21**

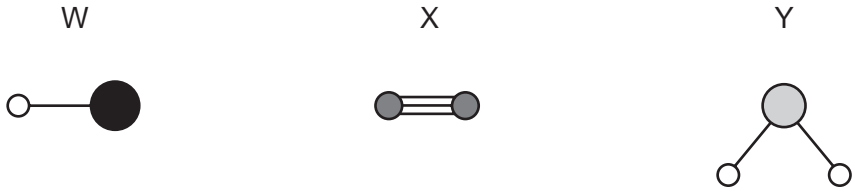

Molecules of W, X and Y are shown.

What are W, X and Y?

| | W | X | Y |
|---|---|---|---|
| **A** | hydrogen chloride | nitrogen | water |
| **B** | hydrogen chloride | water | nitrogen |
| **C** | nitrogen | hydrogen chloride | water |
| **D** | water | nitrogen | hydrogen chloride |

**22**

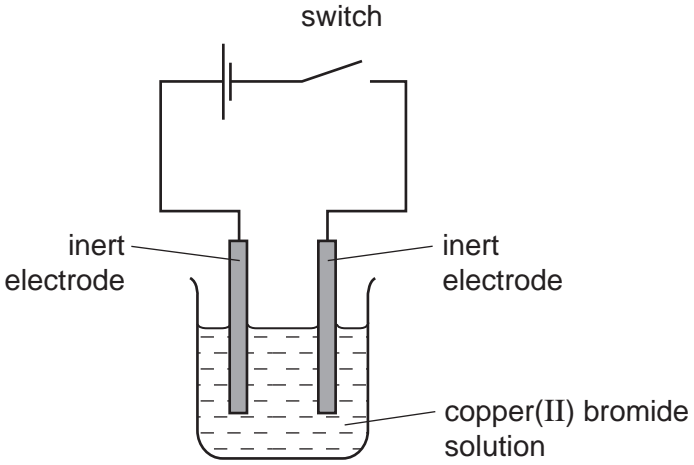

Copper(II) bromide can be electrolysed in the same way as copper(II) chloride.

Which row in the table correctly describes the products at the electrodes?

| | product at anode | product at cathode |
|---|---|---|
| **A** | brown liquid | brown-red solid |
| **B** | brown-red solid | brown liquid |
| **C** | colourless gas | brown-red solid |
| **D** | silvery solid | colourless gas |

**23** Metal X reacts rapidly with cold water.

Metal Y does not react with dilute hydrochloric acid.

Metal Y is obtained from its oxide by heating with carbon.

Which row shows the more reactive metal and the type of reaction which metal Y oxide undergoes when it is heated with carbon?

| | more reactive metal | type of reaction |
|---|---|---|
| **A** | X | oxidation |
| **B** | X | reduction |
| **C** | Y | oxidation |
| **D** | Y | reduction |

**24**

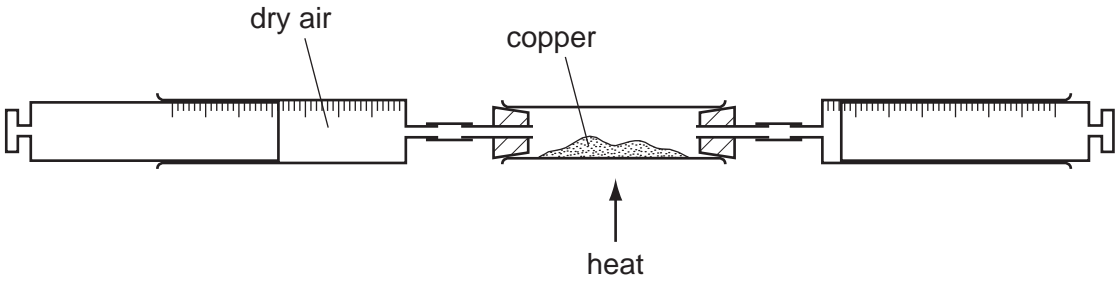

80 $cm^3$ of dry air is passed over hot copper until there is no further change in volume.

The volume of air decreases by 16 $cm^3$.

Which gas reacts with the copper?

**A** carbon dioxide

**B** nitrogen

**C** oxygen

**D** water vapour

**25**

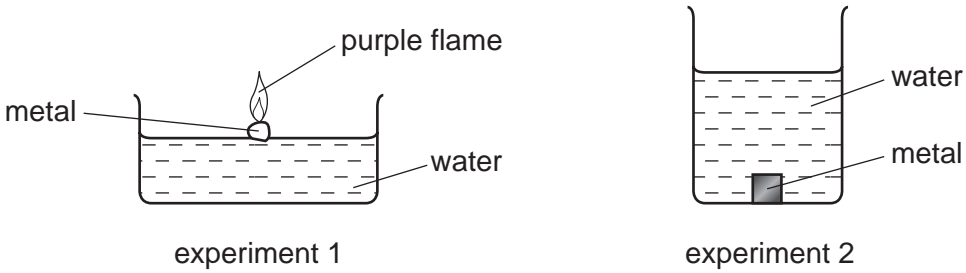

The diagram shows what happens when two metals are added to water.

What are the metals?

| | experiment 1 | experiment 2 |
|---|---|---|
| **A** | calcium | zinc |
| **B** | magnesium | copper |
| **C** | potassium | calcium |
| **D** | potassium | copper |

**26**

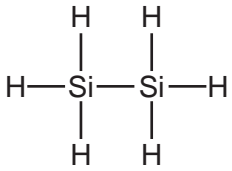

The diagram shows a molecule of a compound of silicon and hydrogen.

What is the molecular formula of this compound?

**A** $SiH_3$ **B** $SiH_4$ **C** $Si_2H_6$ **D** $Si_6H_2$

**27** A catalyst is a substance that ……1…… a reaction and is ……2…… at the end of the reaction.

Which words correctly complete gaps 1 and 2?

| | 1 | 2 |
|---|---|---|
| **A** | slows down | changed |
| **B** | slows down | unchanged |
| **C** | speeds up | changed |
| **D** | speeds up | unchanged |

**28**

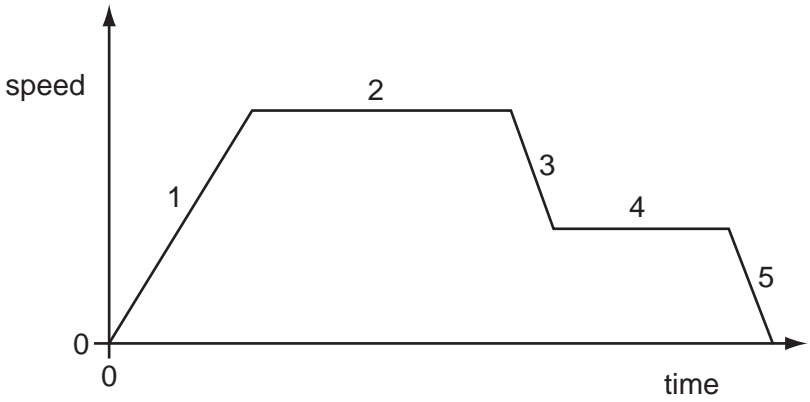

The speed / time graph for a car journey is shown.

During which two parts of the journey is the car moving at constant speed?

**A** 1 and 3 **B** 1 and 5 **C** 2 and 4 **D** 3 and 5

**29**

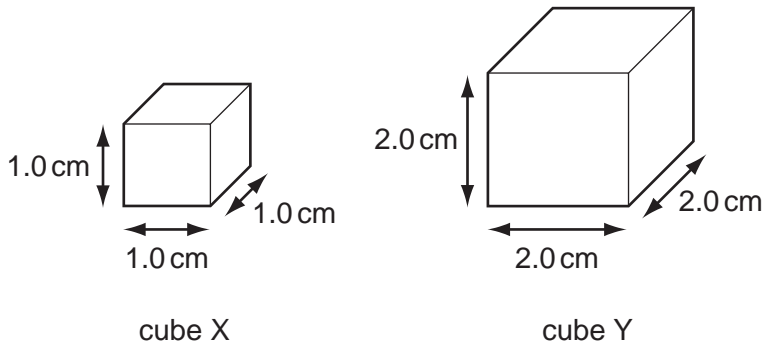

The diagram shows two cubes of different sizes made from the same substance.

Cube X has a density of $1.2\,g/cm^3$.

What is the density of cube Y?

**A** $1.2\,g/cm^3$ **B** $2.4\,g/cm^3$ **C** $4.8\,g/cm^3$ **D** $9.6\,g/cm^3$

**30** Weight lifting involves a number of different stages.

In which stage is **no** work being done on the weights?

**A**

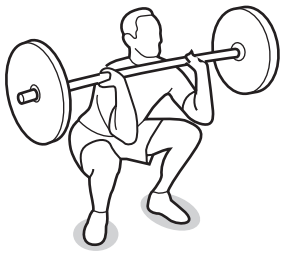

The weights are lifted
from the floor to the chest.

**B**

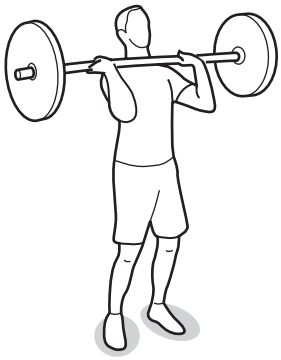

The weights are raised
as the lifter stands up.

**C**

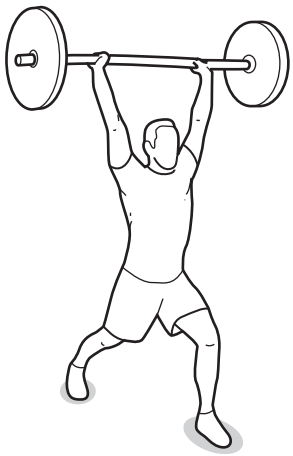

The weights are lifted
above the head.

**D**

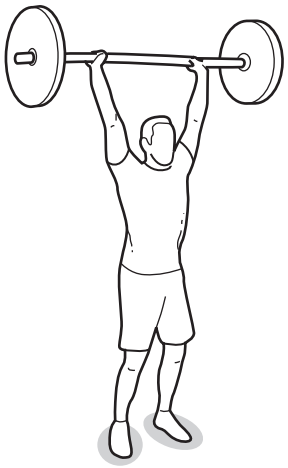

The weights are held
stationary above the head.

**31** A drop of liquid falls on a student's skin and evaporates quickly.

What is the effect on the skin and the reason for this effect?

**A** The skin cools because the most energetic molecules escape from the liquid.

**B** The skin cools because the most energetic molecules remain in the liquid.

**C** The skin warms because the most energetic molecules escape from the liquid.

**D** The skin warms because the most energetic molecules remain in the liquid.

**32** Benzene and glycerine are two substances.

The table gives the melting point and the boiling point of benzene and of glycerine.

| | melting point | boiling point |
|---|---|---|
| benzene | 5.4 °C | 80 °C |
| glycerine | 18 °C | 290 °C |

At which temperature will both benzene and glycerine be liquid?

**A** 0 °C **B** 50 °C **C** 100 °C **D** 150 °C

**33**

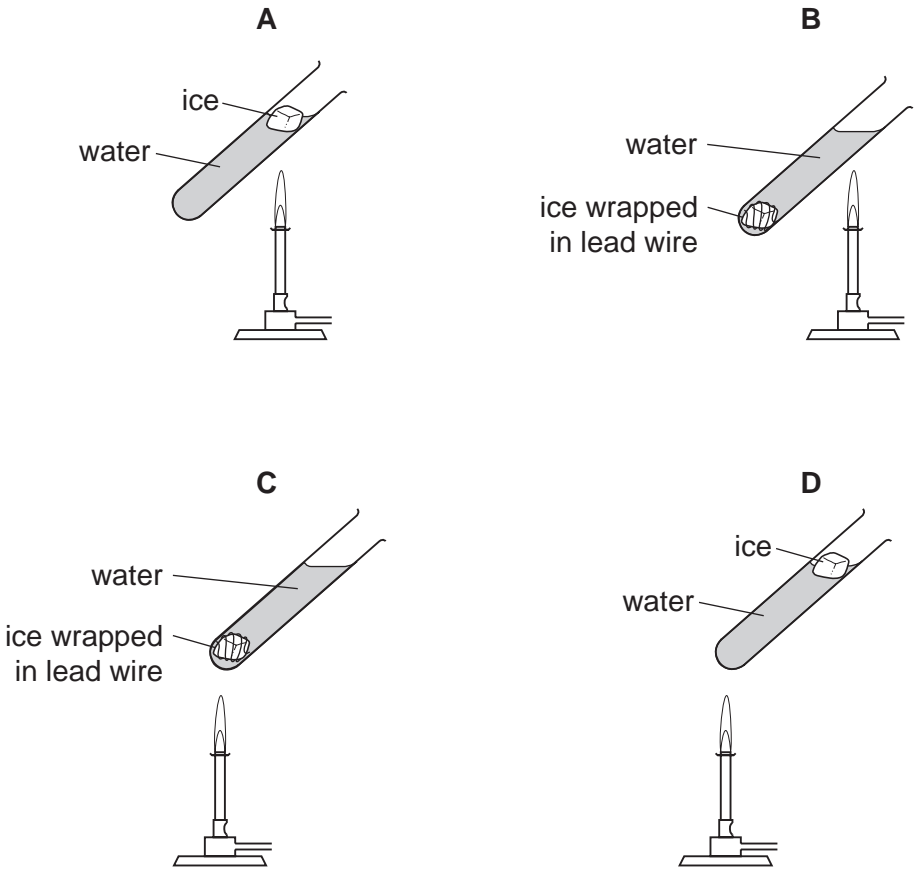

The diagrams show four identical pieces of ice that are heated in test-tubes of water. All four burners provide heat at the same rate.

In which test-tube does the ice take the longest time to melt?

**34**

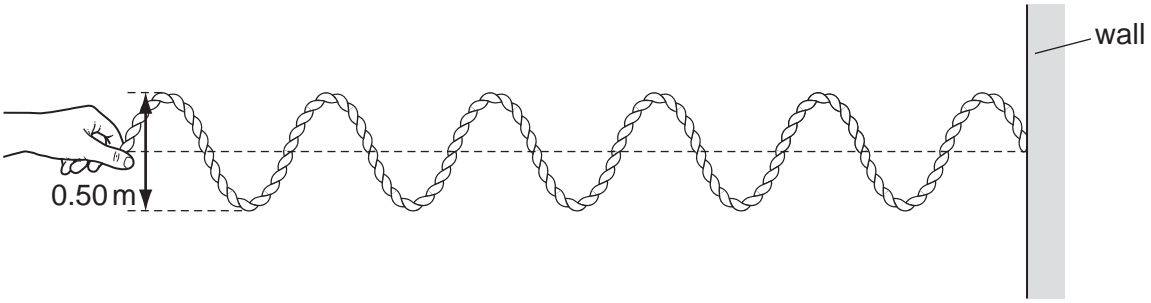

The diagram shows a rope with one end fixed to a wall.

The end of the rope is moved up and down through a distance of 0.50 m twice every second.

This makes a wave move along the rope.

Which line in the table shows the amplitude and the frequency of the wave?

| | amplitude / m | frequency / Hz |
|---|---|---|
| **A** | 0.25 | 0.50 |
| **B** | 0.25 | 2.0 |
| **C** | 0.50 | 0.50 |
| **D** | 0.50 | 2.0 |

**35** A ray of light travels from glass into air. The angle of refraction is equal to the angle of incidence.

What is the angle of incidence?

**A** 0° **B** 45° **C** 60° **D** 90°

**36** Which electromagnetic waves are found immediately either side of the visible region of the electromagnetic spectrum?

**A** infrared and ultra-violet

**B** microwaves and infrared

**C** microwaves and X-rays

**D** ultra-violet and X-rays

**37**

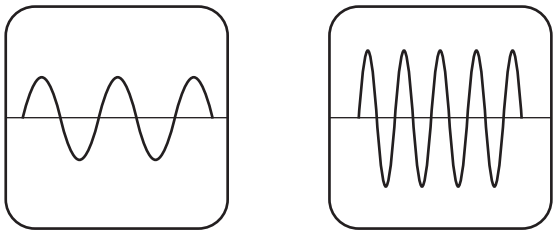

Two sound waves P and Q are displayed on an oscilloscope. The settings on the oscilloscope are the same for P and Q.

P Q

Which statement correctly compares the pitch and the loudness of the two sounds?

**A** P has a higher pitch and is louder than Q.

**B** P has a higher pitch and is quieter than Q.

**C** P has a lower pitch and is louder than Q.

**D** P has a lower pitch and is quieter than Q.

**38**

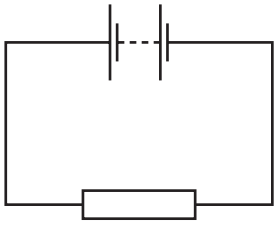

There is an electric current in the circuit shown.

Which two changes will each increase the current?

| | change 1 | change 2 |
|---|---|---|
| **A** | decrease the voltage of the battery | decrease the resistance of the resistor |
| **B** | decrease the voltage of the battery | increase the resistance of the resistor |
| **C** | increase the voltage of the battery | decrease the resistance of the resistor |
| **D** | increase the voltage of the battery | increase the resistance of the resistor |

© UCLES 2013

**39**

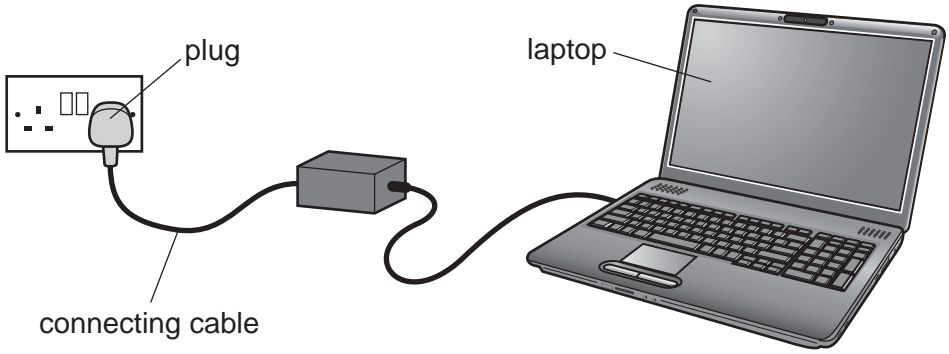

The charger for a laptop computer is connected by a cable to the mains supply through a plug.

The plug contains a 13 A fuse. The thin wires in the cable are designed to carry a current of 2 A.

A fault develops and the current in the wires rises to 5 A.

What is the danger caused by this larger current?

**A** A large amount of electrical energy could be wasted.

**B** Somebody might receive an electric shock.

**C** The fuse could blow and start a fire.

**D** The wires could overheat and start a fire.

**40**

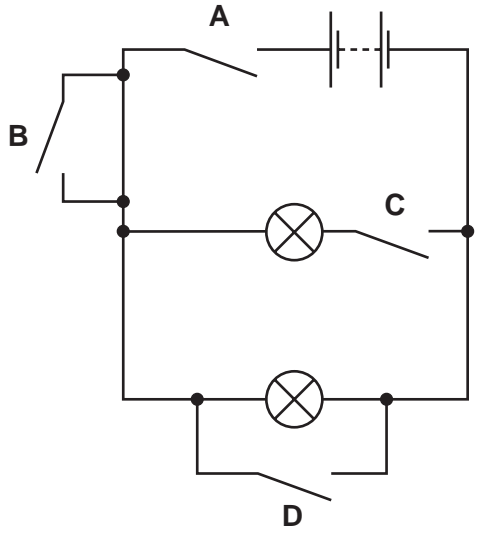

The circuit shown contains four labelled switches.

All the switches are closed.

Which switch can be opened without changing the brightness of either bulb?

**BLANK PAGE**

**BLANK PAGE**

## DATA SHEET
## The Periodic Table of the Elements

| Group I | Group II | | | | | | | | | | | Group III | Group IV | Group V | Group VI | Group VII | Group 0 |
|---|---|---|---|---|---|---|---|---|---|---|---|---|---|---|---|---|---|
| | | | | | | | 1 **H** Hydrogen 1 | | | | | | | | | | 4 **He** Helium 2 |
| 7 **Li** Lithium 3 | 9 **Be** Beryllium 4 | | | | | | | | | | | 11 **B** Boron 5 | 12 **C** Carbon 6 | 14 **N** Nitrogen 7 | 16 **O** Oxygen 8 | 19 **F** Fluorine 9 | 20 **Ne** Neon 10 |
| 23 **Na** Sodium 11 | 24 **Mg** Magnesium 12 | | | | | | | | | | | 27 **Al** Aluminium 13 | 28 **Si** Silicon 14 | 31 **P** Phosphorus 15 | 32 **S** Sulfur 16 | 35.5 **Cl** Chlorine 17 | 40 **Ar** Argon 18 |
| 39 **K** Potassium 19 | 40 **Ca** Calcium 20 | 45 **Sc** Scandium 21 | 48 **Ti** Titanium 22 | 51 **V** Vanadium 23 | 52 **Cr** Chromium 24 | 55 **Mn** Manganese 25 | 56 **Fe** Iron 26 | 59 **Co** Cobalt 27 | 59 **Ni** Nickel 28 | 64 **Cu** Copper 29 | 65 **Zn** Zinc 30 | 70 **Ga** Gallium 31 | 73 **Ge** Germanium 32 | 75 **As** Arsenic 33 | 79 **Se** Selenium 34 | 80 **Br** Bromine 35 | 84 **Kr** Krypton 36 |
| 85 **Rb** Rubidium 37 | 88 **Sr** Strontium 38 | 89 **Y** Yttrium 39 | 91 **Zr** Zirconium 40 | 93 **Nb** Niobium 41 | 96 **Mo** Molybdenum 42 | **Tc** Technetium 43 | 101 **Ru** Ruthenium 44 | 103 **Rh** Rhodium 45 | 106 **Pd** Palladium 46 | 108 **Ag** Silver 47 | 112 **Cd** Cadmium 48 | 115 **In** Indium 49 | 119 **Sn** Tin 50 | 122 **Sb** Antimony 51 | 128 **Te** Tellurium 52 | 127 **I** Iodine 53 | 131 **Xe** Xenon 54 |
| 133 **Cs** Caesium 55 | 137 **Ba** Barium 56 | 139 **La** Lanthanum 57 * | 178 **Hf** Hafnium 72 | 181 **Ta** Tantalum 73 | 184 **W** Tungsten 74 | 186 **Re** Rhenium 75 | 190 **Os** Osmium 76 | 192 **Ir** Iridium 77 | 195 **Pt** Platinum 78 | 197 **Au** Gold 79 | 201 **Hg** Mercury 80 | 204 **Tl** Thallium 81 | 207 **Pb** Lead 82 | 209 **Bi** Bismuth 83 | **Po** Polonium 84 | **At** Astatine 85 | **Rn** Radon 86 |
| **Fr** Francium 87 | 226 **Ra** Radium 88 | 227 **Ac** Actinium 89 † | | | | | | | | | | | | | | | |

| | | | | | | | | | | | | | |
|---|---|---|---|---|---|---|---|---|---|---|---|---|---|
| 140 **Ce** Cerium 58 | 141 **Pr** Praseodymium 59 | 144 **Nd** Neodymium 60 | **Pm** Promethium 61 | 150 **Sm** Samarium 62 | 152 **Eu** Europium 63 | 157 **Gd** Gadolinium 64 | 159 **Tb** Terbium 65 | 162 **Dy** Dysprosium 66 | 165 **Ho** Holmium 67 | 167 **Er** Erbium 68 | 169 **Tm** Thulium 69 | 173 **Yb** Ytterbium 70 | 175 **Lu** Lutetium 71 |
| 232 **Th** Thorium 90 | **Pa** Protactinium 91 | 238 **U** Uranium 92 | **Np** Neptunium 93 | **Pu** Plutonium 94 | **Am** Americium 95 | **Cm** Curium 96 | **Bk** Berkelium 97 | **Cf** Californium 98 | **Es** Einsteinium 99 | **Fm** Fermium 100 | **Md** Mendelevium 101 | **No** Nobelium 102 | **Lr** Lawrencium 103 |

*58-71 Lanthanoid series
†90-103 Actinoid series

Key

| a |
|---|
| **X** |
| b |

a = relative atomic mass
**X** = atomic symbol
b = proton (atomic) number

The volume of one mole of any gas is 24 $dm^3$ at room temperature and pressure (r.t.p.).

Permission to reproduce items where third-party owned material protected by copyright is included has been sought and cleared where possible. Every reasonable effort has been made by the publisher (UCLES) to trace copyright holders, but if any items requiring clearance have unwittingly been included, the publisher will be pleased to make amends at the earliest possible opportunity.

Cambridge International Examinations is part of the Cambridge Assessment Group. Cambridge Assessment is the brand name of University of Cambridge Local Examinations Syndicate (UCLES), which is itself a department of the University of Cambridge.

© UCLES 2013