www.XtremePapers.com

UNIVERSITY OF CAMBRIDGE INTERNATIONAL EXAMINATIONS
International General Certificate of Secondary Education

CANDIDATE NAME	

CENTRE NUMBER						CANDIDATE NUMBER				

* 5 6 1 5 9 7 4 8 2 1 *

COMBINED SCIENCE **0653/23**

Paper 2 (Core) **October/November 2013**

1 hour 15 minutes

Candidates answer on the Question Paper.

No Additional Materials are required.

READ THESE INSTRUCTIONS FIRST

Write your Centre number, candidate number and name on all the work you hand in.
Write in dark blue or black pen.
You may use a pencil for any diagrams or graphs.
Do not use staples, paper clips, glue or correction fluid.
DO **NOT** WRITE IN ANY BARCODES.

Answer **all** questions.
Electronic calculators may be used.
You may lose marks if you do not show your working or if you do not use appropriate units.
A copy of the Periodic Table is printed on page 20.

At the end of the examination, fasten all your work securely together.
The number of marks is given in brackets [ ] at the end of each question or part question.

This document consists of **19** printed pages and **1** blank page.

© UCLES 2013

UNIVERSITY of CAMBRIDGE International Examinations

[Turn over

For Examiner's Use

1

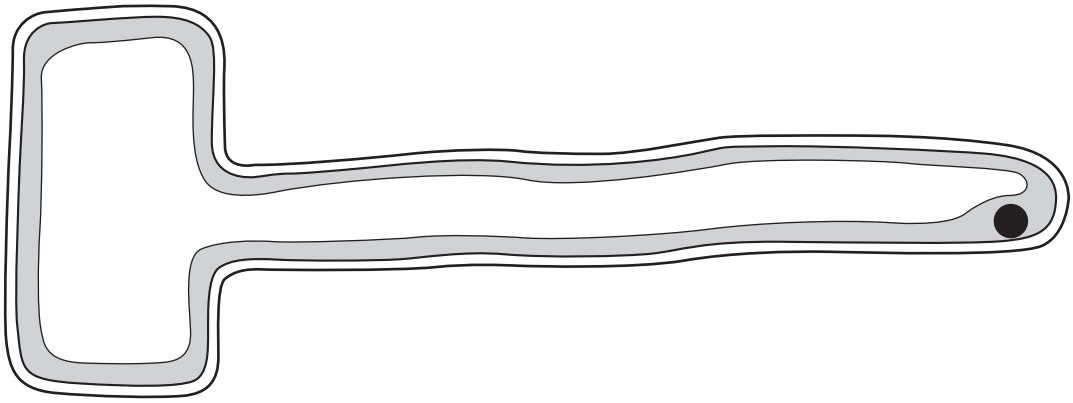

Fig. 1.1

Fig. 1.1 shows a root hair cell.

(a) Use the letters **A**, **B** and **C** to label these parts of the root hair cell in Fig. 1.1.

A the cell membrane

B the part that contains chromosomes

C a structure that is **not** present in animal cells [3]

(b) Name **two** substances that are absorbed by root hair cells.

1 .....

2 ..... [2]

For Examiner's Use

(c)

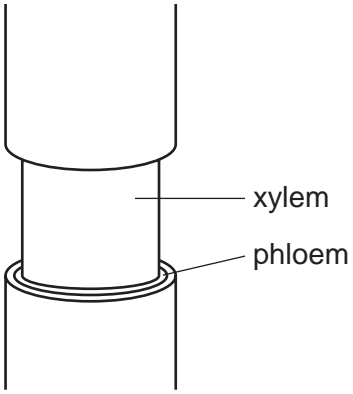

Fig. 1.2

Fig. 1.2 shows part of a plant stem from which the outer layer, including the phloem, has been removed.

(i) State the function of phloem.

.....

.....

..... [2]

(ii) Suggest why this treatment would cause the roots of the plant to die.

.....

.....

.....

..... [2]

For Examiner's Use

2 **(a)** Table 2.1 shows information about some chemical elements and their positions in the Periodic Table.

Table 2.1

element	group number in the Periodic Table
oxygen	6
calcium	2
lithium	1
sulfur	6
fluorine	7

(i) State the noble (inert) gas that is in the same period of the Periodic Table as sulfur.

..... [1]

(ii) Select **two** elements from Table 2.1 whose atoms form ionic chemical bonds with each other and explain your answer.

..... and .....

explanation .....

..... [2]

(b)

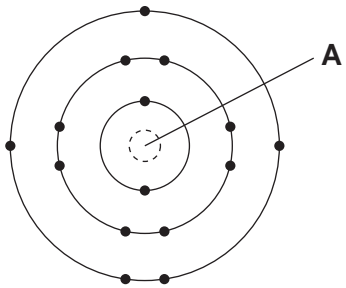

Fig. 2.1

Fig. 2.1 shows a diagram of an atom.

(i) Name structure **A** in Fig 2.1. ..... [1]

(ii) State the proton number of the atom in Fig. 2.1.

Explain your answer briefly.

proton number .....

explanation .....

..... [2]

For Examiner's Use

For Examiner's Use

3

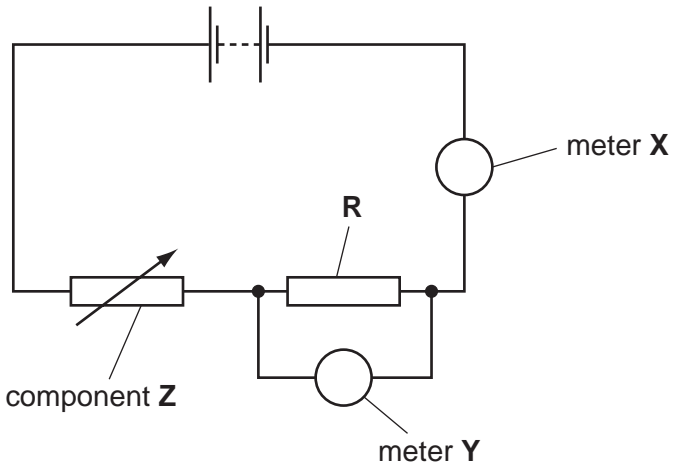

Fig. 3.1

Fig. 3.1 shows a circuit used to measure the current passing through a resistor when the voltage across it is changed.

(a) Describe the purpose of component **Z** in the circuit.

..... [1]

(b) The meters shown in the circuit give readings of 0.6 A and 8.0 V.

State which meter, **X** or **Y**, gives the reading of 0.6 A.

Explain your answer.

meter .....

explanation .....

..... [1]

(c) Use the formula

resistance = potential difference / current

to calculate the resistance of the resistor.

State the units for your answer.

working

..... unit ..... [2]

For Examiner's Use

4 Soya beans are an important crop in Brazil.

(a) Table 4.1 contains information about the tests used and results obtained when testing soya beans for protein, fat and starch.

Table 4.1

nutrient tested for	reagent	result	conclusion
protein		purple	
starch			contains starch
fat		milky white	

Complete the table. [3]

(b) Explain why protein is an important part of a balanced diet.

.....

.....

..... [2]

(c) When a person eats soya beans, the beans are chewed in the mouth.

Explain why this makes it easier for enzymes in the digestive system to digest the beans.

.....

.....

..... [2]

(d) Large areas of rainforest have been cleared in Brazil, to provide more land for growing soya beans.

State **two** ways in which cutting down the rainforest can harm the environment.

1 .....

.....

2 .....

..... [2]

For Examiner's Use

5 **(a)** A student placed four equally-sized pieces of different metals into colourless liquids contained in four test-tubes **P**, **Q**, **R** and **S**.

Fig. 5.1 shows what the student observed.

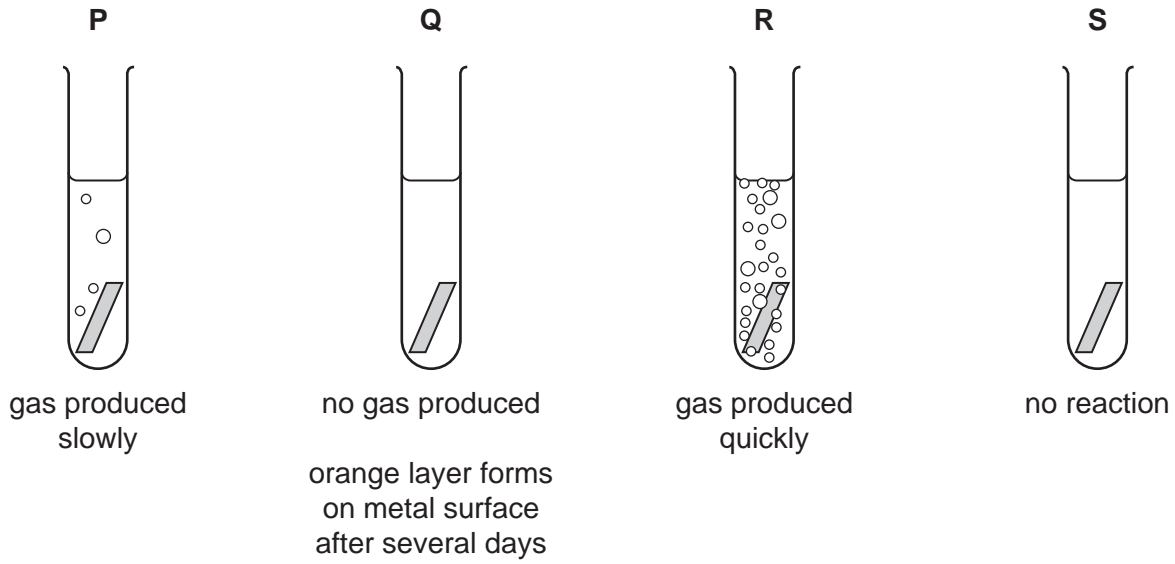

Fig. 5.1

(i) Suggest which of the test-tubes in Fig. 5.1 contained water to which a piece of iron was added.

Explain your answer.

test-tube .....

explanation .....

.....

.....

..... [3]

(ii) The colourless liquid in test-tube **R** was dilute hydrochloric acid.

Suggest the name of the metal that was added to test-tube **R** and name the gas that was produced.

metal .....

gas ..... [2]

For Examiner's Use

(iii) Test-tube **P** contained the same concentration of dilute hydrochloric acid at the same temperature as test-tube **R**.

Suggest a reason why gas was produced more slowly in test-tube **P** than in test-tube **R**.

.....

..... [1]

(b) Gasoline and diesel are mixtures of liquid hydrocarbons obtained from petroleum by the process of fractional distillation.

(i) State **one** difference in the properties of the hydrocarbons in gasoline that allows them to be separated by fractional distillation.

.....

..... [1]

(ii) State the main use of gasoline and explain, in terms of its chemical properties, why it is suitable for this use.

use .....

explanation .....

..... [2]

(c) Natural gas contains mainly methane.

(i) Complete the diagram of the structure of one molecule of methane.

—C

[1]

(ii) Complete the **word** chemical equation for the complete combustion of methane.

methane	+		→		+	

[2]

For Examiner's Use

6 **(a)** Fig. 6.1 gives information about the uses of different types of electromagnetic waves and their effects on living tissue.

Draw lines to link each electromagnetic wave with its effect on living tissue and its use. One has been completed as an example.

uses	**type of radiation**	**effects on tissue**
screening luggage	X-rays	activates sensitive cells in retina
security marking	microwave	kills cancerous cells
satellite communication	ultra violet	heats water in tissues
seeing	visible light	causes tanning of skin

Fig. 6.1

[4]

(b)

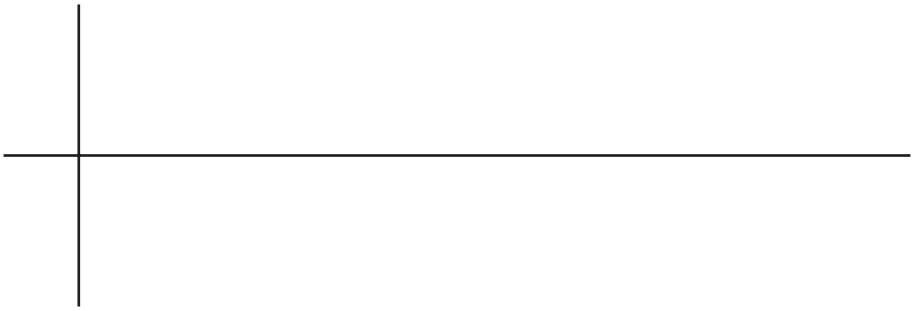

Electromagnetic waves are transverse waves. Water waves are also transverse.

Draw a diagram of a transverse wave on the axes below. Label the amplitude and **one** wavelength on your diagram.

[3]

For Examiner's Use

(c)

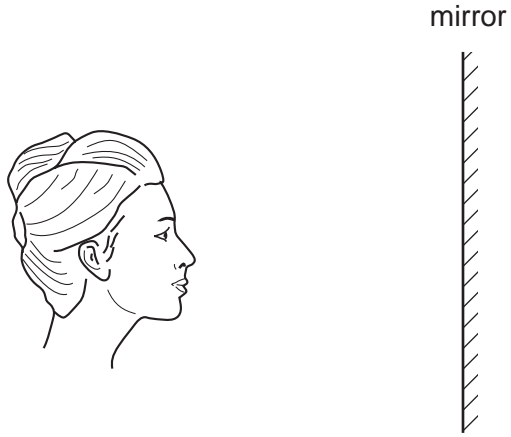

Fig. 6.2

Fig. 6.2 shows a person looking into a mirror and seeing an image.

(i) Write the letter **X** on Fig. 6.2 to show the position of the image of the person's nose. [2]

(ii) Select **three** words or phrases from the list that describe the image correctly.

larger than object **real** **same size as object**

smaller than object **upright** **upside down** **virtual**

.....

..... [3]

For Examiner's Use

7

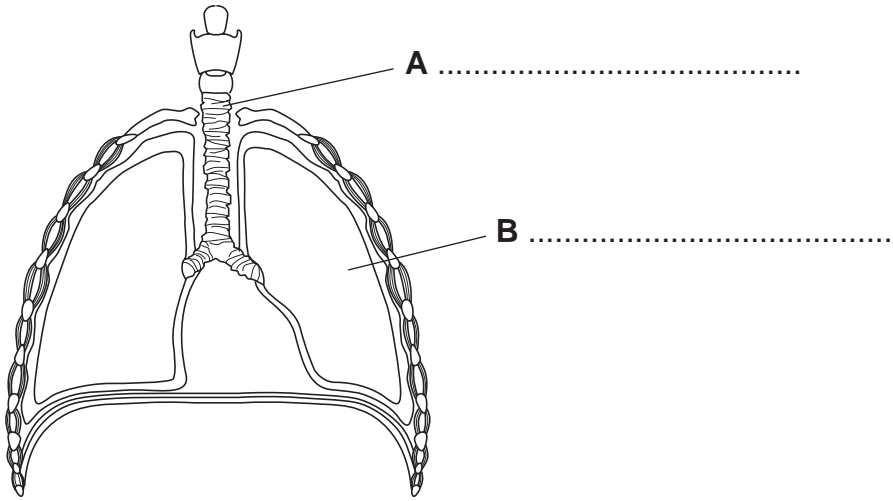

Fig. 7.1

Fig. 7.1 shows the contents of the human thorax (chest).

(a) On Fig. 7.1, name structures **A** and **B**. [2]

(b) Oxygen diffuses into the blood from the alveoli inside the lungs. Carbon dioxide diffuses into the alveoli from the blood.

(i) Define the term *diffusion*.

.....

.....

..... [2]

(ii) Name the component of blood that transports dissolved carbon dioxide.

..... [1]

(iii) When a person is doing vigorous exercise, the concentration of carbon dioxide in the blood increases.

Explain why this happens.

.....

.....

..... [2]

(iv) Suggest how this will affect the rate of diffusion of carbon dioxide from the blood to the alveoli.

Explain your answer.

effect on rate of diffusion .....

explanation .....

..... [2]

For Examiner's Use

For Examiner's Use

8

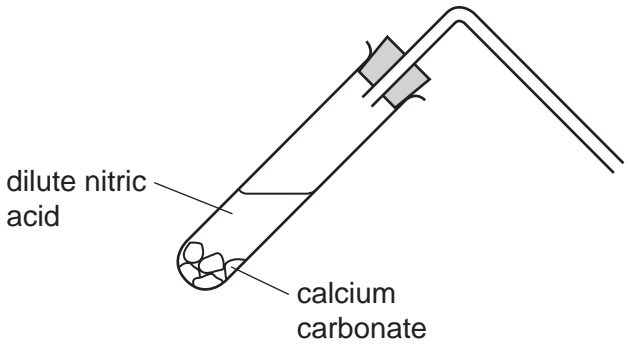

Fig. 8.1

(a) Fig. 8.1 shows apparatus a student used to investigate the reaction between dilute nitric acid and excess calcium carbonate.

(i) Describe how the student could show that the reaction in Fig. 8.1 produced carbon dioxide. You may complete the diagram to help you answer this question.

.....

.....

..... [2]

(ii) At the end of the reaction the test-tube in Fig. 8.1 contains a solution of the compound calcium nitrate.

State the general name for compounds like calcium nitrate which are produced when an acid reacts with a metal carbonate.

..... [1]

(iii) The chemical formula of calcium nitrate is $Ca(NO_3)_2$.

State the total number of atoms and the number of different elements that are shown combined together in this formula.

total number of atoms .....

number of different elements ..... [2]

For Examiner's Use

(b) The student then carried out an investigation into the way that the rate of the reaction in **(a)** changed when he varied the concentration of the nitric acid.

Fig. 8.2 shows the apparatus the student used to measure the rate of reaction.

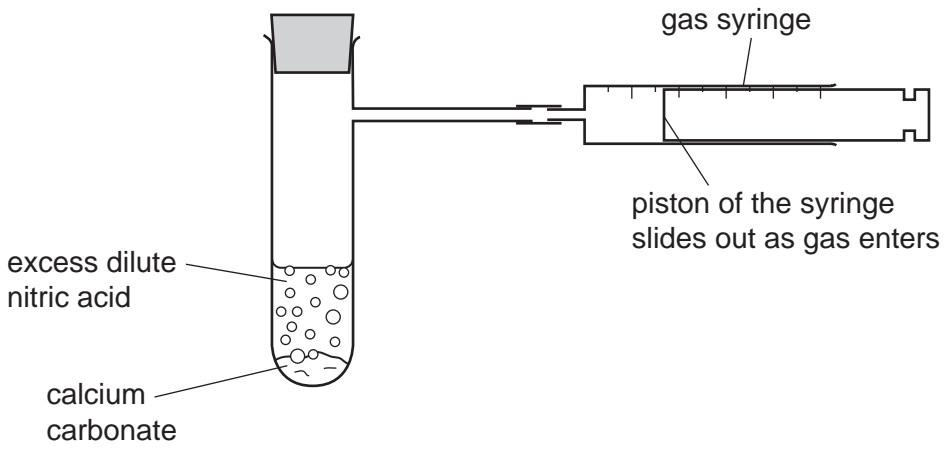

Fig. 8.2

The student measured the rate of reaction by finding how long it took for the gas syringe to fill with gas.

(i) After he had completed several measurements, the student wrote the following correct conclusion in his notebook.

Conclusion

The higher the pH of the dilute nitric acid the longer it took for the gas syringe to fill with gas.

Explain this conclusion briefly.

.....

.....

..... [2]

(ii) State **two** other variables that can affect the rate of reaction between dilute nitric acid and calcium carbonate.

1 .....

2 ..... [2]

For Examiner's Use

9

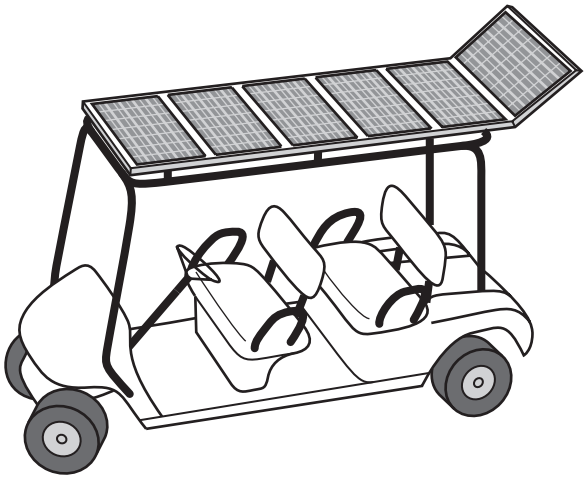

Fig. 9.1

Fig. 9.1 shows a solar- powered golf cart used to carry golfers around a golf course.

(a) As the cart moves around the course, the motion of the cart is measured.

Fig. 9.2 shows a distance / time graph for a small part of the journey lasting 60 seconds.

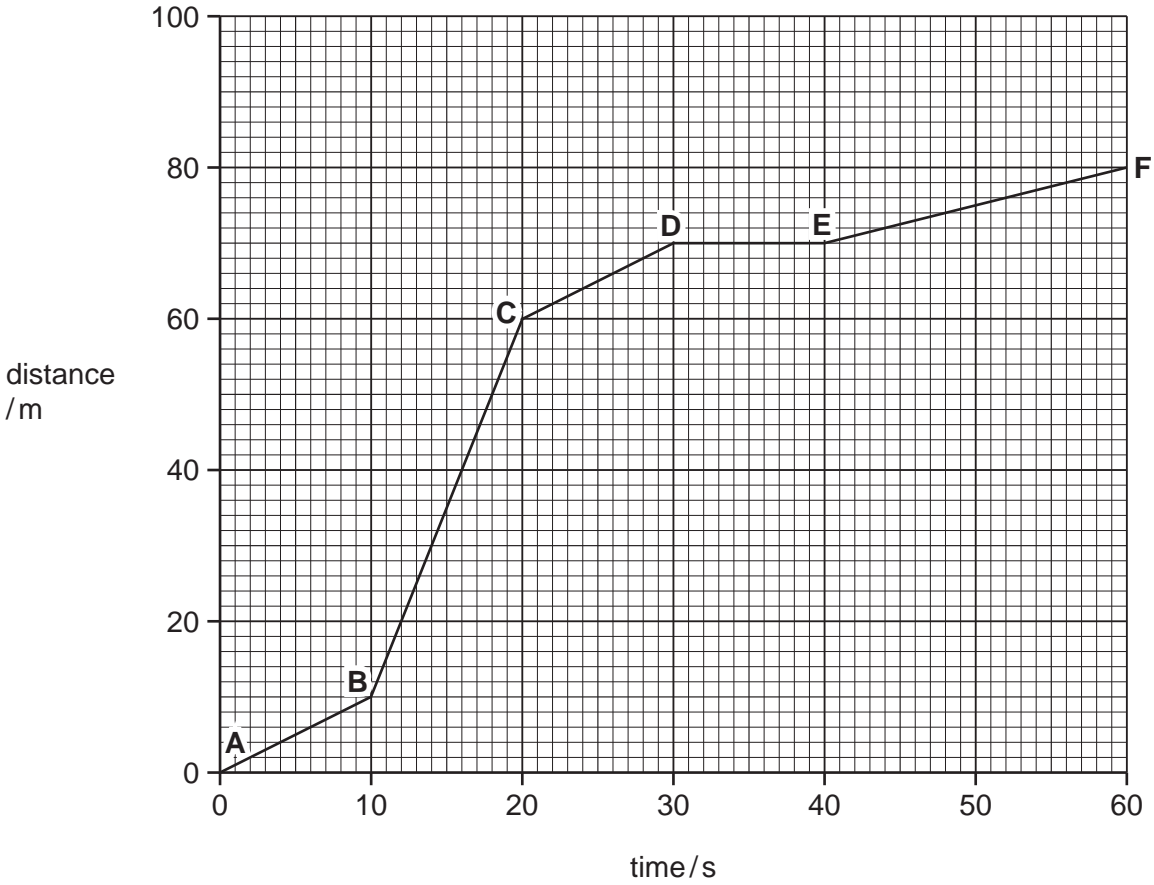

Fig. 9.2

(i) Write down the total distance covered in 60 s. ..... m [1]

For Examiner's Use

(ii) Describe the motion of the cart between **D** and **E**.

.....

..... [1]

(iii) During another part of the journey, the cart is accelerating.

State whether the forces acting on the cart are balanced or unbalanced.

Explain your answer.

.....

..... [1]

(b) The cart is powered by solar cells on its roof. The solar cells produce electrical energy used to charge the rechargeable batteries in the cart.

Name **one** other renewable energy resource that could produce electrical energy.

..... [1]

(c) The golfer hits a golf ball with his club. The ball flies through the air.

(i) State the form of energy given to the golf ball when the ball is hit.

..... [1]

(ii) State the form of energy gained by the golf ball as it rises into the air after being hit.

..... [1]

(d) The mass of a golf ball is 45 g. The volume of a golf ball is 36 cm^3.

Calculate the density of the golf ball.

State the formula that you use and show your working.

formula

working

..... g/cm^3 [2]

For Examiner's Use

(e)

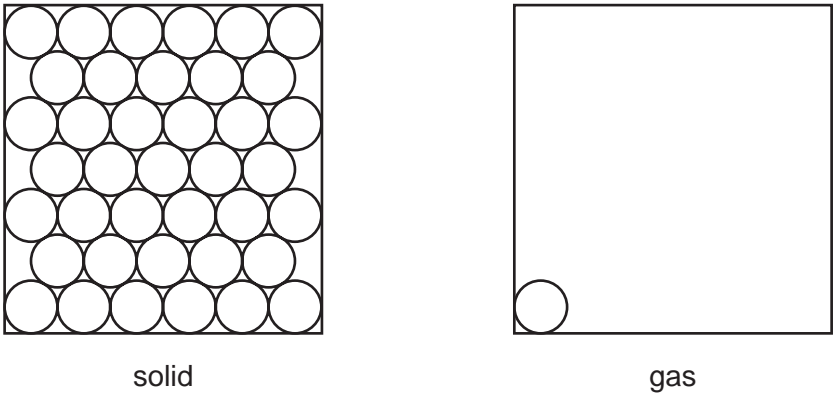

Fig. 9.3

The head of the golf club is made of solid metal. The air the golf ball is travelling through is a gas.

Complete Fig. 9.3 below to show the arrangement of particles in a gas. The diagram for a solid has been done for you.

[2]

BLANK PAGE

DATA SHEET
The Periodic Table of the Elements

Group I	Group II											Group III	Group IV	Group V	Group VI	Group VII	Group 0
							1 **H** Hydrogen 1										4 **He** Helium 2
7 **Li** Lithium 3	9 **Be** Beryllium 4											11 **B** Boron 5	12 **C** Carbon 6	14 **N** Nitrogen 7	16 **O** Oxygen 8	19 **F** Fluorine 9	20 **Ne** Neon 10
23 **Na** Sodium 11	24 **Mg** Magnesium 12											27 **Al** Aluminium 13	28 **Si** Silicon 14	31 **P** Phosphorus 15	32 **S** Sulfur 16	35.5 **Cl** Chlorine 17	40 **Ar** Argon 18
39 **K** Potassium 19	40 **Ca** Calcium 20	45 **Sc** Scandium 21	48 **Ti** Titanium 22	51 **V** Vanadium 23	52 **Cr** Chromium 24	55 **Mn** Manganese 25	56 **Fe** Iron 26	59 **Co** Cobalt 27	59 **Ni** Nickel 28	64 **Cu** Copper 29	65 **Zn** Zinc 30	70 **Ga** Gallium 31	73 **Ge** Germanium 32	75 **As** Arsenic 33	79 **Se** Selenium 34	80 **Br** Bromine 35	84 **Kr** Krypton 36
85 **Rb** Rubidium 37	88 **Sr** Strontium 38	89 **Y** Yttrium 39	91 **Zr** Zirconium 40	93 **Nb** Niobium 41	96 **Mo** Molybdenum 42	**Tc** Technetium 43	101 **Ru** Ruthenium 44	103 **Rh** Rhodium 45	106 **Pd** Palladium 46	108 **Ag** Silver 47	112 **Cd** Cadmium 48	115 **In** Indium 49	119 **Sn** Tin 50	122 **Sb** Antimony 51	128 **Te** Tellurium 52	127 **I** Iodine 53	131 **Xe** Xenon 54
133 **Cs** Caesium 55	137 **Ba** Barium 56	139 **La** Lanthanum 57 *	178 **Hf** Hafnium 72	181 **Ta** Tantalum 73	184 **W** Tungsten 74	186 **Re** Rhenium 75	190 **Os** Osmium 76	192 **Ir** Iridium 77	195 **Pt** Platinum 78	197 **Au** Gold 79	201 **Hg** Mercury 80	204 **Tl** Thallium 81	207 **Pb** Lead 82	209 **Bi** Bismuth 83	**Po** Polonium 84	**At** Astatine 85	**Rn** Radon 86
Fr Francium 87	226 **Ra** Radium 88	227 **Ac** Actinium 89 †															

140 **Ce** Cerium 58	141 **Pr** Praseodymium 59	144 **Nd** Neodymium 60	**Pm** Promethium 61	150 **Sm** Samarium 62	152 **Eu** Europium 63	157 **Gd** Gadolinium 64	159 **Tb** Terbium 65	162 **Dy** Dysprosium 66	165 **Ho** Holmium 67	167 **Er** Erbium 68	169 **Tm** Thulium 69	173 **Yb** Ytterbium 70	175 **Lu** Lutetium 71
232 **Th** Thorium 90	**Pa** Protactinium 91	238 **U** Uranium 92	**Np** Neptunium 93	**Pu** Plutonium 94	**Am** Americium 95	**Cm** Curium 96	**Bk** Berkelium 97	**Cf** Californium 98	**Es** Einsteinium 99	**Fm** Fermium 100	**Md** Mendelevium 101	**No** Nobelium 102	**Lr** Lawrencium 103

*58-71 Lanthanoid series
†90-103 Actinoid series

Key

a	
X	a = relative atomic mass
b	**X** = atomic symbol
	b = proton (atomic) number

The volume of one mole of any gas is 24 dm^3 at room temperature and pressure (r.t.p.).

Cop
Permission to reproduce items where third-party owned material protected by copyright is included has been sought and cleared where possible. Every reasonable effort has been made by the publisher (UCLES) to trace copyright holders, but if any items requiring clearance have unwittingly been included, the publisher will be pleased to make amends at the earliest possible opportunity.

University of Cambridge International Examinations is part of the Cambridge Assessment Group. Cambridge Assessment is the brand name of University of Cambridge Local Examinations Syndicate (UCLES), which is itself a department of the University of Cambridge.

© UCLES 2013