www.XtremePapers.com

UNIVERSITY OF CAMBRIDGE INTERNATIONAL EXAMINATIONS
International General Certificate of Secondary Education

CO-ORDINATED SCIENCES **0654/01**

Paper 1 Multiple Choice **October/November 2009**

45 minutes

Additional Materials: Multiple Choice Answer Sheet
Soft clean eraser
Soft pencil (type B or HB is recommended)

* 4 4 1 1 9 9 2 1 2 7 *

READ THESE INSTRUCTIONS FIRST

Write in soft pencil.
Do not use staples, paper clips, highlighters, glue or correction fluid.
Write your name, Centre number and candidate number on the Answer Sheet in the spaces provided unless this has been done for you.

There are **forty** questions on this paper. Answer **all** questions. For each question there are four possible answers **A**, **B**, **C** and **D**.
Choose the **one** you consider correct and record your choice in **soft pencil** on the separate Answer Sheet.

Read the instructions on the Answer Sheet very carefully.

Each correct answer will score one mark. A mark will not be deducted for a wrong answer.
Any rough working should be done in this booklet.
A copy of the Periodic Table is printed on page 20.

This document consists of **17** printed pages and **3** blank pages.

IB09 11_0654_01/3RP
© UCLES 2009

UNIVERSITY of CAMBRIDGE
International Examinations

[Turn over

1 An animal is observed swimming in a river. It has legs, but no fins. Its skin is scaly.

To which class of vertebrates does this animal belong?

A amphibians

B fish

C mammals

D reptiles

2

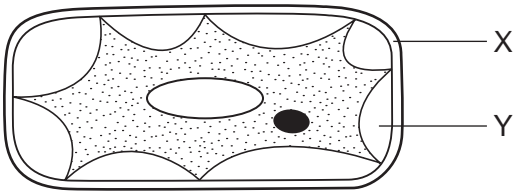

The diagram shows a plant cell that has been placed in a concentrated solution for 30 minutes.

What identifies X and Y?

	X	Y
A	cell membrane	air
B	cell membrane	concentrated solution
C	cell wall	air
D	cell wall	concentrated solution

3

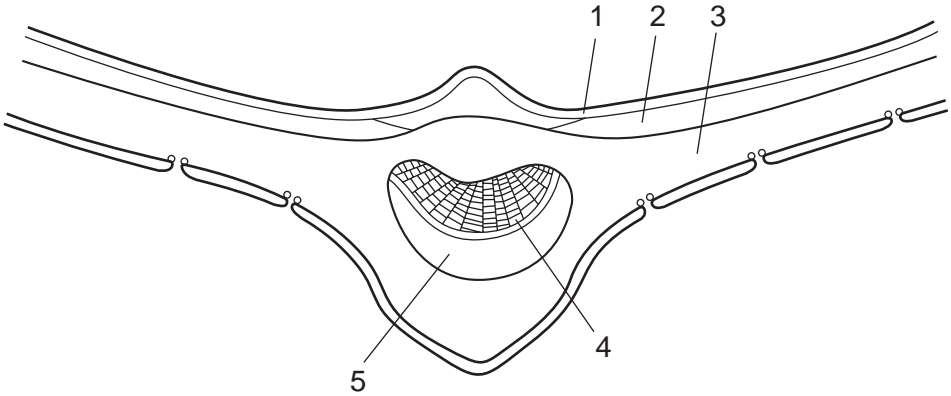

The diagram shows a cross section of a leaf.

In which two parts of the leaf does photosynthesis take place?

A 1 and 3 **B** 2 and 3 **C** 3 and 4 **D** 4 and 5

4 How do goblet cells and cilia help to keep the lungs free from infection?

	goblet cells	cilia
A	form a secretion that kills viruses	cough up the dead viruses
B	make a fluid that traps bacteria	move the fluid from the bronchioles
C	produce saliva	move saliva from the lungs to the mouth
D	secrete mucus that bacteria stick to	pump mucus out of the alveoli

5

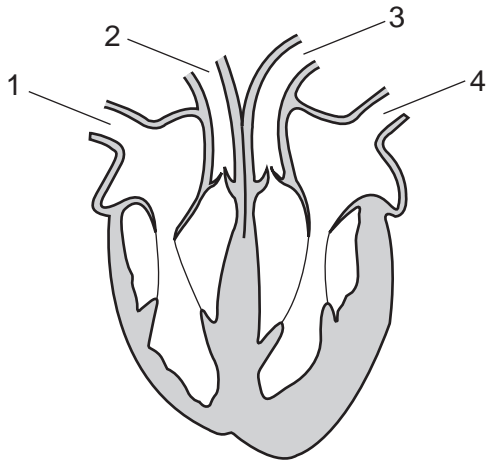

The diagram shows a section through the heart with blood vessels, seen from the front.

In one circulation of the body, **excluding the lungs**, in which order does blood flow through the vessels shown?

A 1 → 2 → 4 → 3

B 2 → 3 → 1 → 4

C 3 → 4 → 1 → 2

D 4 → 3 → 1 → 2

6 What happens during anaerobic respiration in muscle cells?

	oxygen used	waste products
A	no	carbon dioxide and water
B	no	lactic acid
C	yes	carbon dioxide and water
D	yes	lactic acid

7

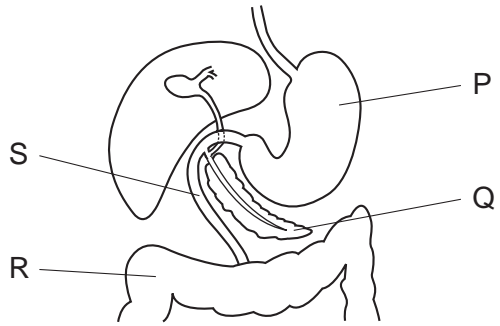

The diagram shows parts of the digestive system.

Which labelled parts are the small intestine and the pancreas?

A P and Q **B** Q and R **C** S and R **D** S and Q

8

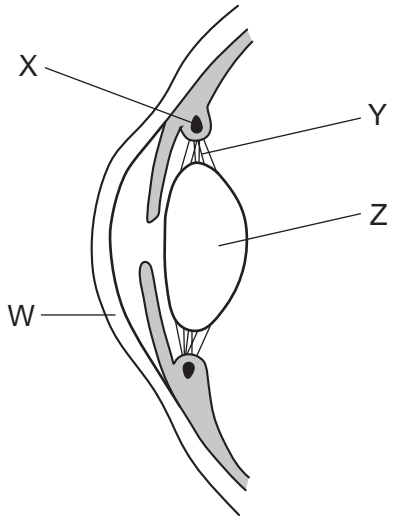

The diagram shows a section through the front of the eye.

Where are muscles found?

	W	X	Y	Z
A	✗	✓	✗	✗
B	✗	✓	✓	✓
C	✓	✗	✓	✗
D	✓	✓	✗	✗

key
✓ = found
✗ = not found

9

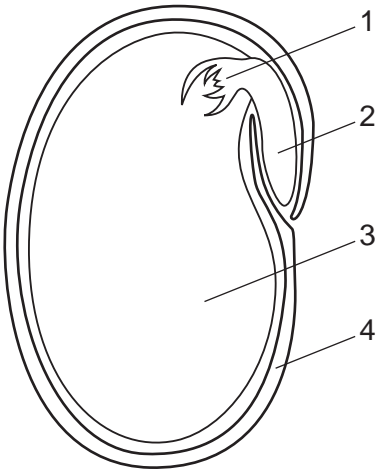

The diagram shows a section through a bean seed.

Which numbers identify the parts of the seed?

	cotyledon	plumule	radicle	testa
A	2	1	4	3
B	2	3	4	1
C	3	1	2	4
D	3	2	1	4

10 Which structure contracts while a baby is being born?

A cervix

B placenta

C umbilical cord

D uterus

11 What are clones?

A organisms which are heterozygous

B organisms which are homozygous

C organisms with the same genotype

D organisms with the same phenotype

12

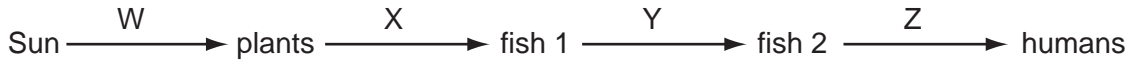

The diagram shows a food chain. The arrows show the flow of energy between organisms.

Where will energy loss occur?

A from W only

B from W, X and Y only

C from X, Y and Z only

D from W, X, Y and Z

13

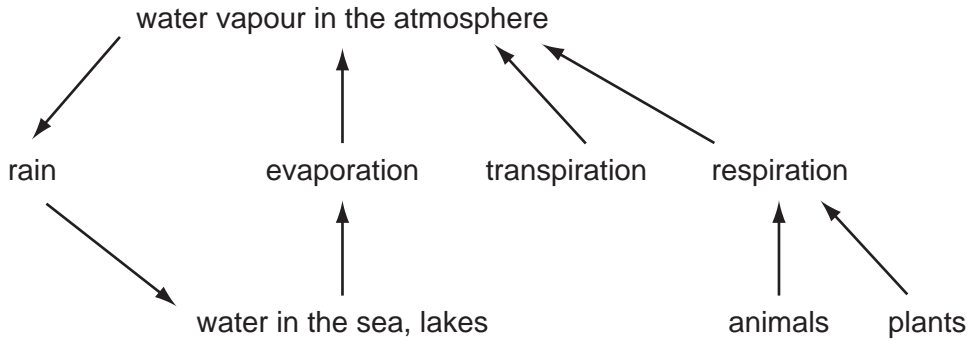

The diagram shows part of the water cycle.

Which returns most water to the atmosphere?

A evaporation from the sea and lakes

B respiration from animals

C respiration from plants

D transpiration

14 Element X can form four covalent bonds. Element Y can form two covalent bonds.

What is the simplest formula of the compound formed by X and Y?

A XY_2 **B** X_2Y **C** X_2Y_4 **D** X_4Y_2

© UCLES 2009

15 Element X forms a basic oxide.

How should X be described?

	type of element	position in the Periodic Table
A	metal	on the left
B	metal	on the right
C	non-metal	on the left
D	non-metal	on the right

16 Catalytic cracking is useful in the petrochemical industry.

Which two of the listed equations are possible cracking reactions?

1 $2C_8H_{18} \rightarrow C_{16}H_{34} + H_2$

2 $C_{10}H_{20} + H_2 \rightarrow C_{10}H_{22}$

3 $C_{10}H_{22} \rightarrow C_{10}H_{20} + H_2$

4 $C_{10}H_{22} \rightarrow C_8H_{18} + C_2H_4$

A 1 and 3 **B** 1 and 4 **C** 2 and 3 **D** 3 and 4

17 Which statement about cellulose is **not** correct?

A It is used to make paper.

B It is a carbohydrate.

C It is used to make glass.

D It is a natural polymer.

18 Why is carbon used to extract some metals from their oxide ores?

A It oxidises the ore by removing oxygen.

B It prevents the oxygen of the air reacting with the ore.

C It reacts with impurities in the ore.

D It reduces the ore by removing oxygen.

19 Which process can be used to produce sodium and chlorine from the compound sodium chloride?

A cracking

B distillation

C electrolysis

D filtration

20 Tests on some 10 cm^3 samples of tap water give the following results.

test	result
add 2 cm^3 of soap solution and shake	no lather
boil the tap water, add 2 cm^3 of soap solution and shake	lather
add acidified aqueous barium nitrate	white precipitate

What do the results show about the tap water?

A It is hard and contains chloride ions.

B It is hard and contains sulfate ions.

C It is soft and contains chloride ions.

D It is soft and contains sulfate ions.

21 An acid reacts with an alkali.

Which type of reaction and which temperature change takes place?

	type of reaction	temperature change
A	endothermic	decrease
B	endothermic	increase
C	exothermic	decrease
D	exothermic	increase

22 What is released from rocks during weathering to help plants grow?

A calcium hydroxide

B nitrogen gas

C soluble salts

D sodium chloride

© UCLES 2009

23 What is used to test for ammonia gas?

A a lighted splint

B aqueous sodium hydroxide

C damp red litmus paper

D limewater

24 Why is Aspirin said to be an analgesic?

A It relieves pain.

B It forms a colloid when dissolved in water.

C It is an antacid.

D It can be obtained from plants.

25

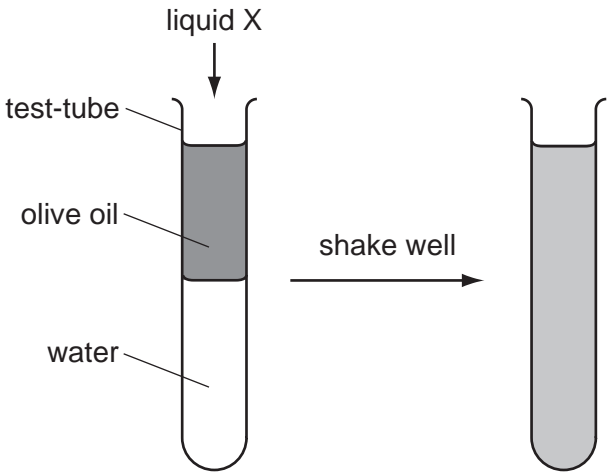

An experiment using olive oil and water is shown. Liquid X is added and the contents of the test-tube are shaken.

How is liquid X described?

A a colloid

B an emulsifier

C a gel

D a sol

26 An element present in fuels such as coal and coke is ……1…….

When the fuel is ……2…… this element reacts to form an ……3…… gas that is harmful to trees.

Which words correctly complete gaps 1, 2 and 3?

	1	2	3
A	carbon	burned	alkaline
B	carbon	distilled	acidic
C	nitrogen	reduced	alkaline
D	sulfur	burned	acidic

27

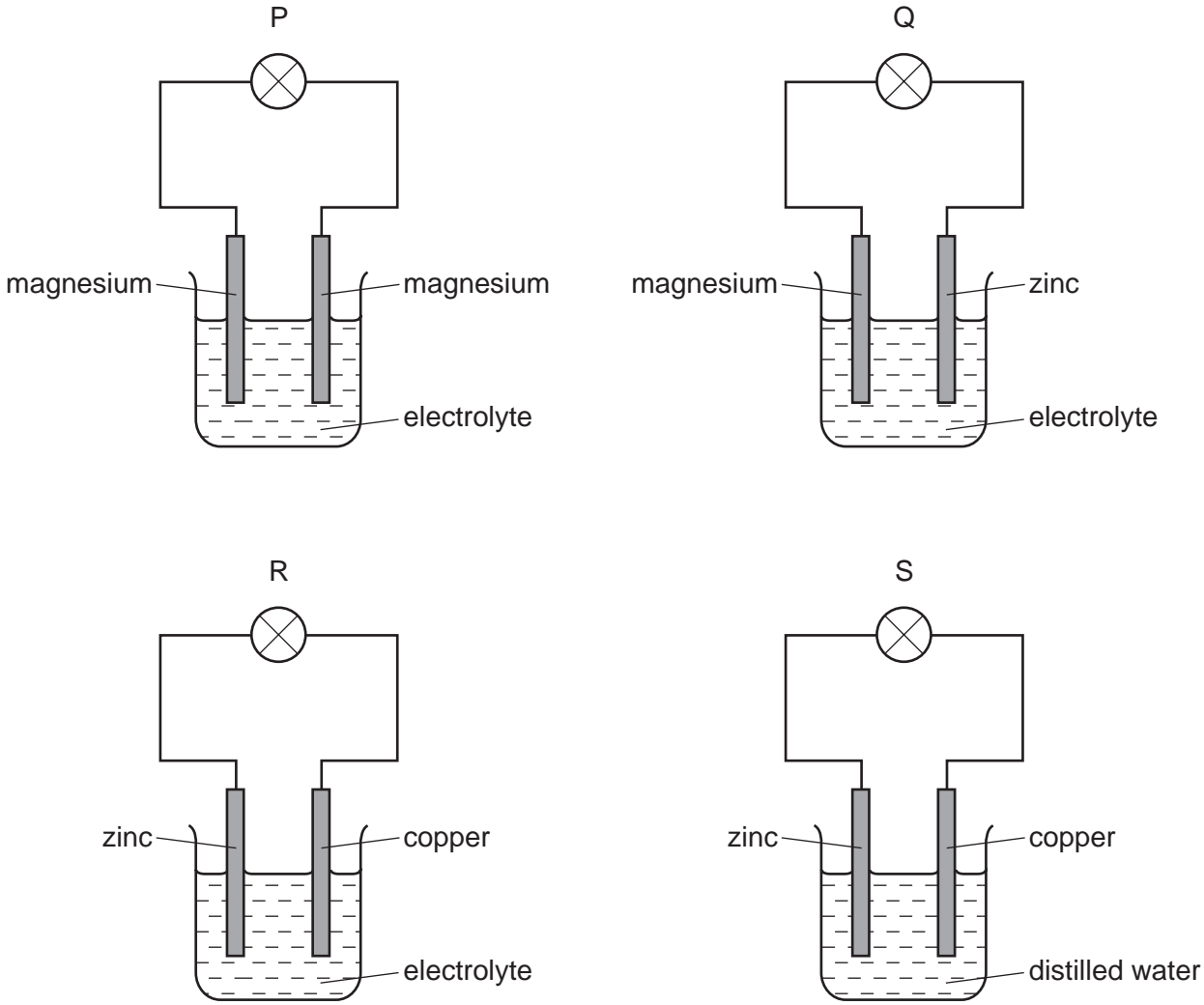

Circuits P, Q, R and S are set up as shown.

In which circuits does the lamp light?

A P and Q only

B Q and R only

C R and S only

D P, Q, R and S

28 A stopwatch is used to time an athlete running 100 m. The timekeeper forgets to reset the watch to zero before using it to time another athlete running 100 m.

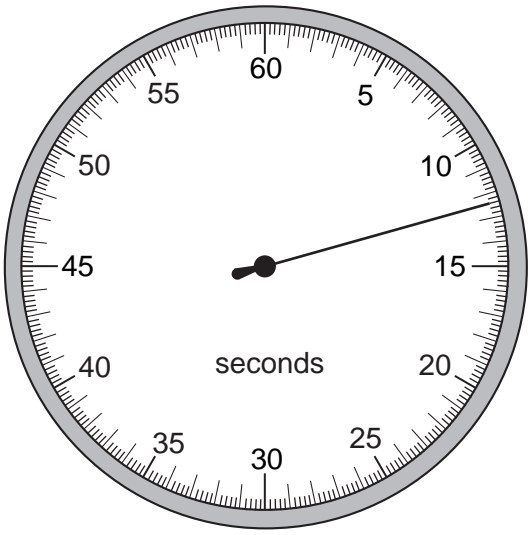

stopwatch at end of first athlete's run

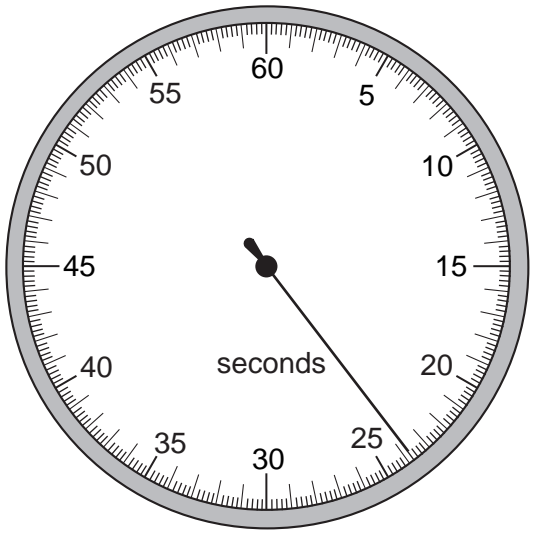

stopwatch at end of second athlete's run

How long does the second athlete take to run 100 m?

A 11.2 s **B** 11.4 s **C** 12.4 s **D** 23.8 s

29 Which property of a body can be measured in newtons?

A density

B mass

C volume

D weight

30

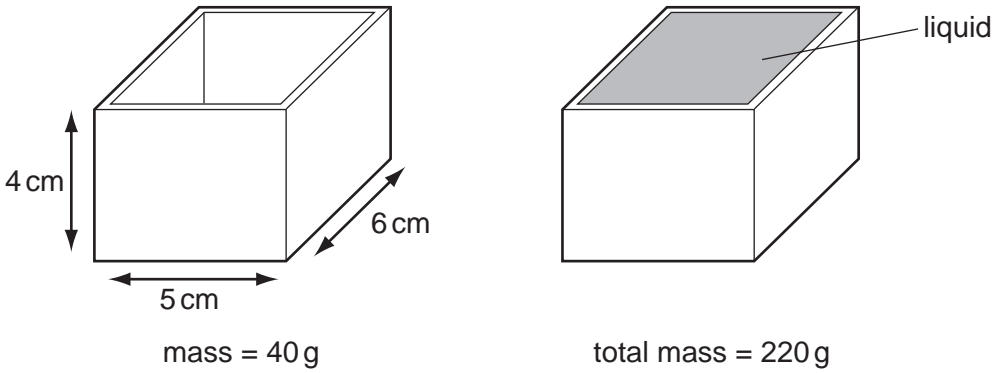

The diagrams show a rectangular box with inside measurements of 5 cm × 6 cm × 4 cm.

The box has a mass of 40 g when empty. When filled with a liquid it has a total mass of 220 g.

What is the density of the liquid?

A $\frac{220}{(5 \times 6 \times 4)}$ g / cm^3

B $\frac{(220 - 40)}{(5 \times 6 \times 4)}$ g / cm^3

C $\frac{(5 \times 6 \times 4)}{220}$ g / cm^3

D $\frac{(5 \times 6 \times 4)}{(220 - 40)}$ g / cm^3

31

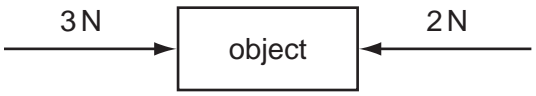

The object in the diagram is acted upon by the two forces shown.

What is the effect of these forces?

A The object moves to the left with constant speed.

B The object moves to the left with constant acceleration.

C The object moves to the right with constant speed.

D The object moves to the right with constant acceleration.

32

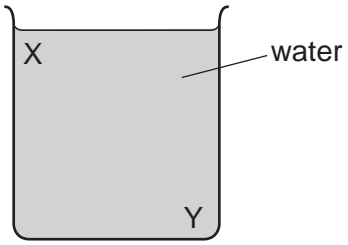

A beaker contains water at room temperature.

How could a convection current be set up in the water?

A cool the water at X

B cool the water at Y

C stir the water at X

D stir the water at Y

33

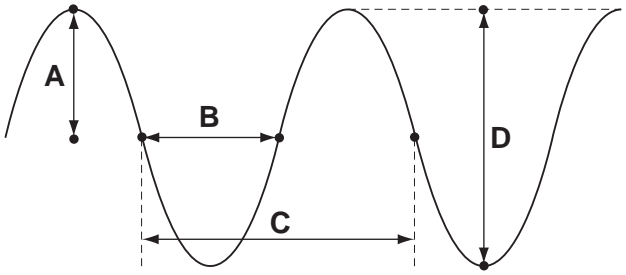

The drawing shows a wave.

Which labelled distance is the wavelength?

34

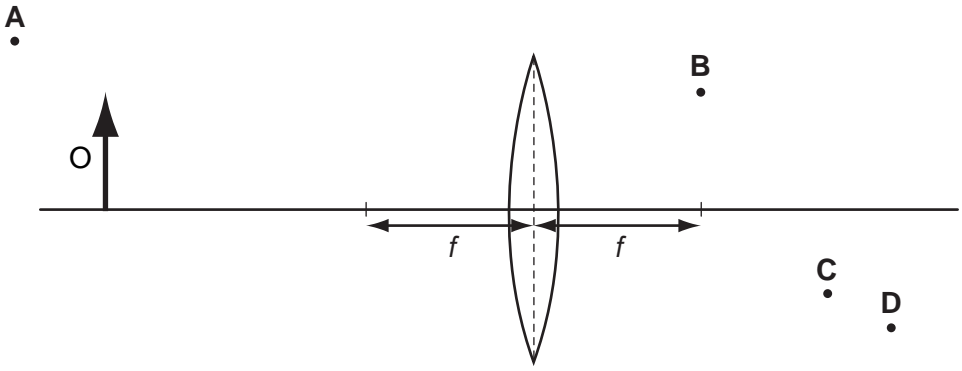

An object O is placed in front of a converging lens of focal length *f*.

At which point will the top of the image be seen?

35 A pupil measures the potential difference across a device and the current in it.

Which calculation gives the resistance of the device?

A current + potential difference

B current ÷ potential difference

C potential difference ÷ current

D potential difference × current

36 A student uses a length of wire as a resistor. He discovers that the resistance of the wire is too small.

To be certain of making a resistor of higher value, he should use a piece of wire that is

A longer and thicker.

B longer and thinner.

C shorter and thicker.

D shorter and thinner.

37

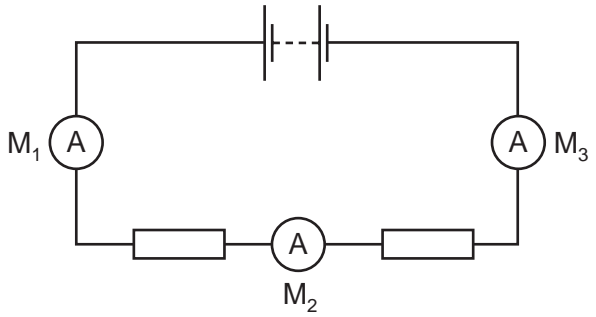

The diagram shows a battery connected to two identical resistors. Three ammeters M_1, M_2 and M_3 are connected in the circuit.

Meter M_1 reads 1.0 A.

What are the readings on M_2 and M_3?

	reading on M_2 / A	reading on M_3 / A
A	0.5	0.0
B	0.5	0.5
C	0.5	1.0
D	1.0	1.0

38 An electric heater is connected to the mains using insulated copper wires. The wires become very warm.

What can be done to prevent so much heat being produced in the connecting wires?

A Use thicker copper wires.

B Use thinner copper wires.

C Use thicker insulation.

D Use thinner insulation.

39 Which statement explains the meaning of the half-life of a radioactive substance?

A half the time taken for half the substance to decay

B half the time taken for the substance to decay completely

C the time taken for half the substance to decay

D the time taken for the substance to decay completely

40

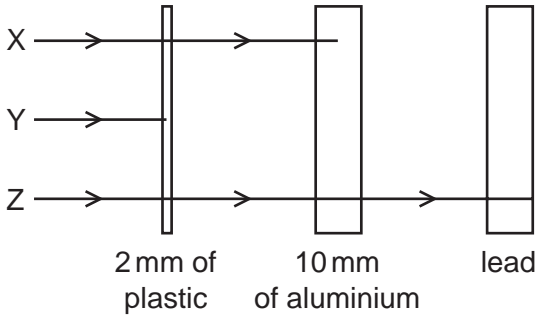

The diagram shows the paths of three different types of radiation, X, Y and Z.

Which row in the table correctly identifies X, Y and Z?

	X	Y	Z
A	alpha radiation	beta radiation	gamma radiation
B	beta radiation	alpha radiation	gamma radiation
C	beta radiation	gamma radiation	alpha radiation
D	gamma radiation	alpha radiation	beta radiation

BLANK PAGE

BLANK PAGE

BLANK PAGE

DATA SHEET
The Periodic Table of the Elements

Group I	Group II											Group III	Group IV	Group V	Group VI	Group VII	Group 0
							1 **H** Hydrogen 1										4 **He** Helium 2
7 **Li** Lithium 3	9 **Be** Beryllium 4											11 **B** Boron 5	12 **C** Carbon 6	14 **N** Nitrogen 7	16 **O** Oxygen 8	19 **F** Fluorine 9	20 **Ne** Neon 10
23 **Na** Sodium 11	24 **Mg** Magnesium 12											27 **Al** Aluminium 13	28 **Si** Silicon 14	31 **P** Phosphorus 15	32 **S** Sulfur 16	35.5 **Cl** Chlorine 17	40 **Ar** Argon 18
39 **K** Potassium 19	40 **Ca** Calcium 20	45 **Sc** Scandium 21	48 **Ti** Titanium 22	51 **V** Vanadium 23	52 **Cr** Chromium 24	55 **Mn** Manganese 25	56 **Fe** Iron 26	59 **Co** Cobalt 27	59 **Ni** Nickel 28	64 **Cu** Copper 29	65 **Zn** Zinc 30	70 **Ga** Gallium 31	73 **Ge** Germanium 32	75 **As** Arsenic 33	79 **Se** Selenium 34	80 **Br** Bromine 35	84 **Kr** Krypton 36
85 **Rb** Rubidium 37	88 **Sr** Strontium 38	89 **Y** Yttrium 39	91 **Zr** Zirconium 40	93 **Nb** Niobium 41	96 **Mo** Molybdenum 42	**Tc** Technetium 43	101 **Ru** Ruthenium 44	103 **Rh** Rhodium 45	106 **Pd** Palladium 46	108 **Ag** Silver 47	112 **Cd** Cadmium 48	115 **In** Indium 49	119 **Sn** Tin 50	122 **Sb** Antimony 51	128 **Te** Tellurium 52	127 **I** Iodine 53	131 **Xe** Xenon 54
133 **Cs** Caesium 55	137 **Ba** Barium 56	139 **La** Lanthanum 57 *	178 **Hf** Hafnium 72	181 **Ta** Tantalum 73	184 **W** Tungsten 74	186 **Re** Rhenium 75	190 **Os** Osmium 76	192 **Ir** Iridium 77	195 **Pt** Platinum 78	197 **Au** Gold 79	201 **Hg** Mercury 80	204 **Tl** Thallium 81	207 **Pb** Lead 82	209 **Bi** Bismuth 83	**Po** Polonium 84	**At** Astatine 85	**Rn** Radon 86
Fr Francium 87	226 **Ra** Radium 88	227 **Ac** Actinium 89 †															

140 **Ce** Cerium 58	141 **Pr** Praseodymium 59	144 **Nd** Neodymium 60	**Pm** Promethium 61	150 **Sm** Samarium 62	152 **Eu** Europium 63	157 **Gd** Gadolinium 64	159 **Tb** Terbium 65	162 **Dy** Dysprosium 66	165 **Ho** Holmium 67	167 **Er** Erbium 68	169 **Tm** Thulium 69	173 **Yb** Ytterbium 70	175 **Lu** Lutetium 71
232 **Th** Thorium 90	**Pa** Protactinium 91	238 **U** Uranium 92	**Np** Neptunium 93	**Pu** Plutonium 94	**Am** Americium 95	**Cm** Curium 96	**Bk** Berkelium 97	**Cf** Californium 98	**Es** Einsteinium 99	**Fm** Fermium 100	**Md** Mendelevium 101	**No** Nobelium 102	**Lr** Lawrencium 103

*58-71 Lanthanoid series
†90-103 Actinoid series

Key

a	a = relative atomic mass
X	**X** = atomic symbol
b	b = proton (atomic) number

The volume of one mole of any gas is 24 dm^3 at room temperature and pressure (r.t.p.).

Permission to reproduce items where third-party owned material protected by copyright is included has been sought and cleared where possible. Every reasonable effort has been made by the publisher (UCLES) to trace copyright holders, but if any items requiring clearance have unwittingly been included, the publisher will be pleased to make amends at the earliest possible opportunity.

University of Cambridge International Examinations is part of the Cambridge Assessment Group. Cambridge Assessment is the brand name of University of Cambridge Local Examinations Syndicate (UCLES), which is itself a department of the University of Cambridge.