Cambridge International AS & A Level

Cambridge Assessment International Education
Cambridge International Advanced Subsidiary and Advanced Level

CANDIDATE NAME	

CENTRE NUMBER						CANDIDATE NUMBER					

0852382201

BIOLOGY **9700/53**

Paper 5 Planning, Analysis and Evaluation **October/November 2019**

1 hour 15 minutes

Candidates answer on the Question Paper.

No Additional Materials are required.

READ THESE INSTRUCTIONS FIRST

Write your centre number, candidate number and name on all the work you hand in.
Write in dark blue or black pen.
You may use an HB pencil for any diagrams or graphs.
Do not use staples, paper clips, glue or correction fluid.
DO **NOT** WRITE IN ANY BARCODES.

Answer **all** questions.

Electronic calculators may be used.
You may lose marks if you do not show your working or if you do not use appropriate units.

At the end of the examination, fasten all your work securely together.
The number of marks is given in brackets [ ] at the end of each question or part question.

This document consists of **13** printed pages and **3** blank pages.

DC (ST/CT) 165278/4
© UCLES 2019

Cambridge Assessment International Education

1 A group of students investigated the growth of different varieties of yeast.

The students learned that the rate of respiration in a yeast culture is proportional to the biomass of the culture. Respiration rate can be used as a measure of the growth of a yeast culture.

Respiration rates can be measured using the redox indicator TTC.

- During respiration, hydrogen ions are removed from glucose to reduce hydrogen carriers such as NAD and FAD.
- A redox indicator can be used as a hydrogen carrier in experimental conditions instead of NAD or FAD.
- The colour change of the redox indicator can be measured using a colorimeter.

(a)

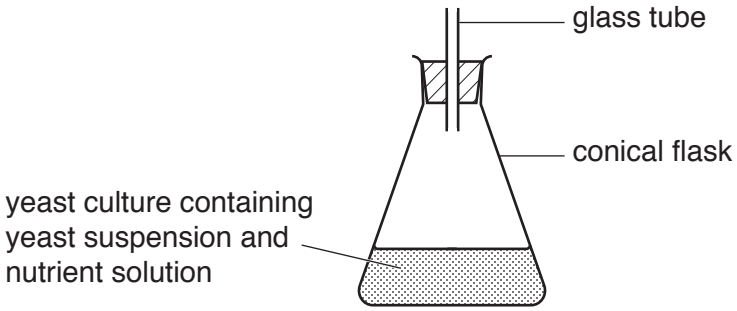

Fig. 1.1

The students carried out a preliminary experiment using a redox indicator to monitor the growth of a yeast culture over time.

The yeast was grown in a liquid culture in a conical flask, as shown in Fig. 1.1.

- Different masses of yeast were added to a fixed volume of distilled water to give different concentrations of yeast in suspension.
- Each yeast suspension was added to a separate flask of nutrient solution containing glucose.
- A redox indicator was added to each flask and the flasks were incubated at a constant temperature for a fixed period of time.
- The colour of each suspension was monitored over the incubation period using a colorimeter.
- A colorimeter passes a beam of light through a coloured filter into a solution and measures the light absorbance of that solution.
- A standard solution is used to set the colorimeter scale to zero (0) before taking any measurements.

(i) State the independent variable **and** the dependent variable in this investigation.

independent .....

dependent .....

[2]

(ii) Identify **two** variables that the students have standardised in their investigation.

.....

.....

.....

..... [2]

(iii) Suggest a suitable control for this investigation.

..... [1]

(iv)

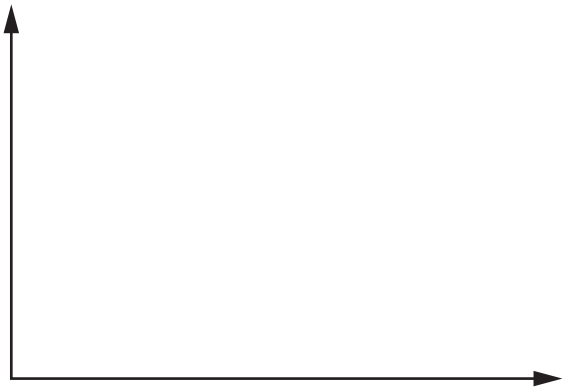

Samples were taken from the flask at intervals and the absorbance was measured in the colorimeter.

As the yeast respires, the redox indicator TTC changes from colourless to pink.

Sketch a graph on Fig. 1.2 to show the expected change in absorbance over time during the incubation of yeast. Label the axes.

[2]

Fig. 1.2

(b) Three different varieties of yeast, commonly used in food manufacture, are compressed yeast, active dry yeast and instant yeast.

The students decided to compare the growth rates of the three different varieties of yeast by measuring their respiration rate. They decided to use TTC as the redox indicator.

Describe a method that students could use to compare the respiration rates of the three varieties of yeast.

Your method should be set out in a logical order and be detailed enough to let another person follow it.

.....

.....

.....

.....

.....

.....

.....

.....

.....

.....

.....

.....

.....

.....

.....

.....

.....

.....

.....

.....

.....

..... [7]

Question 1 continues on page 6

(c)

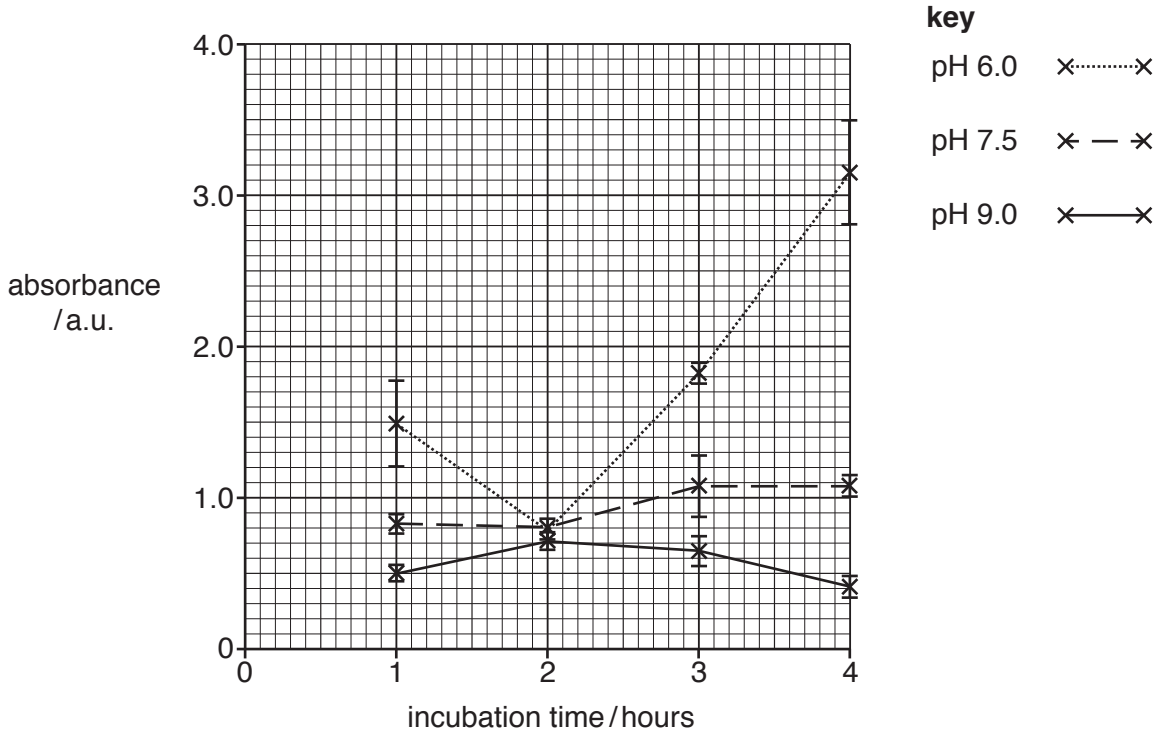

Fig. 1.3

The students found that compressed yeast gave the highest rate of respiration.

The students then carried out two further experiments to find the best conditions for growth of compressed yeast.

In both experiments absorbance was measured in arbitrary units (a.u.). The higher the absorbance the greater the respiration rate. Respiration is proportional to the growth rate of the yeast.

In the first experiment they investigated the effect of changing pH and incubation time at a constant temperature of 30 °C.

The results of the first experiment are shown in Fig. 1.3.

In the second experiment the students investigated the effect of changing pH and temperature at a constant incubation time of 4 hours.

The results of the second experiment are shown in Table 1.1.

Table 1.1

temperature / °C	pH 6.0		pH 7.5		pH 9.0	
	absorbance / a.u.	S_M	absorbance / a.u.	S_M	absorbance / a.u.	S_M
22	2.28	+/– 0.60	1.10	+/– 0.28	1.40	+/– 0.72
30	3.16	+/– 0.28	0.50	+/– 0.04	0.94	+/– 0.02
40	1.10	+/– 0.52	0.40	+/– 0.04	0.54	+/– 0.04
50	0.48	+/– 0.08	0.40	+/– 0.04	0.28	+/– 0.02

(i) State what the standard error (S_M) shows.

.....

..... [1]

(ii) The graph in Fig. 1.3 shows the 95% confidence intervals for the data.

95% confidence interval = +/– 2 × S_M

State what this indicates about the data.

.....

.....

..... [1]

(iii) After completing these two experiments the students concluded that the growth rate of yeast is highest when incubated at 30 °C and pH 6.0 for 4 hours.

State **two** ways in which the data support this conclusion.

.....

.....

.....

.....

..... [2]

[Total: 18]

2 Populations of European ash trees, *Fraxinus excelsior*, are susceptible to a chronic tree disease called ash dieback. Since 2012, this disease has spread through Europe causing large-scale loss of woodland.

- Ash dieback is caused by a fungal pathogen.
- Symptoms include stem lesions, death of growing shoots and wilting of leaves.
- To limit the spread of the disease, 693 hectares of ash woodland were cleared in the UK between 2012 and 2015. Clearing the woodland involved uprooting the trees and burying them.

Table 2.1 shows the numbers of new cases of ash dieback in a variety of different environments in the UK between 2013 and 2015.

Table 2.1

environment	number of new cases of ash dieback		
	2013	2014	2015
woodland	18	36	56
plant nurseries	16	8	5
private gardens	2	5	0
farmland	13	10	2
roadside	3	5	16
total	**52**	**64**	**79**

(a) **(i)** Calculate the percentage change in the number of new cases of ash dieback in plant nurseries, between 2013 and 2015.

Show your working and give your answer to the nearest whole number.

.....% [2]

(ii) Describe **and** explain the differences between the changes in the numbers of cases of ash dieback from 2013 to 2015 in the environments shown in Table 2.1.

.....

.....

.....

.....

.....

.....

.....

..... [2]

Question 2 continues on page 10

(b) It was noticed that, in all woodlands infected with ash dieback, there were some trees that were not affected. Investigations were carried out across Europe to identify the genes responsible for tolerance to ash dieback, using a range of techniques including microarrays.

Using the results of this research scientists hope to be able to replant forests with ash trees tolerant to ash dieback.

- Microarrays are used to detect the expression of thousands of genes at the same time.
- A slide is printed with thousands of spots in defined positions.
- Each spot contains single-stranded DNA of known sequence, which acts as a probe to detect gene expression.
- mRNA samples are collected from healthy ash trees and from ash trees showing symptoms of ash dieback.
- Each sample of mRNA is converted to complementary DNA (cDNA) and fluorescently labelled.
- Different colour fluorescent dyes are used for the samples taken from the healthy and diseased trees.
- The two samples are added to the slide and allowed to hybridise onto the DNA on the microarray slide.
- The microarray slide is then scanned to measure the expression of each gene.

Fig. 2.1 shows a typical microarray slide.

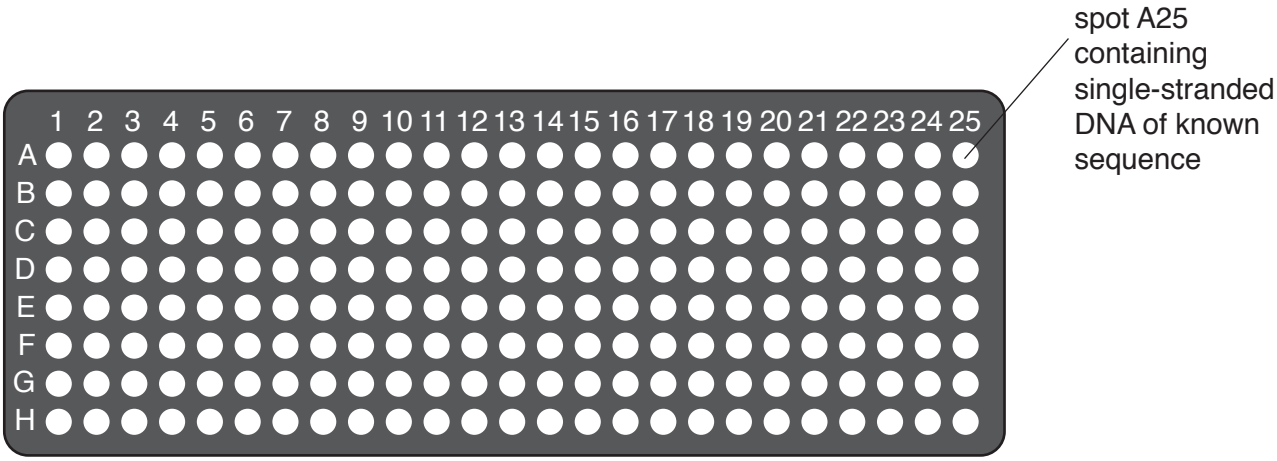

Fig. 2.1

(i) Explain how the cDNA in samples from the ash trees hybridises onto the microarray slide.

.....

.....

.....

..... [1]

(ii) Suggest how the level of each gene expression is determined.

.....

.....

.....

.....

..... [1]

Question 2 continues on page 12

(c) In a study, trees showing varying degrees of damage caused by ash dieback were assessed and samples were taken.
The trees used in the study were at four locations across Europe.

- Location 1 had 2200 ash trees. Some 10-year-old trees were identified and 44 were sampled.
- Location 2 had 600 ash trees. Some 14-year-old trees were identified and 20 were sampled.
- Location 3 had 379 ash trees and 19 trees of varying ages were sampled.
- Location 4 was the entire woodland in a small European country and 23 ash trees of varying ages were sampled.
- Healthy ash trees growing next to very heavily diseased trees in location 4 were identified and 96 of these trees were sampled.

(i) Explain why it was important that samples from healthy trees were taken from trees growing next to very heavily diseased trees.

.....

.....

.....

..... [1]

(ii) Describe how the study ensured that a diverse range of ash trees was selected for sampling.

.....

.....

.....

.....

..... [2]

The scientists who carried out the study assessed the degree of damage caused by ash dieback in each ash tree using a six-point scale, as shown in Table 2.2.

Table 2.2

scale point	0	1	2	3	4	5
degree of damage to each tree	little	mild	moderate	high	severe	very severe

(iii) Suggest why a numeric scale was used to record the degree of damage to the trees caused by ash dieback.

.....

.....

.....

..... [1]

The samples collected in the study were analysed by using microarrays. The scientists found that there was variation in one nucleotide location in the ash genome. This nucleotide variation was correlated to the tolerance of ash trees to ash dieback.

Table 2.3 shows a comparison of the base sequence of part of the genome of the European ash tree, *F. excelsior*, showing either low or high tolerance to ash dieback, together with the base sequences of the same part of the genome from other species of ash tree and their tolerance level.

Table 2.3

species of ash tree	tolerance to ash dieback	base sequence
F. excelsior	low	T T G A A A A C A
F. excelsior	high	T T G A A A G C A
F. mandshurica	high	T T G A A A G C A
F. americana	high	T T G A A A G C A
F. ornus	high	T T G A A A G C A

(d) **(i)** State which base is associated with tolerance to ash dieback.

.....

..... [1]

(ii) Suggest how a change in one nucleotide base could result in a change of tolerance to a pathogen.

.....

.....

..... [1]

[Total: 12]

BLANK PAGE

BLANK PAGE

BLANK PAGE

Permission to reproduce items where third-party owned material protected by copyright is included has been sought and cleared where possible. Every reasonable effort has been made by the publisher (UCLES) to trace copyright holders, but if any items requiring clearance have unwittingly been included, the publisher will be pleased to make amends at the earliest possible opportunity.

To avoid the issue of disclosure of answer-related information to candidates, all copyright acknowledgements are reproduced online in the Cambridge Assessment International Education Copyright Acknowledgements Booklet. This is produced for each series of examinations and is freely available to download at www.cambridgeinternational.org after the live examination series.

Cambridge Assessment International Education is part of the Cambridge Assessment Group. Cambridge Assessment is the brand name of the University of Cambridge Local Examinations Syndicate (UCLES), which itself is a department of the University of Cambridge.

© UCLES 2019