A

AQA

Surname _____

Other Names _____

Centre Number _____

Candidate Number _____

Candidate Signature _____

AS
DESIGN AND TECHNOLOGY: PRODUCT DESIGN

Paper 1 Written Paper

7551/W

Monday 14 May 2018 Afternoon

Time allowed: 1 hour 30 minutes

For this paper you must have:
- **normal writing and drawing instruments**
- **a scientific calculator.**

At the top of the page, write your surname and other names, your centre number, your candidate number and add your signature.

[Turn over]

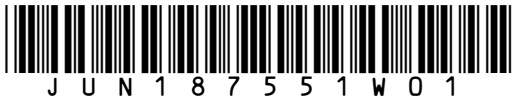

BLANK PAGE

INSTRUCTIONS

- **Use black ink or black ball-point pen. Use pencil only for drawing.**
- **Answer ALL questions.**
- **You must answer the questions in the spaces provided. Do not write on blank pages.**
- **Do all rough work in this book. Cross through any work you do not want to be marked.**

INFORMATION

- **The marks for questions are shown in brackets.**
- **The maximum mark for this paper is 80.**
- **There are 45 marks in SECTION A and 35 marks in SECTION B.**

ADVICE

Illustrate your answers with sketches and/or diagrams wherever you feel it is appropriate.

DO NOT TURN OVER UNTIL TOLD TO DO SO

SECTION A – Technical Principles

Answer ALL questions in this section.

Question 1 is a multiple-choice question. Only ONE answer is allowed.

Completely fill in the circle alongside the appropriate answer.

CORRECT METHOD

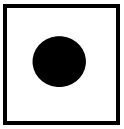

WRONG METHODS

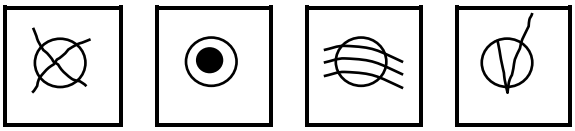

If you want to change your answer you must cross out your original answer as shown.

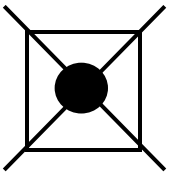

If you wish to return to an answer previously crossed out, ring the answer you now wish to select as shown.

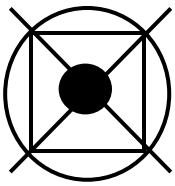

0 1

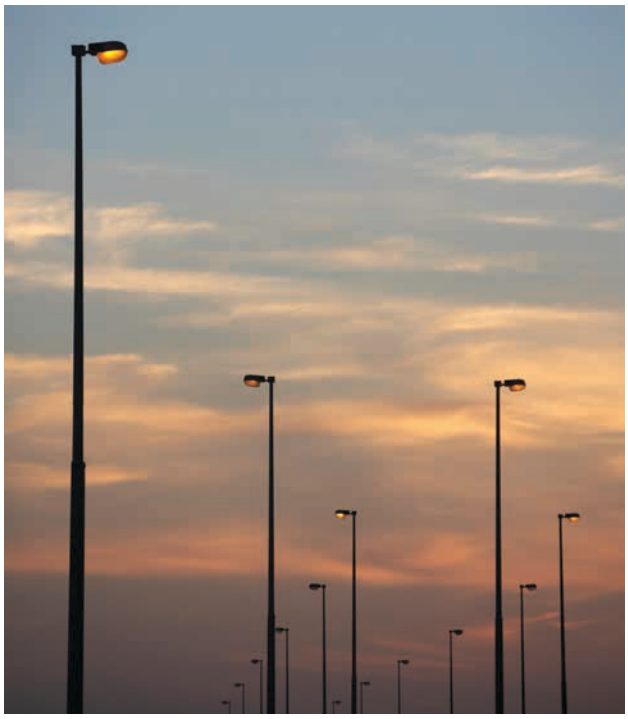

FIGURE 1

FIGURE 1 shows low carbon steel streetlights.

Select the most appropriate applied finish for the streetlight. [1 mark]

○ **A Anodising**

○ **B Dip-coating**

○ **C Galvanising**

○ **D Pressure treating**

[Turn over]

0 2 **Complete the table below to show the appropriate classification for each of the FOUR metals by ticking (✓) the correct box. Only ONE answer per metal is allowed. [4 marks]**

Metal	Ferrous metal or ferrous alloy	Non-ferrous metal	Non-ferrous alloy
Stainless steel			
Copper			
Bronze			
Low carbon steel			

0 3 **Define each of the following material working characteristics: [2 marks]**

Hardness _____

_____

_____

_____

Toughness _____

_____

_____

_____

[Turn over]

BLANK PAGE

0 4 **Name a ferrous metal and give TWO reasons why hardening has been used to improve its function in a specific product. [4 marks]**

11

[Turn over]

0 5

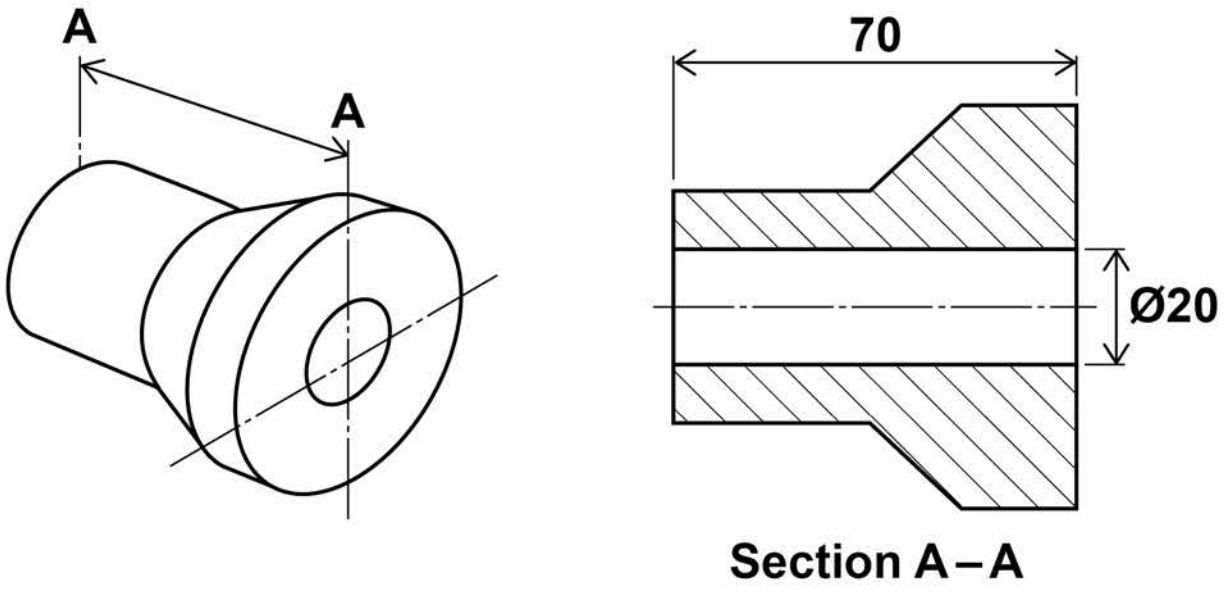

FIGURE 2 – all dimensions in mm

Not drawn to scale

FIGURE 2 shows a 70 mm long turned aluminium component.

The component has a volume of 200 000 mm^3.

The diameter of the through hole is increased from 20 mm to 25 mm.

Work out how much aluminium is removed as waste as a percentage of the original component.

Give your answer to two decimal places. Show your working out. [5 marks]

Answer _____

0 6 **A logo is to be applied to a gift box using either foil blocking or embossing. Evaluate the suitability of these two processes in terms of:**

- **aesthetics**
- **cost**
- **environmental issues.**

[6 marks]

11

[Turn over]

0 7 . 1

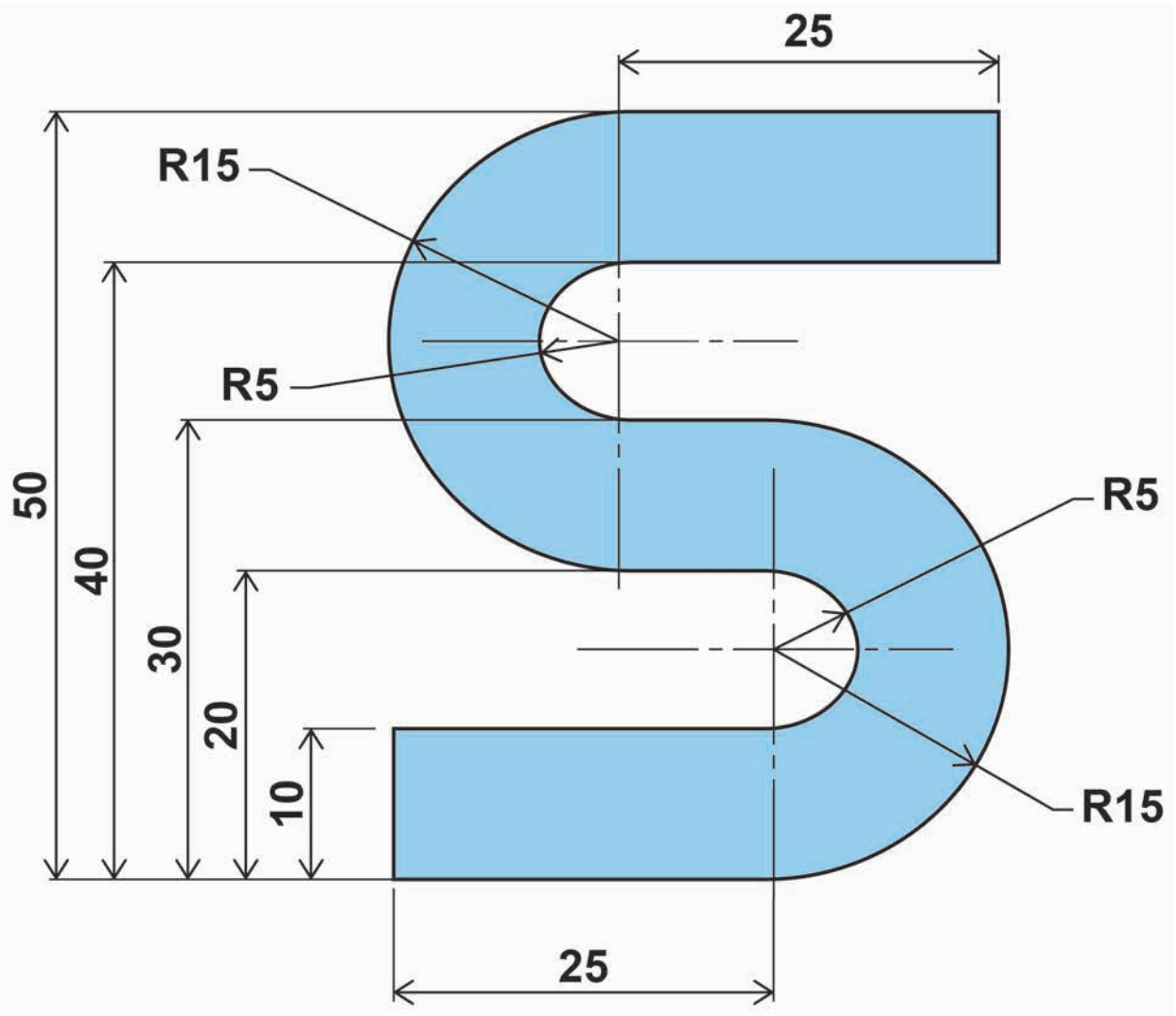

FIGURE 3 – all dimensions in mm

Not drawn to scale

FIGURE 3 shows a letter to be foil blocked onto packaging. The outline of the letter has straight lines and semi-circular arcs.

Calculate the surface area of the letter shown in FIGURE 3. Show your working out.
[2 marks]

Answer _____

[Turn over]

0 7 . 2 **The dimensions of the letter shown in FIGURE 3 are all increased by 50%**
Work out the surface area of the enlarged letter.

Give your answer to two decimal places. Show your working out. [2 marks]

0 8 **Explain how the use of Just In Time manufacture can improve efficiency within production. [6 marks]**

10

[Turn over]

0 9

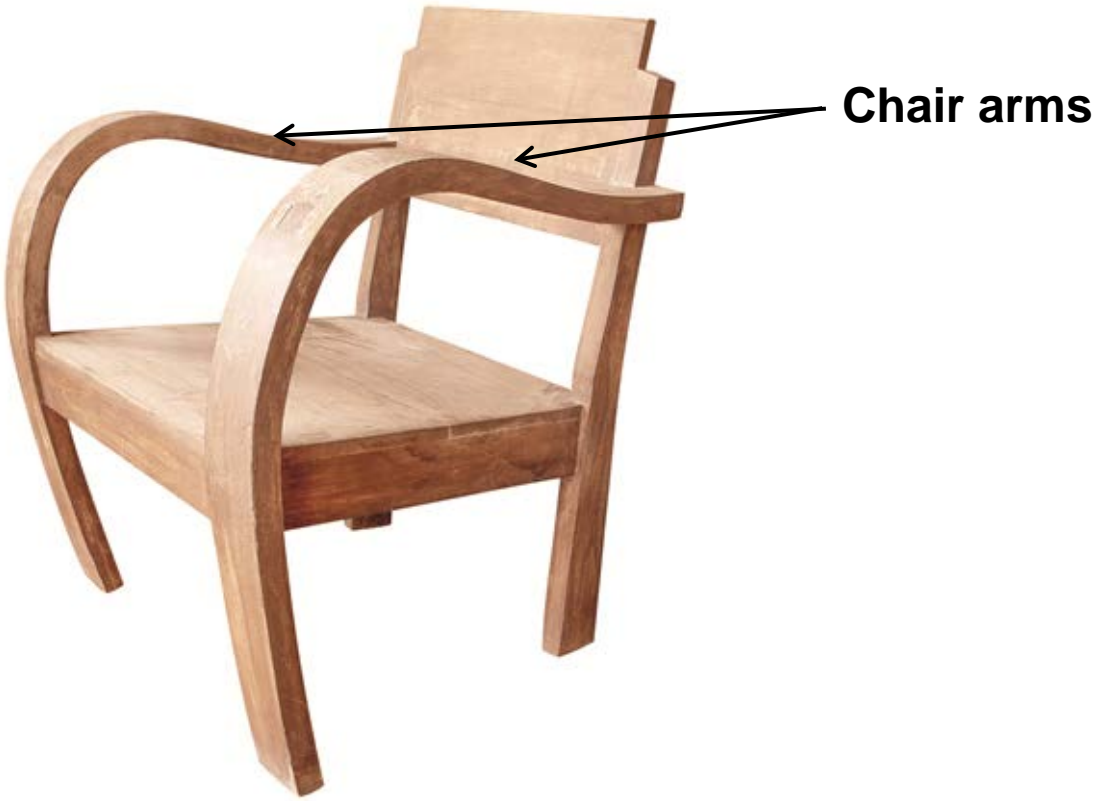

FIGURE 4

FIGURE 4 shows an armchair.

The chair arms shown in FIGURE 4 could be produced either from solid hardwood or from laminated veneers.

Compare the suitability of both materials for the chair arms shown. [4 marks]

1 0 **State a specific application for a UV hardening adhesive. Give TWO reasons why it is suitable for the application you have named. [3 marks]**

Application _____

_____

_____

Reason 1 _____

_____

_____

Reason 2 _____

_____

_____

7

BLANK PAGE

[Turn over]

1 1

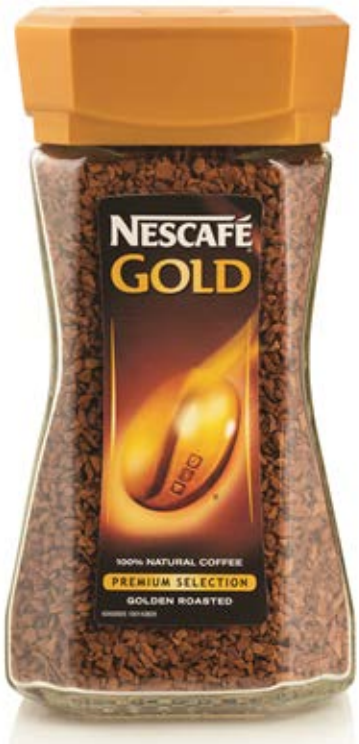

FIGURE 5

Glass coffee jar with polymer screw lid

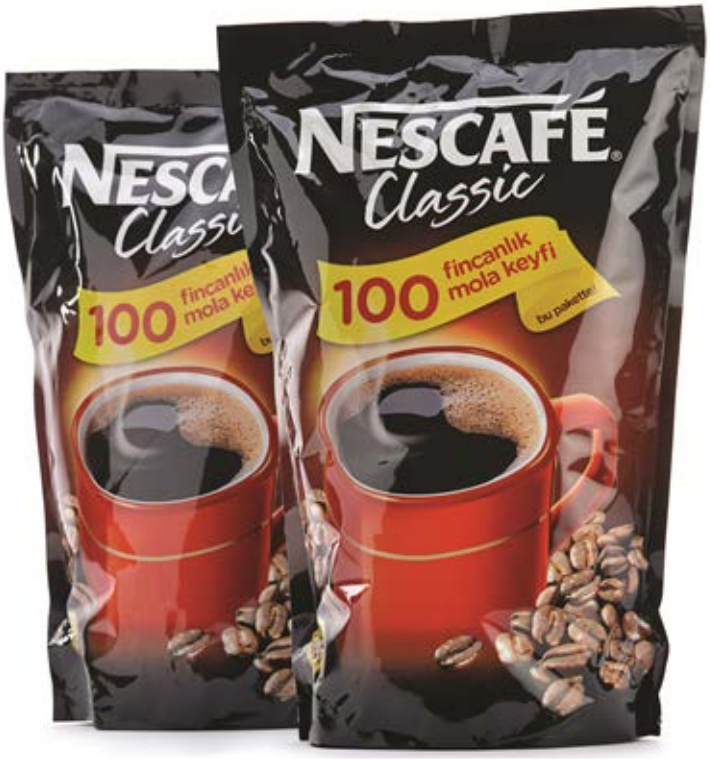

FIGURE 6

Foil based coffee refill pouch

Evaluate the environmental impact of the two coffee packages shown in FIGURES 5 and 6.
[6 marks]

BLANK PAGE

[Turn over]

SECTION B – Designing and Making Principles

Answer ALL questions in this section.

1 2 **A manufacturer uses a jig when welding a bike frame together.**

Explain TWO reasons why a jig would be used.
[4 marks]

Reason 1 _____

_____

_____

_____

_____

_____

Reason 2 _____

_____

_____

_____

_____

10

BLANK PAGE

[Turn over]

1 3

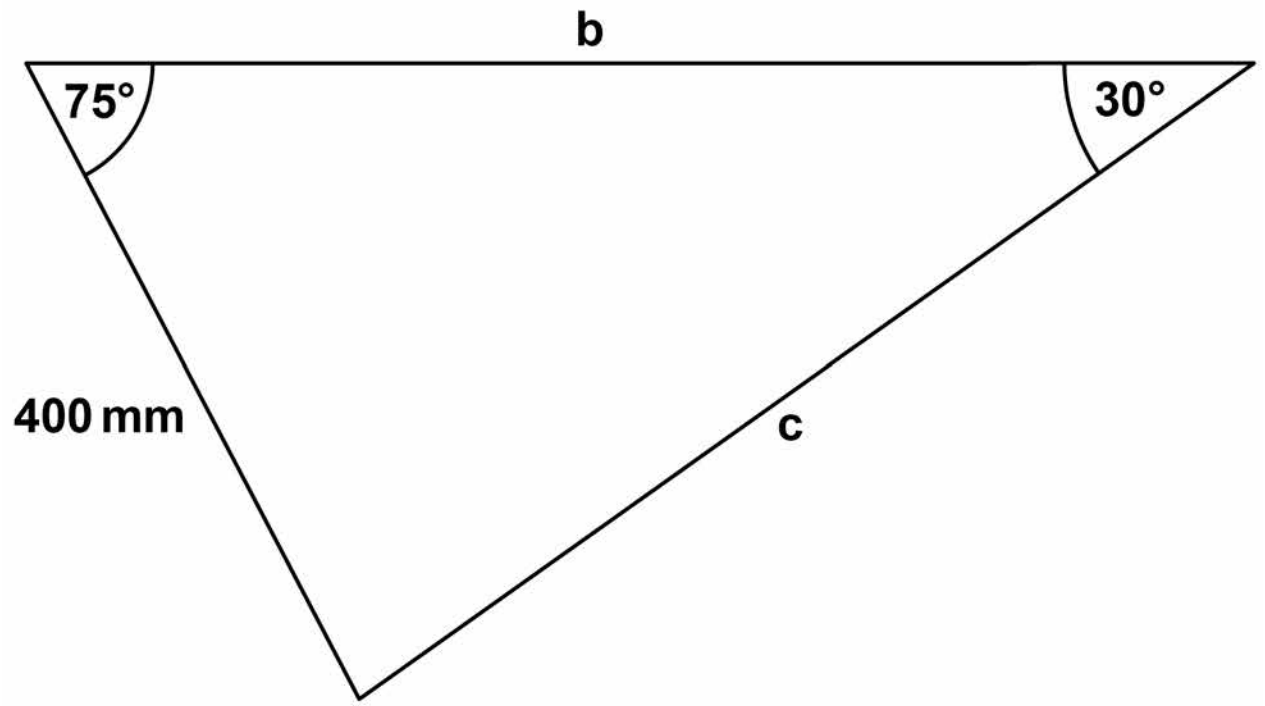

FIGURE 7

Not drawn to scale

FIGURE 7 shows three tubes that make the front section of a bike frame.

Work out the total length of tube required to make the front section.

Give your answer to the nearest mm. Show your working out. [3 marks]

Answer _____

[Turn over]

1 4 **Evaluate the impact of Kevlar fibres on the development of sporting products. [6 marks]**

9

[Turn over]

1 5

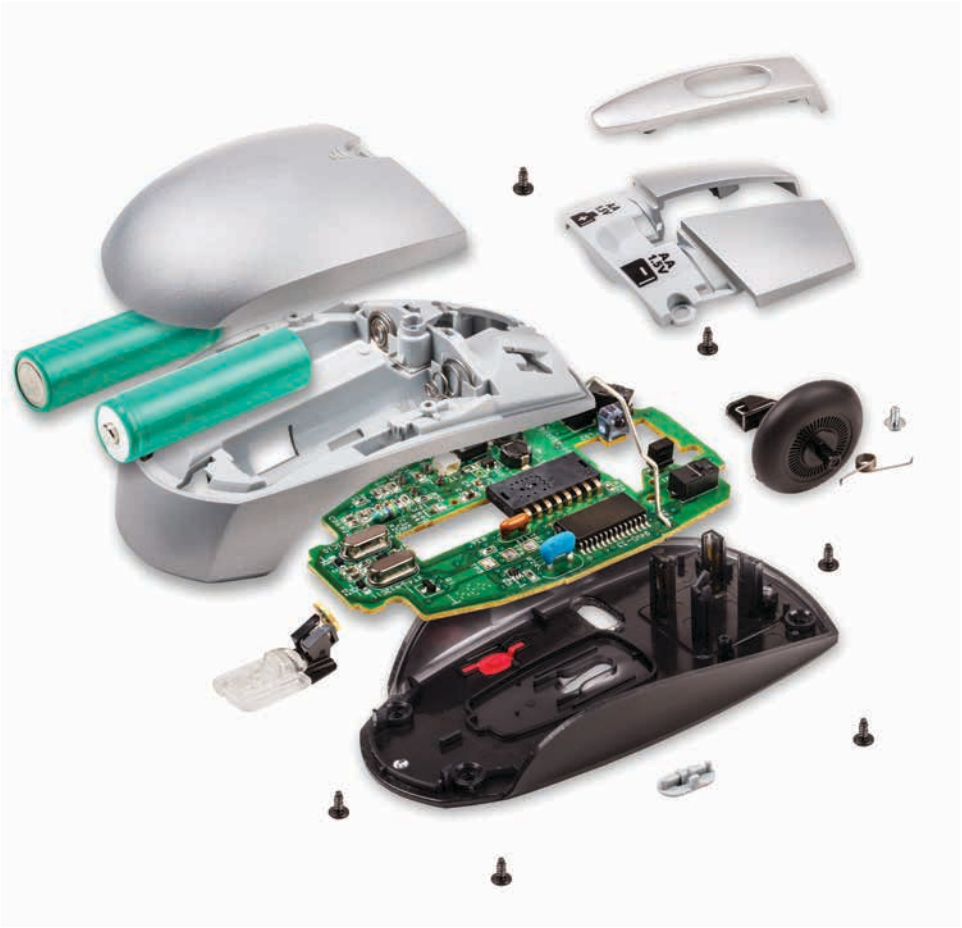

FIGURE 8

Exploded view of a product

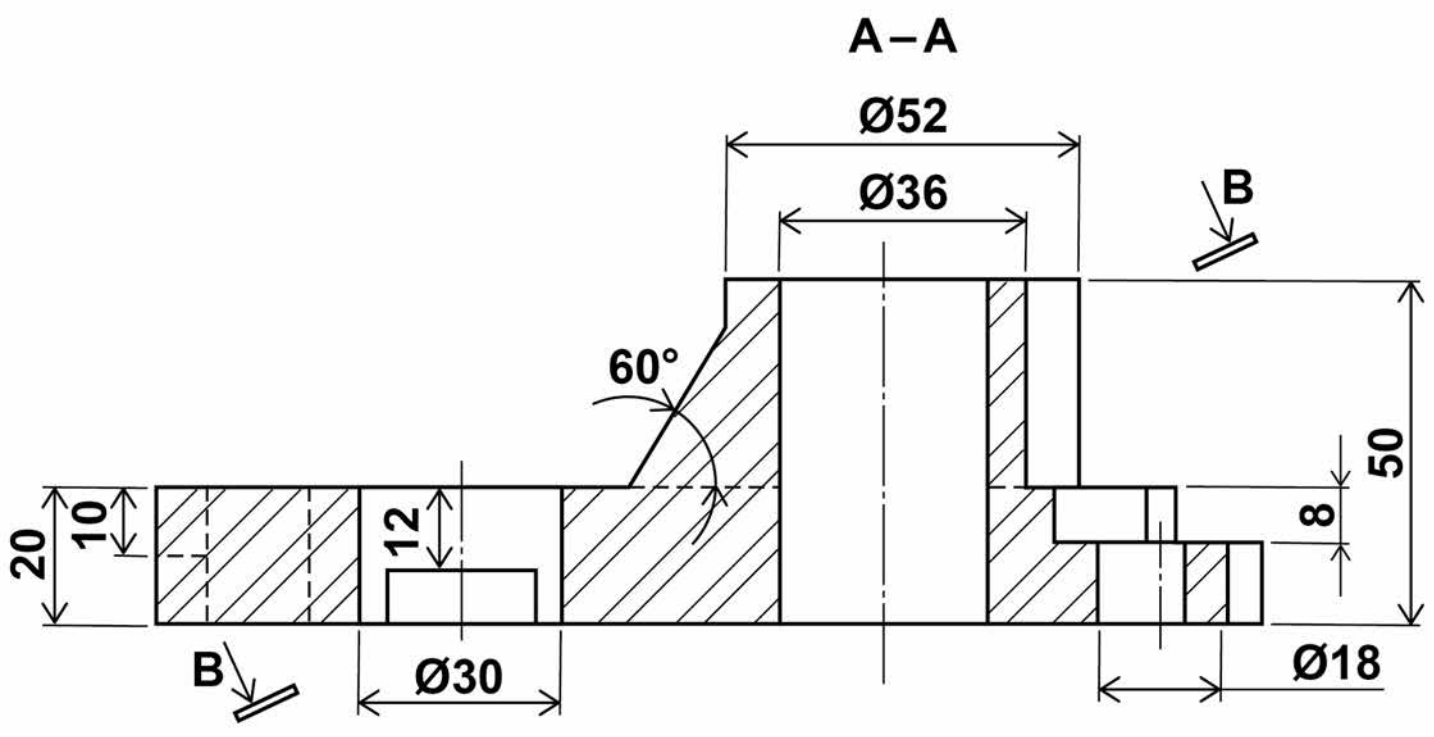

FIGURE 9

Sectional view of a product

FIGURES 8 and 9 show two different design communication techniques.

Discuss why a designer may use each technique to communicate information. [6 marks]

BLANK PAGE

[Turn over]

1 6 **State FOUR of the main concepts of a circular economy. [4 marks]**

Concept 1 _____

_____

_____

Concept 2 _____

_____

_____

Concept 3 _____

_____

_____

Concept 4 _____

_____

_____

10

1 7

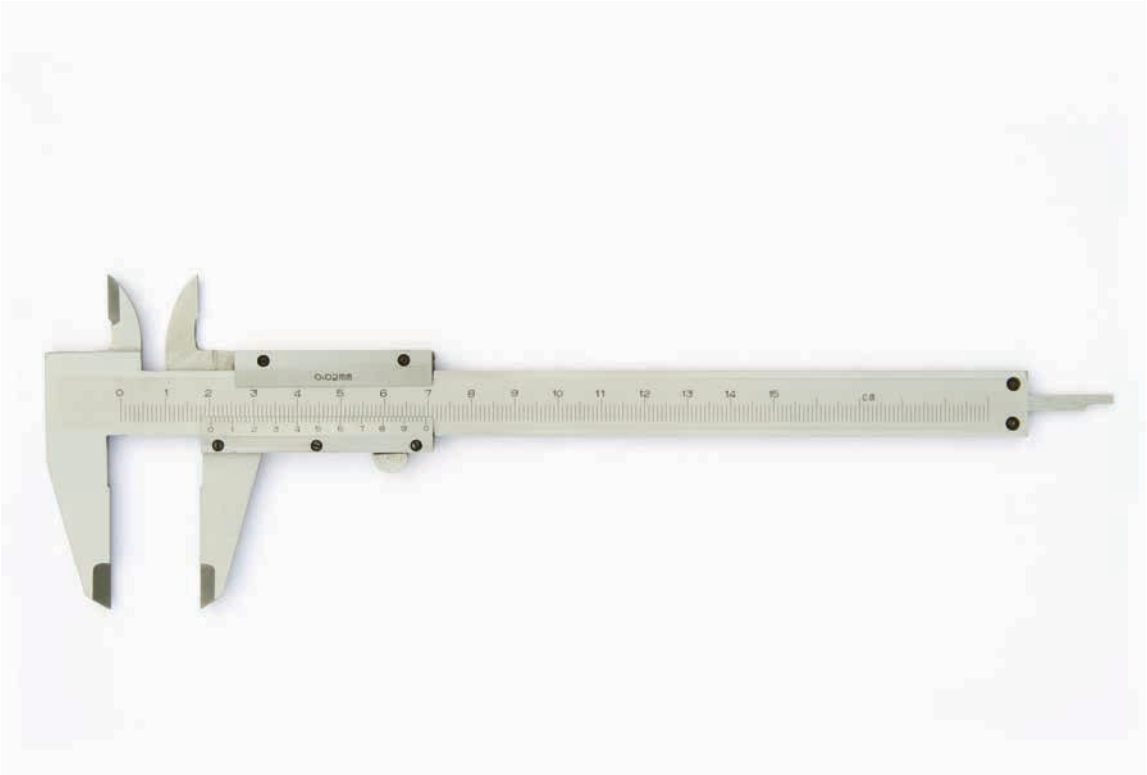

FIGURE 10

Name the measuring device shown in FIGURE 10 and give a specific Quality Control application for it. [2 marks]

1 8 **Explain FOUR reasons why third party feedback is important in the development of a product.**
[4 marks]

BLANK PAGE

[Turn over]

1 9

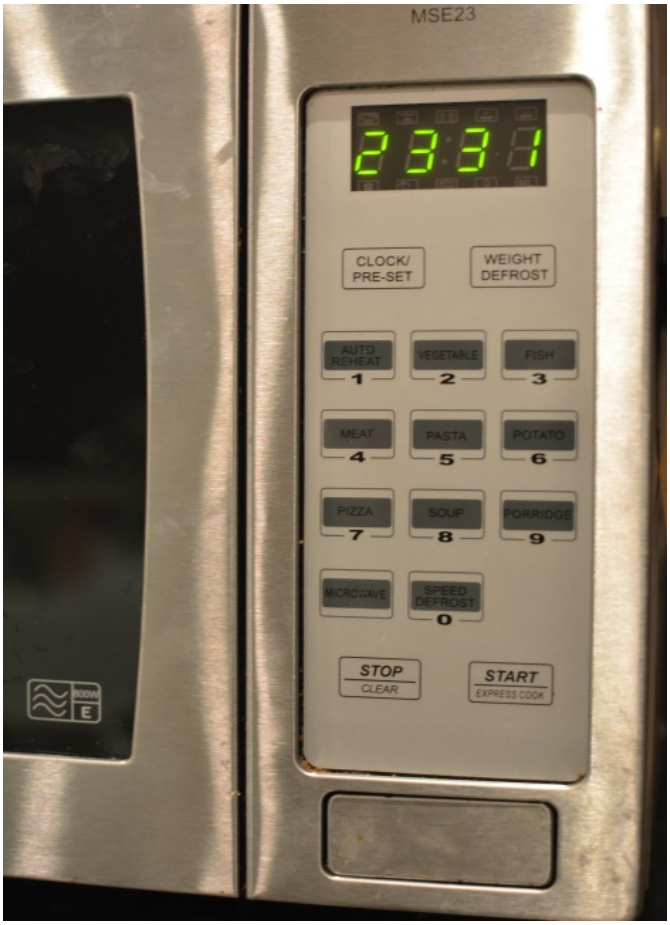

FIGURE 11

FIGURE 11 shows the control panel for a microwave oven.

Evaluate how well the interface has been designed to be inclusive to all users. [6 marks]

12

END OF QUESTIONS

There are no questions printed on this page

For Examiner's Use	
Pages	Mark
5-9	
10-13	
14-17	
18-20	
21-26	
28-31	
32-36	
37-41	
TOTAL	

Copyright information

For confidentiality purposes, from the November 2015 examination series, acknowledgements of third party copyright material will be published in a separate booklet rather than including them on the examination paper or support materials. This booklet is published after each examination series and is available for free download from www.aqa.org.uk after the live examination series.

Permission to reproduce all copyright material has been applied for. In some cases, efforts to contact copyright-holders may have been unsuccessful and AQA will be happy to rectify any omissions of acknowledgements. If you have any queries please contact the Copyright Team, AQA, Stag Hill House, Guildford, GU2 7XJ.

Copyright © 2018 AQA and its licensors. All rights reserved.